Name _____

1st Grade Science Remote Learning Packet

Week 16

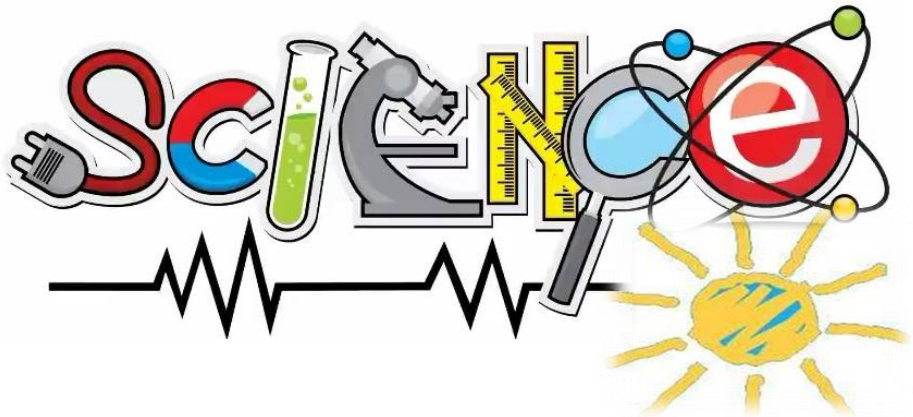

Dear Educator,

My signature is proof that I have reviewed my scholar's work and supported him to the best of my ability to complete all assignments.

_____ _____

(Parent Signature) (Date)

Parents please note that all academic packets are also available on our website at www.brighterchoice.org under the heading "Remote Learning." All academic packet assignments are mandatory and must be completed by all scholars.

Brighter Choice
Charter School for Boys

Day # 1

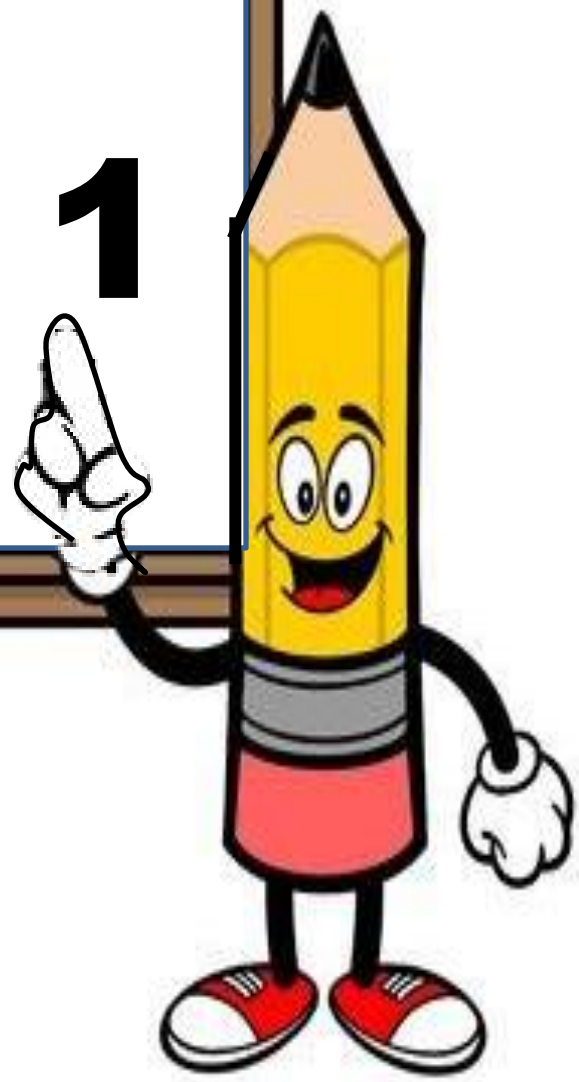

Name: _____ Week 16 Day 1 Date: _____

BCCS-B RPI SIENA UNION

Spinning Sky: Exit Ticket 5

1.

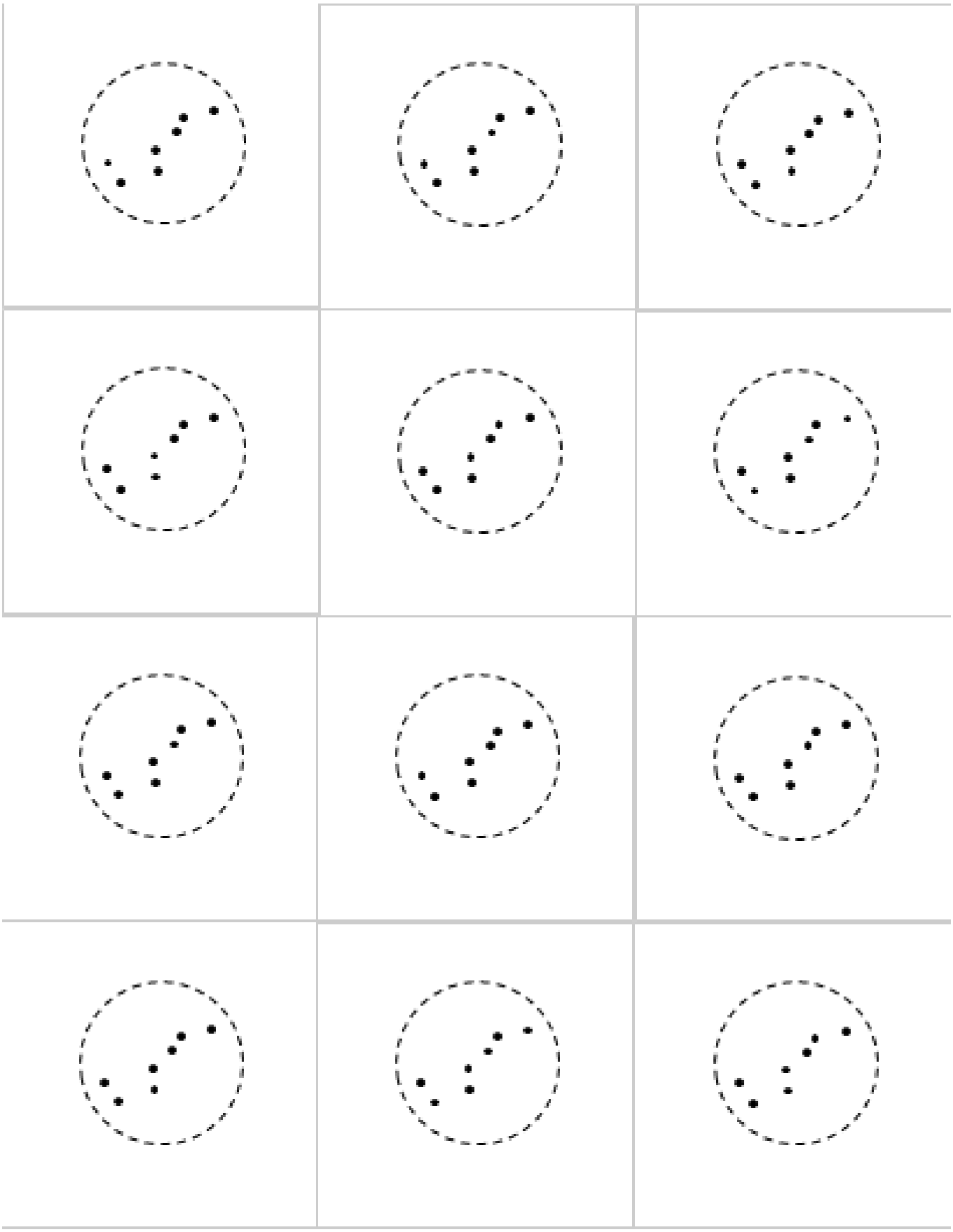

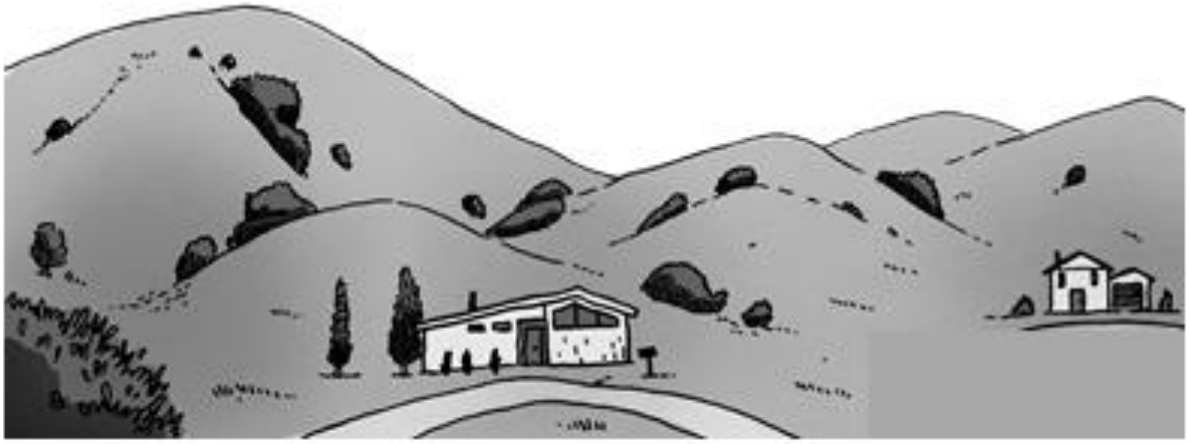

What is the name of the constellation that we learned about today?

_____

_____

_____

_____

_____

Brighter Choice
Charter School for Boys

Day # 2

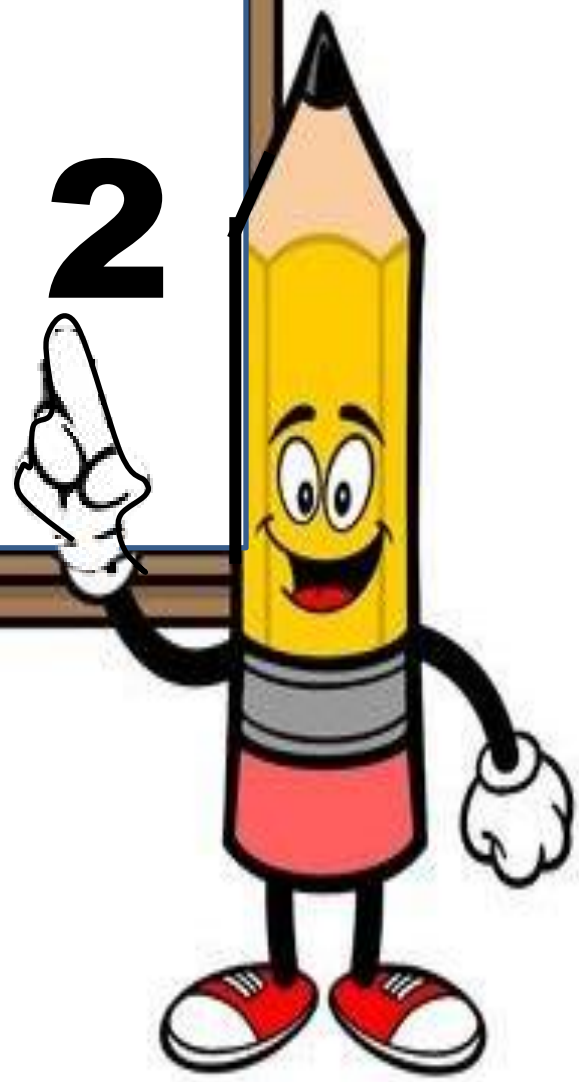

Name: _____ Week 16 Day 2 Date: _____

BCCS-B RPI SIENA UNION

End of mystery assessment

Draw and write your ideas.

You can't see stars in the daytime because...

Brighter Choice
Charter School for Boys

Day # 3

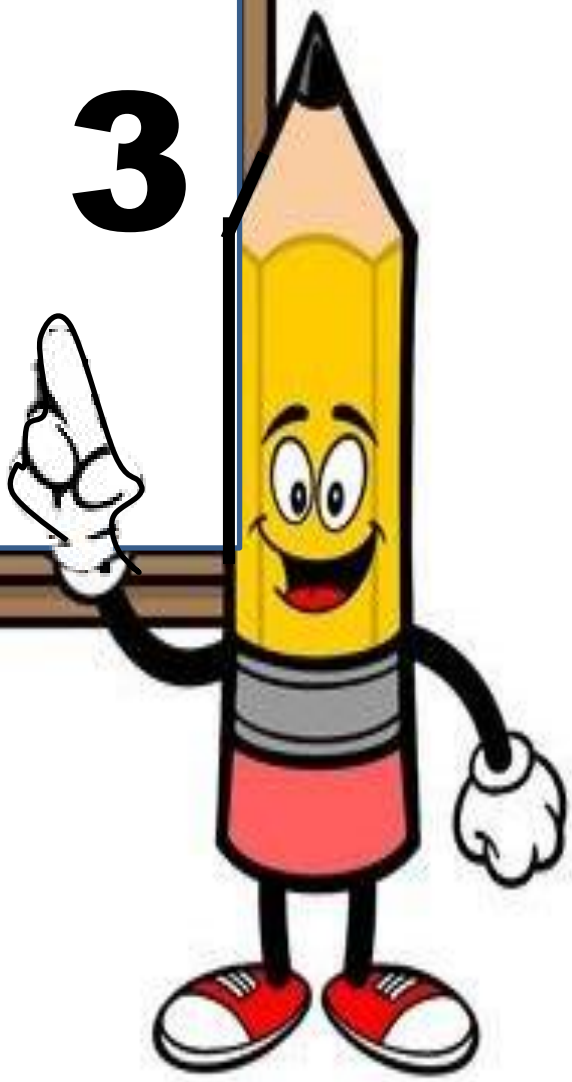

Name: _____ Week 16 Day 3 Date: _____

BCCS-B RPI SIENA UNION

Spinning Sky: Exit Ticket 6

1. The Big Dipper gets its name because…

_____

_____

_____

_____

_____

Brighter Choice
Charter School for Boys

Day # 4

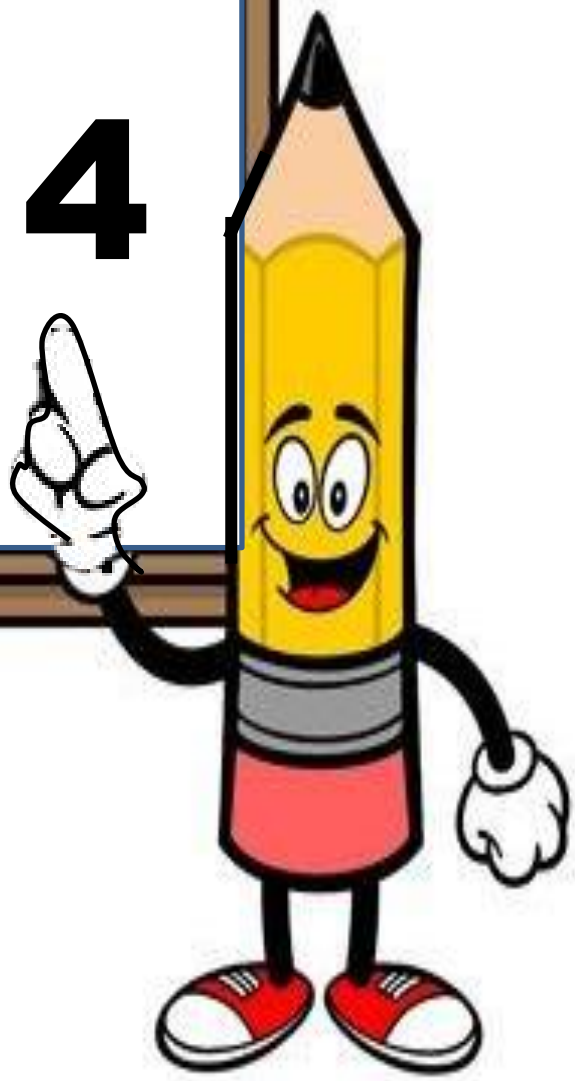

Name: _____ Week 16 Day 4 Date: _____

BCCS-B RPI SIENA UNION

End of mystery assessment

1.

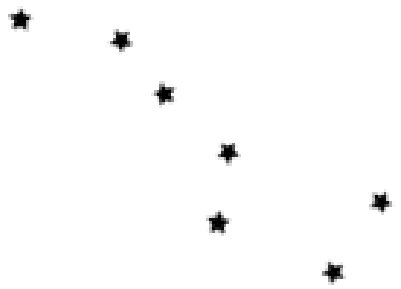

Draw how to find the North Star using the pattern of stars in the Big Dipper.

2. The "Big Dipper" gets its name because...

_____

_____

_____

_____