Name _____

5

Kindergarten Math Remote Learning Packet

Week 5

Dear Educator,

My signature is proof that I have reviewed my scholar's work and supported him to the best of my ability to complete all assignments.

_____ (Parent Signature)

_____ (Date)

Parents please note that all academic are also available on our website at www.brighterchoice.org under the heading "Remote Learning." All academic packet assignments are mandatory and must be completed by all scholars.

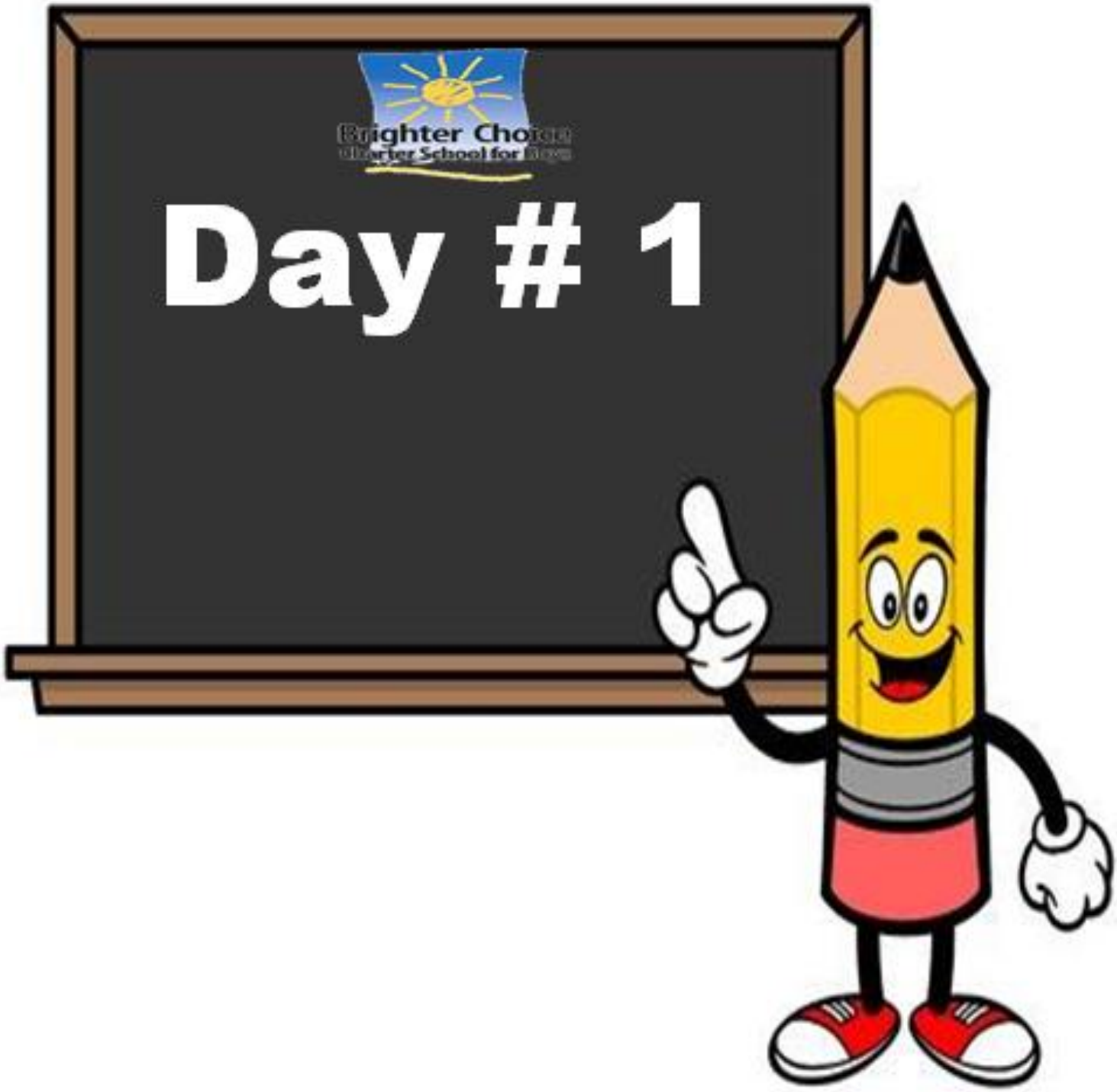
Brighter Choice
Charter School for Boys
Day # 1

Name_____ Week 5 Day 1 Date:_____

BCCS-B SUNY Cortland SUNY Morrisville

Module 1 Lesson 16 Problem Set

Directions: In each picture, color some squares red and some blue. Do it a different way each time.

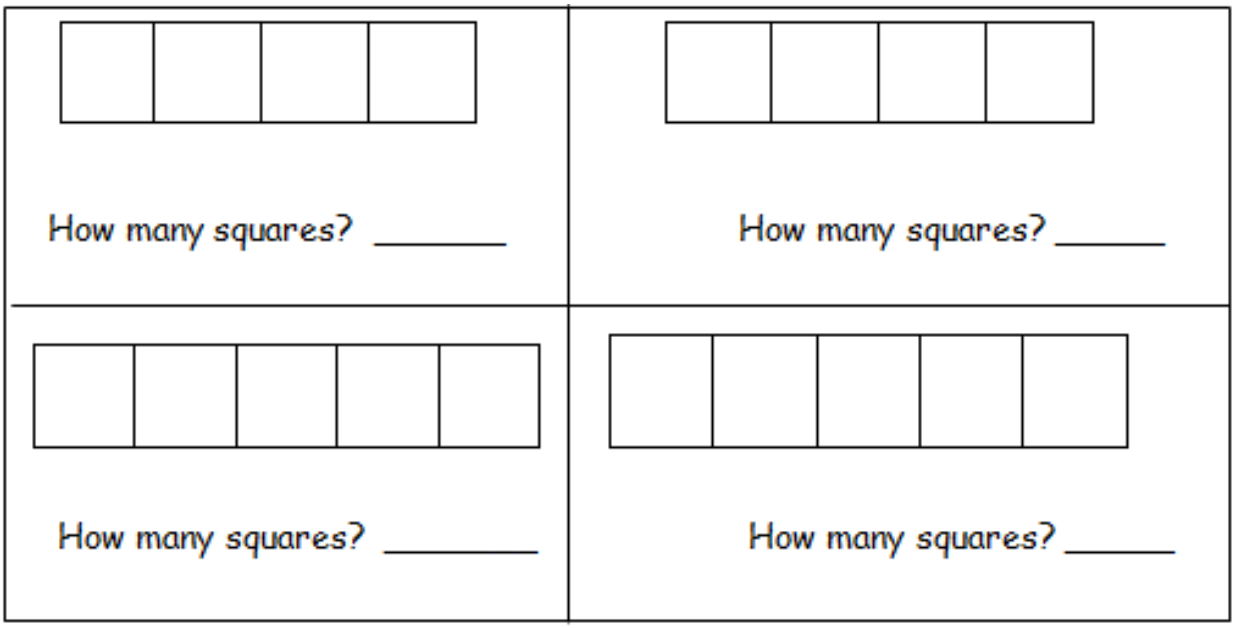

Draw more circles to make 4.

OOO	OO	O

Draw more X's to make 5.

XXXX	XXX	XX	X

Name_____ Week 5 Day 1 Date:_____

BCCS-B SUNY Cortland SUNY Morrisville

Module 1 Lesson 16 Exit Ticket

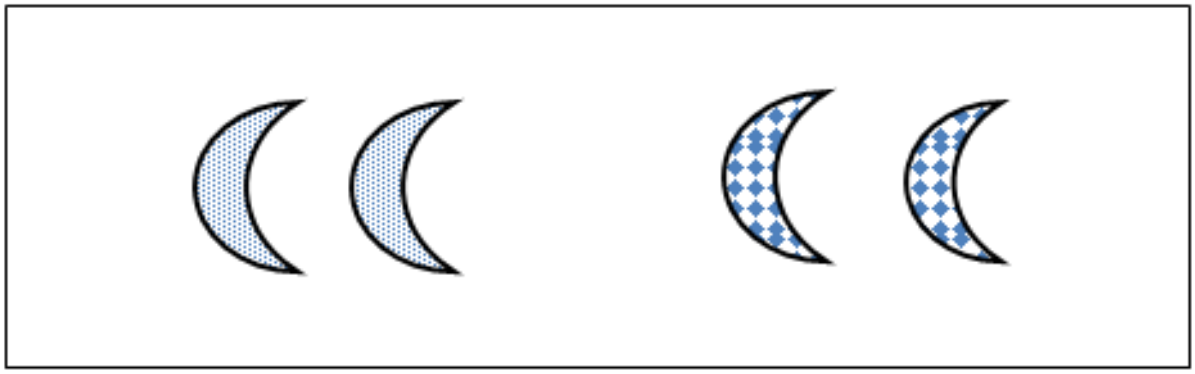

How many 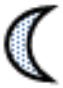 ? _____ How many 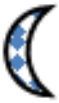 ? _____

How many altogether? _____

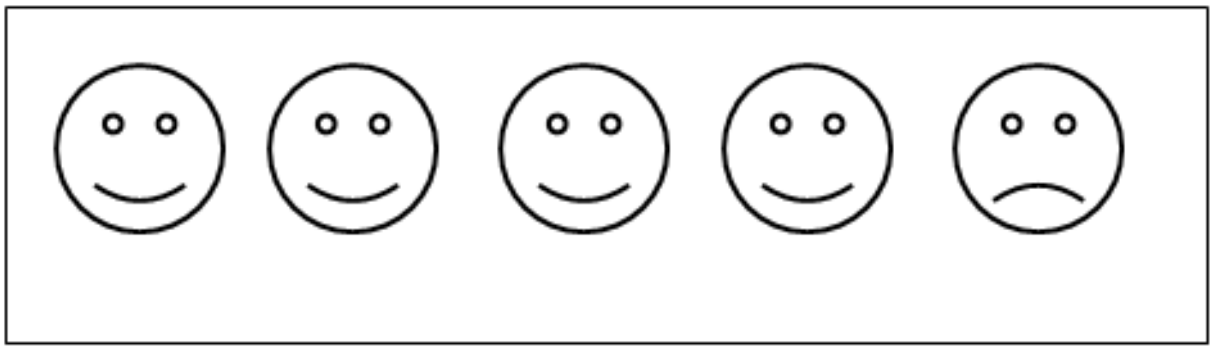

How many 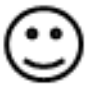 ? _____ How many 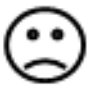 ? _____

How many altogether? _____

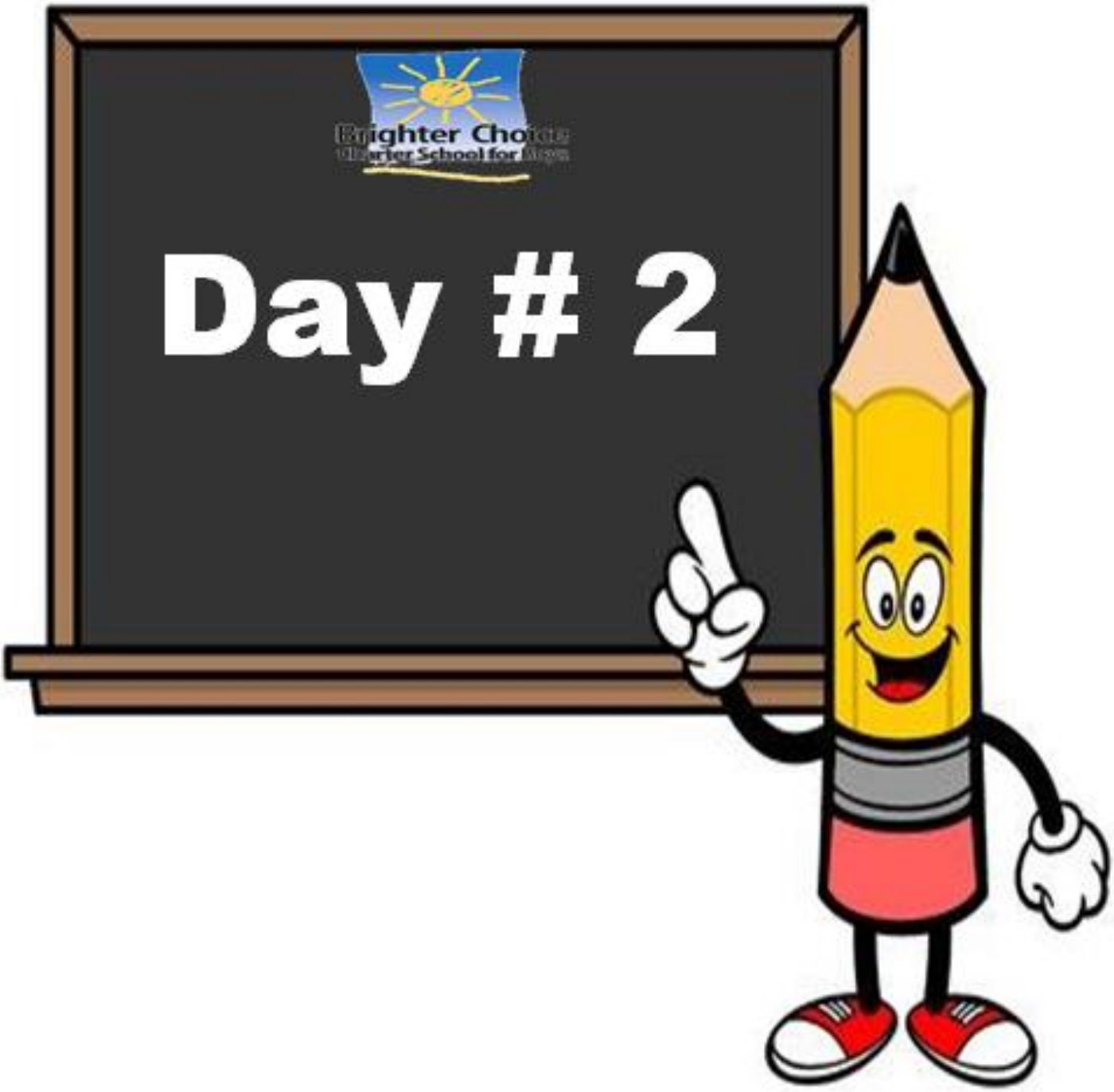
Brighter Choices
Charter School for Boys
Day # 2

Name_____Week 5 Day 2 Date:_____

BCCS-B SUNY Cortland SUNY Morrisville

Module 1 Lesson 17 Problem Set

Directions: Draw 1 more. Then, count the objects and write the number in the box. Use the code to color when you are finished.

3 blue	4 red	5 yellow	6 green

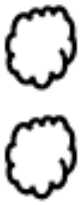

Draw 1 more cloud.

How many? ☐

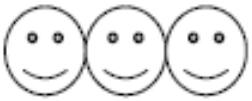

Draw 1 more face.

How many? ☐

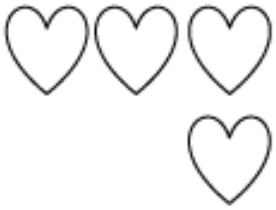

Draw 1 more heart.

How many? ☐

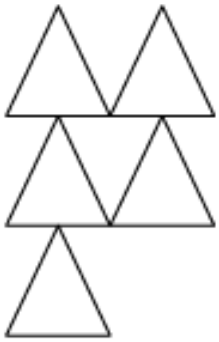

Draw 1 more.
Then, circle the number.

4 5 6

Draw 6 fingers.

Draw 6 beads.

Name_____Week 5 Day 2 Date:_____

BCCS-B SUNY Cortland SUNY Morrisville

Module 1 Lesson 17 Exit Ticket

Directions: Fill in the missing numbers on the cards.

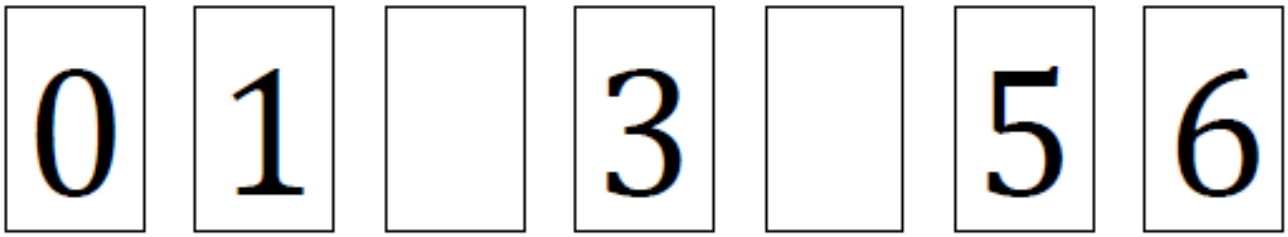

Count. Write how many in the box.

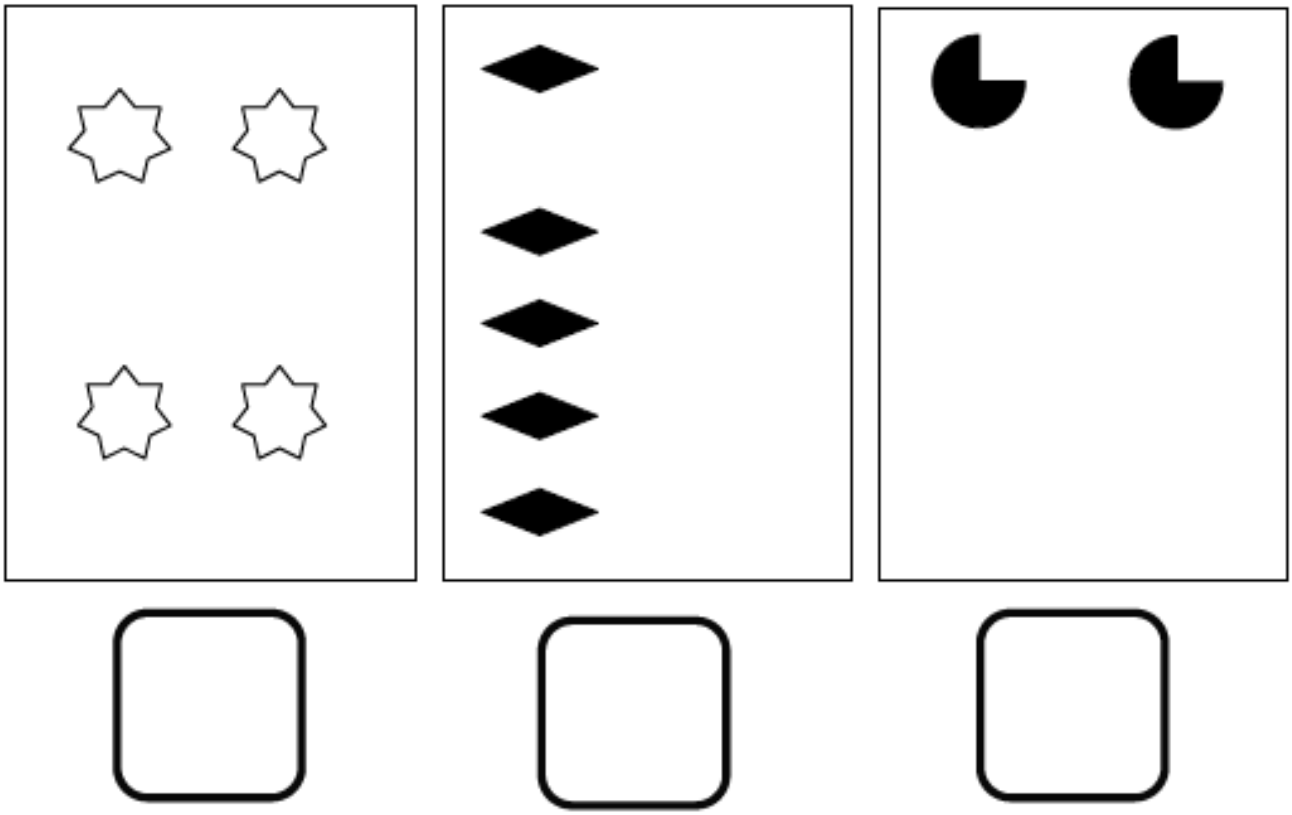

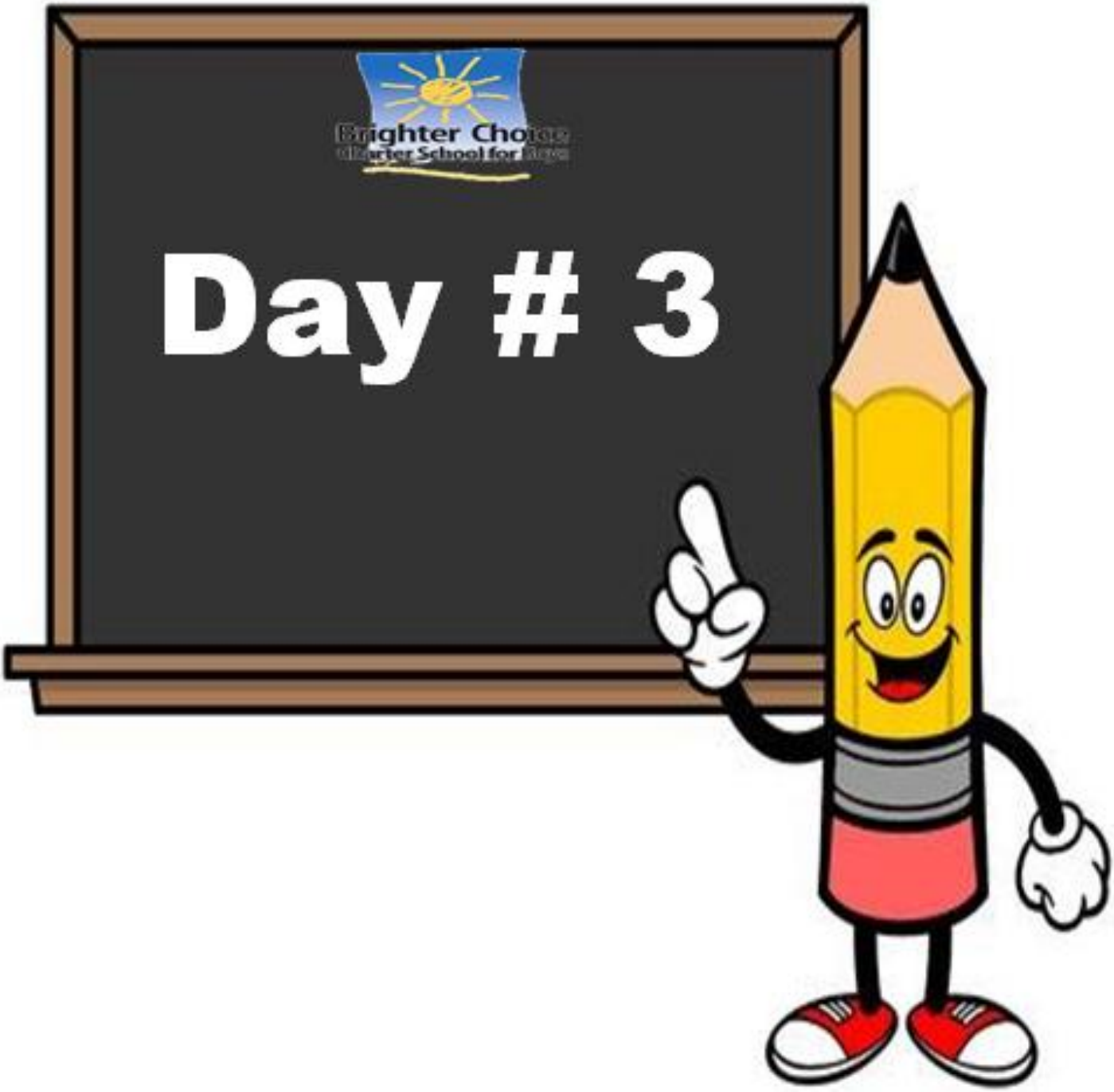
Brighter Choices
Charter School for Boys
Day # 3

Name_____Week 5 Day 3 Date:_____

BCCS-B SUNY Cortland SUNY Morrisville

Module 1 Week 18 Practice Sheet

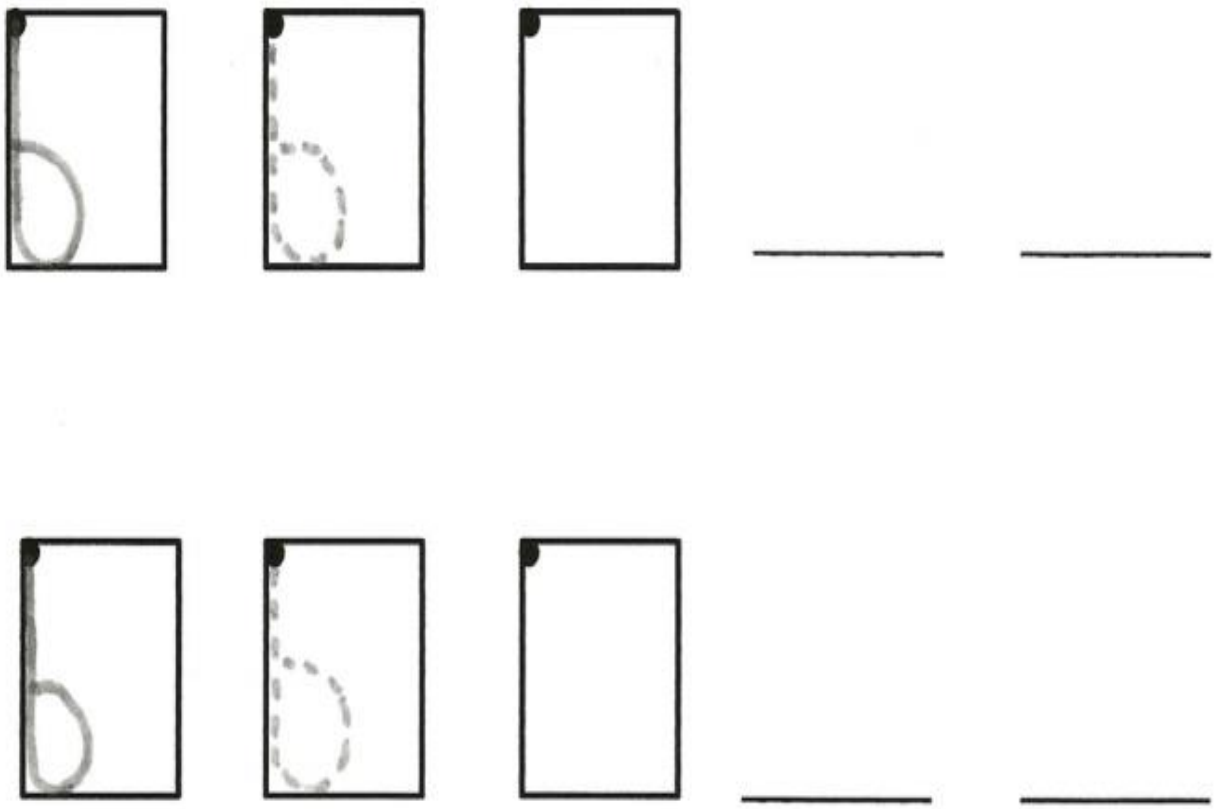

Directions: Trace the number 6 and then write the number 6.

Name_____Week 5 Day 3 Date:_____

BCCS-B SUNY Cortland SUNY Morrisville

Module 1 Lesson 18 Problem Set

Color 6 beans.

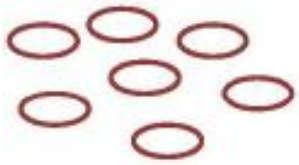

Color 6 beans.

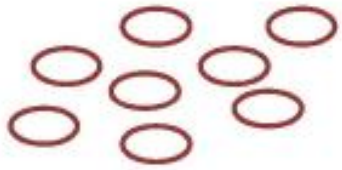

Color 6 beans.

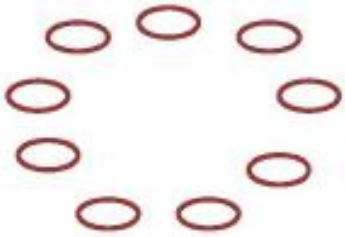

Color 6 beans.

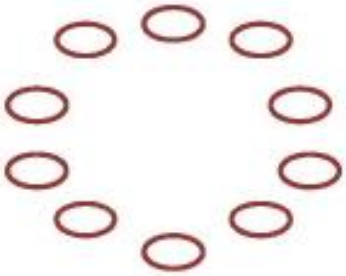

Count the dots in each box. Write the number in the box.

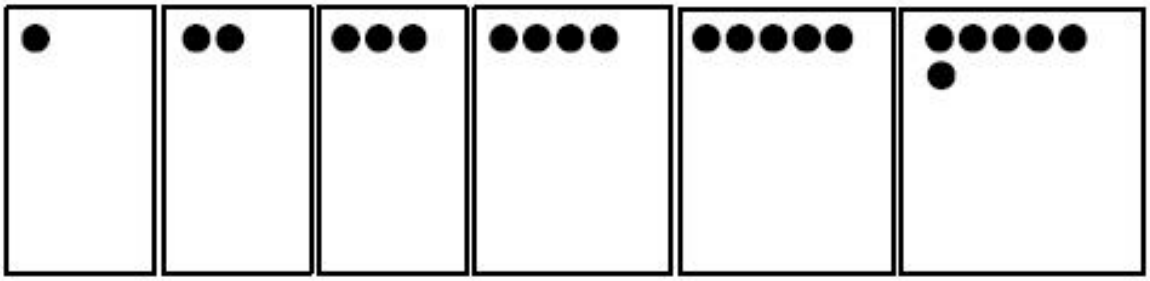

Name_____Week 5 Day 3 Date:_____

BCCS-B SUNY Cortland SUNY Morrisville

Module 1 Lesson 18 Exit Ticket

Directions: Draw six beads on this magic necklace.

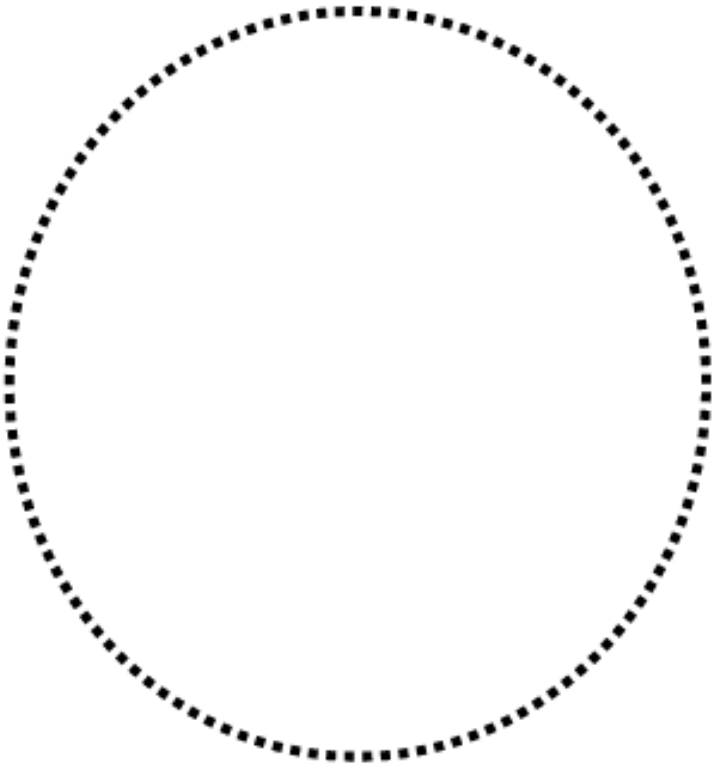

Draw 6 beads on this magic necklace.

Fill in the missing numbers.

_____, 2, _____, _____, 5, _____

Name _____ 6

Kindergarten Math Remote Learning Packet

Week 6

Dear Educator,

My signature is proof that I have reviewed my scholar's work and supported him to the best of my ability to complete all assignments.

_____ _____

(Parent Signature) (Date)

Parents please note that all academic are also available on our website at www.brighterchoice.org under the heading "Remote Learning." All academic packet assignments are mandatory and must be completed by all scholars.

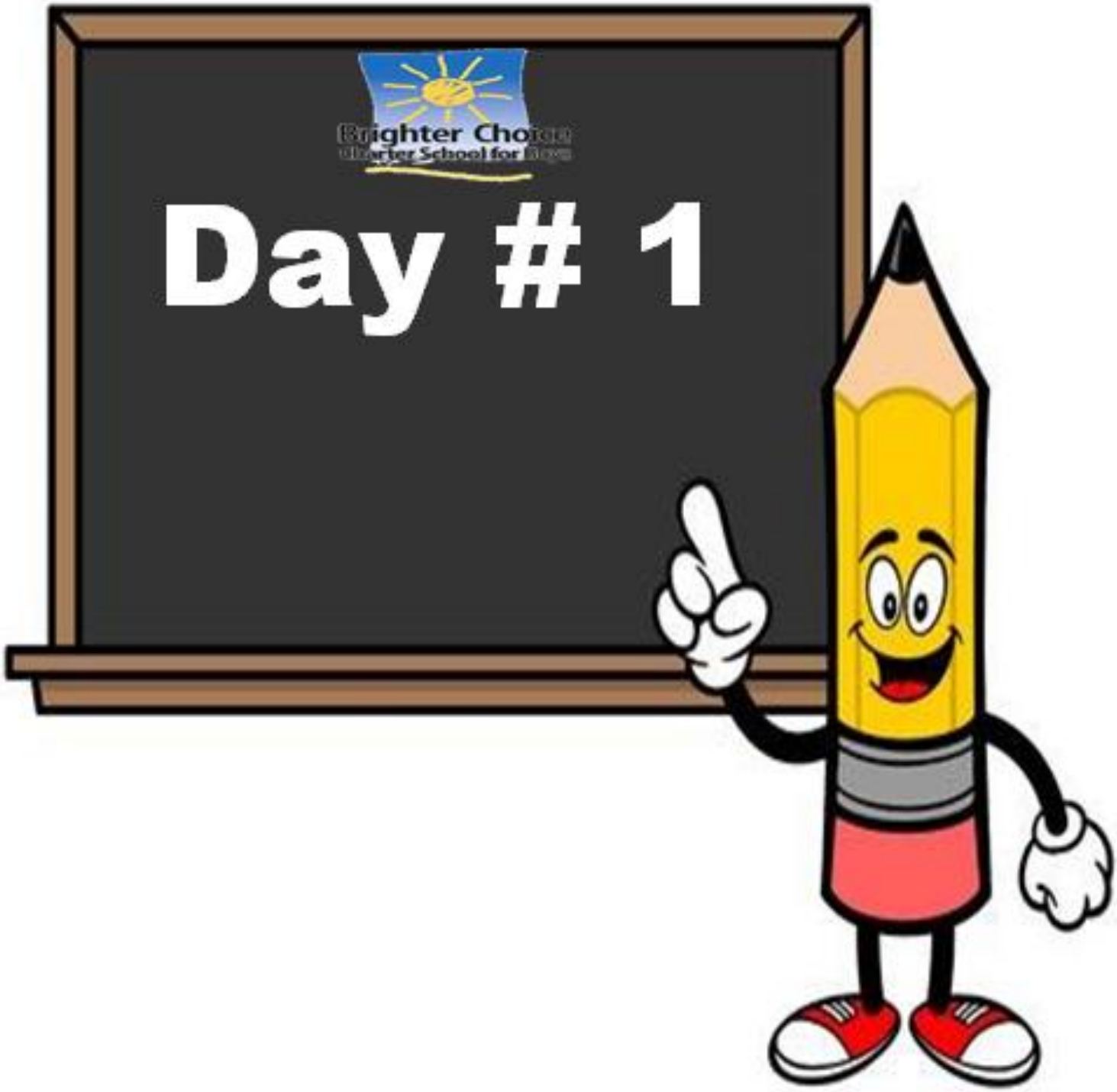
Brighter Choices
Charter School for Boys
Day # 1

Name_____Week 6 Day 1 Date:_____

BCCS-B SUNY Cortland SUNY Morrisville

Module 1 Lesson 19 Problem Set

Color 5

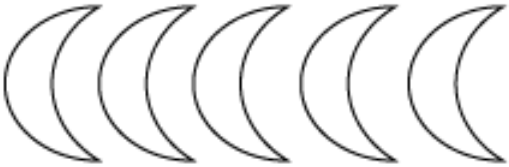

Color 5

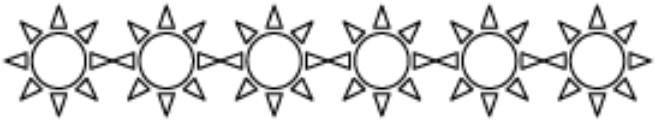

Color 5

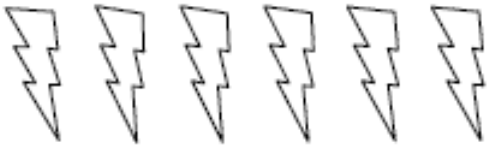

Color 5

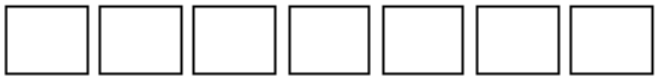

Color 5. Draw 2 circles to the right. Write the total.

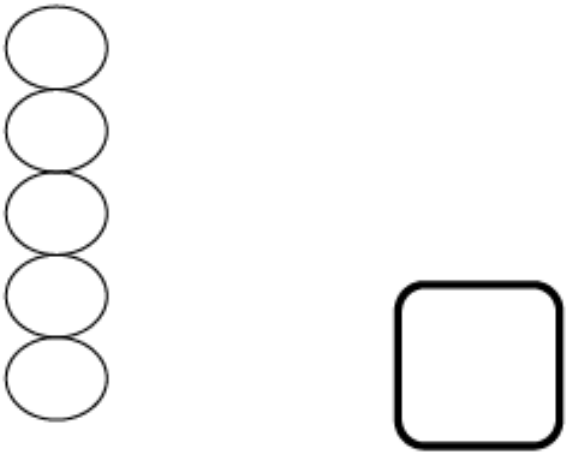

Color 5. Draw 2 circles below. Write the total.

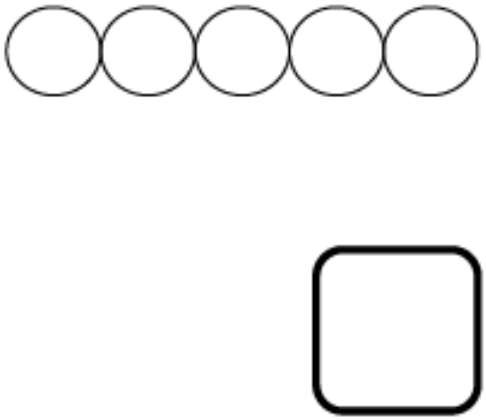

Name_____Week 6 Day 1 Date:_____

BCCS-B SUNY Cortland SUNY Morrisville

Module 1 Lesson 19 Exit Ticket

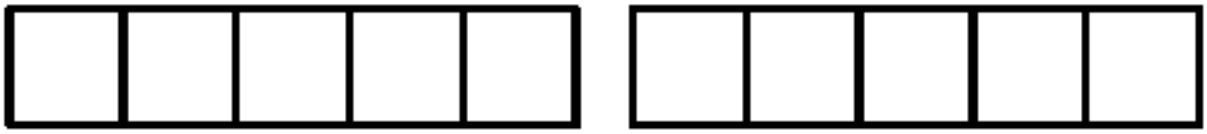

Color 5 squares on the 5-group card. Then, color 2 squares on the other 5-group card.

Count how many squares you colored.

Write the numeral in the box.

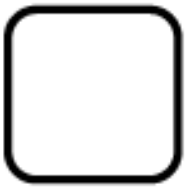

Answer my riddle. 7 is 5 and _____ more.

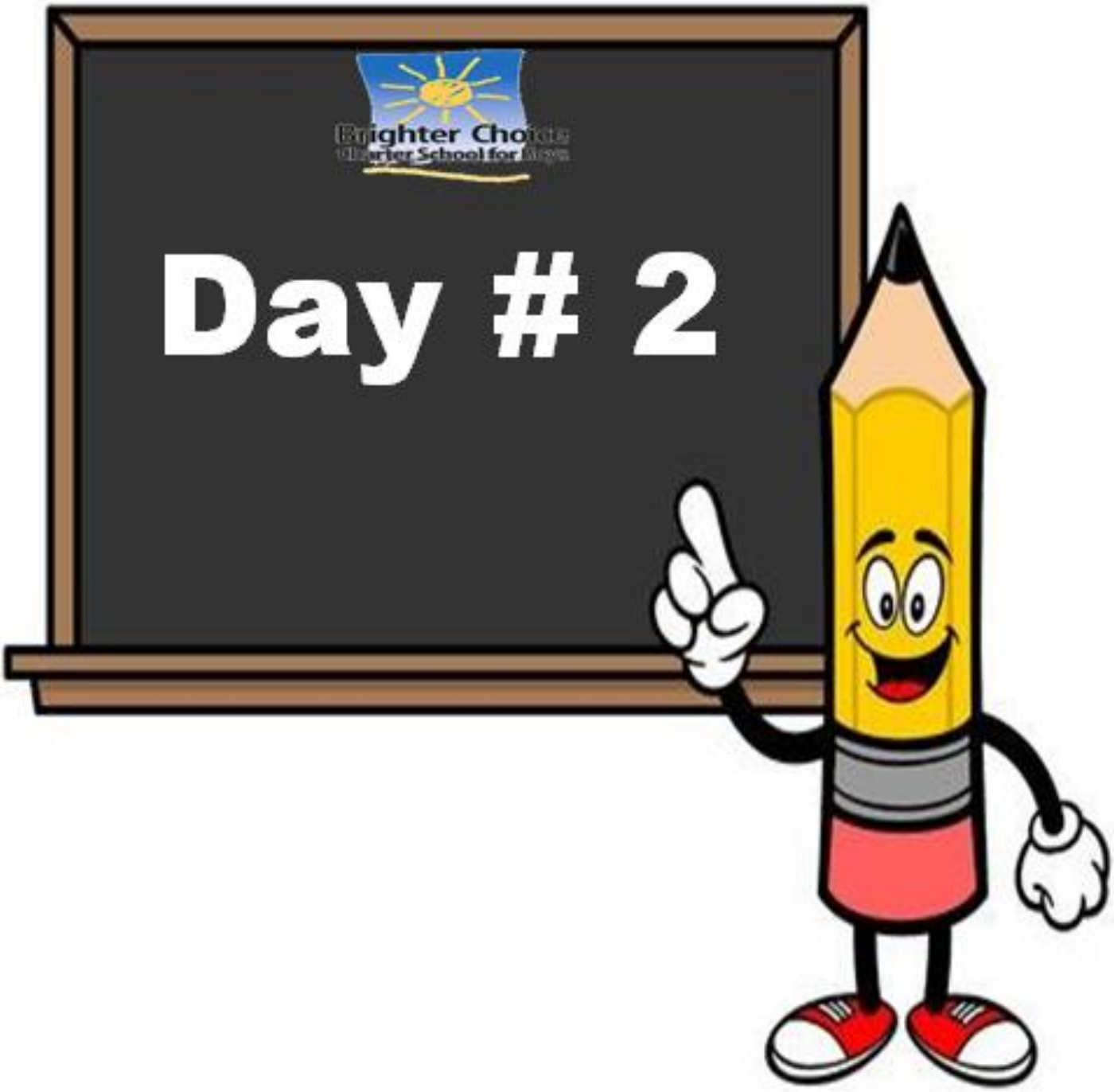
Brighter Choices
Charter School for Boys
Day # 2

Name_____Week 6 Day 2 Date:_____

BCCS-B SUNY Cortland SUNY Morrisville

Module 1 Lesson 20 Practice Sheet

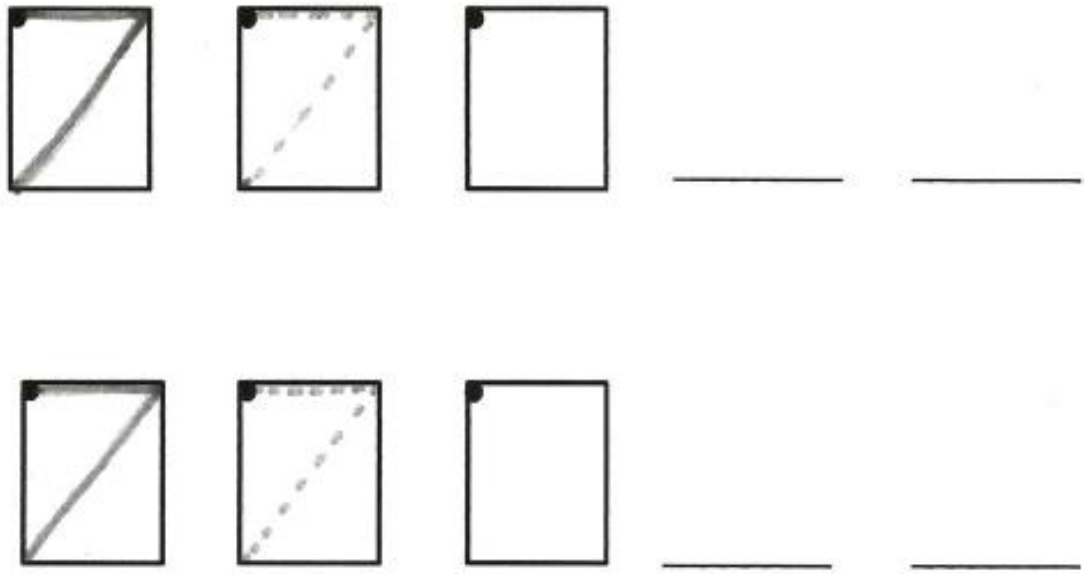

Directions: Trace the number 7 and then write the number 7.

Name_____Week 6 Day 2 Date:_____

BCCS-B SUNY Cortland SUNY Morrisville

Module 1 Lesson 20 Problem Set

Color 7 beans. Draw a line to connect the dots you colored.

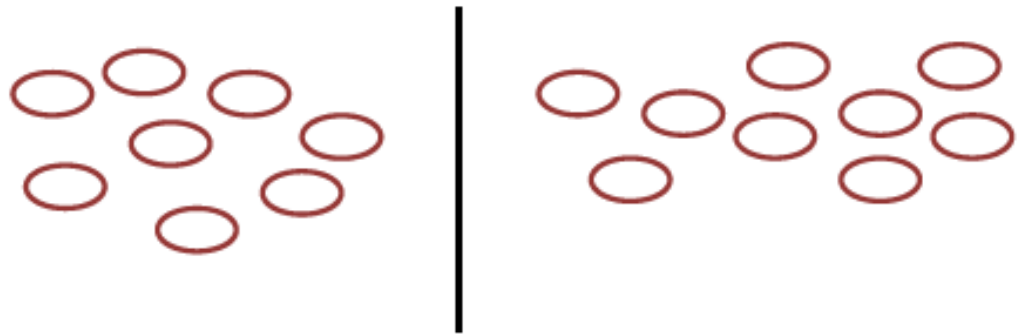

Color 7 beans.

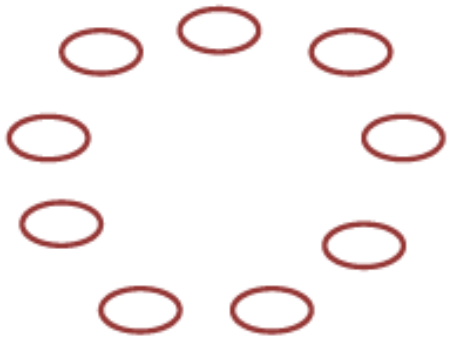

Color 7 beans.

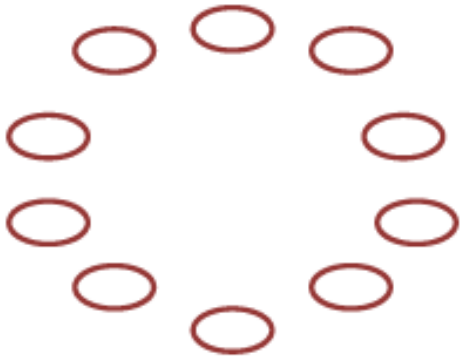

Count the dots in each box. Write the number in the box.

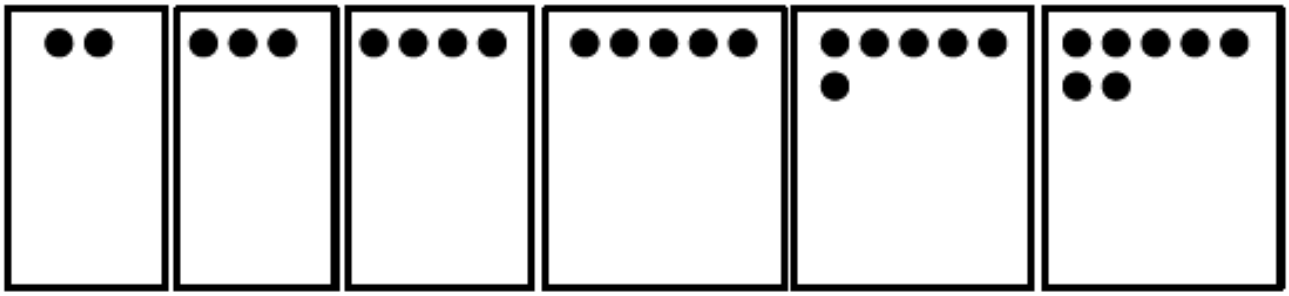

Name_____Week 6 Day 2 Date:_____

BCCS-B SUNY Cortland SUNY Morrisville

Module 1 Lesson 20 Exit Ticket

Make a necklace. Draw 7 beads around the circle.

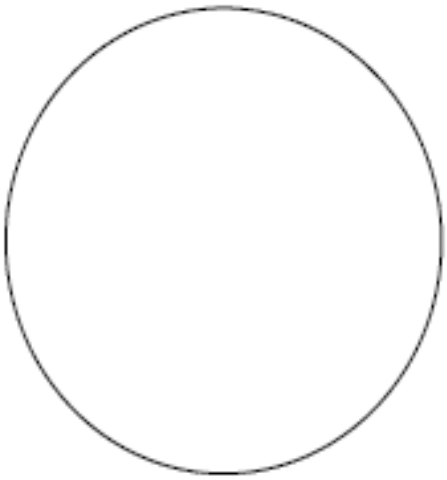

Color 7 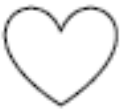 hearts.

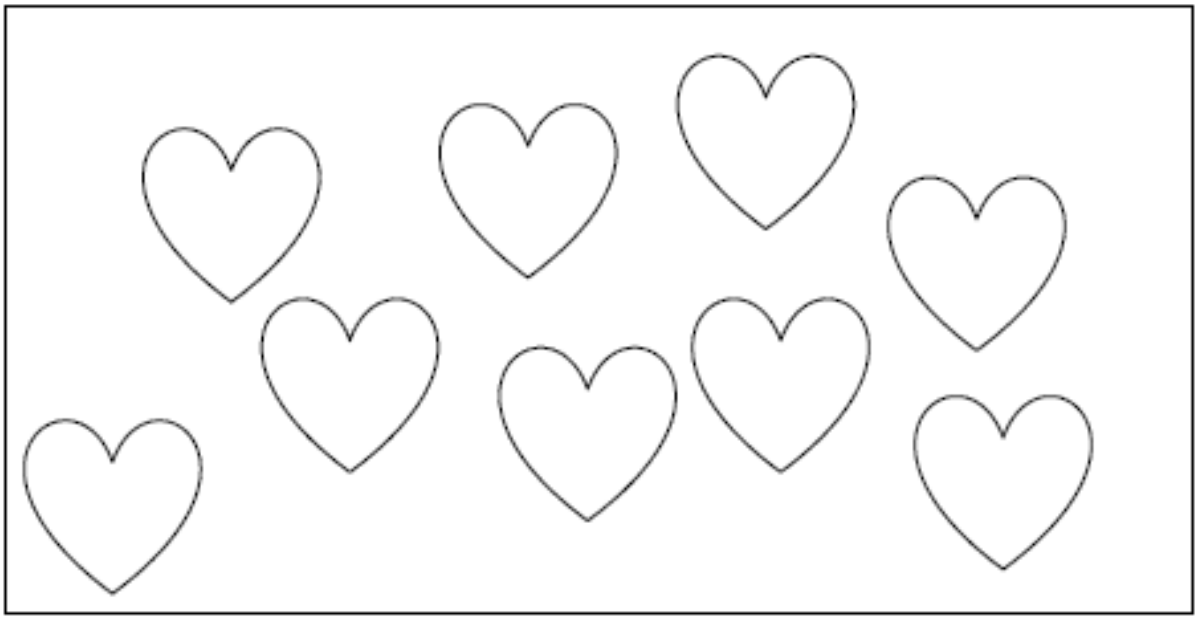

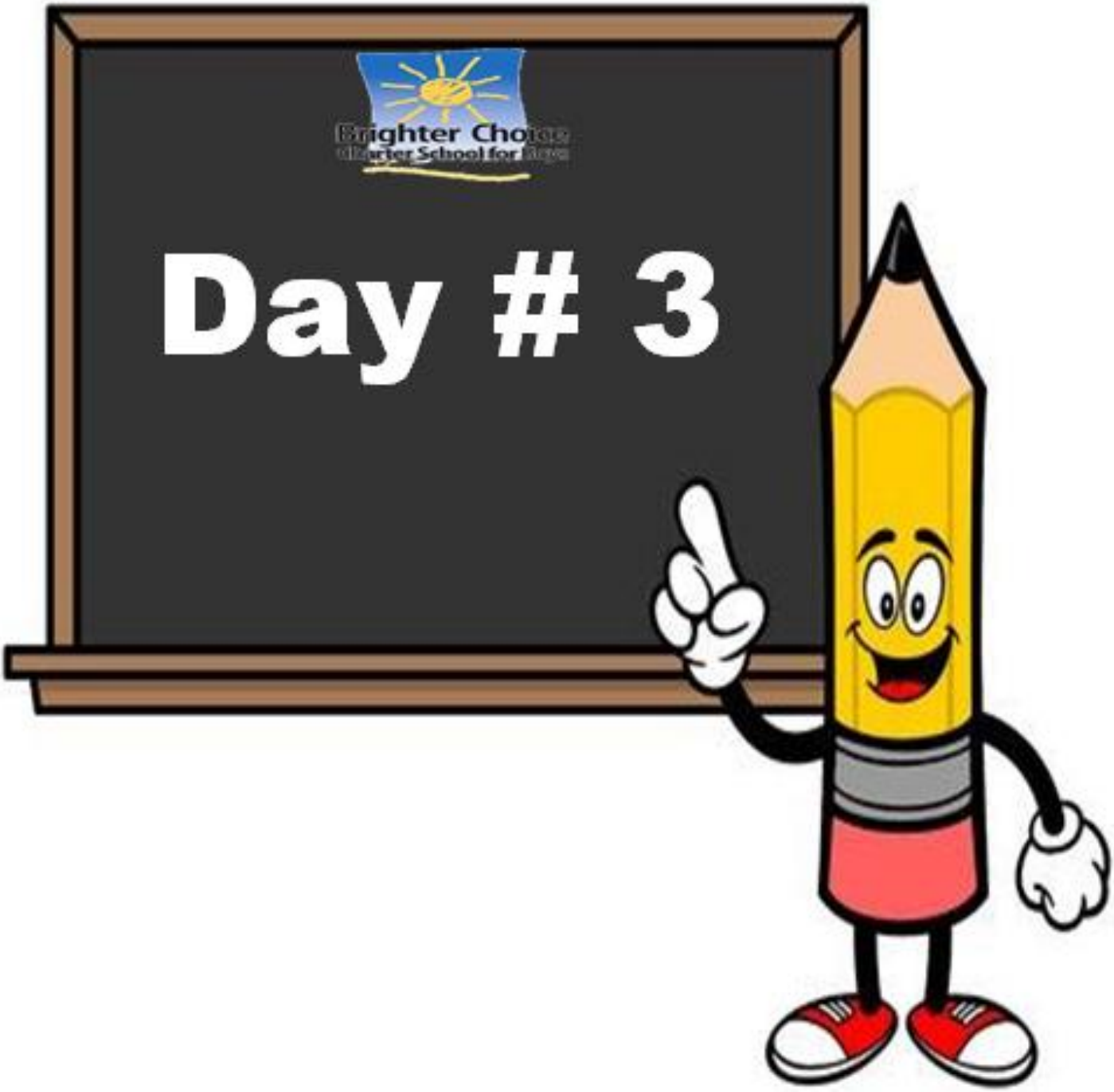
Brighter Choices
Charter School for Boys
Day # 3

Name_____Week 6 Day 3 Date:_____

BCCS-B SUNY Cortland SUNY Morrisville

Module 1 Lesson 21 Problem Set

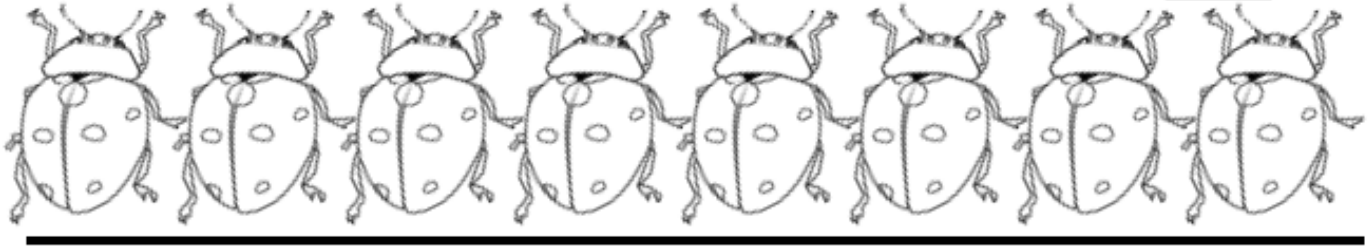

Color 5 ladybugs. Color the remaining ladybugs a different color. Count all the ladybugs, and write how many.

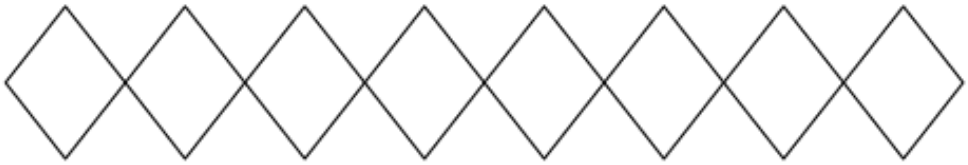

Color 5 diamonds. Color the remaining diamonds a different color. Count all the diamonds, and write how many.

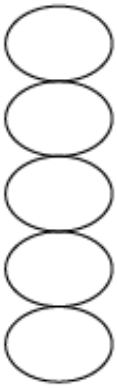

Color 5 circles. Then, draw 3 circles to the right. Count all the circles. Write how many in the box.

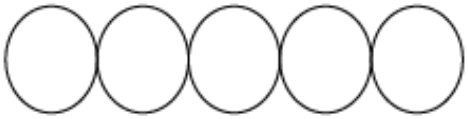

Color 5 circles. Then, draw 3 circles below. Count all the circles. Write how many in the box.

Name_____Week 6 Day 3 Date:_____

BCCS-B SUNY Cortland SUNY Morrisville

Module 1 Lesson 21 Problem Set

Color 4 ladybugs. Count all the ladybugs, and write how many in the box.

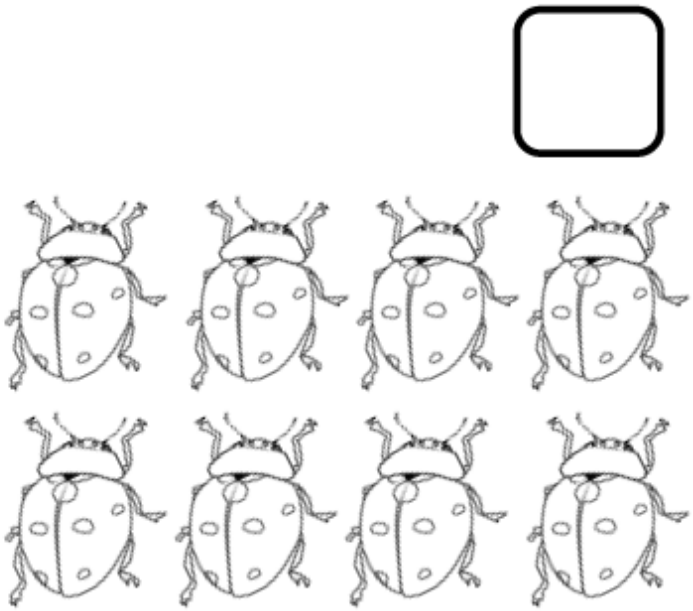

Color 4 rectangles. Count all the rectangles, and write how many in the box.

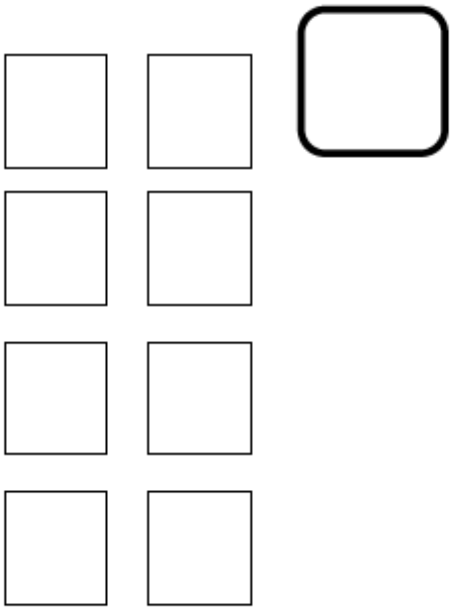

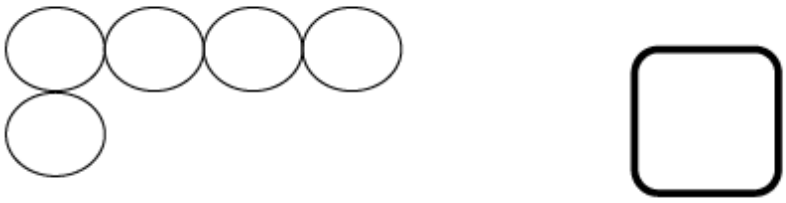

Color 5. Then, draw 3 circles to finish the row. Color the bottom 3 circles you drew a different color. Write the total in the box.

Name_____Week 6 Day 3 Date:_____

BCCS-B SUNY Cortland SUNY Morrisville

Module 1 Lesson 21 Exit Ticket

Color 4 squares red and 4 squares blue. Count all the squares. Write how many in the box.

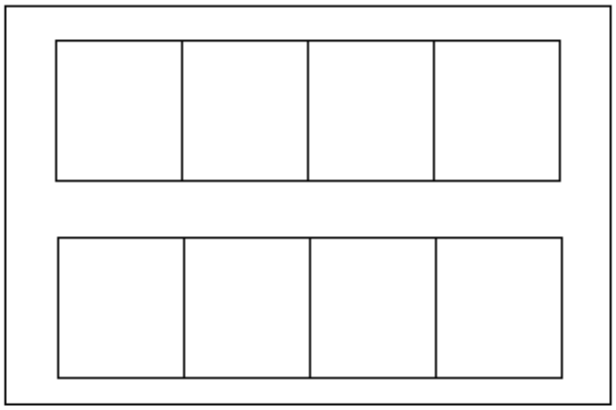

Color 6 squares red and 2 squares blue. Write the number of squares in the box.

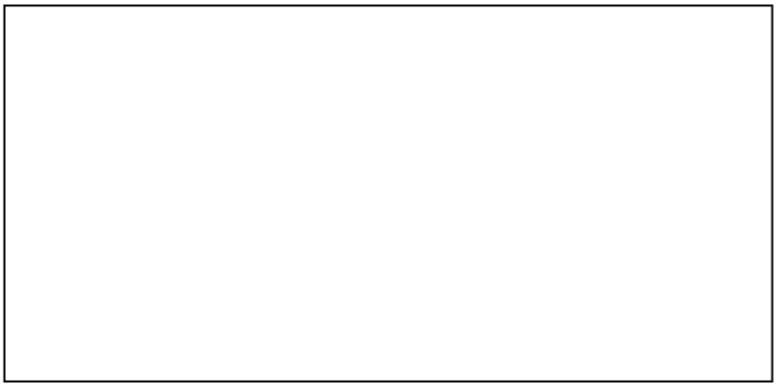

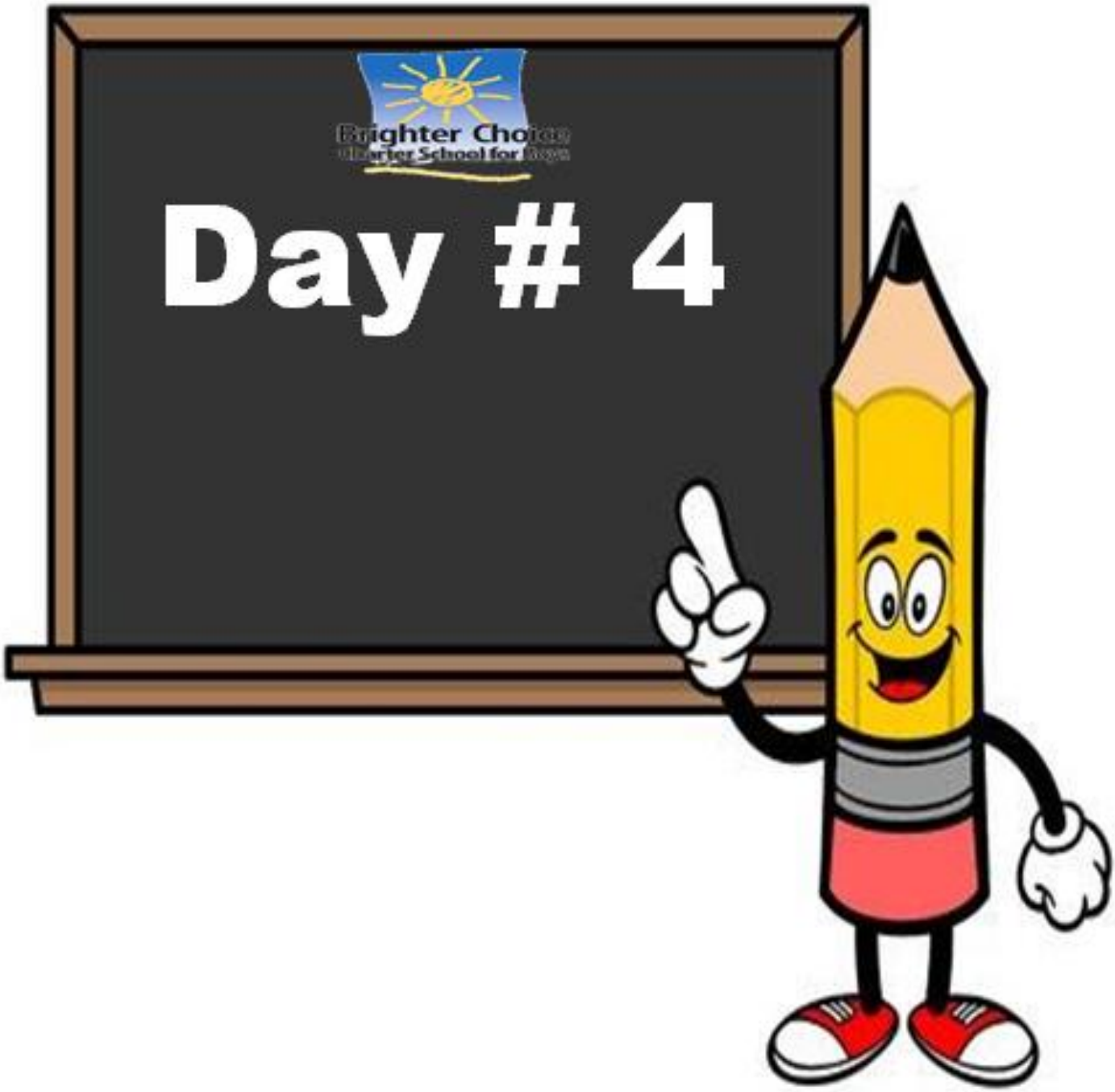
Brighter Choices
Charter School for Boys
Day # 4

Name_____Week 6 Day 4 Date:_____

BCCS-B SUNY Cortland SUNY Morrisville

Module 1 Lesson 22 Practice Sheet

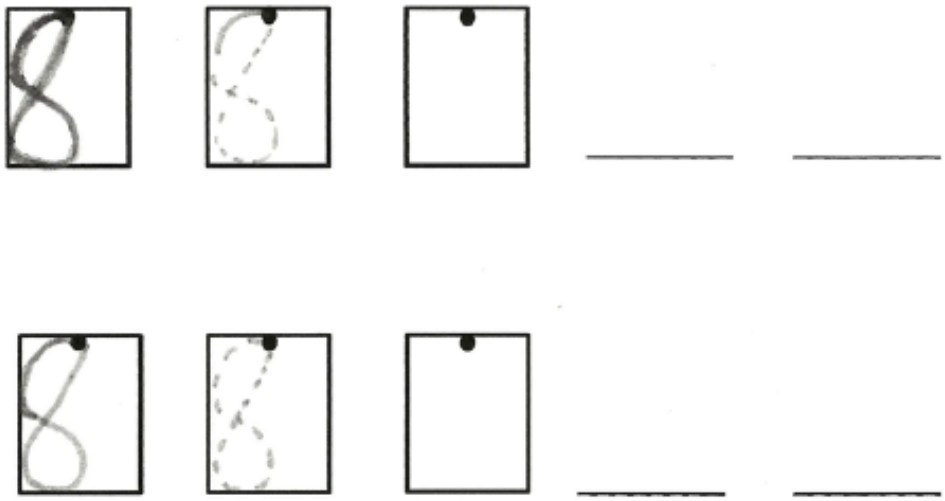

Directions: Trace the number 8 and then write the number 8.

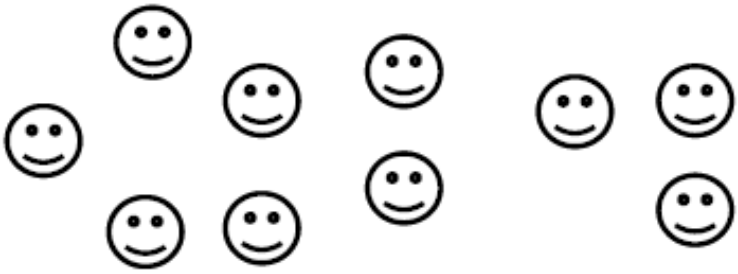

Color 8 happy faces.

Circle a different group of 8 happy faces.

Name_____Week 6 Day 4 Date:_____

BCCS-B SUNY Cortland SUNY Morrisville

Module 1 Lesson 22 Problem Set

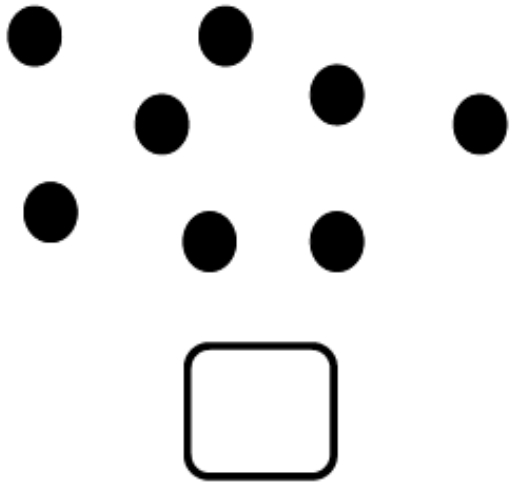

Draw a counting path with a line to show the order in which you counted.

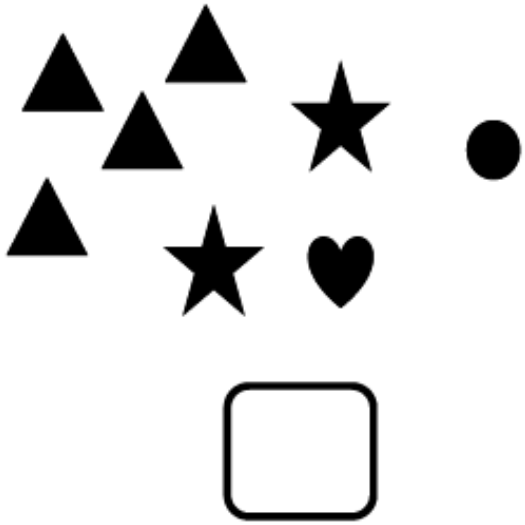

Write the total number in the box. Circle a group of 5 in each set.

Number the circles from 1 to 8.
Color 8 circles.

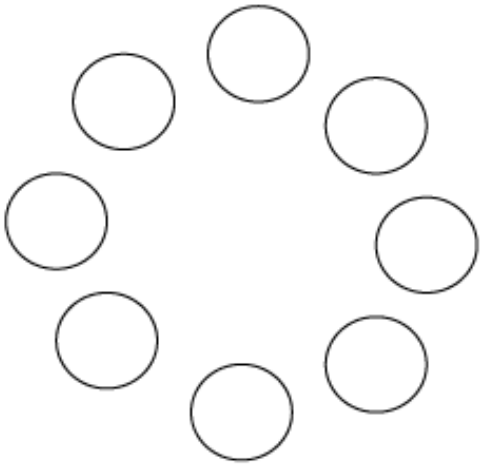

Number the shapes from 1 to 8.

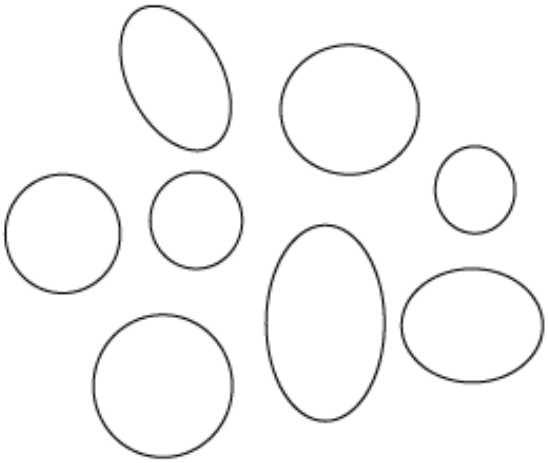

Name_____Week 6 Day 4 Date:_____

BCCS-B SUNY Cortland SUNY Morrisville

Module 1 Lesson 22 Exit Ticket

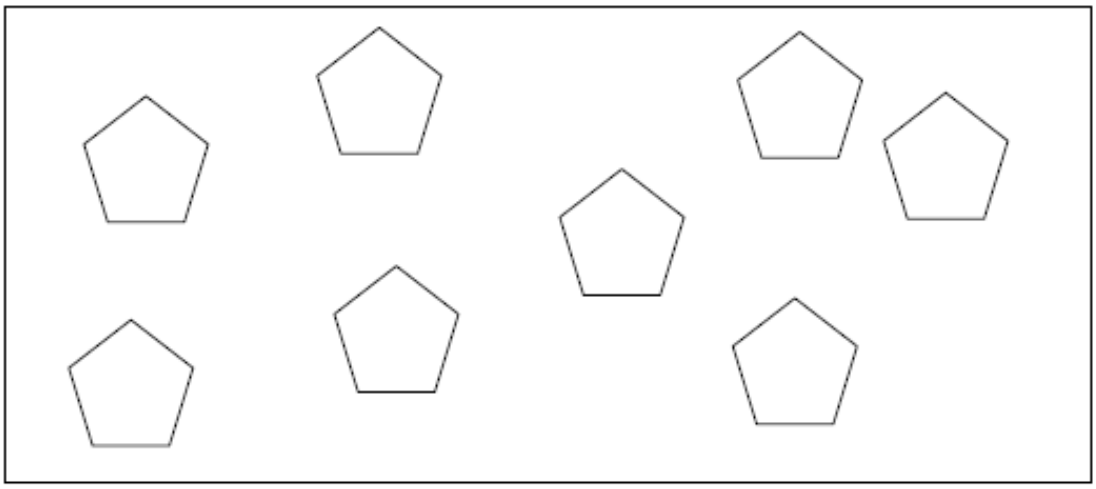

Count. Write the number in the box.
Draw a line to show your counting path.

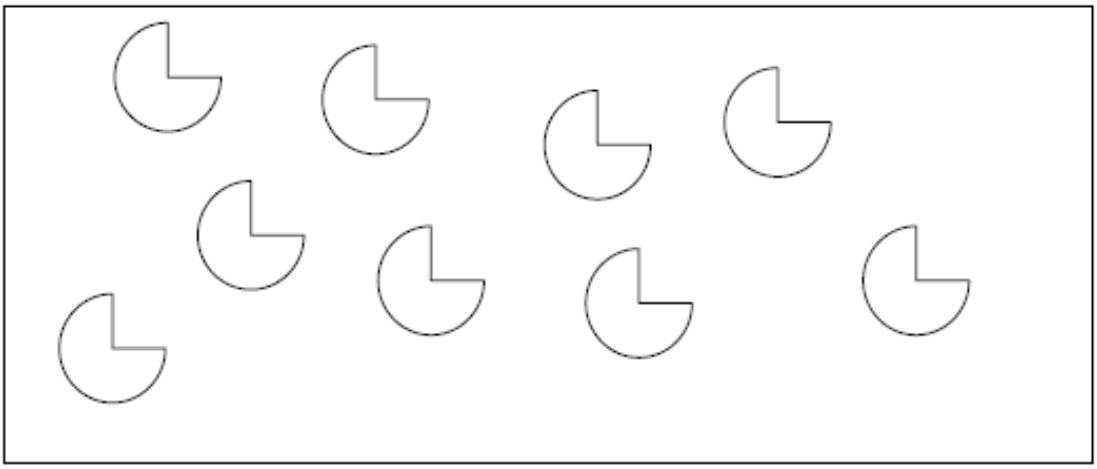

Color 8.

Draw a line to show your counting path.