Name _____

1st Grade Science Remote Learning Packet

Week 11

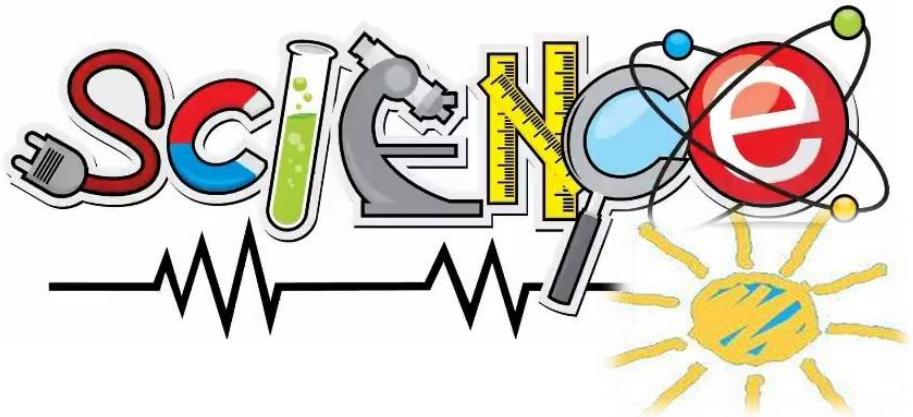

Dear Educator,

My signature is proof that I have reviewed my scholar's work and supported him to the best of my ability to complete all assignments.

_____ _____

(Parent Signature) (Date)

Parents please note that all academic packets are also available on our website at www.brighterchoice.org under the heading "Remote Learning." All academic packet assignments are mandatory and must be completed by all scholars.

Brighter Choice
Charter School for Boys

Day # 1

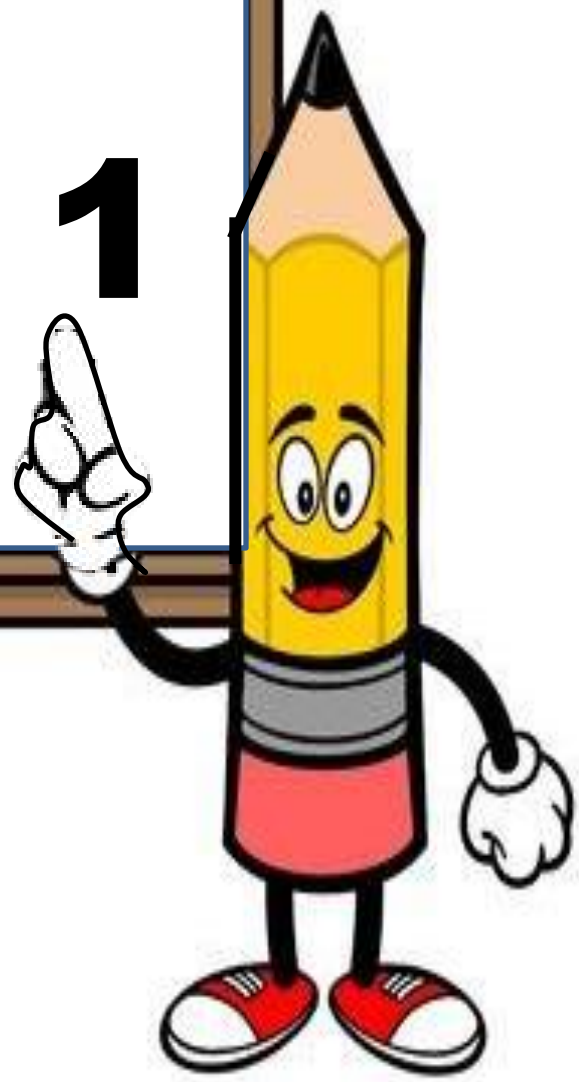

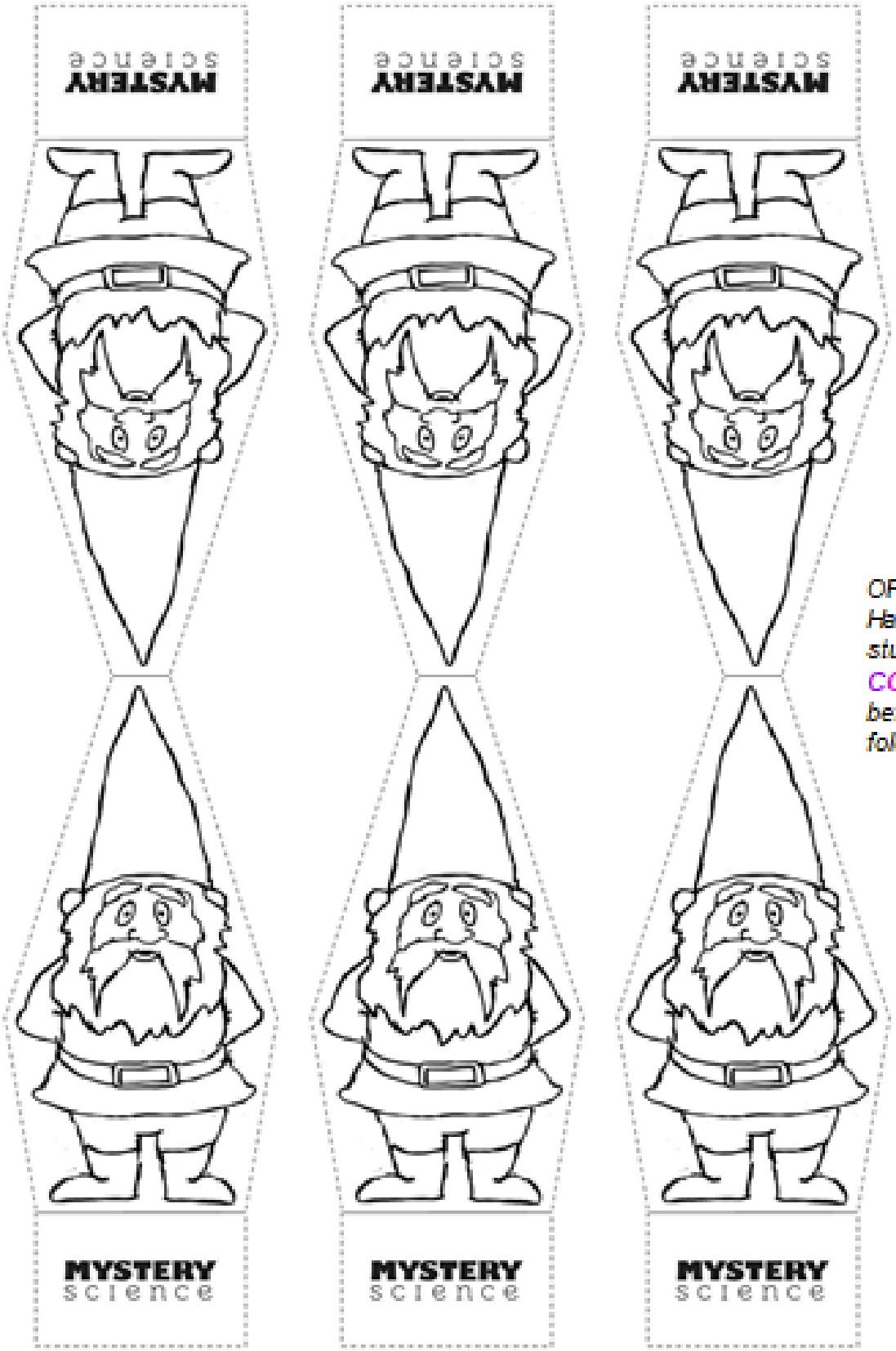

OPTIONAL: Have a few students COLOR these before you fold them up.

Name: _____ Week 11 Day 1 Date: _____

BCCS-B RPI SIENA UNION

Spinning Sky: Exit Ticket 1

1. When light moves, shadows move. Is this statement true or false?
    a. True
    b. False

Brighter Choice
Charter School for Boys

Day # 2

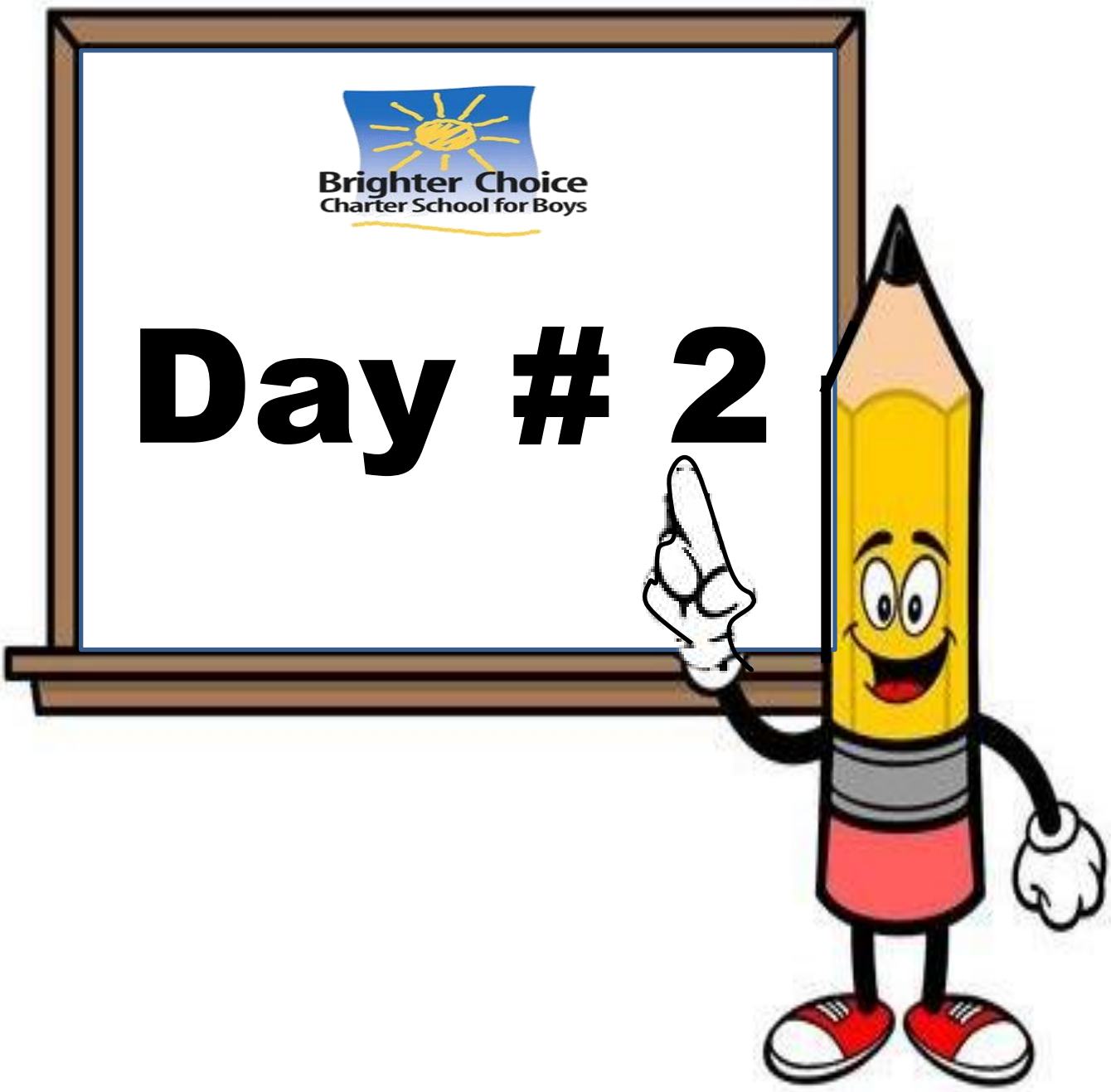

Name: _____ Week 11 Day 2 Date: _____

BCCS-B RPI SIENA UNION

End of Mystery Assessment

1.

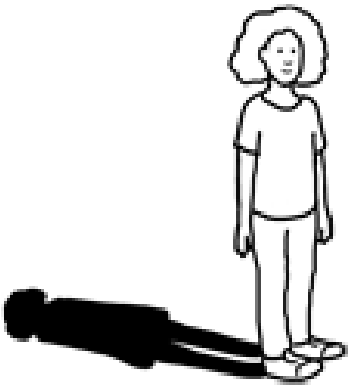

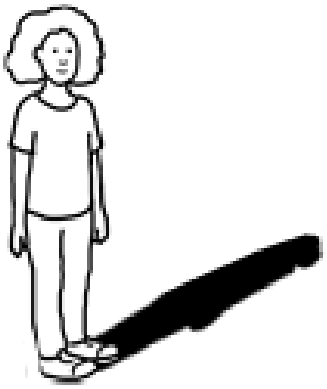

For each picture, look at where the woman's shadow is. Then, draw where the sun is.

Brighter Choice
Charter School for Boys

Day # 3

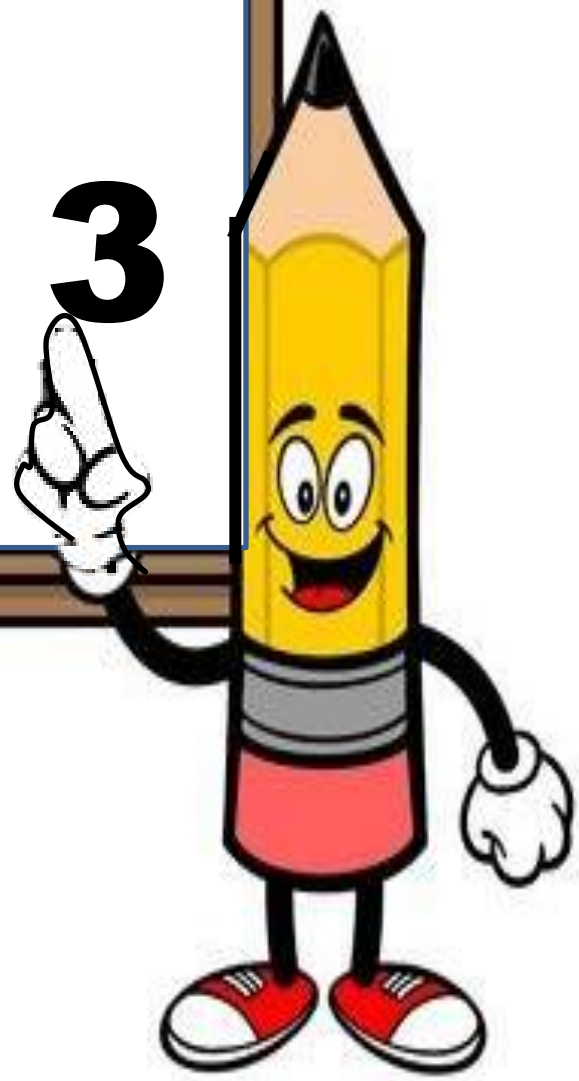

Name: _____ Week 11 Day 3 Date: _____

BCCS-B RPI SIENA UNION

Spinning Sky: Exit Ticket 2

1. What is one thing you learned from the story?

_____

_____

_____

_____

_____

Brighter Choice
Charter School for Boys

Day # 4

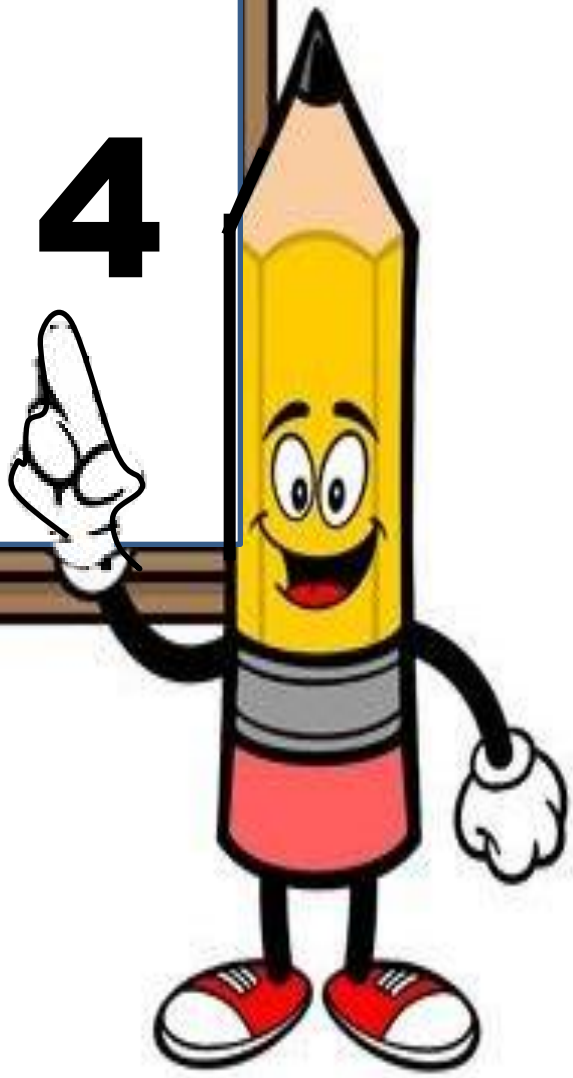

Name: _____ Week 11 Day 4 Date: _____

BCCS-B RPI SIENA UNION

End of Mystery Assessment

1. Match shadows to the time of day you would see them.

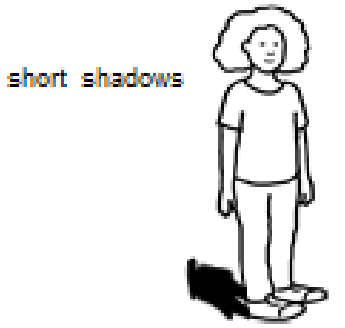

morning or evening

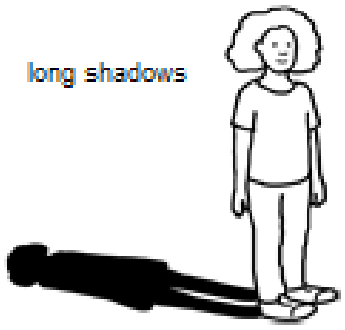

midday

2. Shadows change during the day because...

_____

_____

_____

_____