Name _____

4th Grade Math Remote Learning Packet

Week 9

Dear Educator,

My signature is proof that I have reviewed my scholar's work and supported him to the best of my ability to complete all assignments.

_____ (Parent Signature)

_____ (Date)

Parents please note that all academic are also available on our website at www.brighterchoice.org under the heading "Remote Learning." All academic packet assignments are mandatory and must be completed by all scholars.

Connect while at Home!

Subscribe to my YouTube Channel to catch up with previously taught lessons or refer back to Math concepts if you are to need additional assistance.

Look up by the name of the channel	→	Melissa Lewis

or

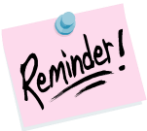

With your cell phone open up the camera and focus on the QR code. It will take you to my YouTube channel!	→	

- Please do not separate either packet.
- Please do not remove any pages from either packet.

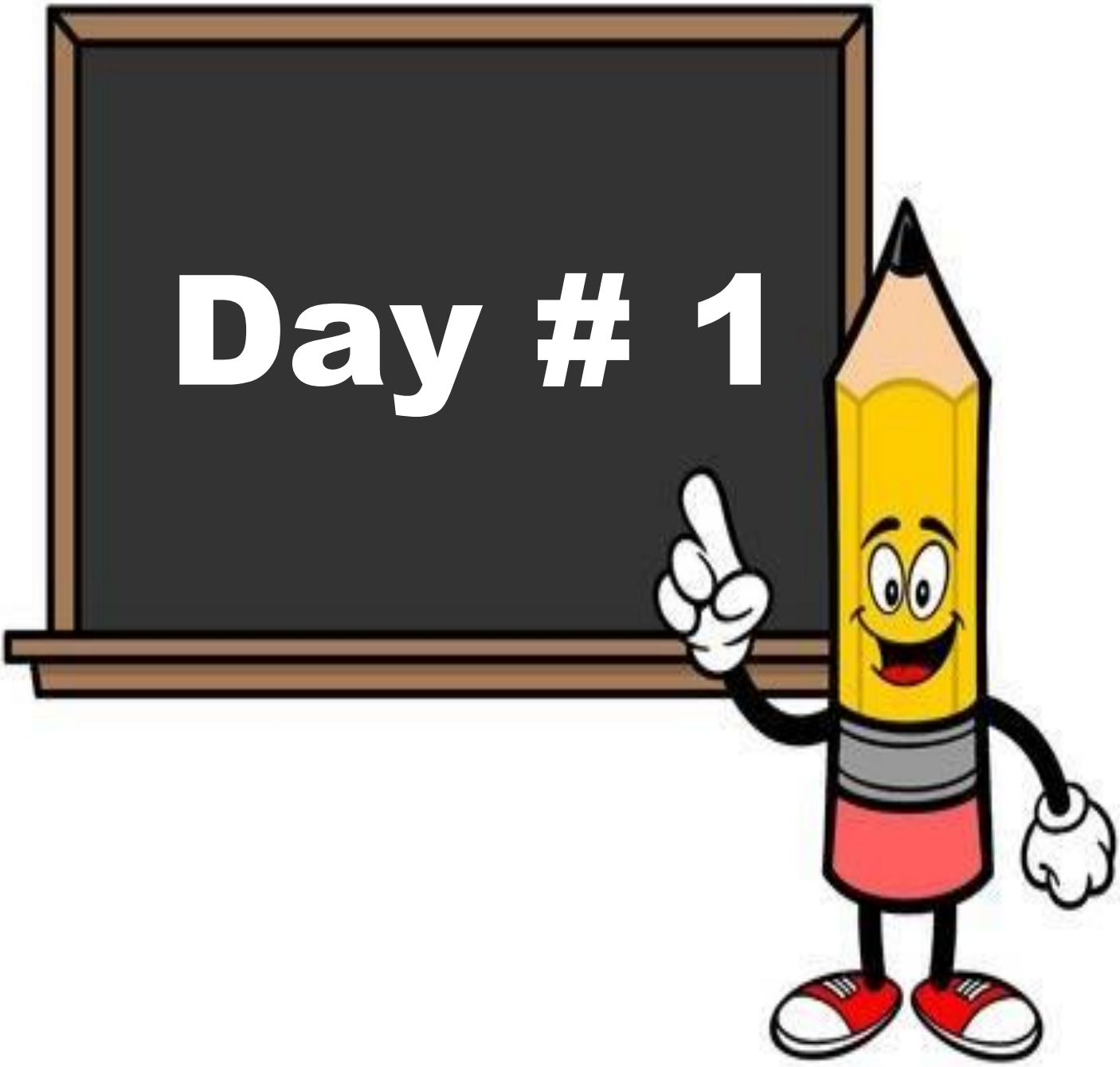
Day # 1

Name: _____ Week 9 Day 1 Date: _____

BCCS-B Howard Morehouse Hampton

LEQ: : How can I use what I know about a standard multiplication algorithm to solve 3-4 digit multiplication problems?

Objective: I can solve 3 or 4 digit by 1 digit multiplication problems using a standard algorithm.

Do Now

The principal wants to buy 8 pencils for every student at her school. If there are 859 students, how many pencils will the principal need to buy? Use CUBES to solve.

C U B E S

Input

In the place value chart below, we are going to create a multiplication problem by representing it with discs. https://www.didax.com/apps/place-value/

On the lines below the chart, write the equation in standard form

Thousands	Hundreds	Tens	Ones

_____

Name: _____ Week 9 Day 1 Date: _____

BCCS-B Howard Morehouse Hampton

Input

Partial Products Method	**Standard Algorithm Method**
1. Multiply the ones 2. Multiply the tens 3. Multiply the hundreds 4. Multiply the thousands 5. If there are larger places, multiply them also. 6. Add all partial-products together	1. Multiply the ones place, regroup if necessary. 2. Multiply the tens place, regroup if necessary. 3. Multiply the hundreds place, regroup if necessary. 4. Multiply the thousands place, regroup if necessary. 5. If there are more places, continue to multiply and regroup until all places have been multiplied.

Problem 1: 5 x 2,374=?

Partial Products	Standard Algorithm

Name: _____ Week 9 Day 1 Date: _____

BCCS-B Howard Morehouse Hampton

Input

Your Turn

Now, using what I just showed you in my example, I want you to solve the following problem using partial products ONLY.

3 x 42= _____

Partial Products	Standard Algorithm

<u>Problem 2:</u> 6 x 3,817=?

Partial Products	Standard Algorithm

Name: _____ Week 9 Day 1 Date: _____

BCCS-B Howard Morehouse Hampton

Input

Your Turn

Now, using what I just showed you in my example, I want you to solve the following problem using partial products and a standard algorithm.

3 x 6,212= _____

Partial Products	Standard Algorithm

Application Problem

There are 365 days in a common year. How many days are in 3 common years? Use CUBES to solve.

C U B E S

Name: _____ Week 9 Day 1 Date: _____

BCCS-B Howard Morehouse Hampton

Exit Ticket

Directions: In the space provided, solve each problem using partial products OR a standard algorithm and then transfer your answers onto the google form in your math classroom.

2,348 × 6

1,679 × 7

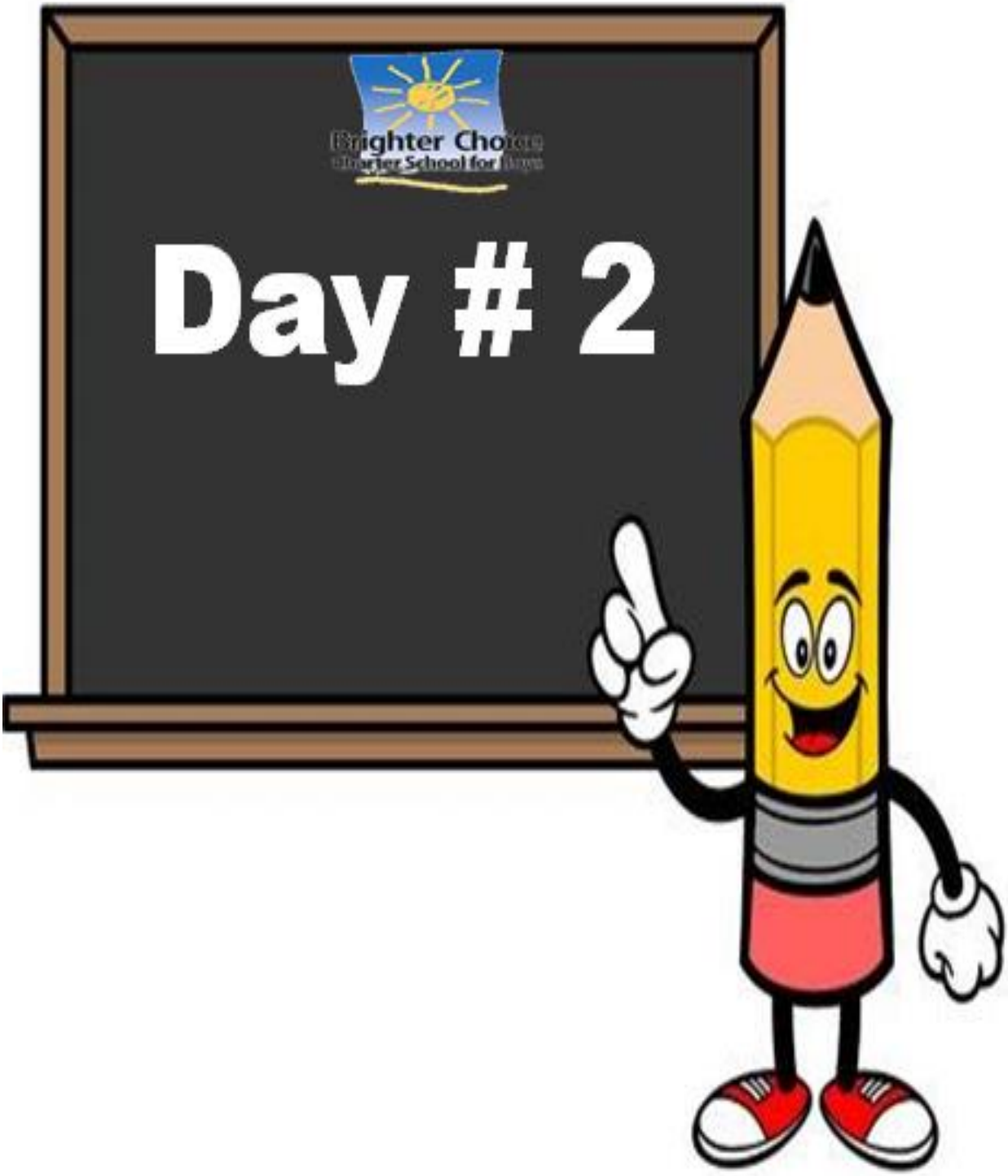

A farmer planted 4 rows of sunflowers. There were 1,205 plants in each row. How many sunflowers did he plant? Use CUBES to solve

Brighter Choices
Charter School for Boys
Day # 2

Name: _____ Week 9 Day 2 Date: _____

BCCS-B Howard Morehouse Hampton

Learning Target: How can I use an area model to show a product of multi-digit multiplication?

Objective: I can use an area model to multiply multi digit numbers.

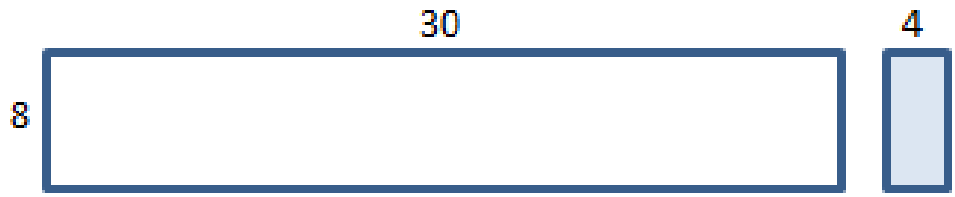

Do Now

Directions: Write an equation for the area of each rectangle. Then, find the sum of the two areas.

Area= _____ x ____= _____ **Area= _____ x ____= _____**

_____ + _____ = _____

Input

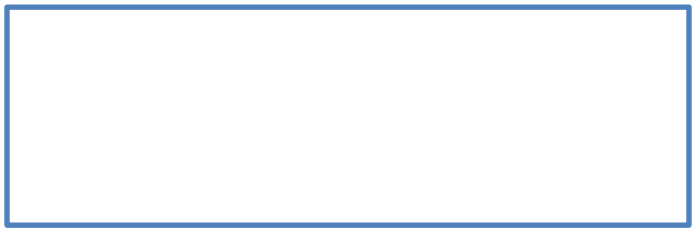

<u>Problem 1:</u> multiply a 3 digit number by a 1 digit number using an area model.

234 x 8= _____

Name: _____ Week 9 Day 2 Date: _____

BCCS-B Howard Morehouse Hampton

Input

<u>Problem 2:</u> Multiply a 3 digit number by a 1 digit number using an area model and connecting it to a standard algorithm.

<u>Standard Algorithm</u>

<u>Problem 3:</u> A cafeteria makes 4,408 lunches each day. How many lunches are made Monday through Friday? Solve using an area model and CUBES.

C

U

B

E

S

Name: _____ Week 9 Day 2 Date: _____

BCCS-B Howard Morehouse Hampton

CFU

Solve the following expressions using the standard algorithm and an area model.

Standard Algorithm 425 x 4	Area model

Standard Algorithm 534 x 7	Area model

Name: _____ Week 9 Day 2 Date: _____

BCCS-B Howard Morehouse Hampton

CFU

Standard Algorithm 209 x 8	Area model

Application Problem

Cayla's school has 258 students. Janet's school has 3 times as many students as Cayla's. How many students are in Janet's school? Solve using CUBES.

C
U
B
E
S

Name: _____ Week 9 Day 2 Date: _____

BCCS-B Howard Morehouse Hampton

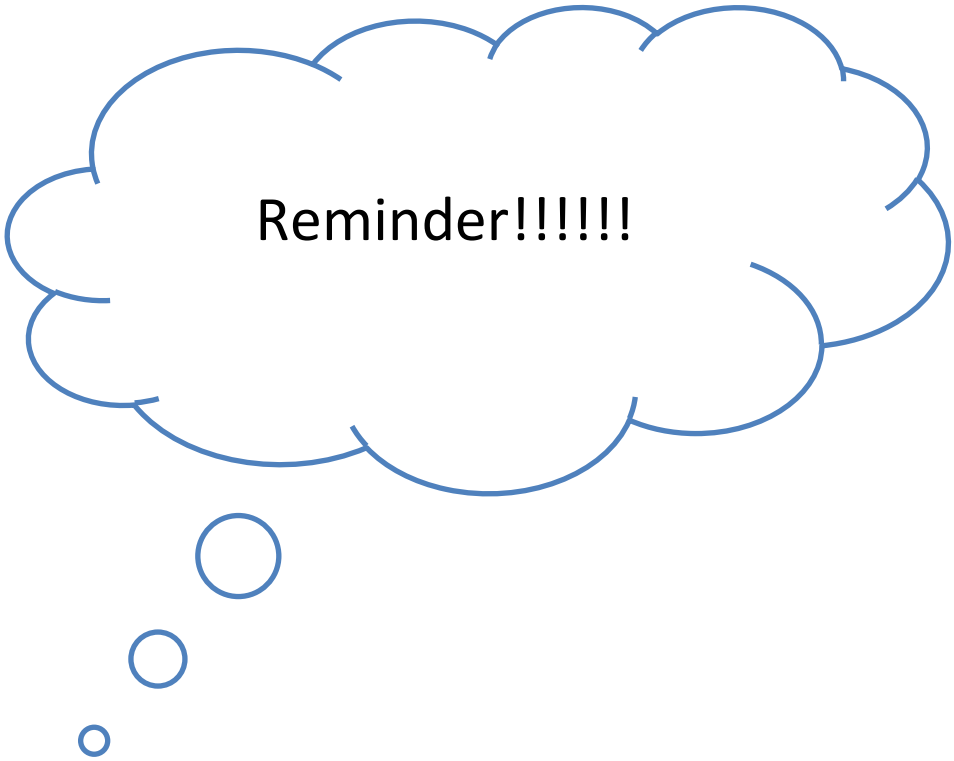

Exit Ticket

The monthly school newspaper is 9 pages long. Mrs. Smith needs to print 675 copies. What will be the total number of pages printed? Use CUBES to solve

C
U
B
E
S

Solve using any method that you have been taught:

2,809 × 4

This week you have your Math IA. You will be in school on Wednesday and Thursday to take your assessment so there will NOT be a zoom class on these days.

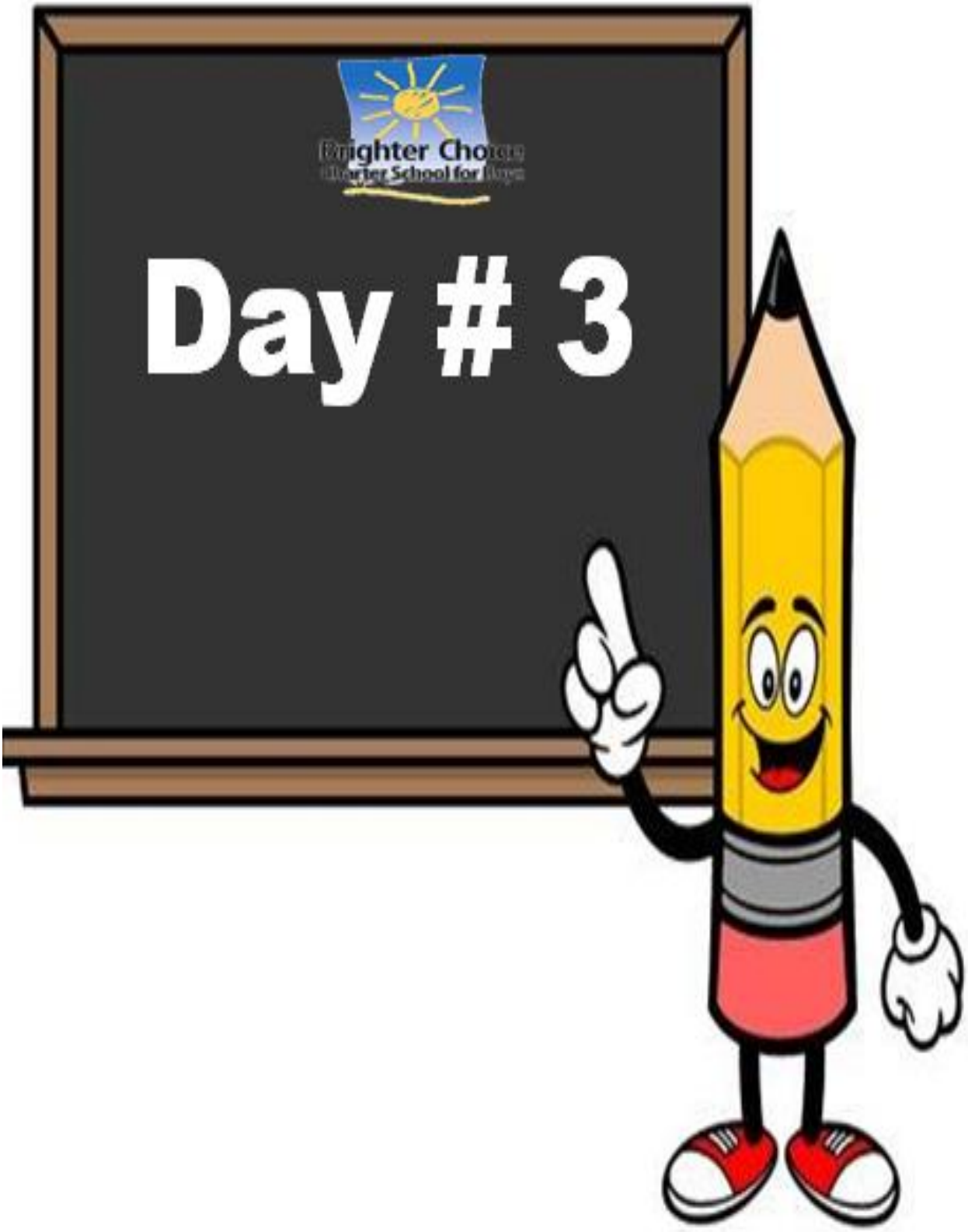
Brighter Choices
Charter School for Boys
Day # 3

Name: _____ Week 9 Day 3 Date: _____

BCCS-B Howard Morehouse Hampton

<u>Learning Target:</u> How can I recognize a 2 step word problem?

<u>Objective:</u> I can use CUBES to help me model and solve a 2 step word problem

Do Now

Solve 487 x 3 using an area model and standard algorithm.

Area model	Standard algorithm

Input

Today we are going to work on recognizing the difference between a 2 step word problem and a single step word problem. On the next page, there are 2 different problems and one is a 2 step problem. I would like you to choose which you believe is a 2 step problem by circling Problem A or Problem B and then explain why you chose that problem on the lines.

Name: _____ Week 9 Day 3 Date: _____

BCCS-B Howard Morehouse Hampton

Input

Problem A:

The Turner family uses 548 liters of water per day. The Hill family uses 3 times as much water per day. How much water does the Hill family use per week?

Problem B:

The Turner family uses 548 liters of water per day. How many liters of water do they use in a week?

I chose problem _____ because _____

_____

_____

<u>Problem 1:</u>

The Turner family uses 548 liters of water per day. The Hill family uses 3 times as much water per day. How much water does the Hill family use per week? Use CUBES to solve

C
U
B
E
S

Name: _____ Week 9 Day 3 Date: _____

BCCS-B Howard Morehouse Hampton

Input

Now I want you to try a problem that is similar to the one that we just solved together.

Sam and his family were taking a trip across the country. On the first day they drove 289 miles. On the next day the family drove 3 times as much as much as they did on the first day. How many miles did Sam and his family drive in the first two days in all? Use CUBES to solve.

C
U
B
E
S

<u>Problem 2:</u>

The table shows the cost of party favors. Each party guest receives a bag with 1 balloon, 1 lollipop, and 1 bracelet. What is the total cost for 9 guests? Use CUBES to solve.

Item	Cost
1 balloon	26¢
1 lollipop	14¢
1 bracelet	33¢

Name: _____ Week 9 Day 3 Date: _____

BCCS-B Howard Morehouse Hampton

Input

Now I want you to try a problem that is similar to the one that we just solved together.

Jaime and her 2 friends went to the store after school for some snacks. They each bought one of each of the items from the chart below.

Item	cost
Bag of chips	32 cents
Lollipop	17 cents
juice	85 cents

How much money did the 3 girls spend in all at the store? Use CUBES to solve.

C
U
B
E
S

Name: _____ Week 9 Day 3 Date: _____

BCCS-B Howard Morehouse Hampton

Exit Ticket

Jennifer has 256 beads. Stella has 3 times as many beads as Jennifer. Tiah has 104 more beads than Stella. How many beads does Tiah have? Use CUBES to solve.

Name _____

4th Grade Math Remote Learning Packet

Week 10

Dear Educator,

My signature is proof that I have reviewed my scholar's work and supported him to the best of my ability to complete all assignments.

_____ (Parent Signature)

_____ (Date)

Parents please note that all academic are also available on our website at www.brighterchoice.org under the heading "Remote Learning." All academic packet assignments are mandatory and must be completed by all scholars.

Connect while at Home!

Subscribe to my YouTube Channel to catch up with previously taught lessons or refer back to Math concepts if you are to need additional assistance.

Look up by the name of the channel	→	Melissa Lewis

or

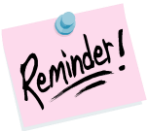

With your cell phone open up the camera and focus on the QR code. It will take you to my YouTube channel!	→	

- Please do not separate either packet.
- Please do not remove any pages from either packet.

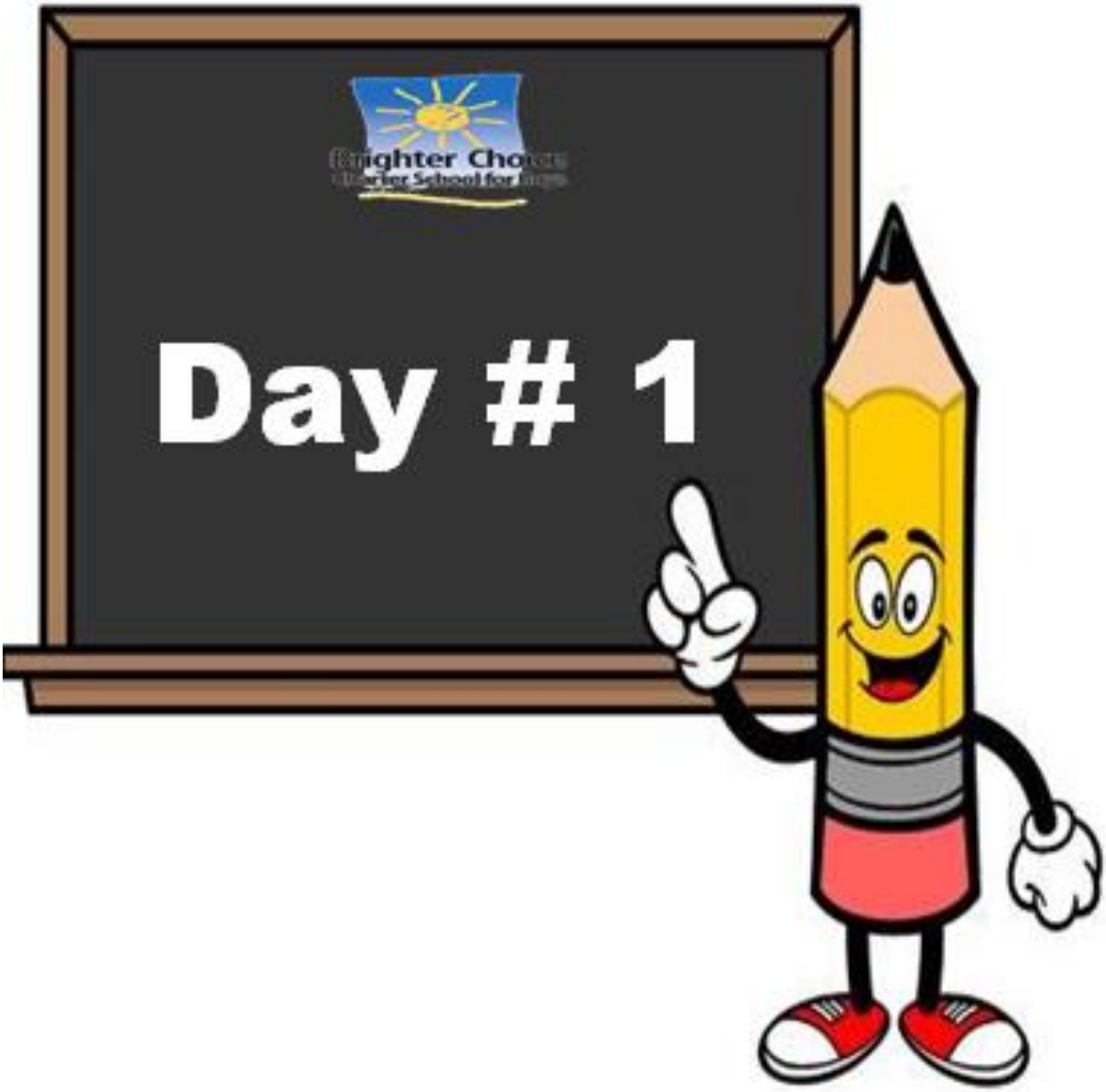
Day # 1

Name: _____ Week 10 Day 1 Date: _____

BCCS-B Howard Morehouse Hampton

Learning Target: How can I use patterns and rules to help make multiplying by 10, 100 and 1000 easier?

Objective: I can recognize patterns when multiplying by multiples of 10, 100 and 1000 by single digit numbers.

Do Now

Complete the following:

3 x 2=_____

3 x 20= _____

3 x 200= _____

30 x 2= _____

2 x 3,000= _____

Input

<u>Problem 1:</u> Use place value disks to represent multiplication patterns.

2 ones × 4

Thousands	Hundreds	Tens	Ones

Name: _____ Week 10 Day 1 Date: _____

BCCS-B Howard Morehouse Hampton

Input

2 tens × 4

Thousands	Hundreds	Tens	Ones

2 hundreds × 4

Thousands	Hundreds	Tens	Ones

2 thousands × 4

Thousands	Hundreds	Tens	Ones

Name: _____ Week 10 Day 1 Date: _____

BCCS-B Howard Morehouse Hampton

Input

Now, I want you to try to do what we just did together but this time independently. In the charts below I want you to model each problem with discs just as we did before.

3 ones x 3

Thousands	Hundreds	Tens	Ones

3 tens x 3

Thousands	Hundreds	Tens	Ones

3 hundreds x 3

Thousands	Hundreds	Tens	Ones

Name: _____ Week 10 Day 1 Date: _____

BCCS-B Howard Morehouse Hampton

Input

3 thousands x 3

Thousands	Hundreds	Tens	Ones

<u>Problem 2:</u>

Numerically represent single-digit numbers times a multiple of 10.

8 × 2 = _____

8 × 20= _____

8 × 200= _____

8 × 2,000= _____

What are some patterns that you notice? _____

_____

Now, you try!

Numerically represent single-digit numbers times a multiple of 10.

4 x 3= _____ 4 x 3,000= _____

4 x 30= _____

4 x 300= _____

Name: _____ Week 10 Day 1 Date: _____

BCCS-B Howard Morehouse Hampton

Input

Problem 3:

1. Francisco played a video game and earned 60 points for every coin he collected. He collected 7 coins. How many points did he earn for the coins that he collected?

2. Francisco also earned 200 points for every level he completed in the game. He completed 7 levels. How many points did he earn for the levels that he completed?

3. What was the total number of points that Francisco earned?

Name: _____ Week 10 Day 1 Date: _____

BCCS-B Howard Morehouse Hampton

Application Problem

1. John mowed lawns in his neighborhood and earned 80 cents for every lawn he mowed. He mowed 7 lawns. How much did he earn for mowing lawns?

2. John also earned 300 cents for every driveway he shovel during the winter. He shoveled 5 driveways. How much did he earn for shoveling in the winter?

3. How much did John earn in all for mowing and shoveling?

Name: _____ Week 10 Day 1 Date: _____

BCCS-B Howard Morehouse Hampton

Exit Ticket

Bonnie worked for 7 hours each day for 30 days. How many hours did she work altogether? Use Cubes to solve.

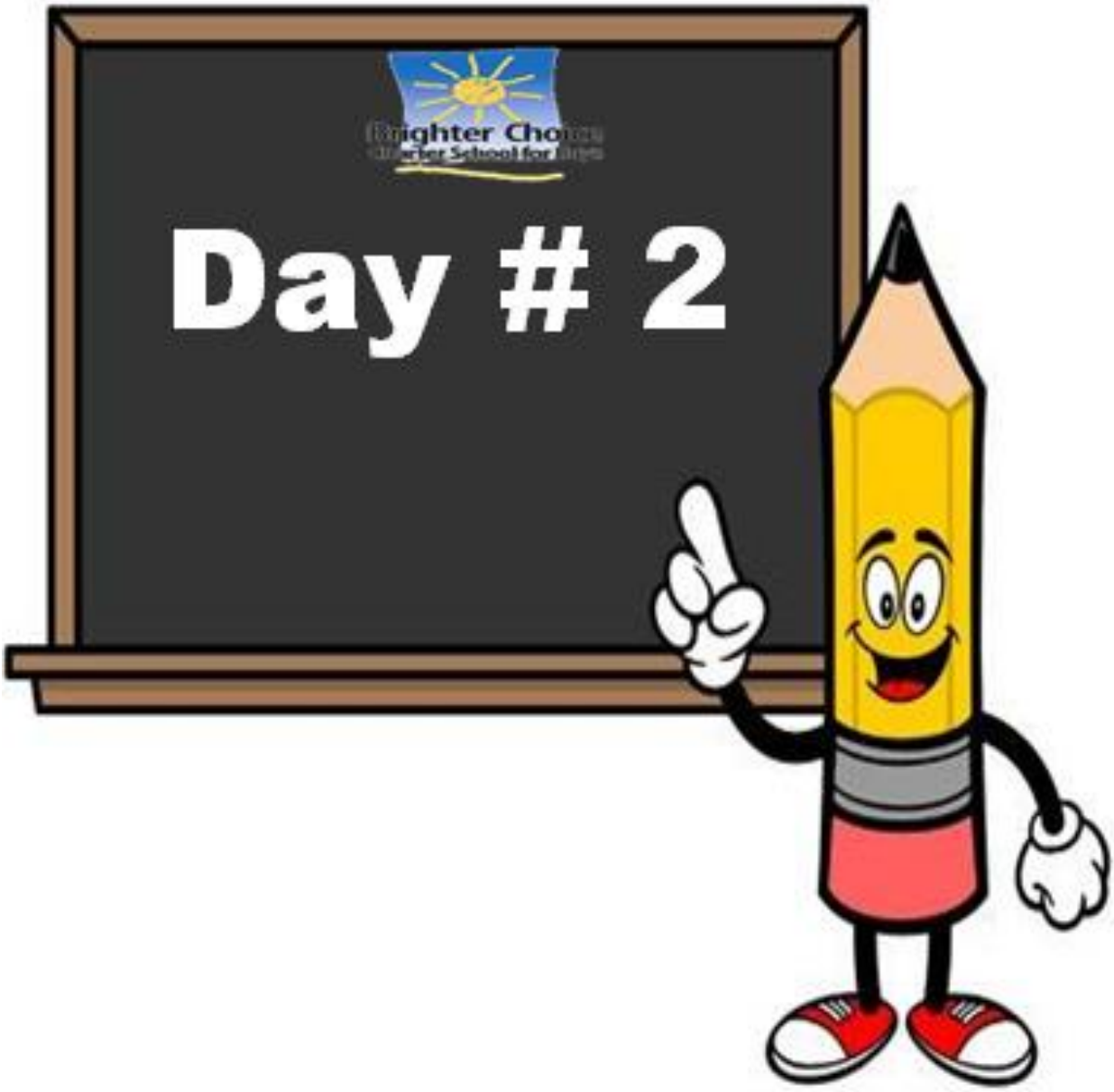

c. 6×400	d. 2×900
g. 500×6	h. $8 \times 5{,}000$

Day # 2

Name: _____ Week 10 Day 2 Date: _____

BCCS-B Howard Morehouse Hampton

Learning Target: How can I use patterns and rules to help make multiplying by 10, 100 and 1000 easier?

Objective: I can multiply 2-digit multiples of 10 by 2-digit multiples of 10 using an area model.

Do Now

There are 400 children at Park Elementary School. Park High School has 4 times as many students. How many students in all attend both schools? Use CUBES to solve.

Input

Look at the problem and answer I have below:

6 x 500=300

What did I do wrong? Why did I not use the zero rule correctly, explain.

_____

_____

_____

Name: _____ Week 10 Day 2 Date: _____

BCCS-B Howard Morehouse Hampton

Input

<u>Problem 1:</u> multiply a 2 digit multiple of 10 by a 2 digit multiple of 10

30 x 20

How many zeros? _____

If we drop both of the zeros we have the basic fact 3 x 2.

3 x 2 = _____

If we bring those 2 zeros back we get _____

So 30 x 20 = _____

This shows us that no matter where the zeros are in the number we can still apply the zero rule to solve.

<u>You try:</u>

40 x 20

How many zeros? _____

The basic fact we have now is _____

If we bring both zeros back our answer is _____

So 40 x 20 = _____

Name: _____ Week 10 Day 2 Date: _____

BCCS-B Howard Morehouse Hampton

Input

<u>Problem 2:</u> Create an area model to represent the multiplication of a two-digit multiple of 10 by a two-digit multiple of 10.

40 x 20

Draw a rectangle with a side length of 40 and a width of 20.

How many tens are in 40? _____ tens

How many tens are in 20? _____ tens

Now, break apart our rectangle on the number of tens in each number.

<u>You Try:</u>

30 x 20

Draw a rectangle with a side length of 30 and a width of 20.

How many tens are in 30? _____ tens

How many tens are in 20? _____ tens

Now, break apart our rectangle on the number of tens in each number.

Name: _____ Week 10 Day 2 Date: _____

BCCS-B Howard Morehouse Hampton

Input

Problem 3: Use an area model to represent the multiplication of a two-digit multiple of 10 by a two-digit multiple of 10.

50 x 40

Rewrite the problem in units but solve in standard form.

<u>You Try:</u>

Use an area model to represent the multiplication of a two-digit multiple of 10 by a two-digit multiple of 10.

30 x 60

Rewrite the problem in units but solve in standard form.

Application Problem

One ticket to the symphony costs $50. How much money is collected if 80 tickets are sold? Use CUBES to solve.

Name: _____ Week 10 Day 2 Date: _____

BCCS-B Howard Morehouse Hampton

Exit Ticket

Draw an area model to represent 20 × 30

2 tens x 3 tens

Every night, Eloise reads 40 pages. How many total pages does she read at night during the 30 days of November?

Brighter Choice
Charter School for Boys

Day # 3

Thanksgiving Break

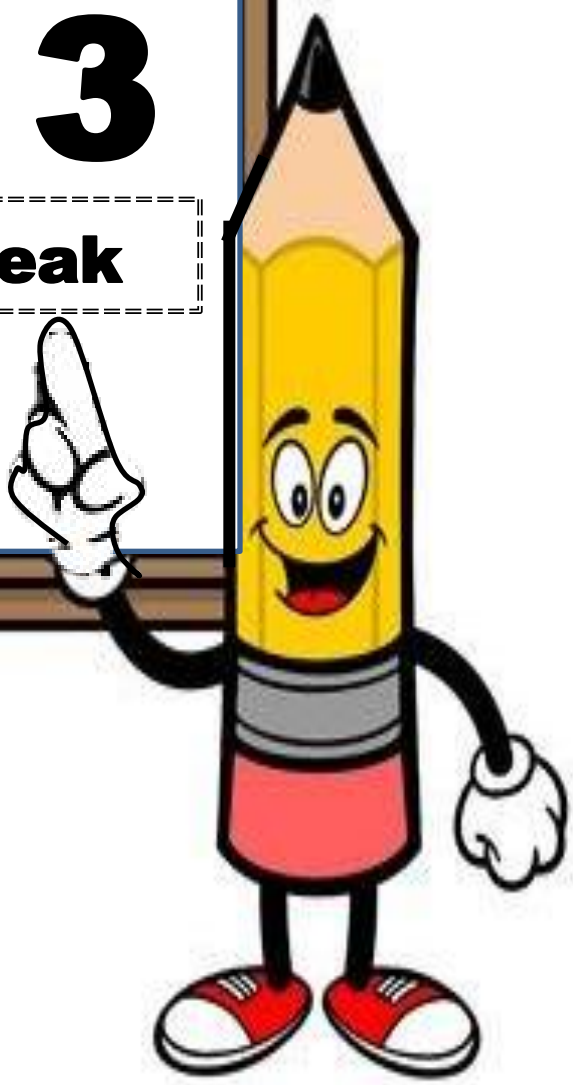

Name: _____ Week 10 Day 3 Date: _____

BCCS-B Howard Morehouse Hampton

Subtraction Review

a. $\begin{array}{r} 507 \\ -\ 294 \\ \hline \end{array}$

b. $\begin{array}{r} 483 \\ -\ 127 \\ \hline \end{array}$

c. $\begin{array}{r} 920 \\ -\ 50 \\ \hline \end{array}$

d. $\begin{array}{r} 378 \\ -\ 259 \\ \hline \end{array}$

e. $\begin{array}{r} 517 \\ -\ 108 \\ \hline \end{array}$

f. $\begin{array}{r} 837 \\ -\ 47 \\ \hline \end{array}$

Liz works at a pet store. She put 238 bags of cat food on the shelf. Customers bought 142 bags. How many bags were left?

Use CUBES to solve in the space below.

Brighter Choice
Charter School for Boys

Day # 4

Thanksgiving Break

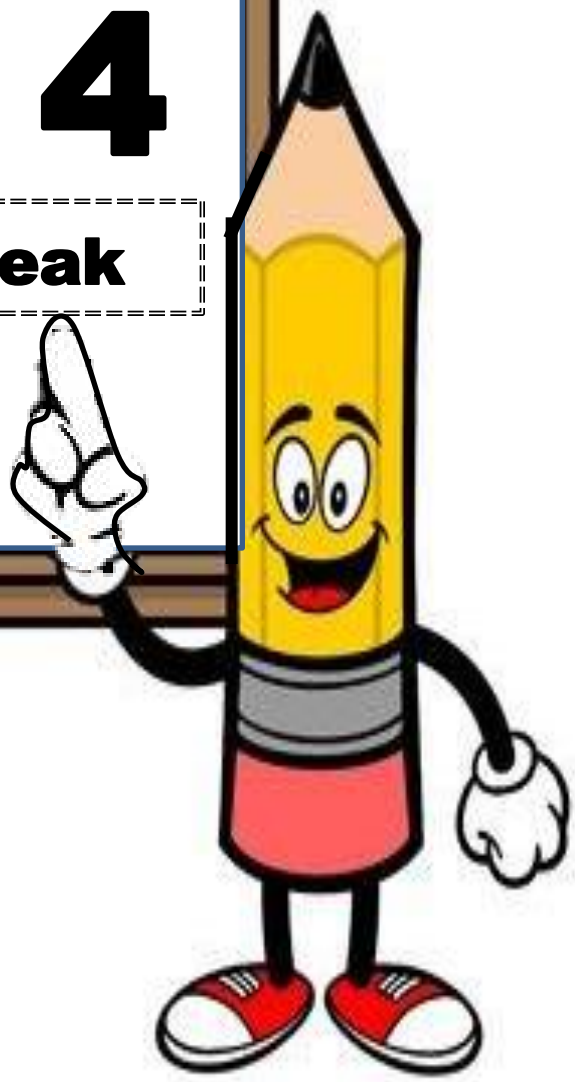

Name: _____ Week 10 Day 4 Date: _____

BCCS-B Howard Morehouse Hampton

Addition Review

443 + 567	781 + 531	523 + 445	899 + 243

326 + 427	765 + 876	555 + 893	982 + 816

Brighter Choice
Charter School for Boys

Day # 5

Thanksgiving Break

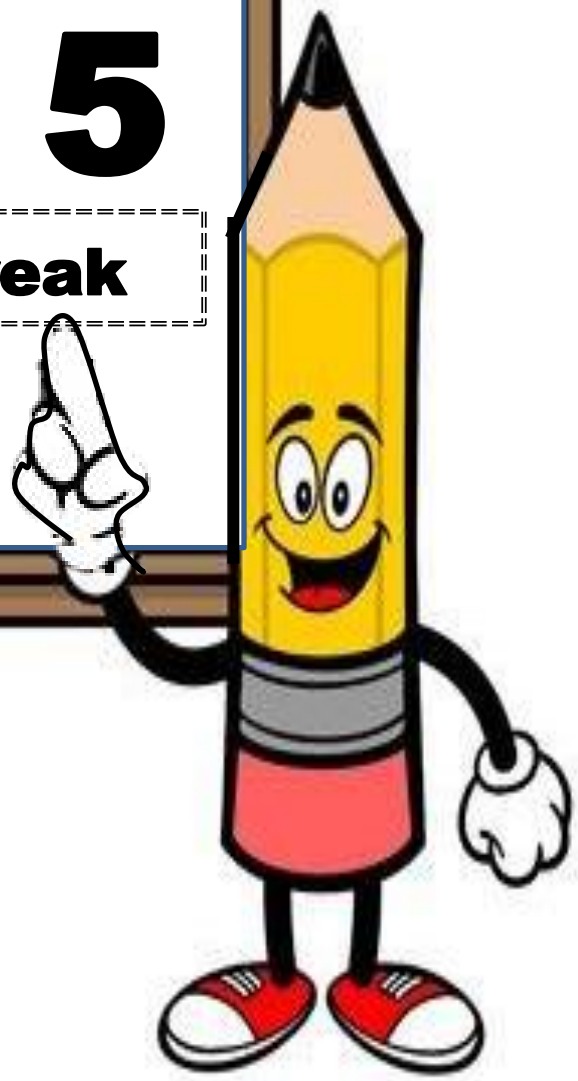

Name: _____ Week 10 Day 5 Date: _____

BCCS-B Howard Morehouse Hampton

Comparing Numbers Review

1. Circle the greater number in each pair below and explain why the number you circled is greater.

678, 234

_____ is greater because _____

_____

407, 470

_____ is greater because _____

_____

2. On each line write either greater than, less than or equal to.

252 _____ 162

989 _____ 998

700 + 30 + 2 _____ 732

456 _____ four hundred fifty-six

2,000 + 300 + 40 + 4 _____ 2,000 + 300 + 4