Name _____

9

Kindergarten Math Remote Learning Packet

Week 9

Dear Educator,

My signature is proof that I have reviewed my scholar's work and supported him to the best of my ability to complete all assignments.

_____ (Parent Signature)

_____ (Date)

Parents please note that all academic packets are also available on our website at www.brighterchoice.org under the heading "Remote Learning." All academic packet assignments are mandatory and must be completed by all scholars.

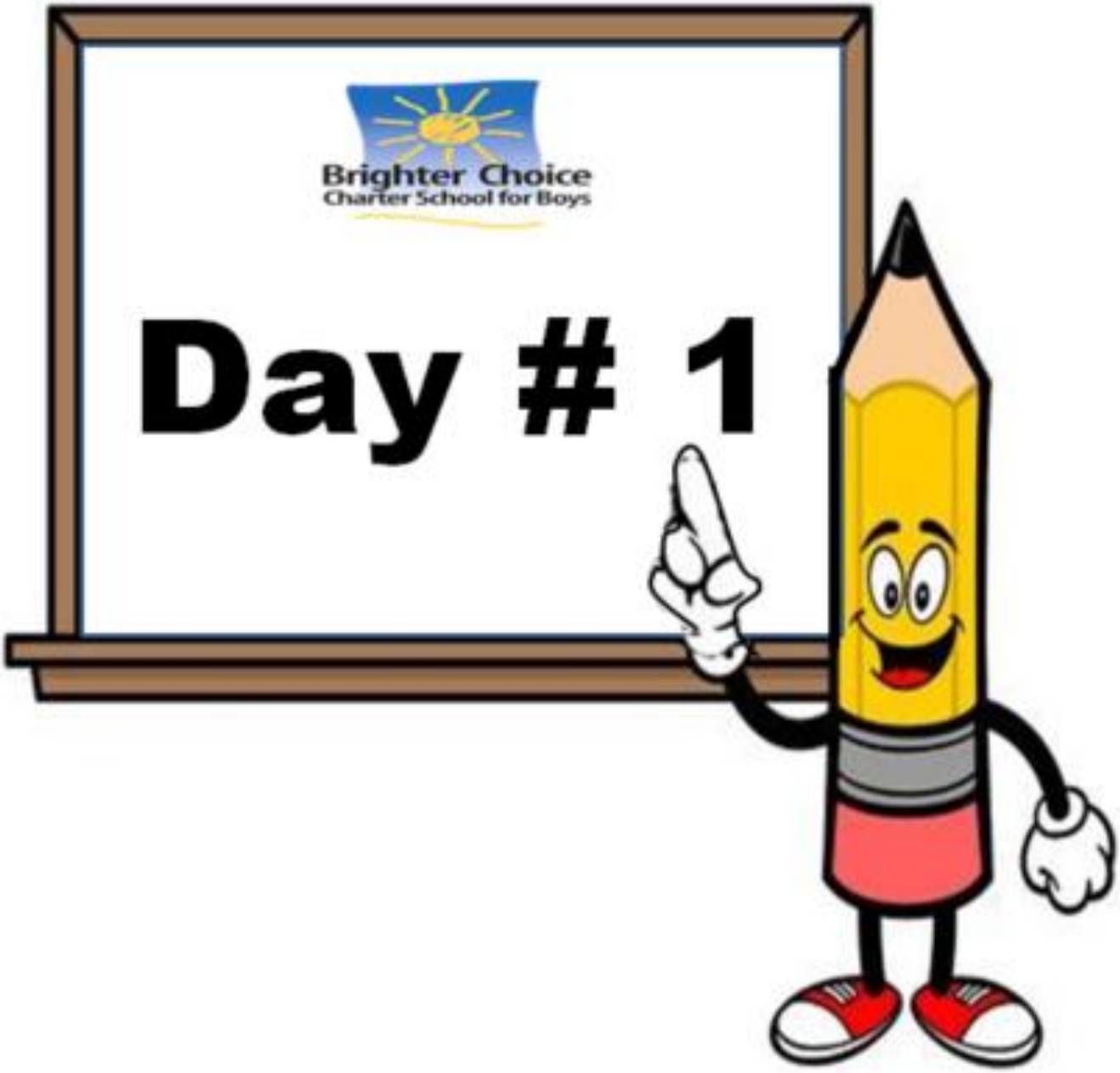
Brighter Choice
Charter School for Boys
Day # 1

Name_____ Week 9 Day 1 Date:_____

BCCS-B SUNY Cortland SUNY Morrisville

Module 1 Lesson 30 Problem Set

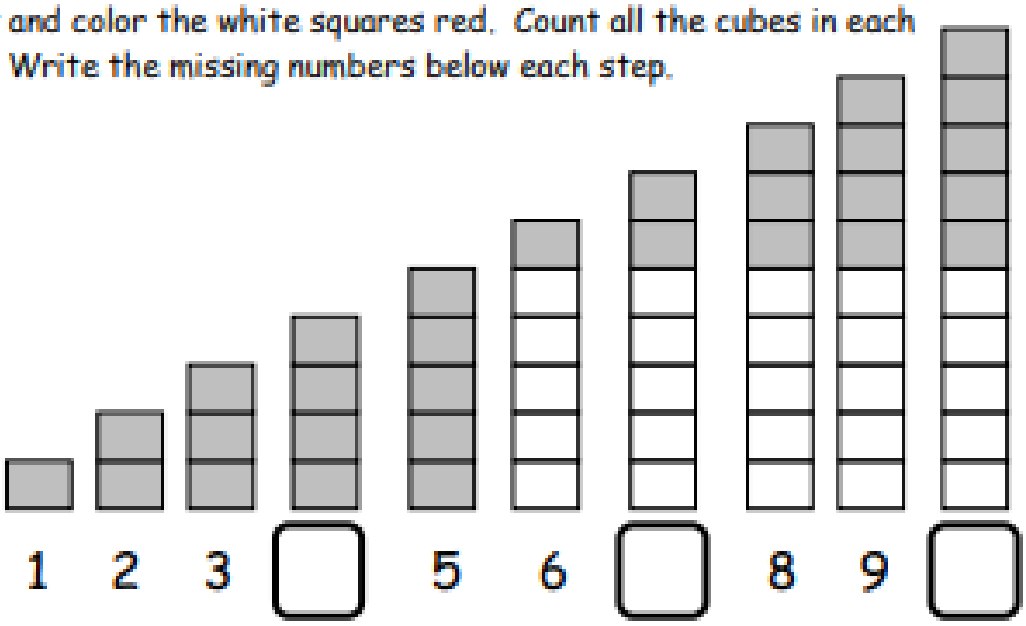

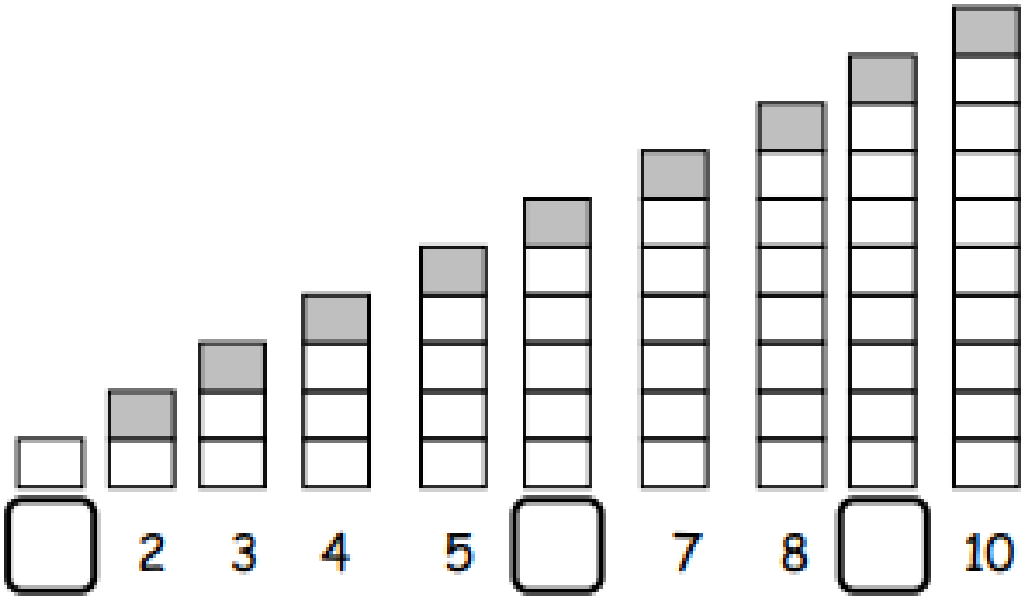

Count and color the white squares red. Count all the cubes in each step. Write the missing numbers below each step.

Name_____ Week 9 Day 1 Date:_____

BCCS-B SUNY Cortland SUNY Morrisville

Module 1 Lesson 30 Exit Ticket

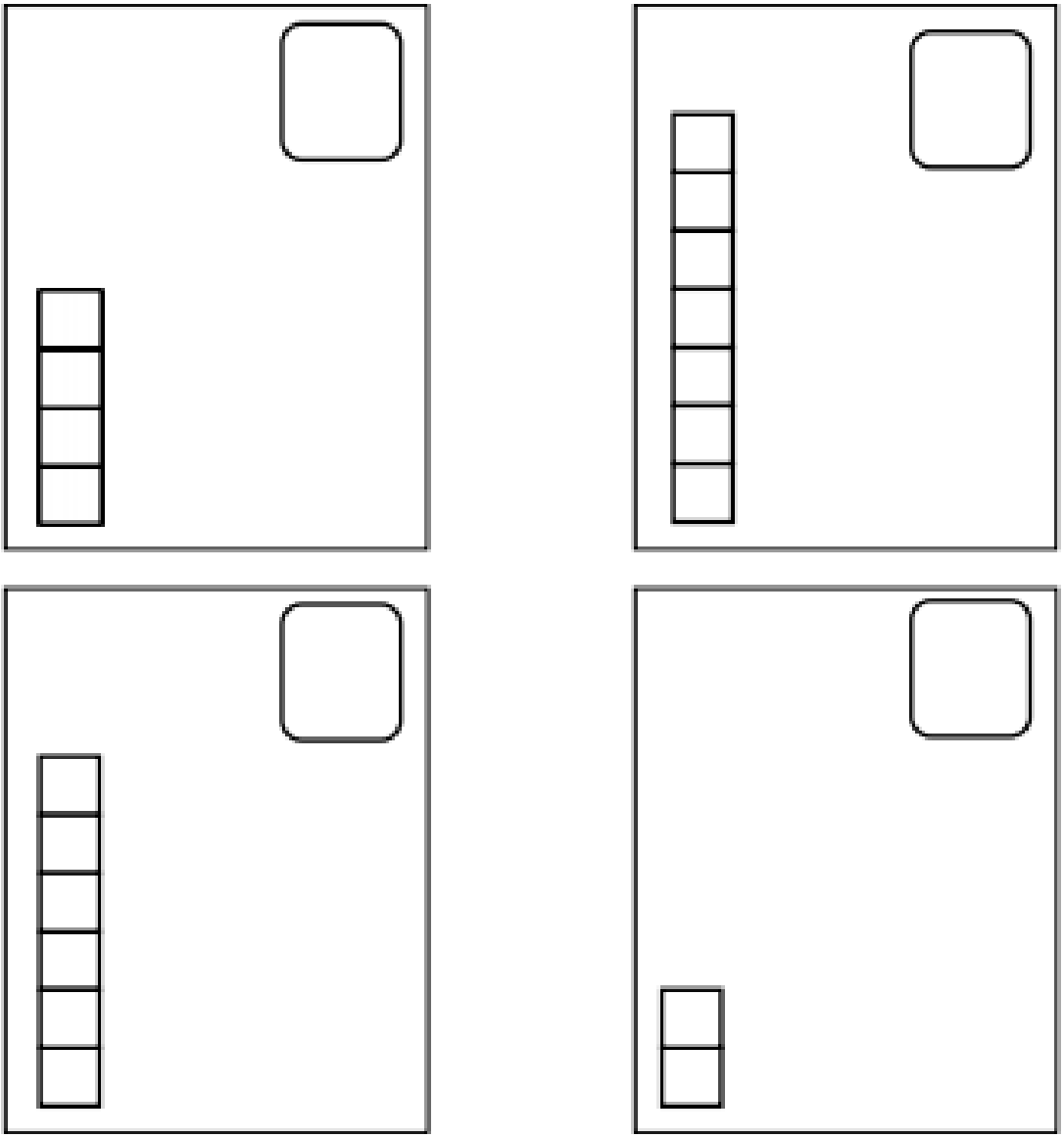

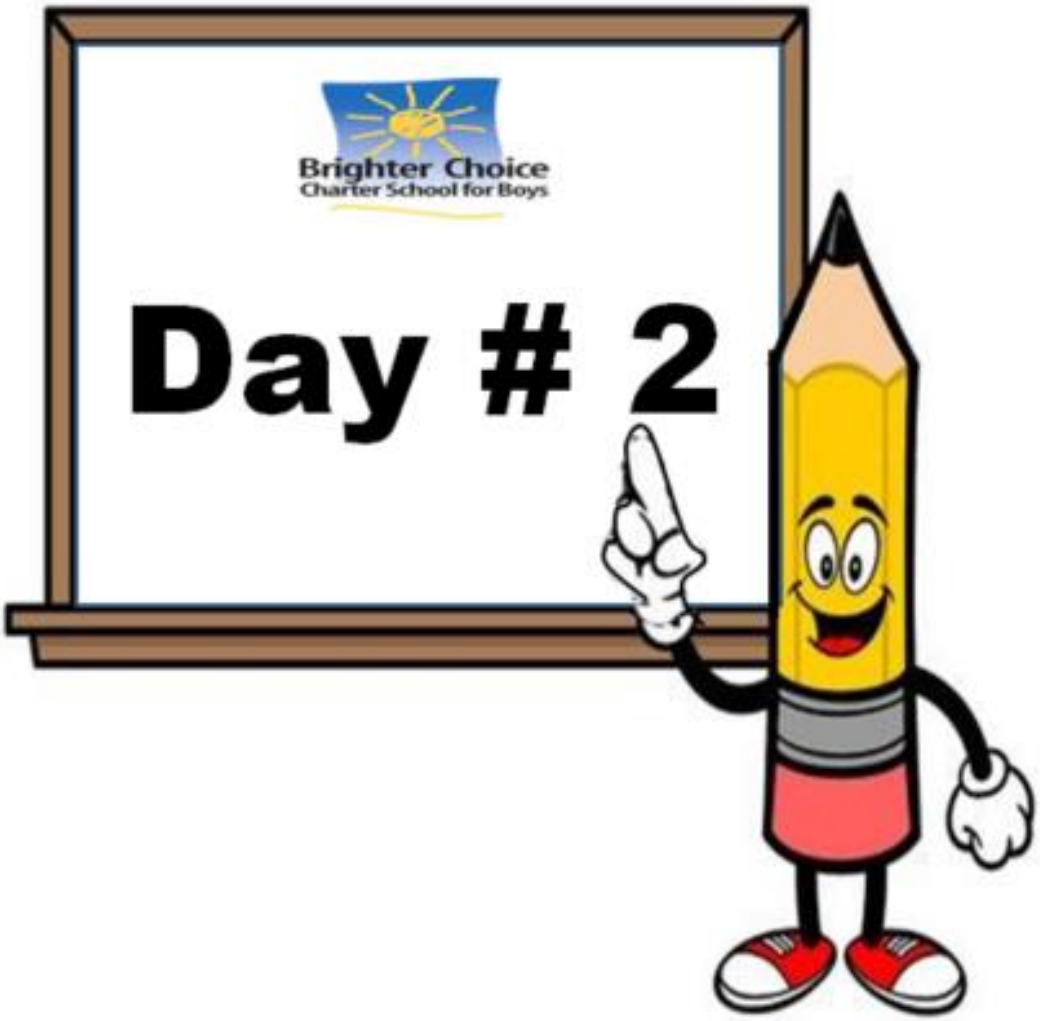

Draw a stair that shows 1 more, and write the new number in the box.

Brighter Choice
Charter School for Boys
Day # 2

Name_____ Week 9 Day 2 Date:_____

BCCS-B SUNY Cortland SUNY Morrisville

Module 1 Lesson 31 Practice Sheet

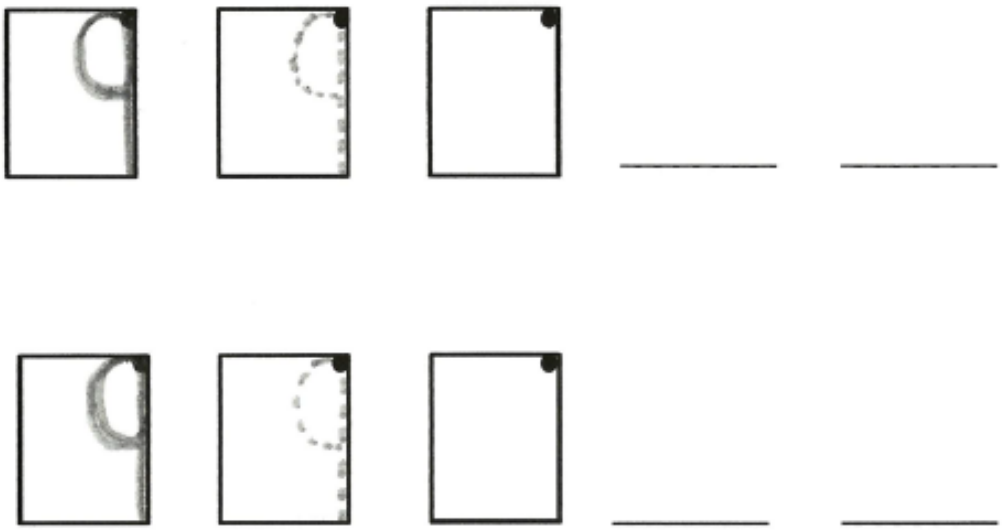

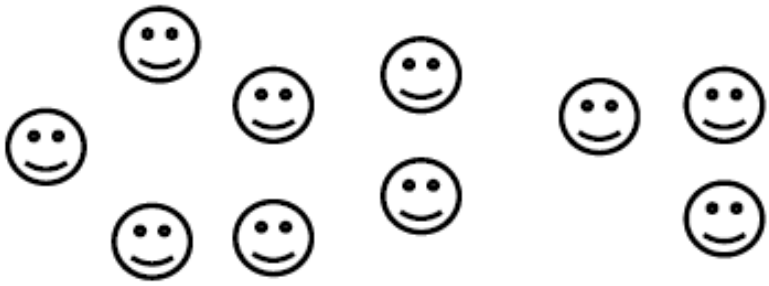

Directions: Write the number 9 in pencil on this paper.

Color 9 happy faces.

Circle a different group of 9 happy faces.

Name_____ Week 9 Day 2 Date:_____

BCCS-B SUNY Cortland SUNY Morrisville

Module 1 Lesson 31 Problem Set

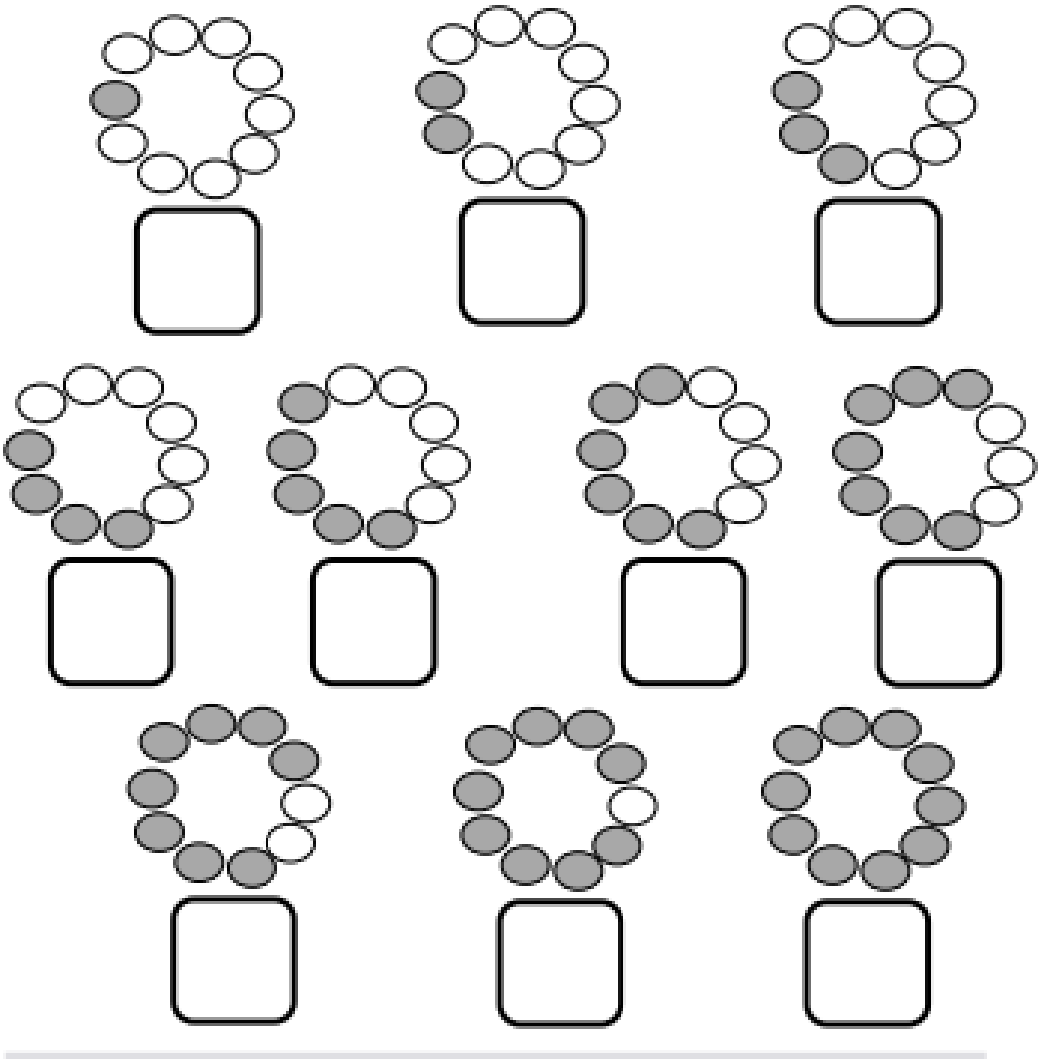

Directions: Color the empty circles orange, and count. Count the gray circles, and write how many gray circles in the box.

Name_____ Week 9 Day 2 Date:_____

BCCS-B SUNY Cortland SUNY Morrisville

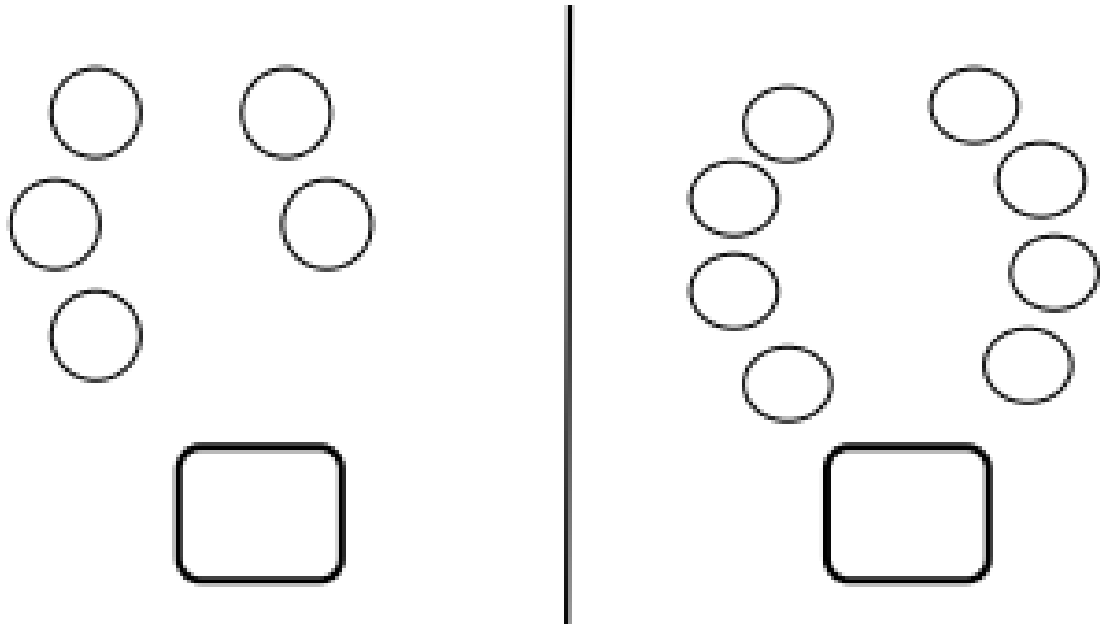

Directions: Count the white circles, and color them blue. Draw 1 more, and count all the circles. Write how many.

Name_____ Week 9 Day 2 Date:_____

BCCS-B SUNY Cortland SUNY Morrisville

Module 1 Lesson 31 Exit Ticket

Color the stars blue. Draw 1 more star. Color it blue, and write how many.

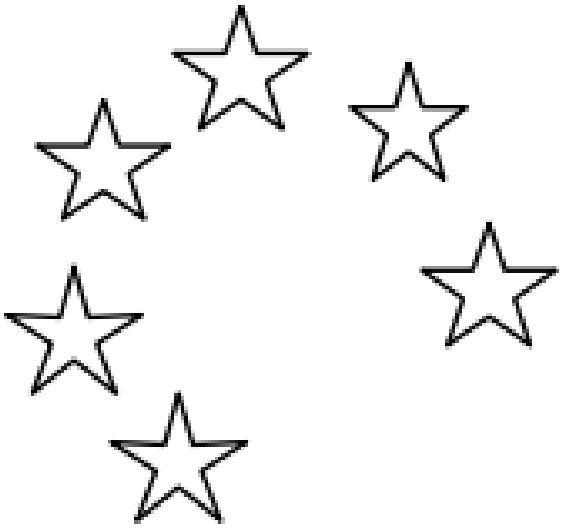

Color the happy faces red. Draw 1 more happy face. Color it red, and write how many.

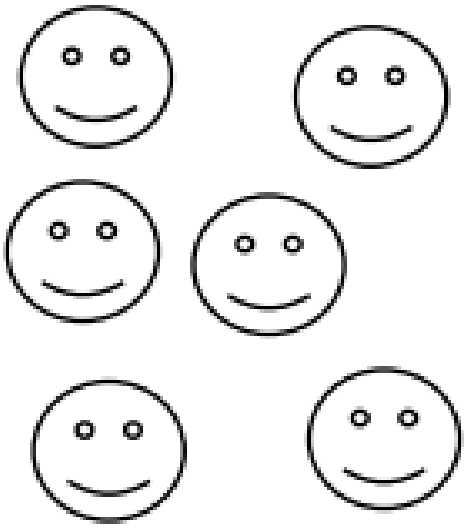

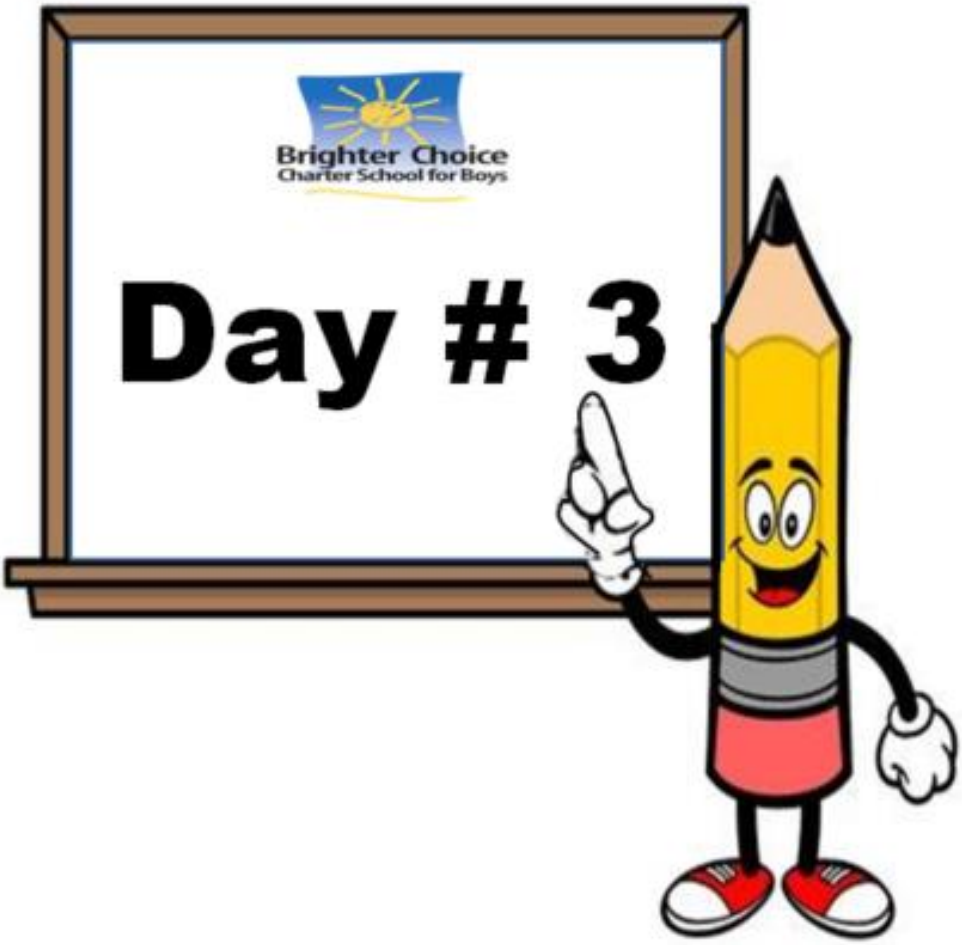
Brighter Choice
Charter School for Boys
Day # 3

Name_____ Week 9 Day 3 Date:_____

BCCS-B SUNY Cortland SUNY Morrisville

Module 1 Lesson 32 Problem Set

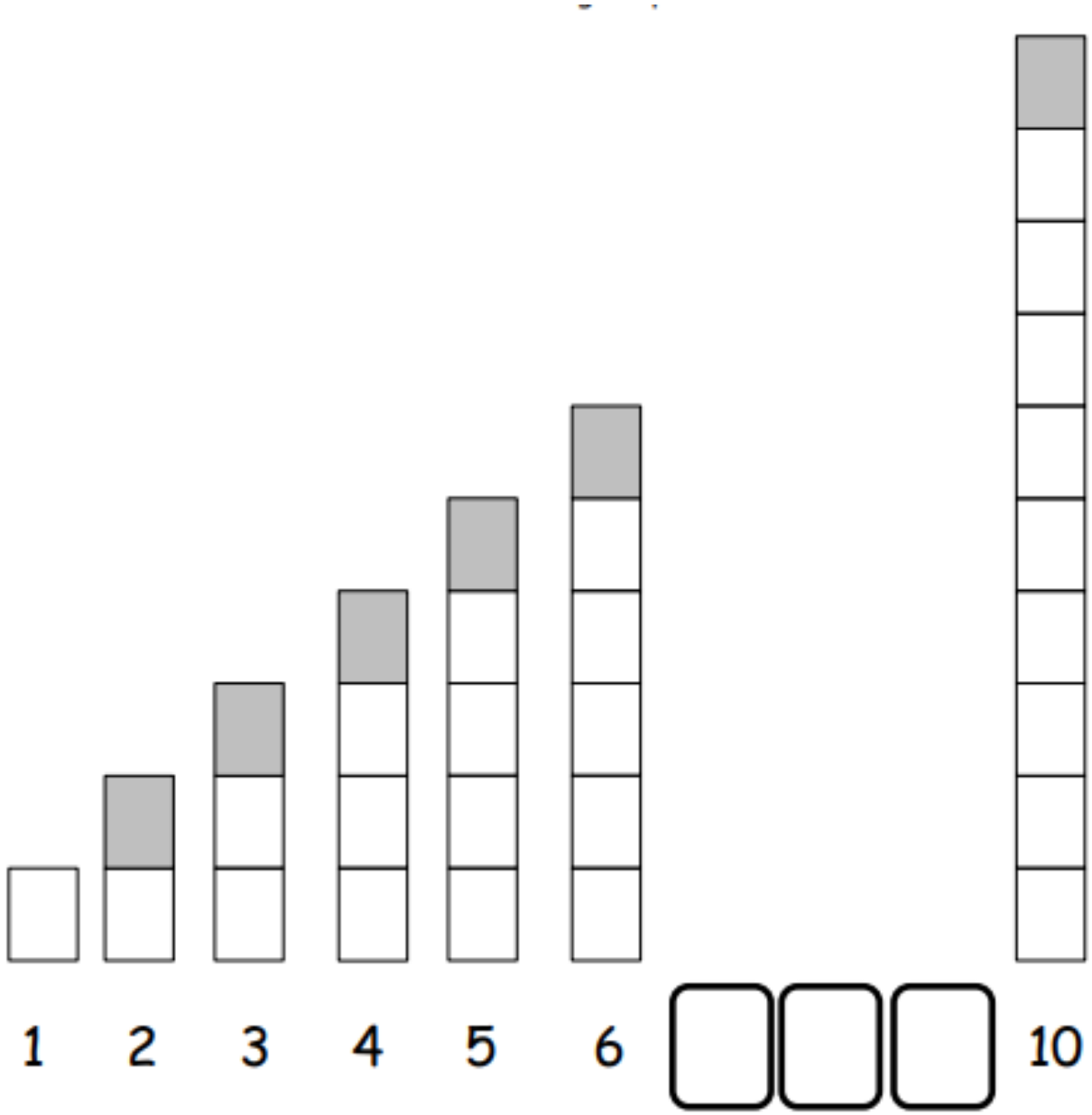

Directions: Draw and write the number of the missing steps.

Name_____ Week 9 Day 3 Date:_____

BCCS-B SUNY Cortland SUNY Morrisville

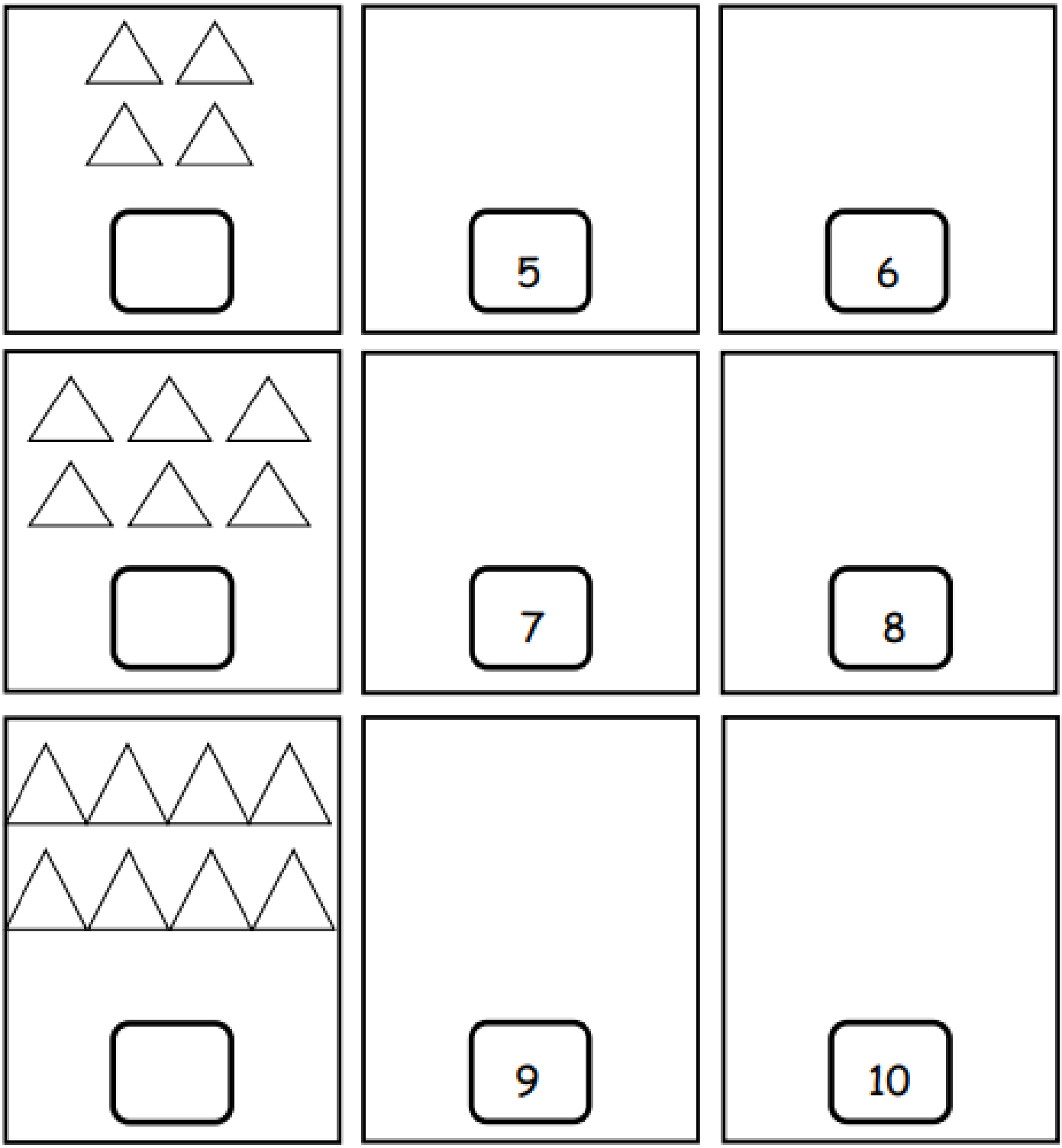

Directions: Write the missing number. Draw objects to show the numbers

Name_____ Week 9 Day 3 Date:_____

BCCS-B SUNY Cortland SUNY Morrisville

Module 1 Lesson 32 Exit Ticket

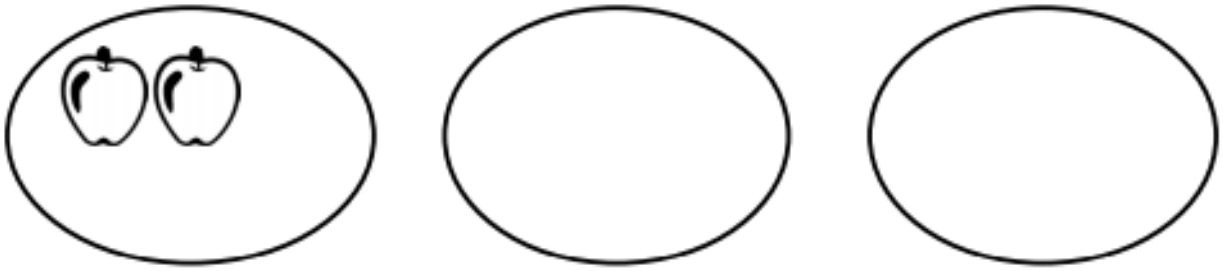

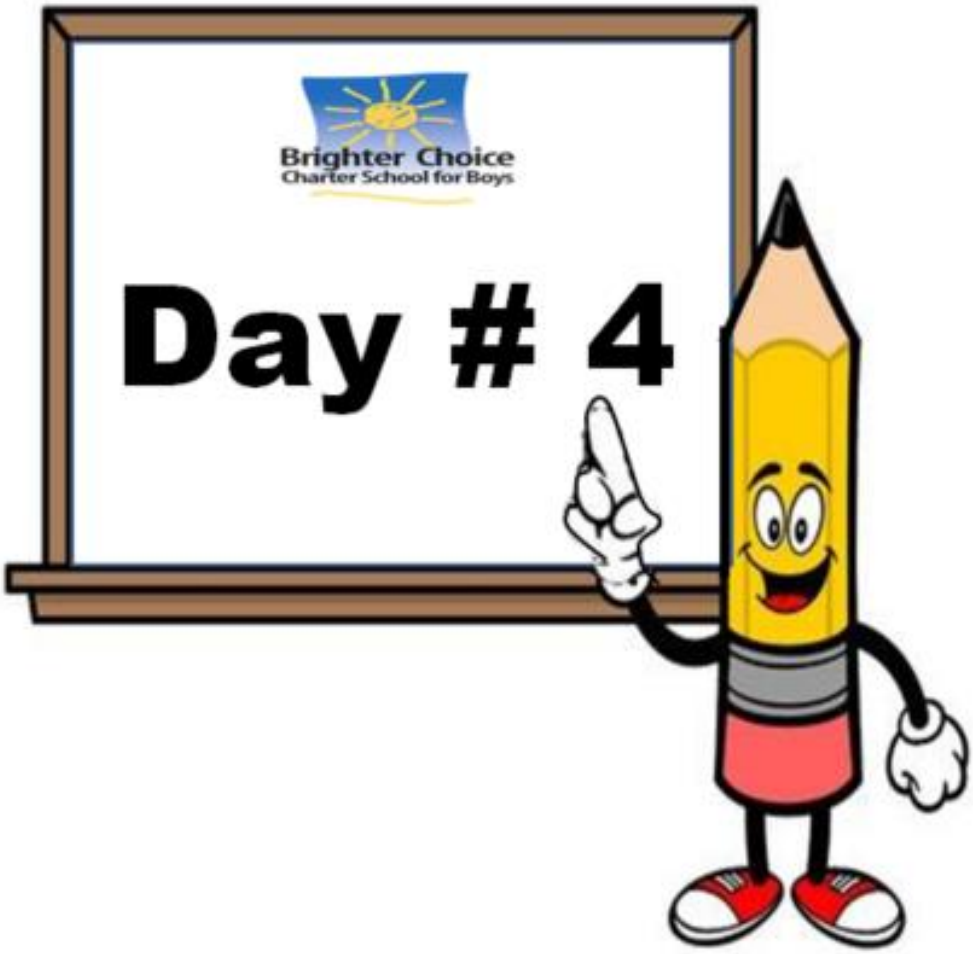

Write the missing numbers.

3, _____, _____, 6, 7, _____, _____, _____

Draw 1 more apple each time.

Brighter Choice
Charter School for Boys
Day # 4

Name_____ Week 9 Day 4 Date:_____

BCCS-B SUNY Cortland SUNY Morrisville

Module 1 Lesson 33 Problem Set

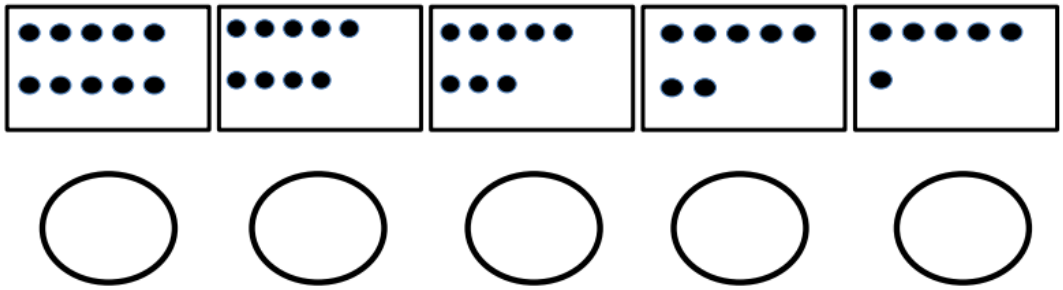

Directions: Count the dots. Write how many in the circle.

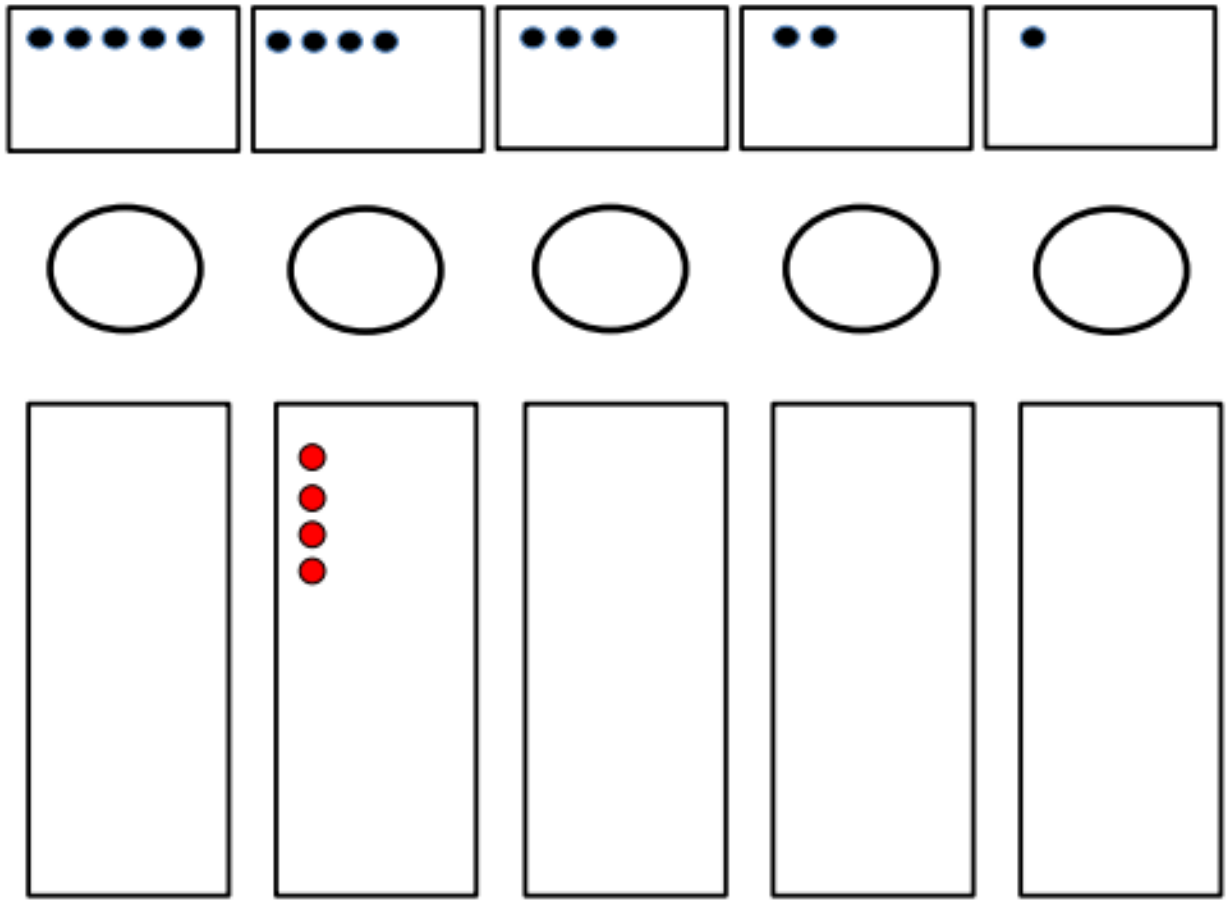

Directions: Count the dots. Write how many in the circle. Draw the same number of dots below the circle, but go, up and down instead of across. The number 4 is done for you.

Name_____ Week 9 Day 4 Date:_____

BCCS-B SUNY Cortland SUNY Morrisville

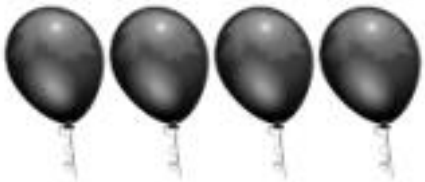

Count the balloons. Cross out 1 balloon. Count and write how many balloons are left in the box.

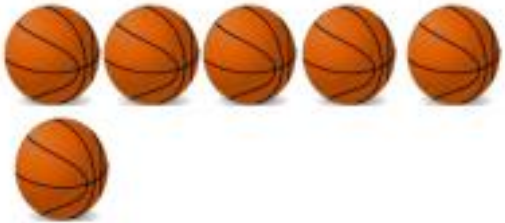

Count the basketballs. Cross out 1 basketball. Count and write how many basketballs are left in the box.

Name_____ Week 9 Day 4 Date:_____

BCCS-B SUNY Cortland SUNY Morrisville

Module 1 Lesson 33 Exit Ticket

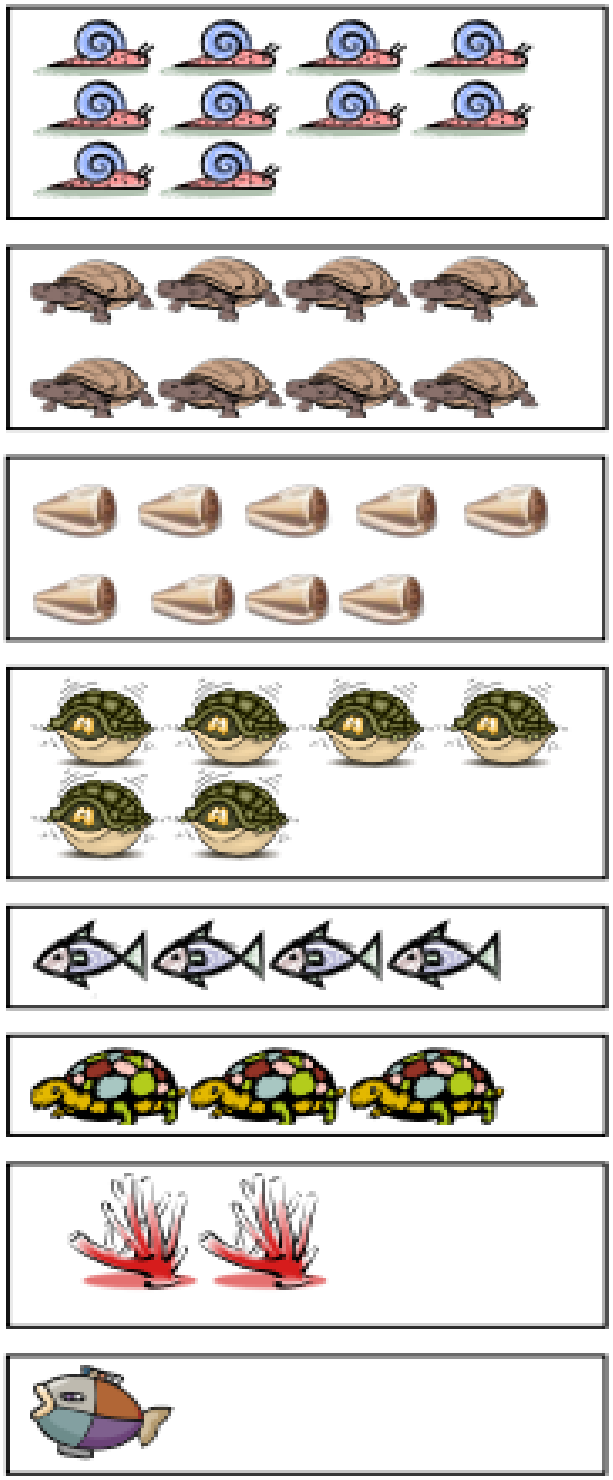

Directions: Draw a line to match the picture to its number.

8

6

9

10

7

1

4

2

3

5

Name _____

10

Kindergarten Math Remote Learning Packet

Week 10

Dear Educator,

My signature is proof that I have reviewed my scholar's work and supported him to the best of my ability to complete all assignments.

_____ _____

(Parent Signature) (Date)

Parents please note that all academic packets are also available on our website at www.brighterchoice.org under the heading "Remote Learning." All academic packet assignments are mandatory and must be completed by all scholars.

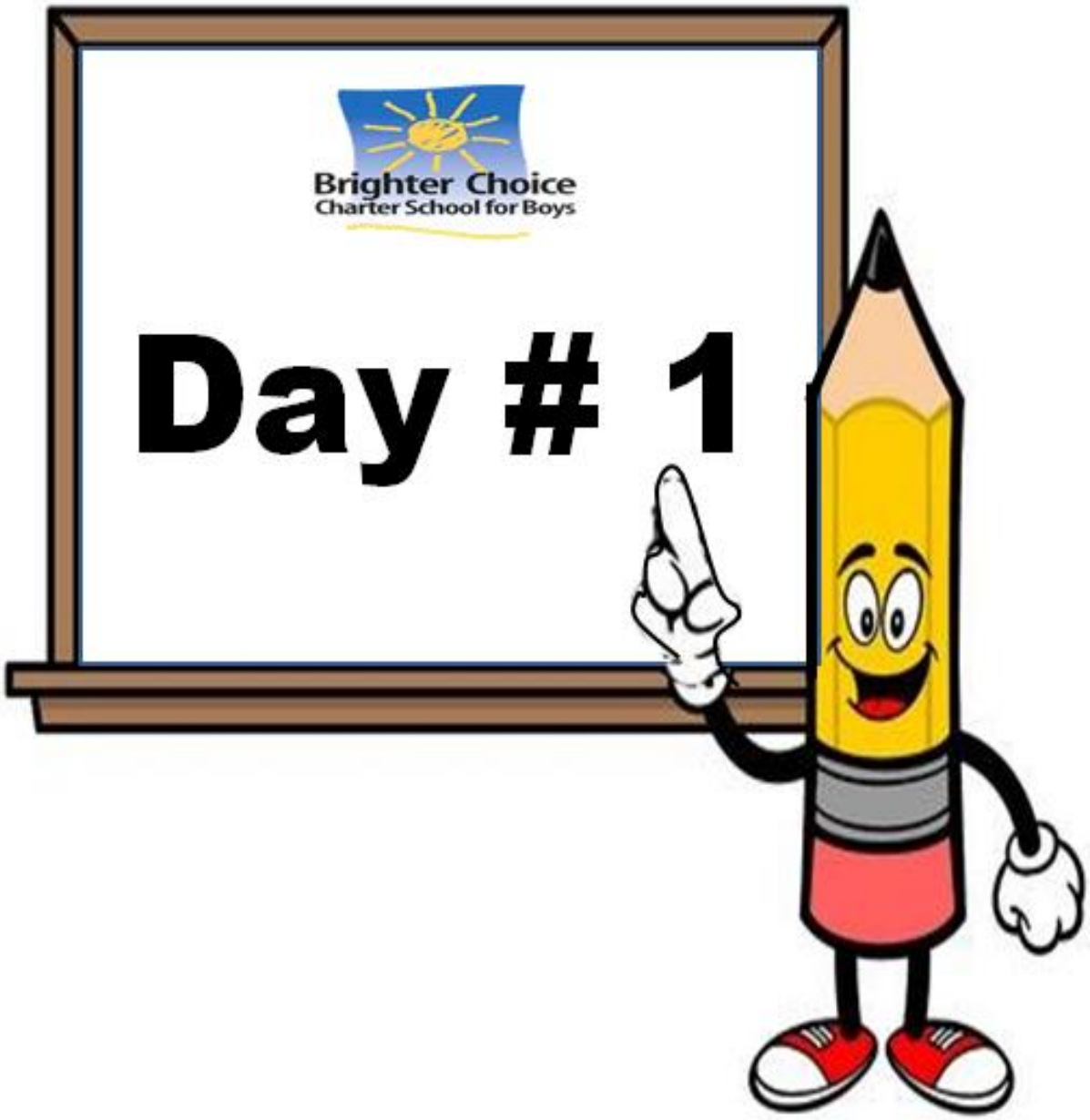
Brighter Choice
Charter School for Boys
Day # 1

Name_____ Week 10 Day 1 Date:_____

BCCS-B SUNY Cortland SUNY Morrisville

Module 1 Lesson 34 Problem Set

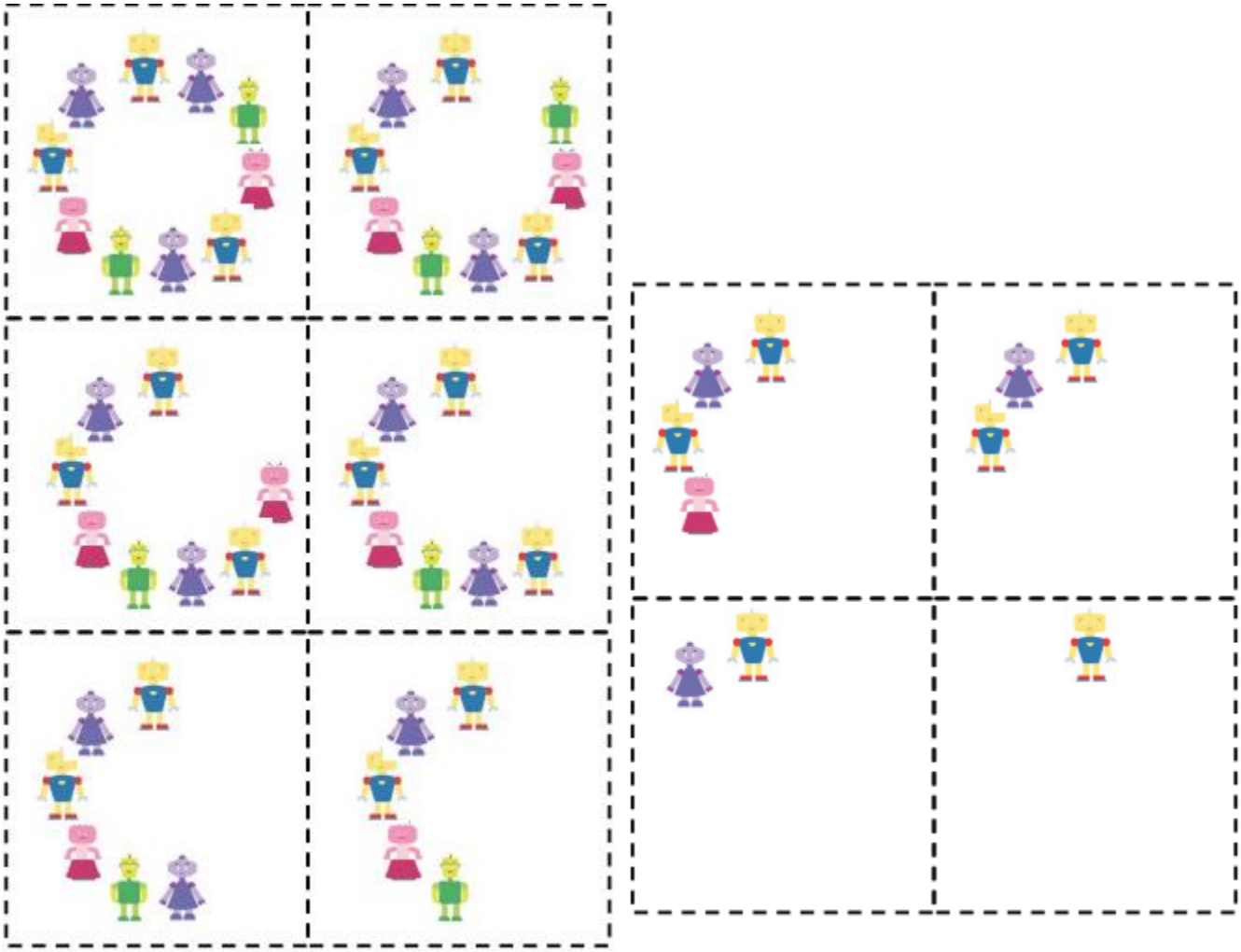

Directions: Have students cut out the robots. Read the story again as the students glue the robots below the correct number. Begin with 10 and go all the way down to 1.

1	2	3	4	5
6	7	8	9	10

Name_____ Week 10 Day 1 Date:_____

BCCS-B SUNY Cortland SUNY Morrisville

Module 1 Lesson 34 Exit Ticket

Directions: Count and write the number of apples. Color only the group of apples that is 1 less.

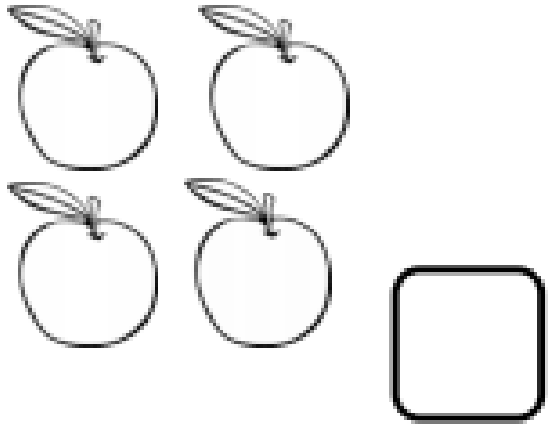

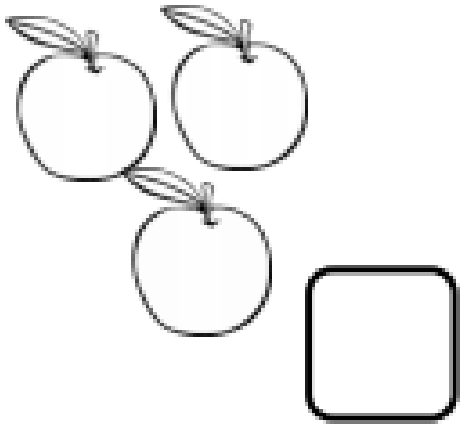

Count and write the number of hearts. Color only the group of hearts that is 1 less.

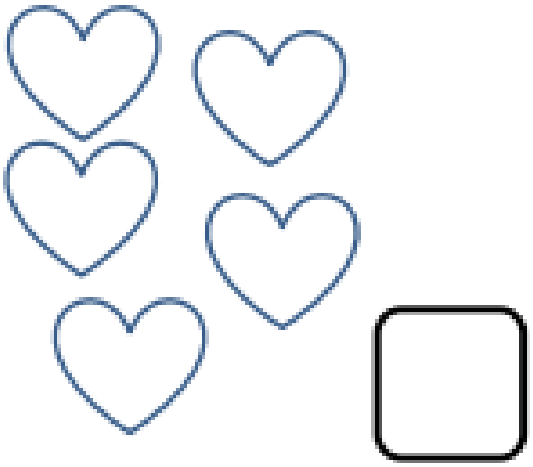

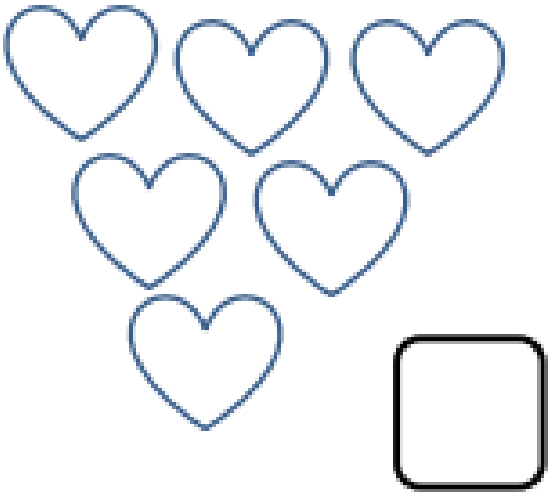

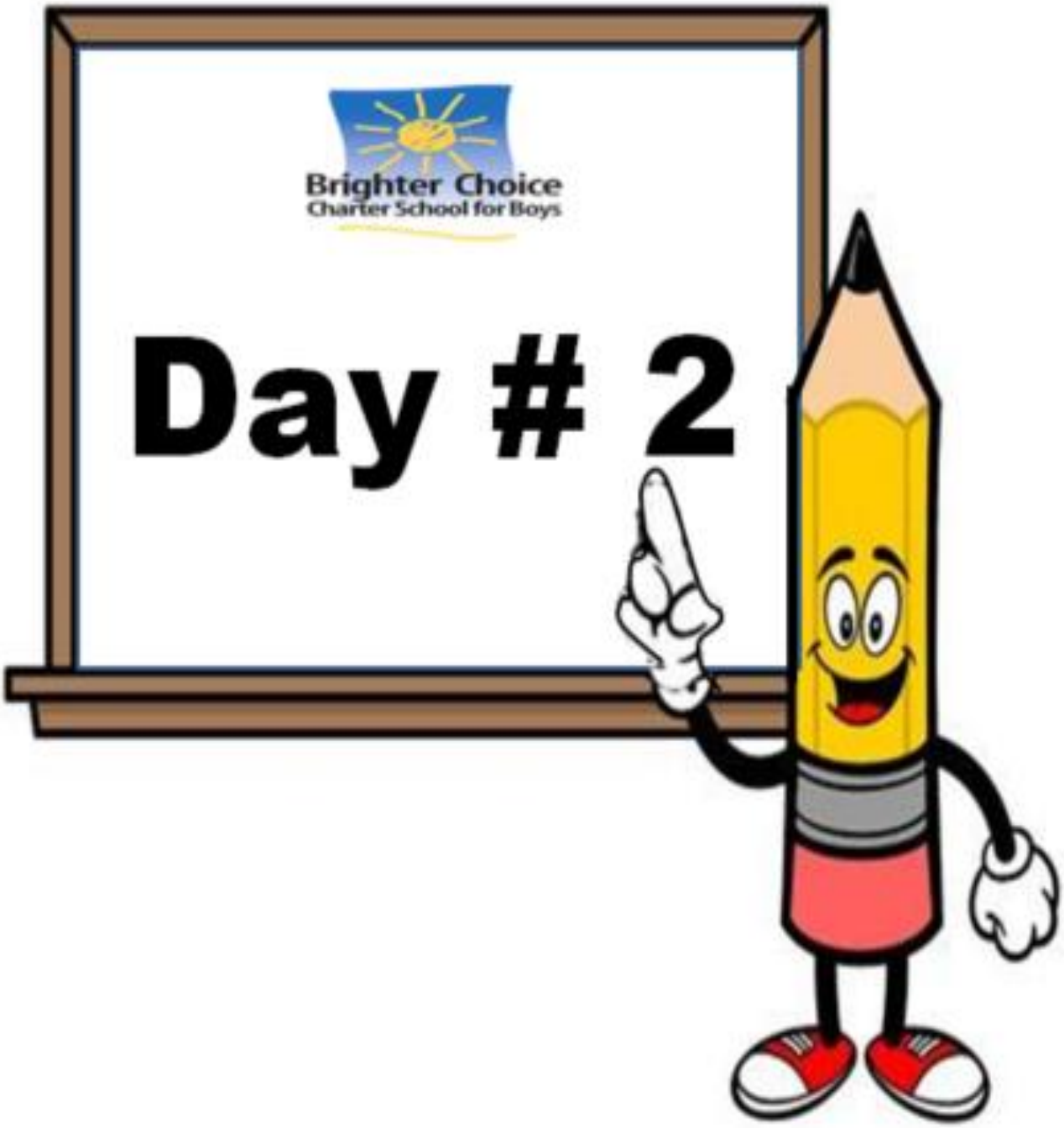
Brighter Choice
Charter School for Boys
Day # 2

Name_____ Week 10 Day 2 Date:_____

BCCS-B SUNY Cortland SUNY Morrisville

Module 1 Lesson 35 Problem Set

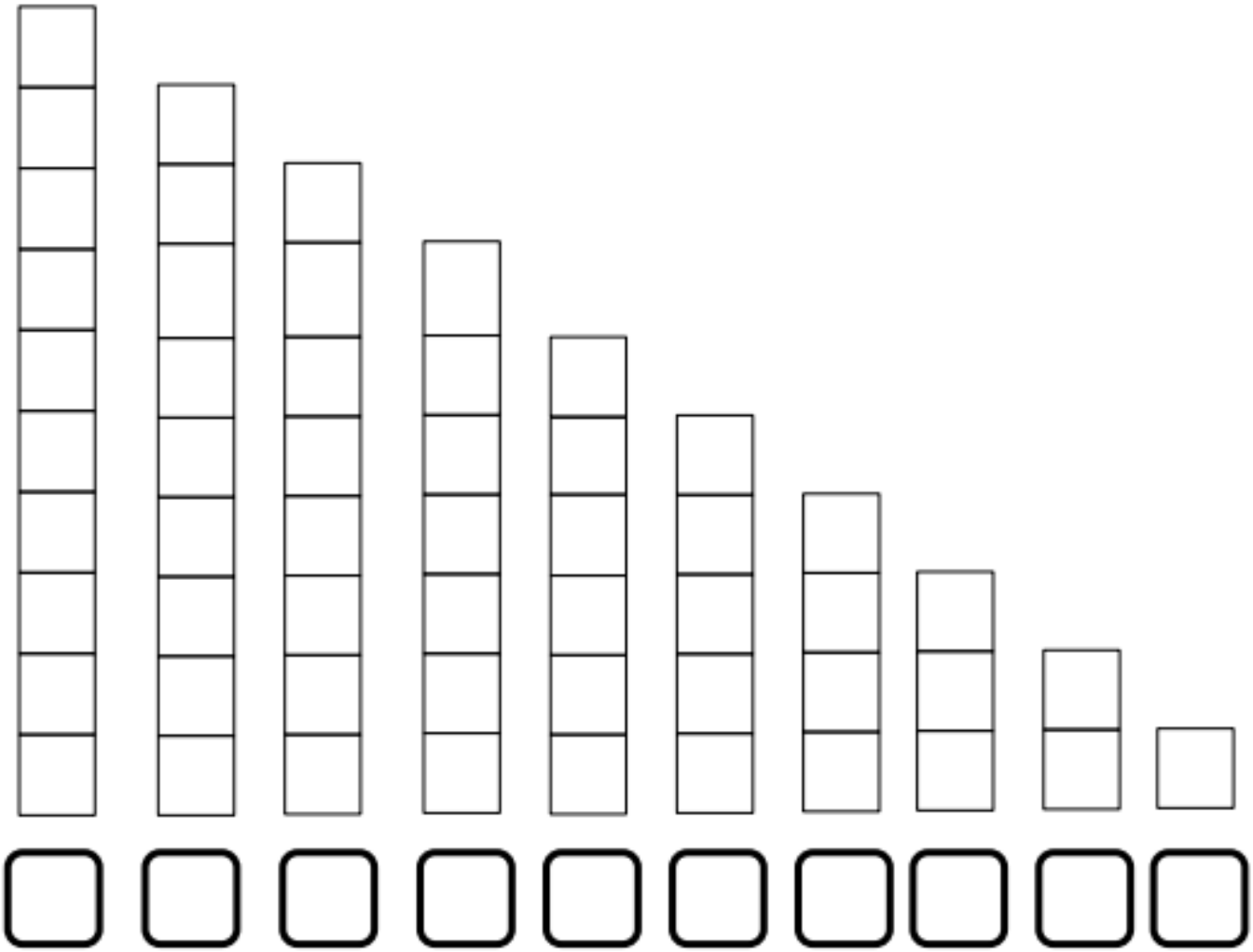

Directions: Count the number of cubes in a stair. Cross off the top cube. Use your words to say, “10. One less is nine. 9. One less is eight.” Keep going all the way to the bottom of the stairs! Write how many cubes are in the stairs after you cross off the top cube.

Name_____ Week 10 Day 2 Date:_____

BCCS-B SUNY Cortland SUNY Morrisville

Module 1 Lesson 35 Exit Ticket

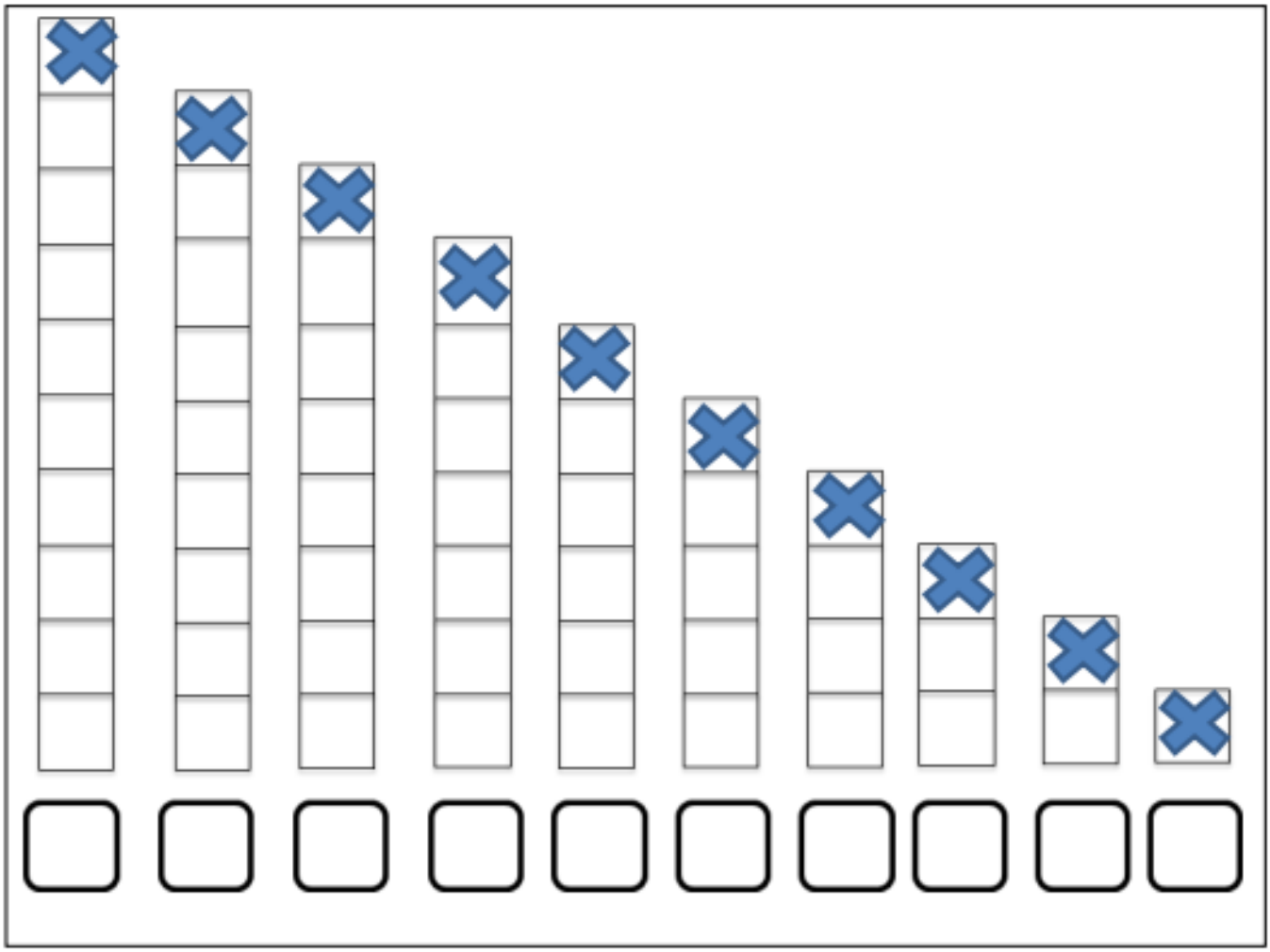

Directions: Count and say the number of cubes in the towers. Count the cubes that are crossed out. Say “1 less,” and write the number.