Name _____ 13

Kindergarten Math Remote Learning Packet

Week 13

Dear Educator,

My signature is proof that I have reviewed my scholar's work and supported him to the best of my ability to complete all assignments.

_____ _____

(Parent Signature) (Date)

Parents please note that all academic packets are also available on our website at www.brighterchoice.org under the heading "Remote Learning." All academic packet assignments are mandatory and must be completed by all scholars.

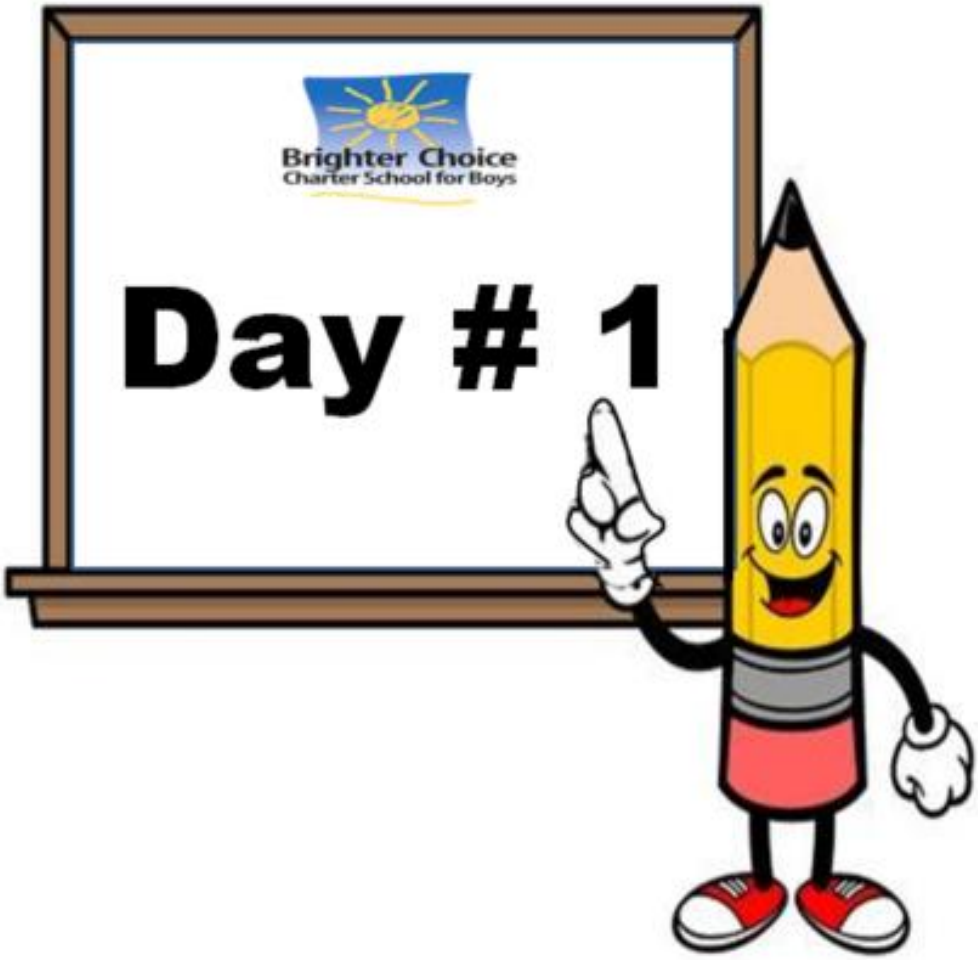
Brighter Choice
Charter School for Boys
Day # 1

Name_____ Week 13 Day 1 Date:_____

BCCS-B SUNY Cortland SUNY Morrisville

Module 2 Lesson 7 Problem Set

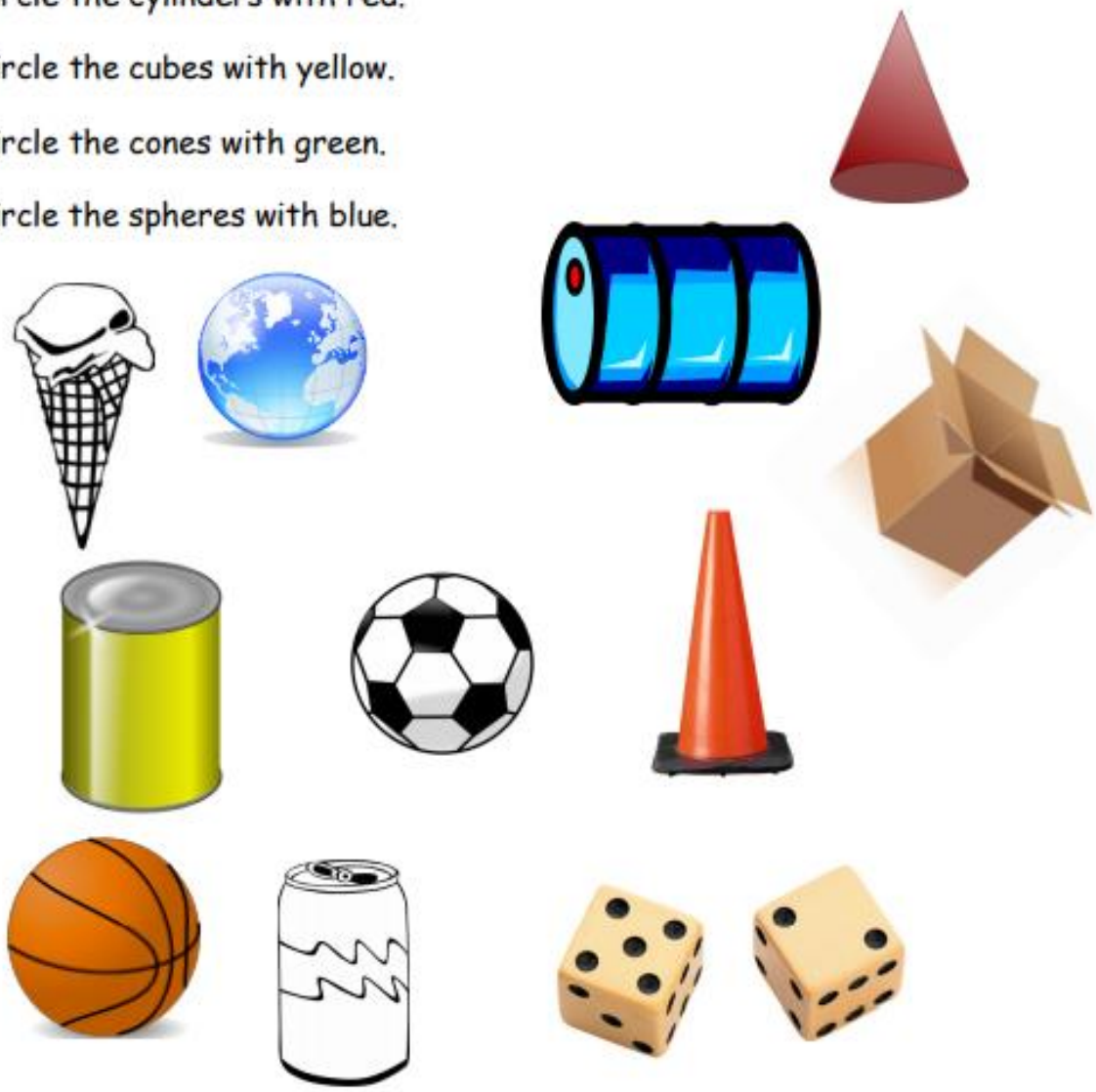

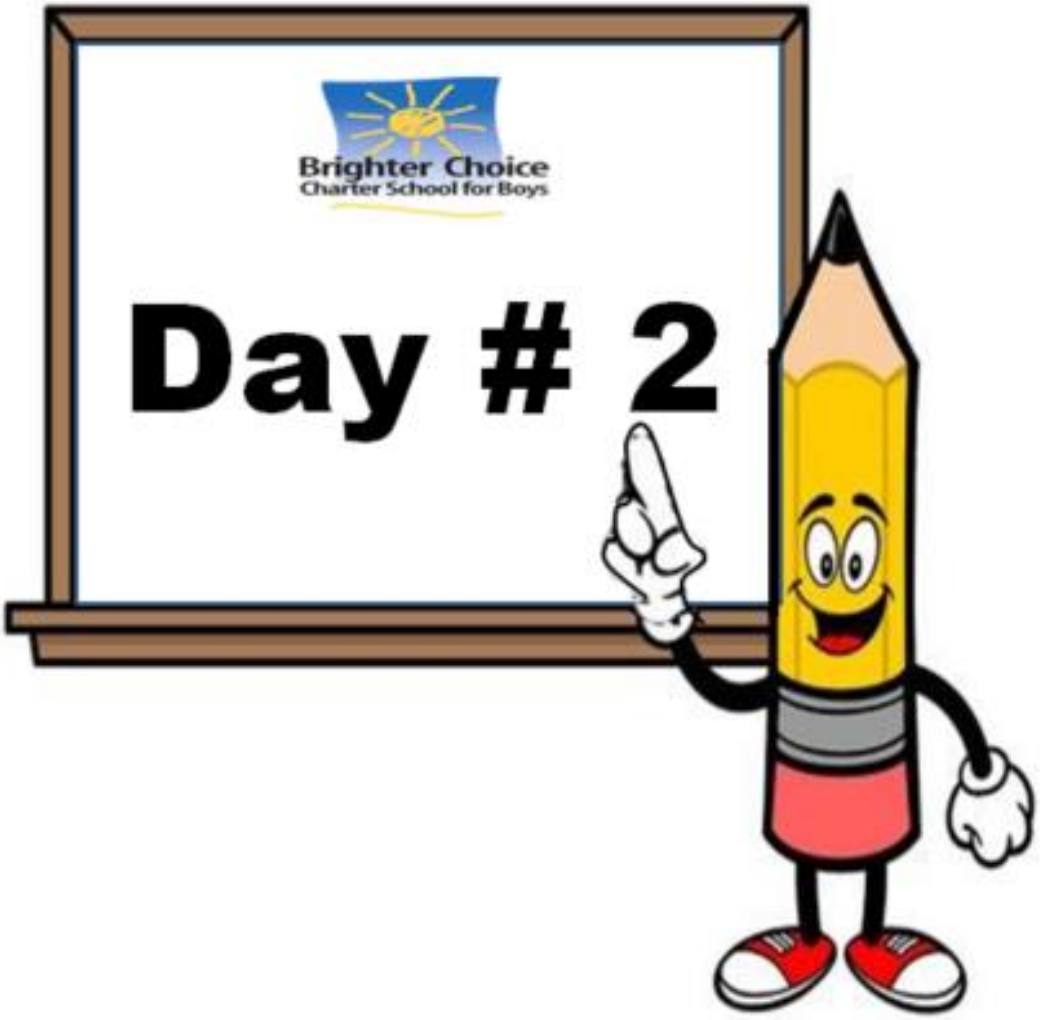

Circle the cylinders with red.

Circle the cubes with yellow.

Circle the cones with green.

Circle the spheres with blue.

Brighter Choice
Charter School for Boys
Day # 2

Name_____ Week 13 Day 2 Date:_____

BCCS-B SUNY Cortland SUNY Morrisville

Module 2 Lesson 8 Problem Set

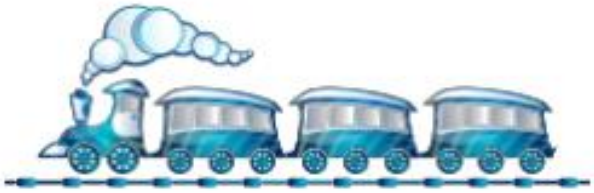

Directions: Cut out and paste the shapes.

Name_____ Week 13 Day 2 Date:_____

BCCS-B SUNY Cortland SUNY Morrisville

Module 2 Lesson 8 Problem Set Cut outs

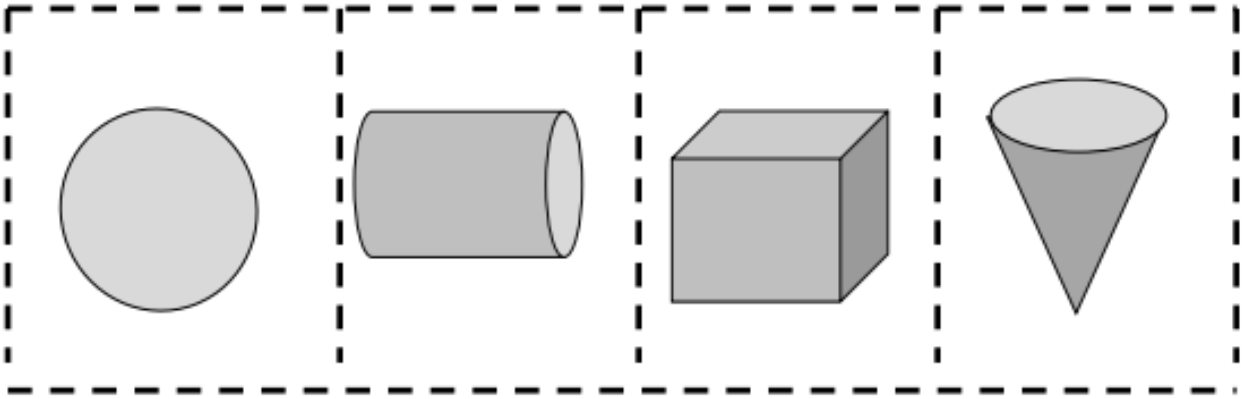

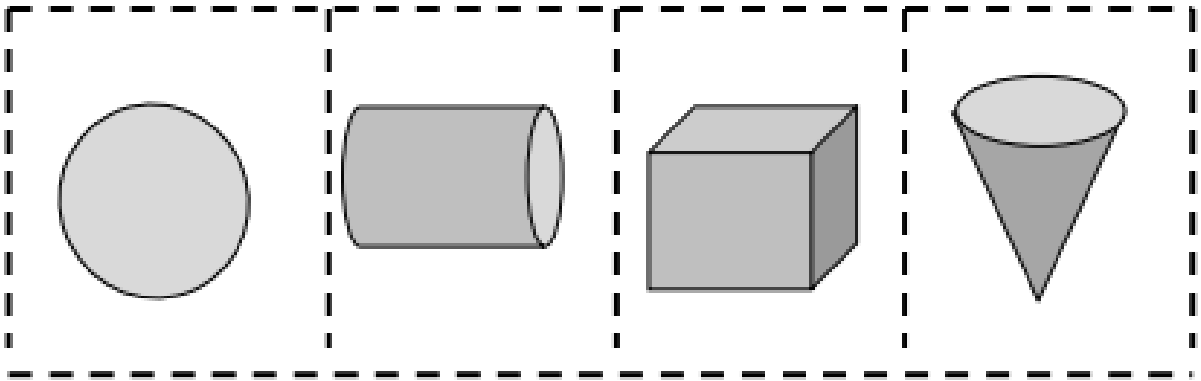

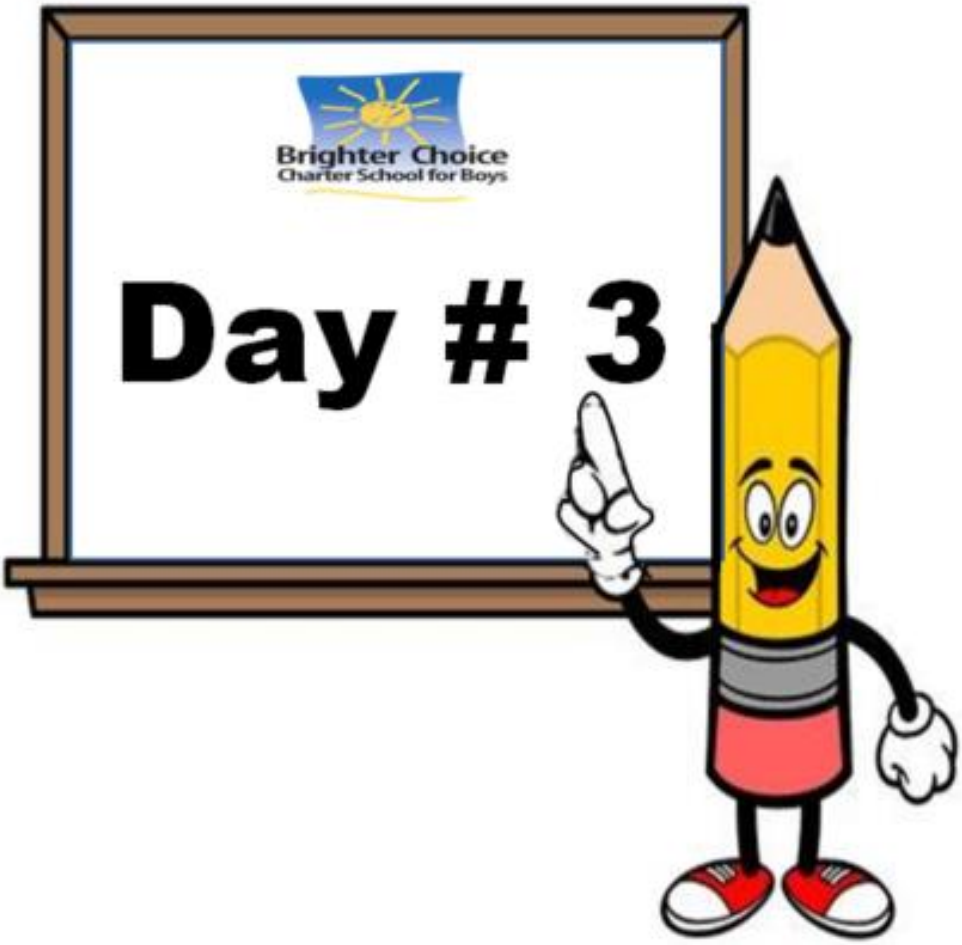

Directions:

Read to students.

Paste the sphere above the train.

Paste the cube behind the train.

Paste the cylinder in front of the train.

Paste the cone below the train.

Brighter Choice
Charter School for Boys
Day # 3

Name_____Week 13 Day 3 Date:_____

BCCS-B SUNY Cortland SUNY Morrisville

Module 2 Lesson 9 Problem Set

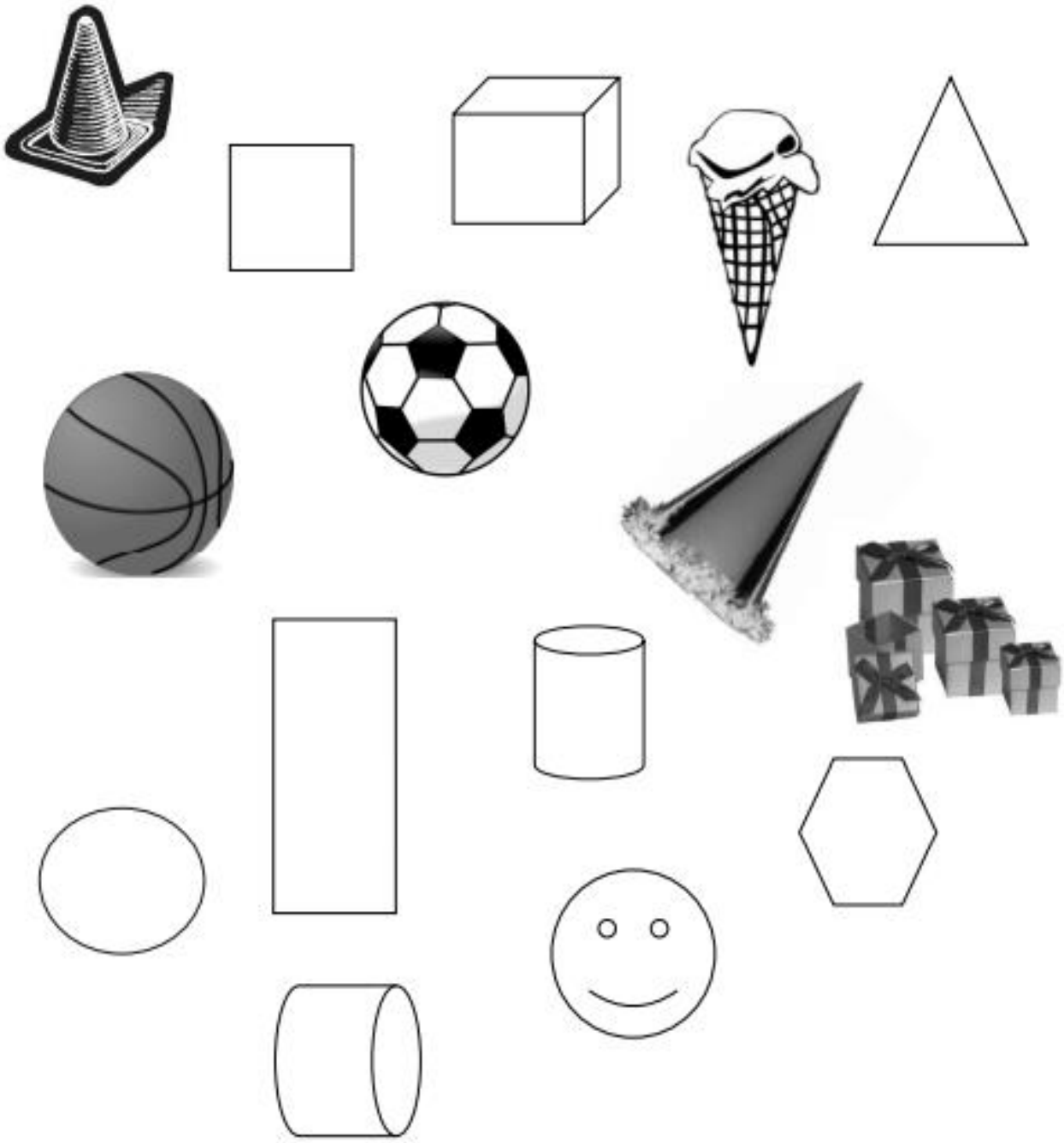

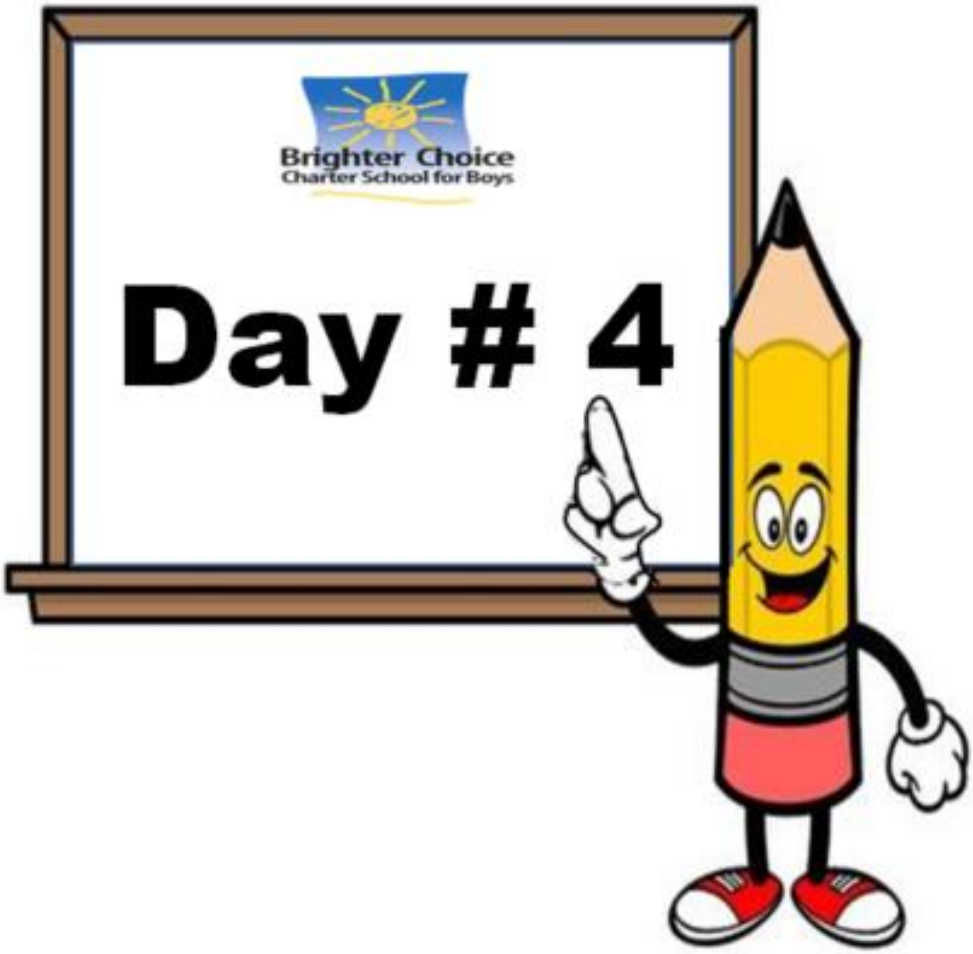

Directions: Circle the pictures of the flat shapes with red. Circle the pictures of the solid shapes with green.

Brighter Choice
Charter School for Boys
Day # 4

Name_____ Week 13 Day 3 Date:_____

BCCS-B SUNY Cortland SUNY Morrisville

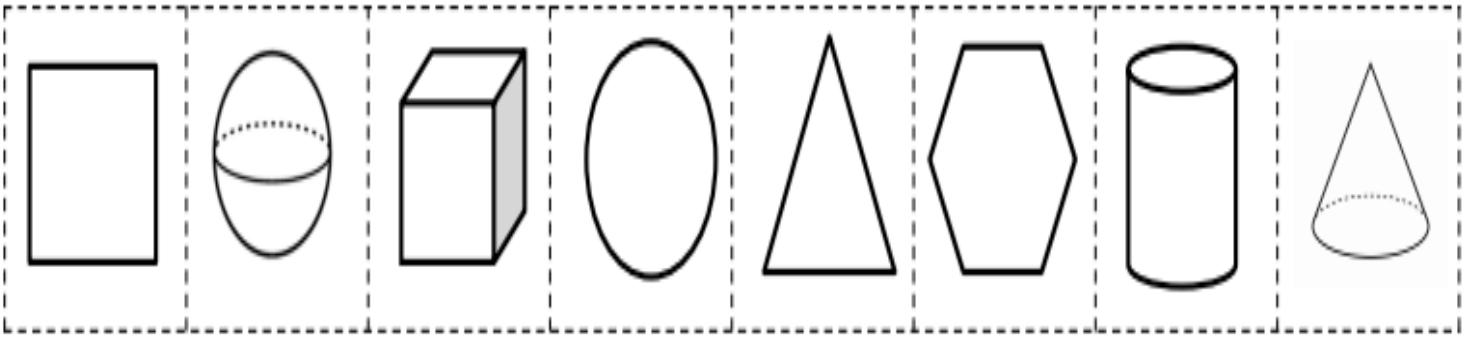

Module 2 Review Exit Ticket

2D Shapes

3D Shapes

Created by: Sally Nguyen missnguyensclass.blogspot.com

Name _____

14

Kindergarten Math Remote Learning Packet

Week 14

Dear Educator,

My signature is proof that I have reviewed my scholar's work and supported him to the best of my ability to complete all assignments.

_____ _____

(Parent Signature) (Date)

Parents please note that all academic packets are also available on our website at www.brighterchoice.org under the heading "Remote Learning." All academic packet assignments are mandatory and must be completed by all scholars.

Name_____Week 14 Day 1 Date:_____

BCCS-B SUNY Cortland SUNY Morrisville

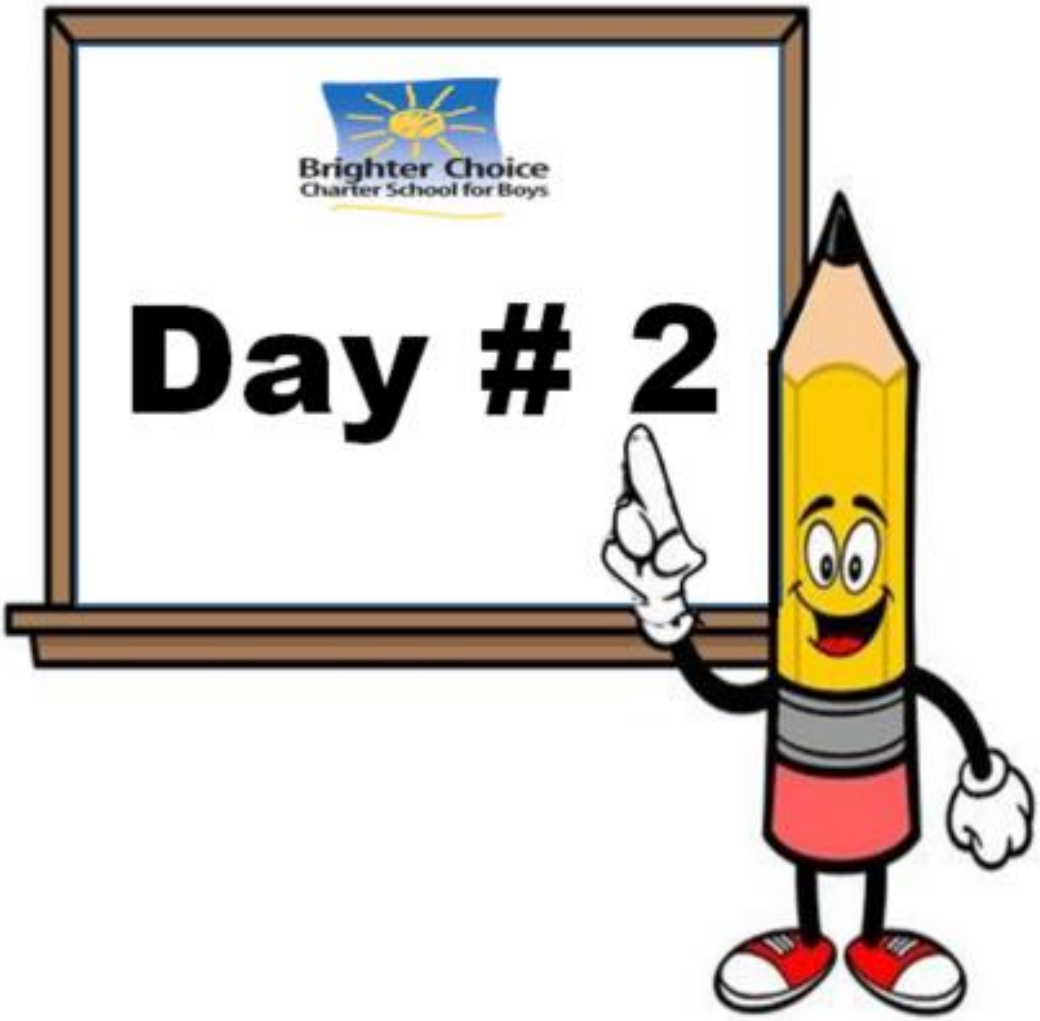

Module 2 Math Activity Exit Ticket

Directions: Draw the shape under the word.

Triangle **Circle**

Square **Rectangle**

End of Module 2 Assessment

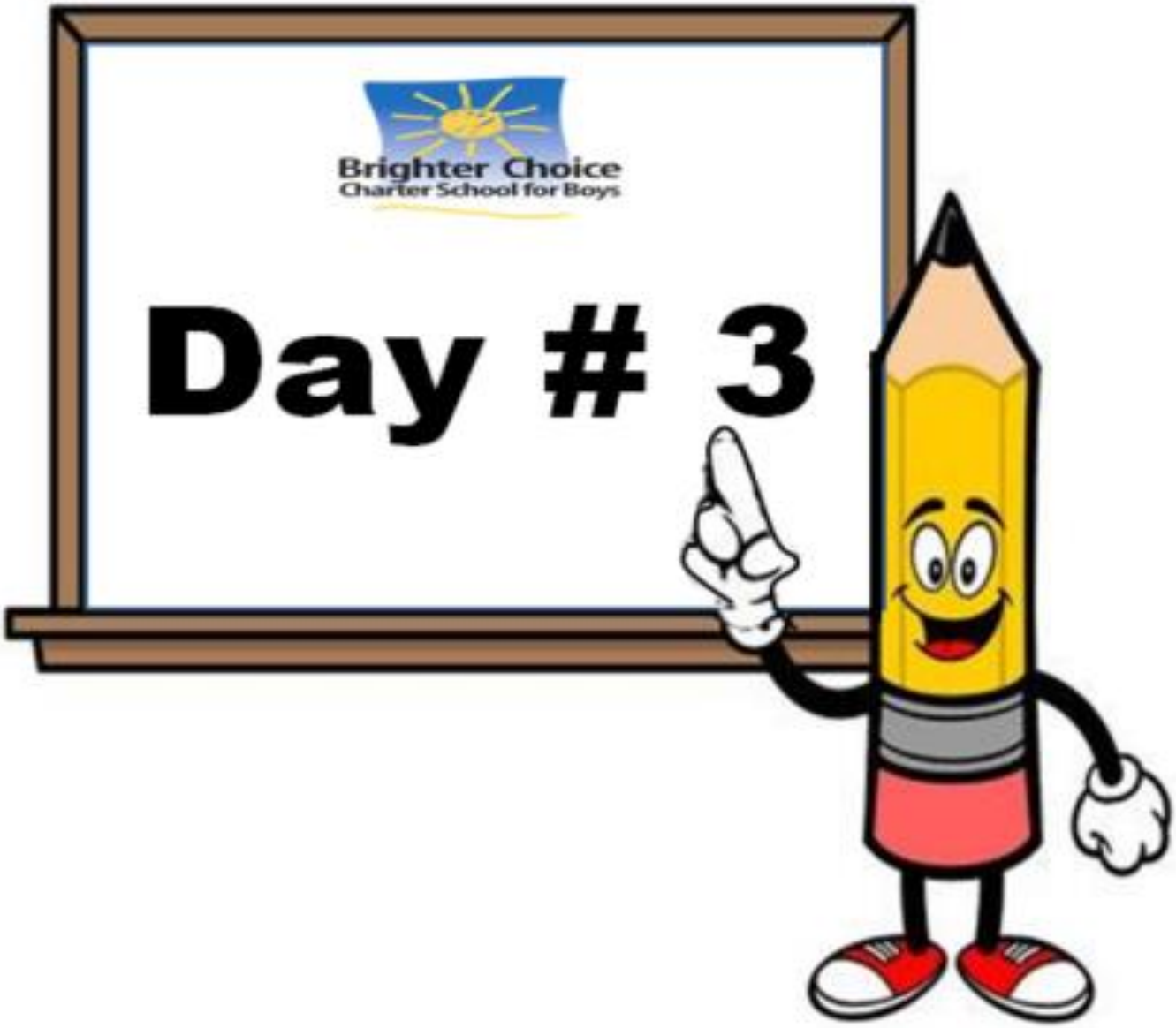
Brighter Choice
Charter School for Boys
Day # 3

Name_____ Week 14 Day 3 Date:_____

BCCS-B SUNY Cortland SUNY Morrisville

Math Review Exit Ticket

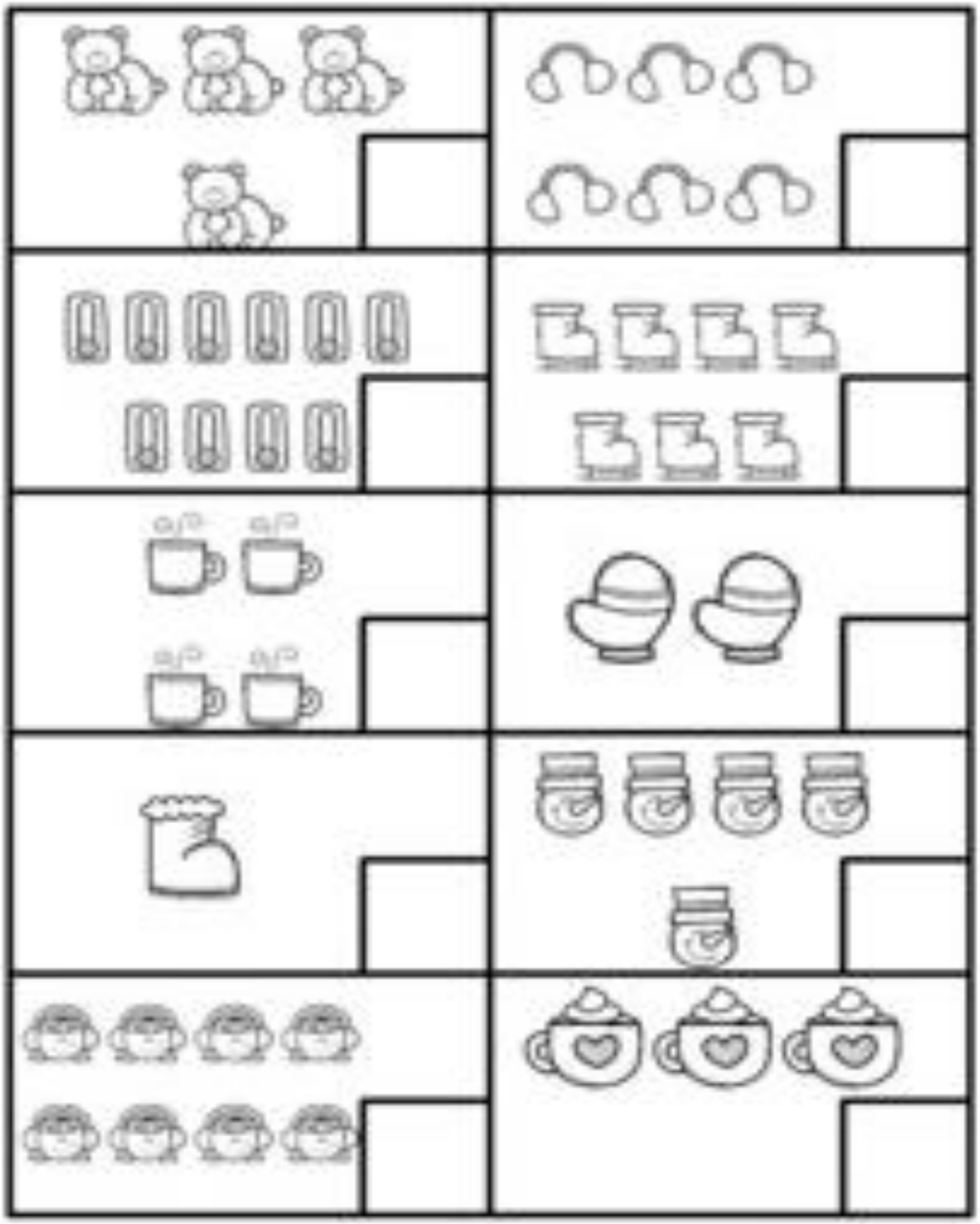

Directions: Count the objects and Write the number in the box.