Name _____

23

Kindergarten Math Remote Learning Packet

Week 23

Dear Educator,

My signature is proof that I have reviewed my scholar's work and supported him to the best of my ability to complete all assignments.

_____ _____

(Parent Signature) (Date)

Parents please note that all academic packets are also available on our website at www.brighterchoice.org under the heading "Remote Learning." All academic packet assignments are mandatory and must be completed by all scholars.

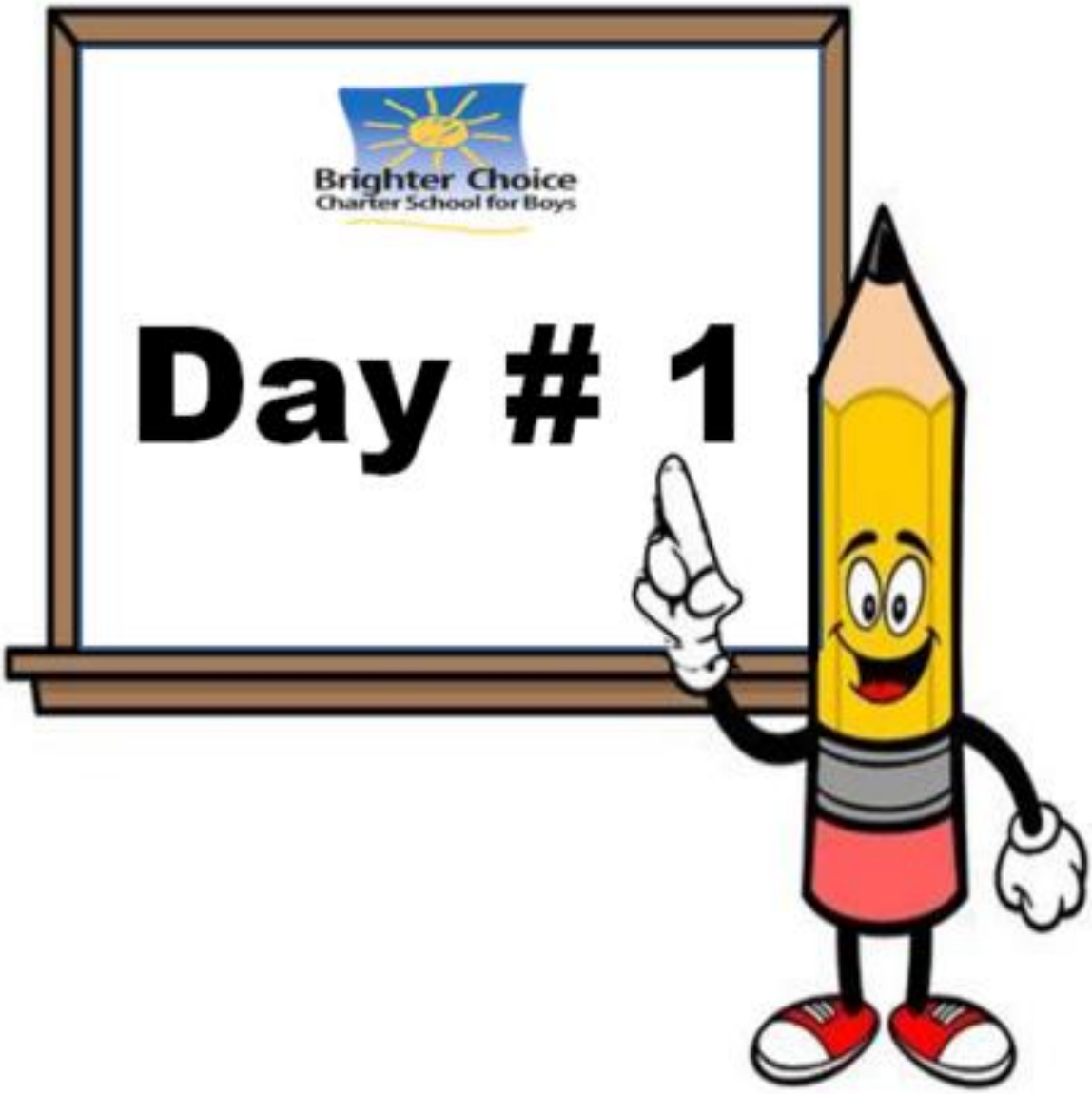
Brighter Choice
Charter School for Boys
Day # 1

Name_____ Week 23 Day 1 Date:_____

BCCS-B SUNY Cortland SUNY Morrisville

Module 3 Lesson 22 Problem Set

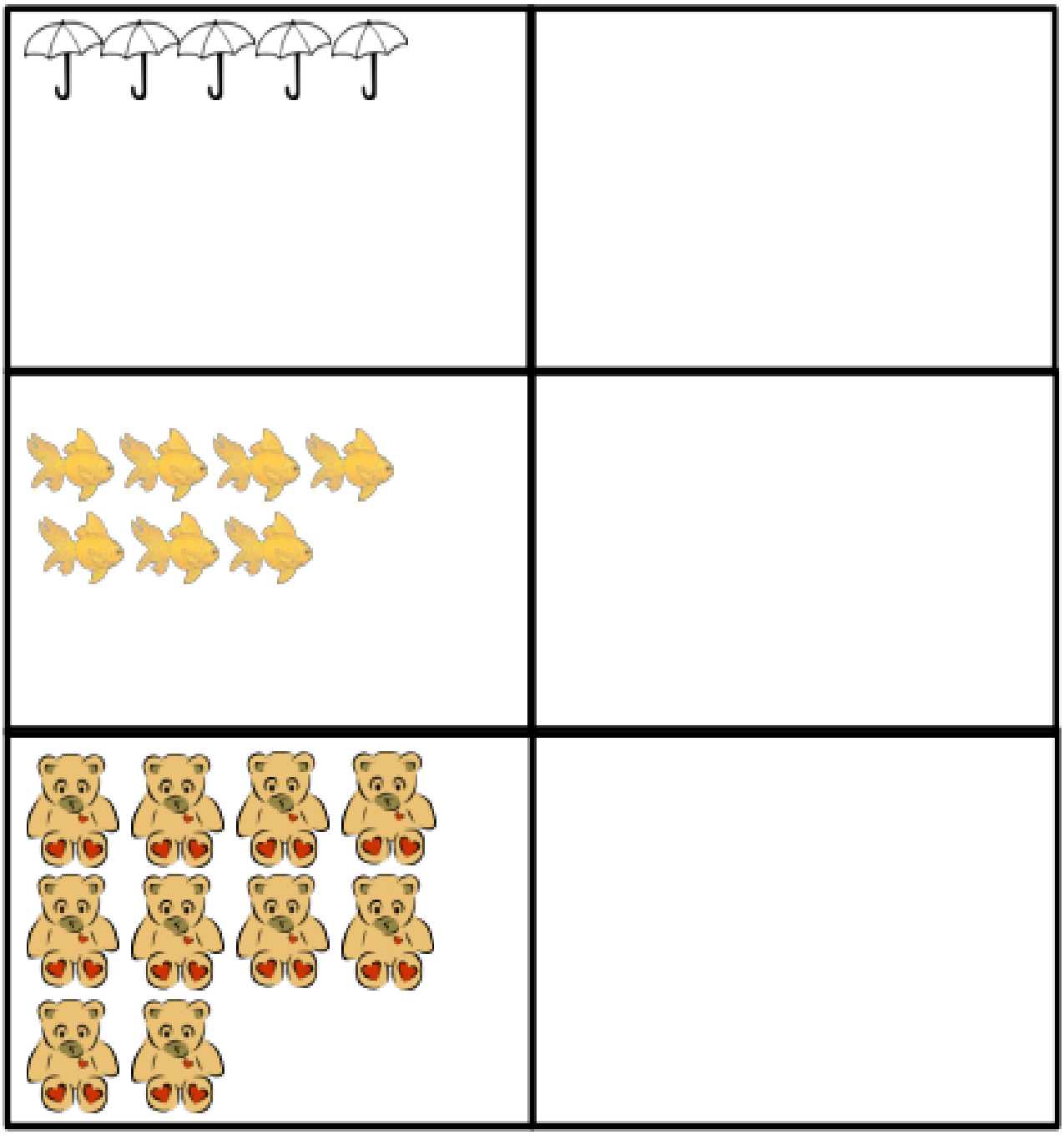

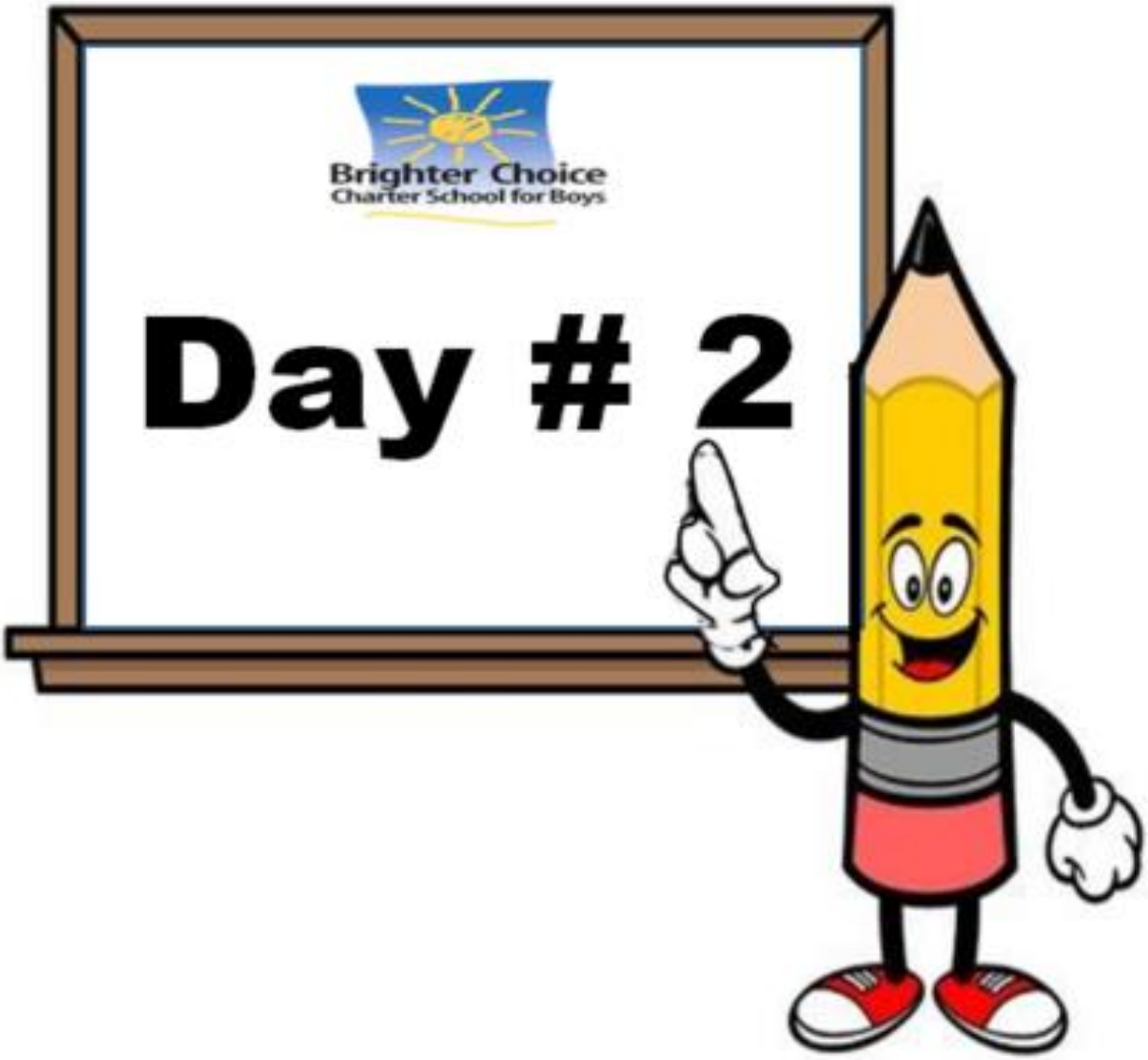

Directions: Count the objects in the box. Then, draw the same number of circles in the empty box.

Brighter Choice
Charter School for Boys
Day # 2

Name_____ Week 23 Day 1 Date:_____

BCCS-B SUNY Cortland SUNY Morrisville

Module 3 Lesson 23 Problem Set

How many snails? 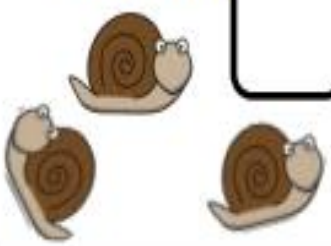	Draw 1 leaf for every snail and 1 more leaf. How many leaves?
How many pterodactyls? 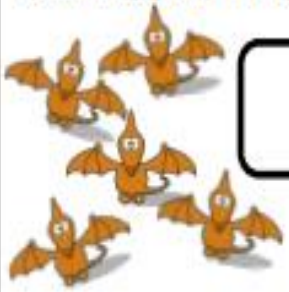	Draw 1 fish for every pterodactyl and 1 more fish. How many fish?
How many squirrels? 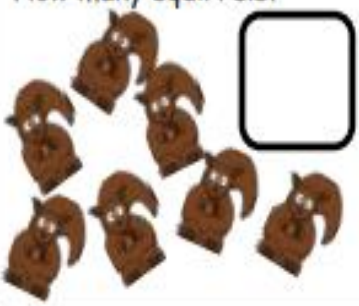	Draw 1 acorn for every squirrel and 1 more acorn. How many acorns?
How many pigs? 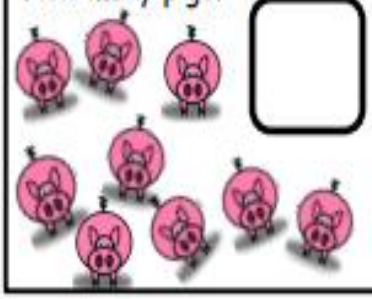	Draw 1 piece of corn for every pig and 1 more piece of corn. How many pieces of corn?

Name_____ Week 23 Day 1 Date:_____

BCCS-B SUNY Cortland SUNY Morrisville

Module 3 Lesson 23 Problem Set Continued

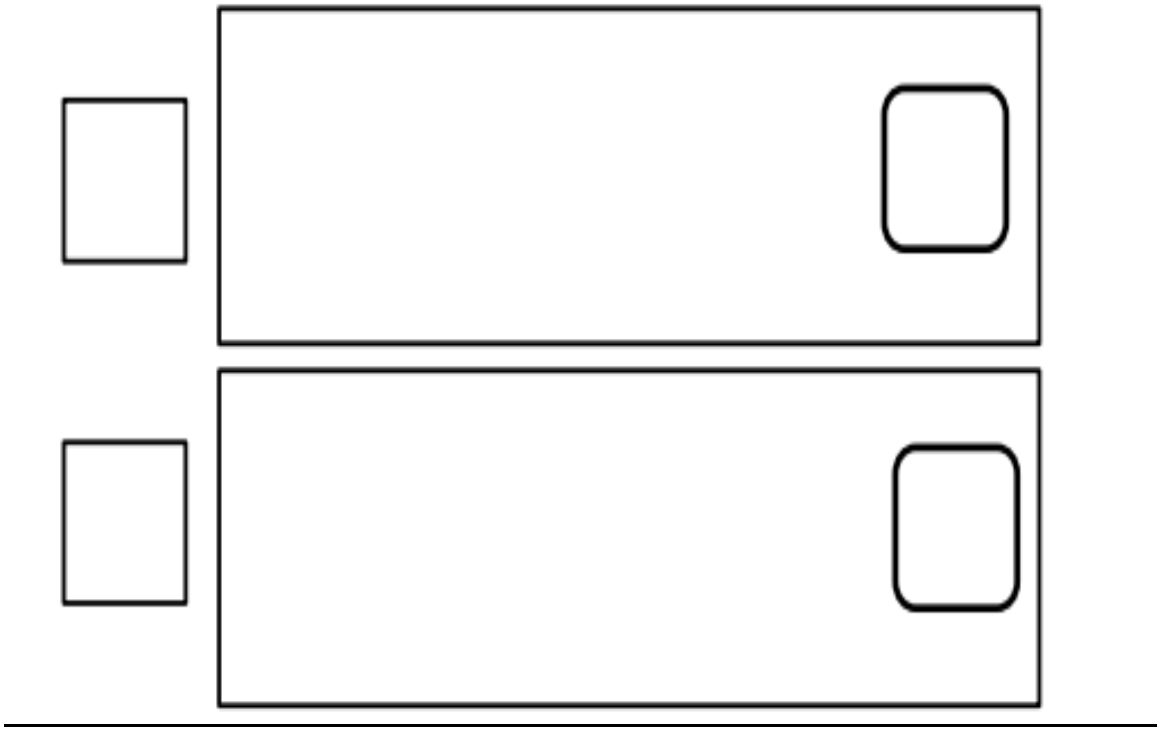

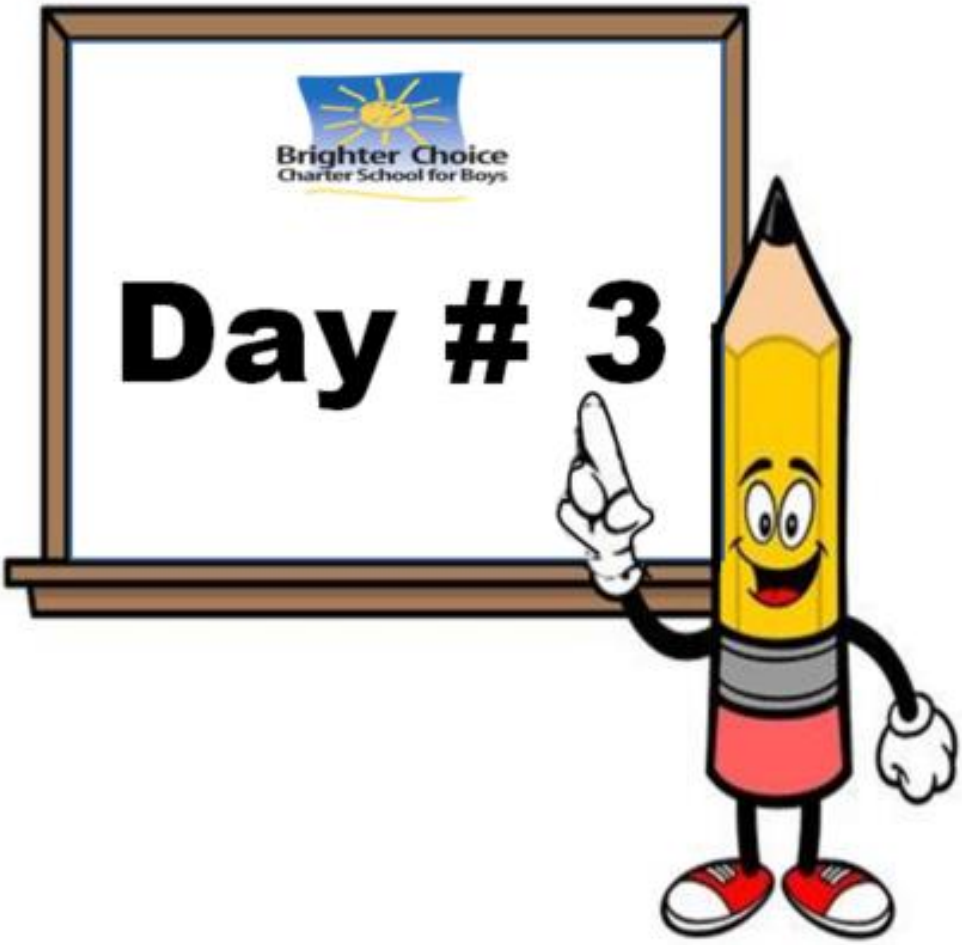

Directions: Roll the die. Draw the number of dots in the first box. Then, draw a set of objects that has 1 more. Write the number in the box.

Brighter Choice
Charter School for Boys
Day # 3

Name_____ Week 23 Day 3 Date:_____

BCCS-B SUNY Cortland SUNY Morrisville

Module 3 Lesson 24 Problem Set

How many kites? 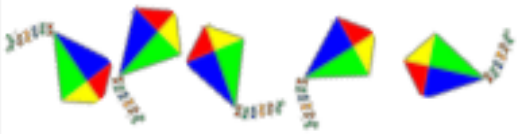	Draw a set of suns that has 1 less. How many suns?
How many hot air balloons? 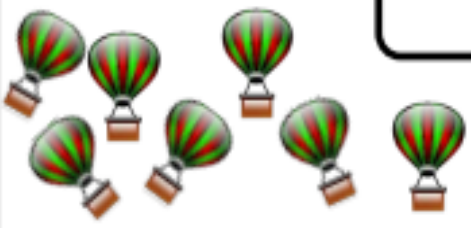	Draw a set of clouds that has 1 less. How many clouds?
How many octopi? 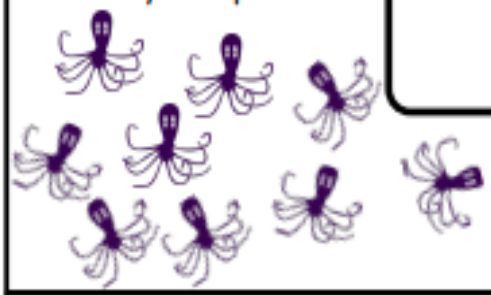	Draw a set of sharks that has 1 less. How many sharks?
How many chicks? 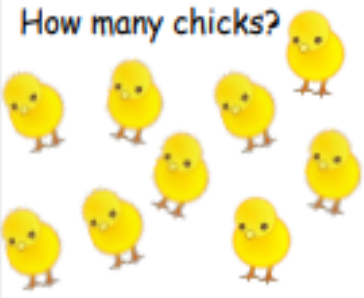	Draw a set of worms that has 1 less. How many worms?

Name_____ Week 23 Day 3 Date:_____

BCCS-B SUNY Cortland SUNY Morrisville

Module 3 Lesson 24 Problem Set Continued

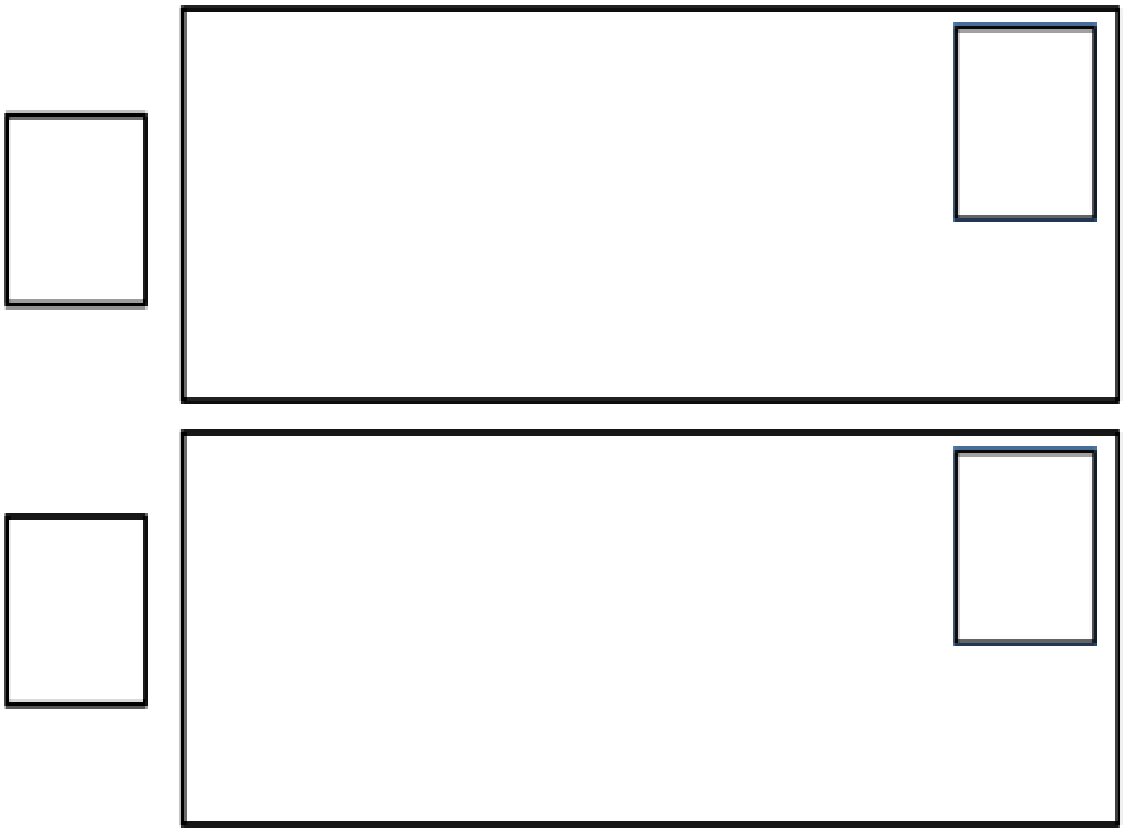

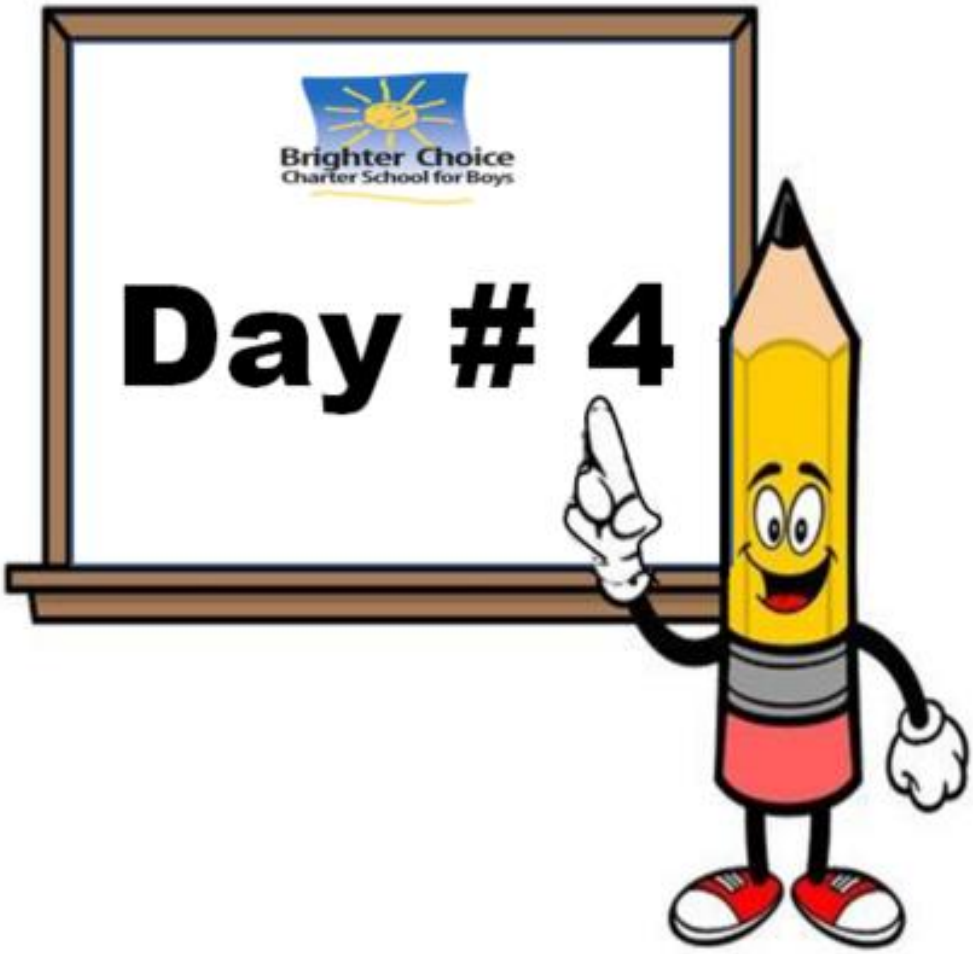

Directions: Roll the die. Draw the number of dots in the first box. Then, make a set of objects that has 1 less. Write the number in the box.

Brighter Choice
Charter School for Boys
Day # 4

Name_____ Week 23 Day 4 Date:_____

BCCS-B SUNY Cortland SUNY Morrisville

Module 3 Lesson 25 Problem Set

Directions: Count the objects in each line. Write how many in the box. Then, fill in the blanks below. Use the words more than to compare the numbers.

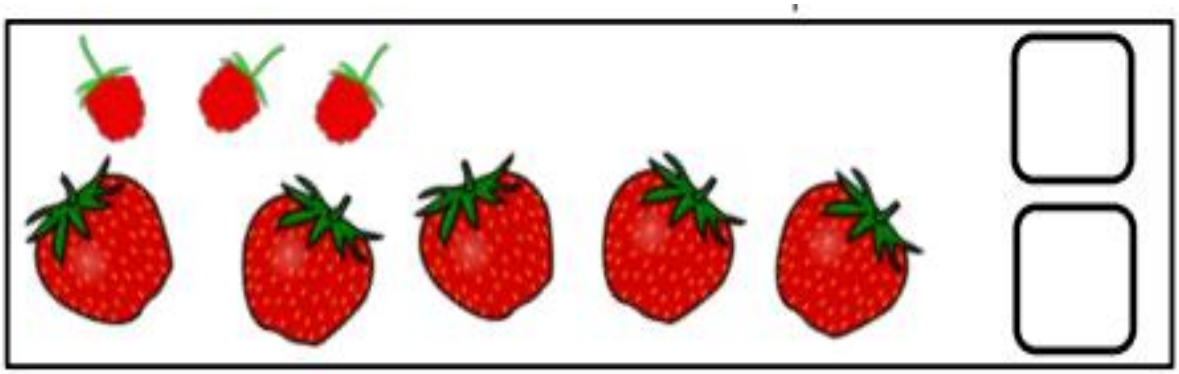

_____ is more than _____.

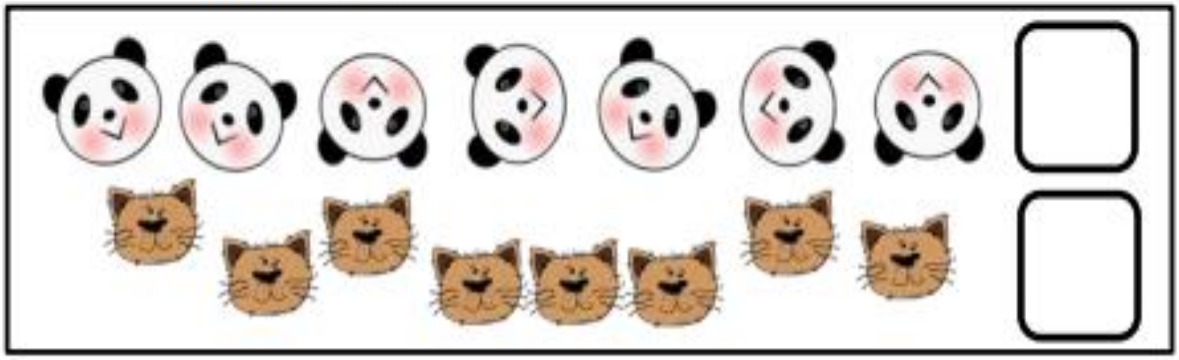

_____ is more than _____.

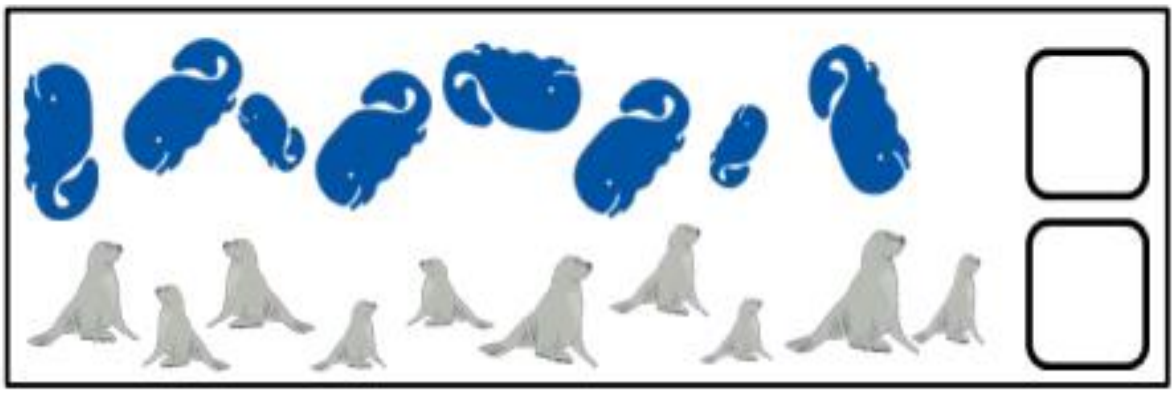

_____ is more than _____.

Name _____ 24

Kindergarten Math Remote Learning Packet

Week 24

Dear Educator,

My signature is proof that I have reviewed my scholar's work and supported him to the best of my ability to complete all assignments.

_____ _____

(Parent Signature) (Date)

Parents please note that all academic packets are also available on our website at www.brighterchoice.org under the heading "Remote Learning." All academic packet assignments are mandatory and must be completed by all scholars.

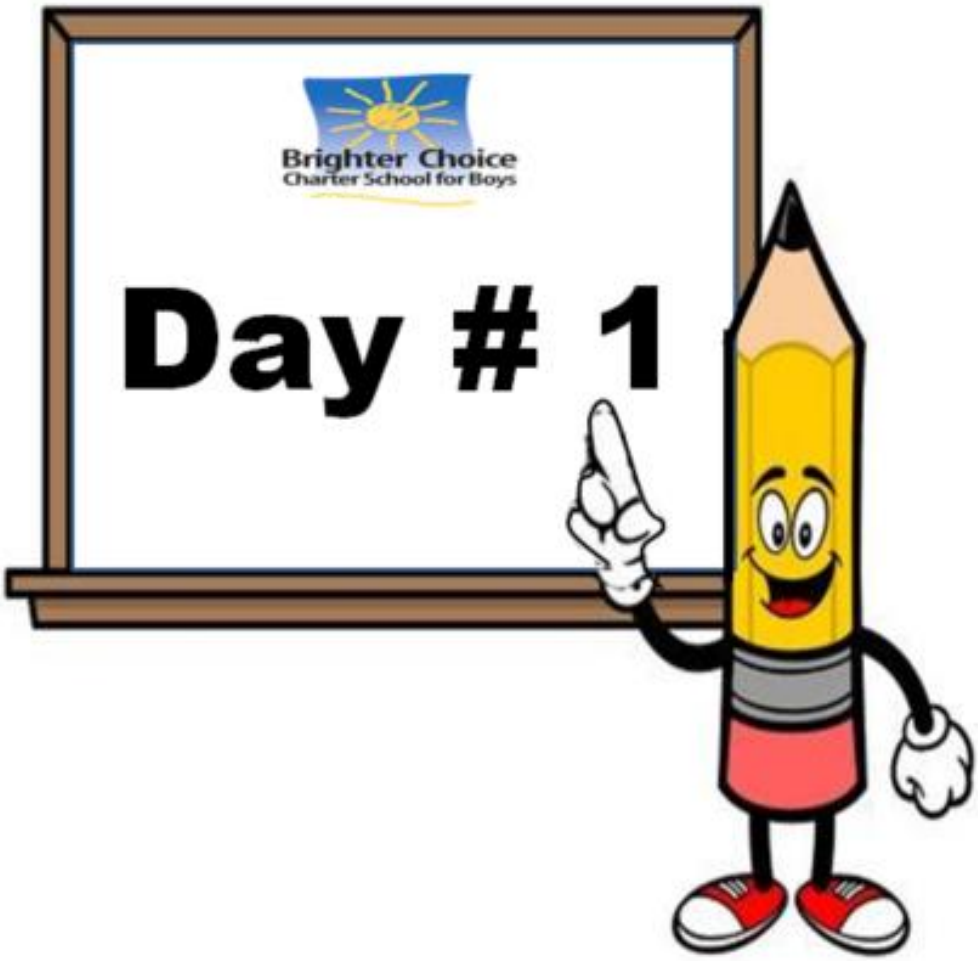
Brighter Choice
Charter School for Boys
Day # 1

Name_____ Week 24 Day 1 Date:_____

BCCS-B SUNY Cortland SUNY Morrisville

Module 3 Lesson 26 Problem Set

Directions: Count the objects in each line. Write how many in the box. Then, fill in the blanks below. Say your words less than out loud as you work.

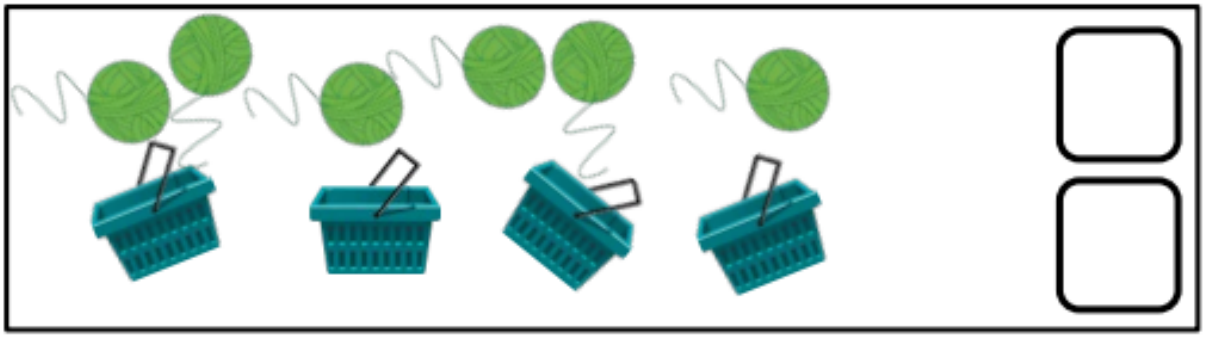

_____ is less than _____.

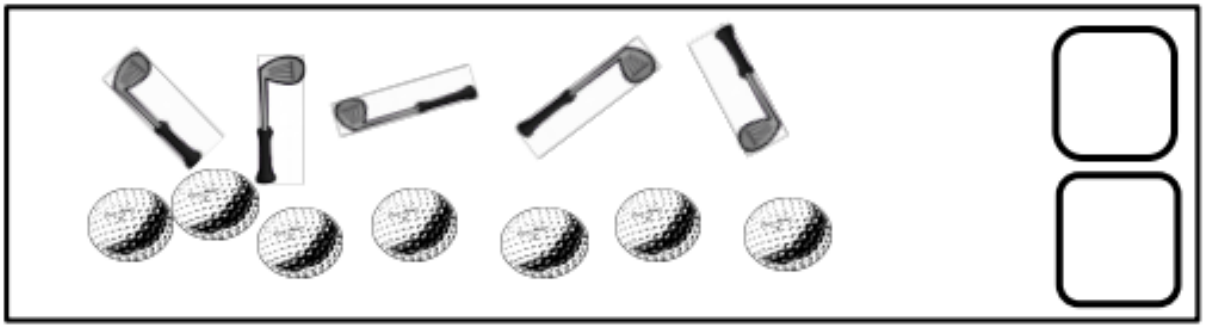

_____ is less than _____.

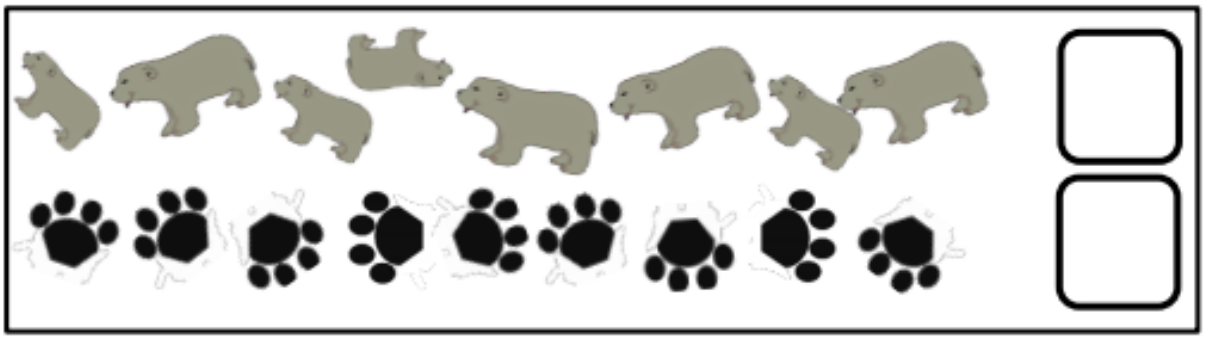

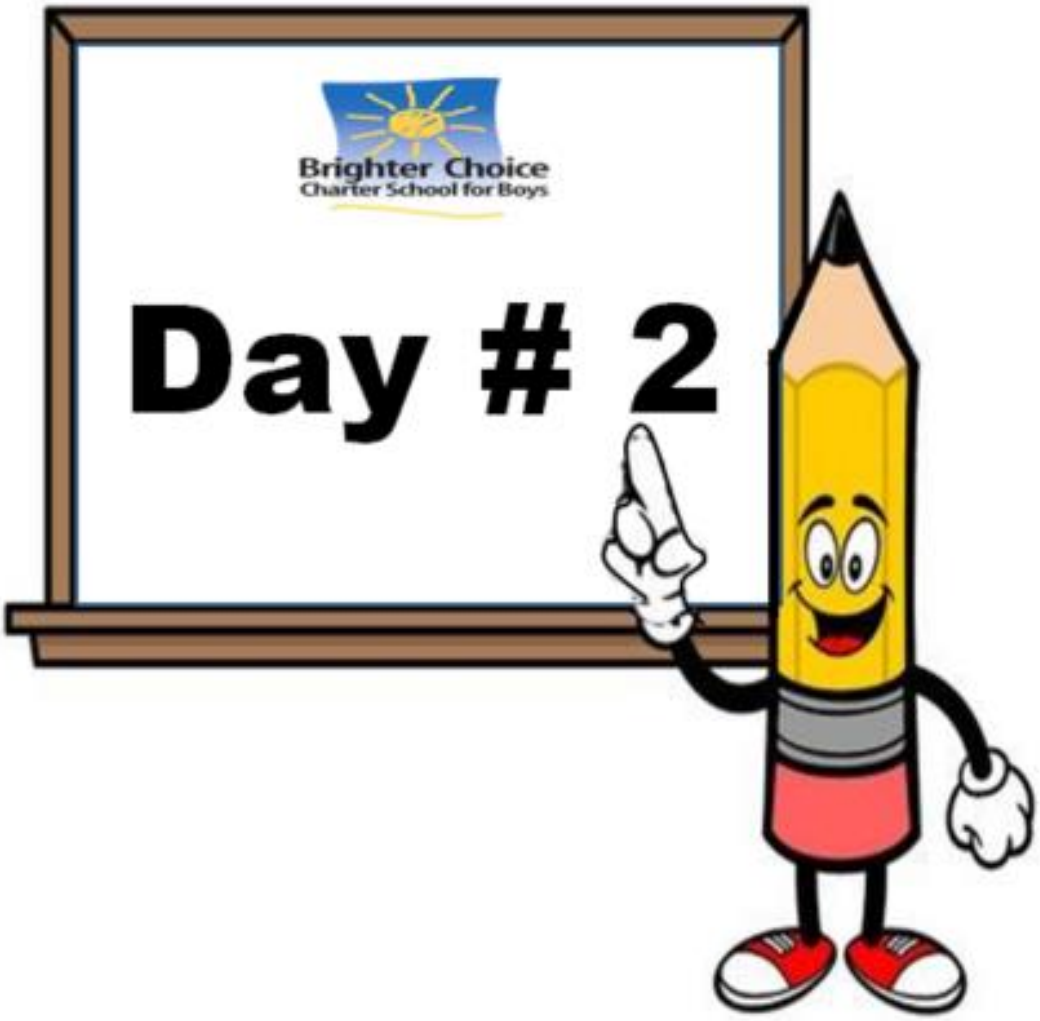
Brighter Choice
Charter School for Boys
Day # 2

Name_____ Week 24 Day 1 Date:_____

BCCS-B SUNY Cortland SUNY Morrisville

Module 3 Lesson 27 Problem Set

Draw a tower with more cubes. ____ is more than ____.	Draw a train with fewer cubes. ____is less than ____.	Draw a tower with more cubes. ____ is more than ____.

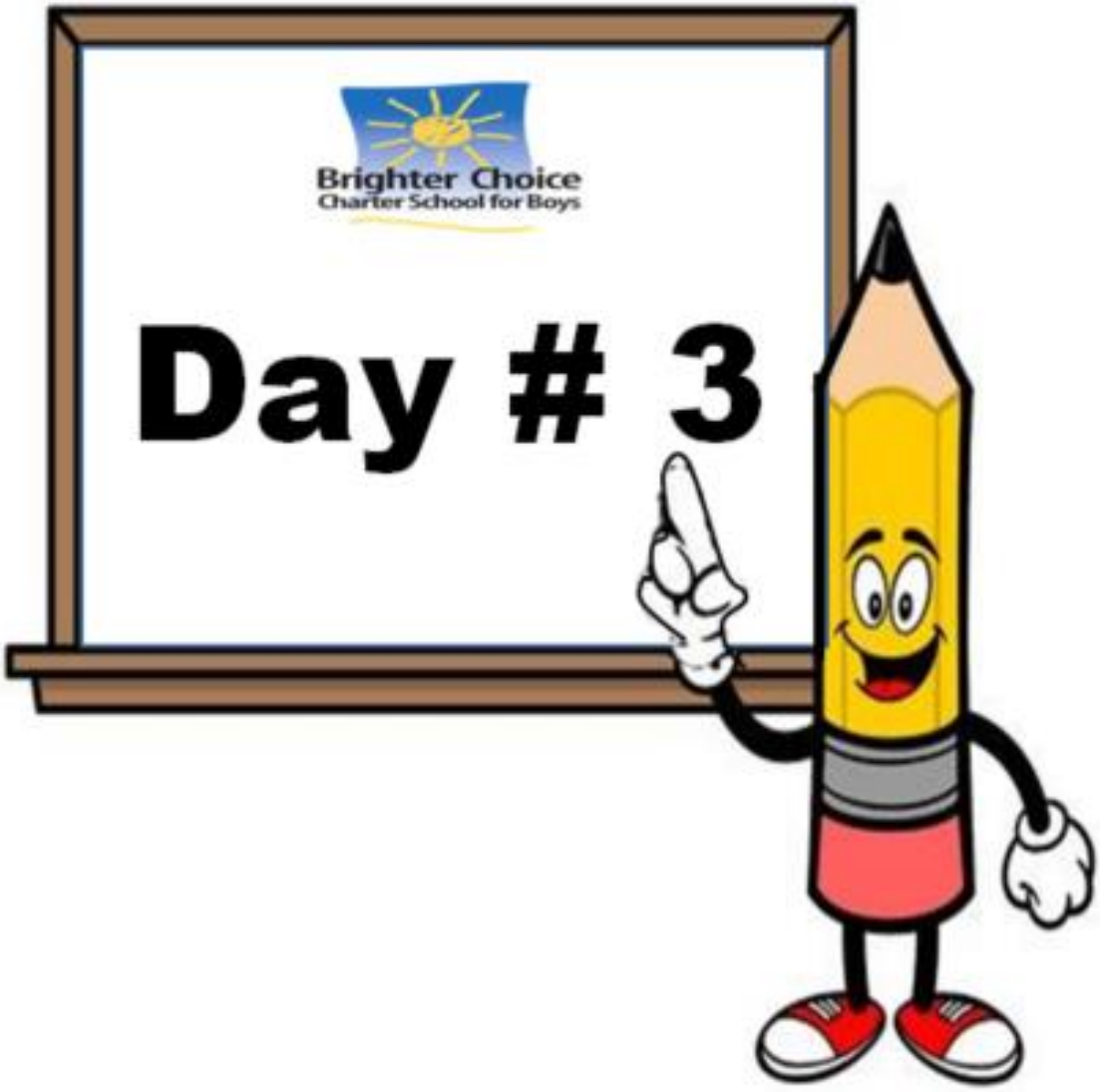

Draw a train. Draw another train with fewer cubes.

_____is more than _____. _____ is less than _____.

Brighter Choice
Charter School for Boys
Day # 3

Name_____ Week 24 Day 3 Date:_____

BCCS-B SUNY Cortland SUNY Morrisville

Module 3 Lesson 28 Hook/Sprint

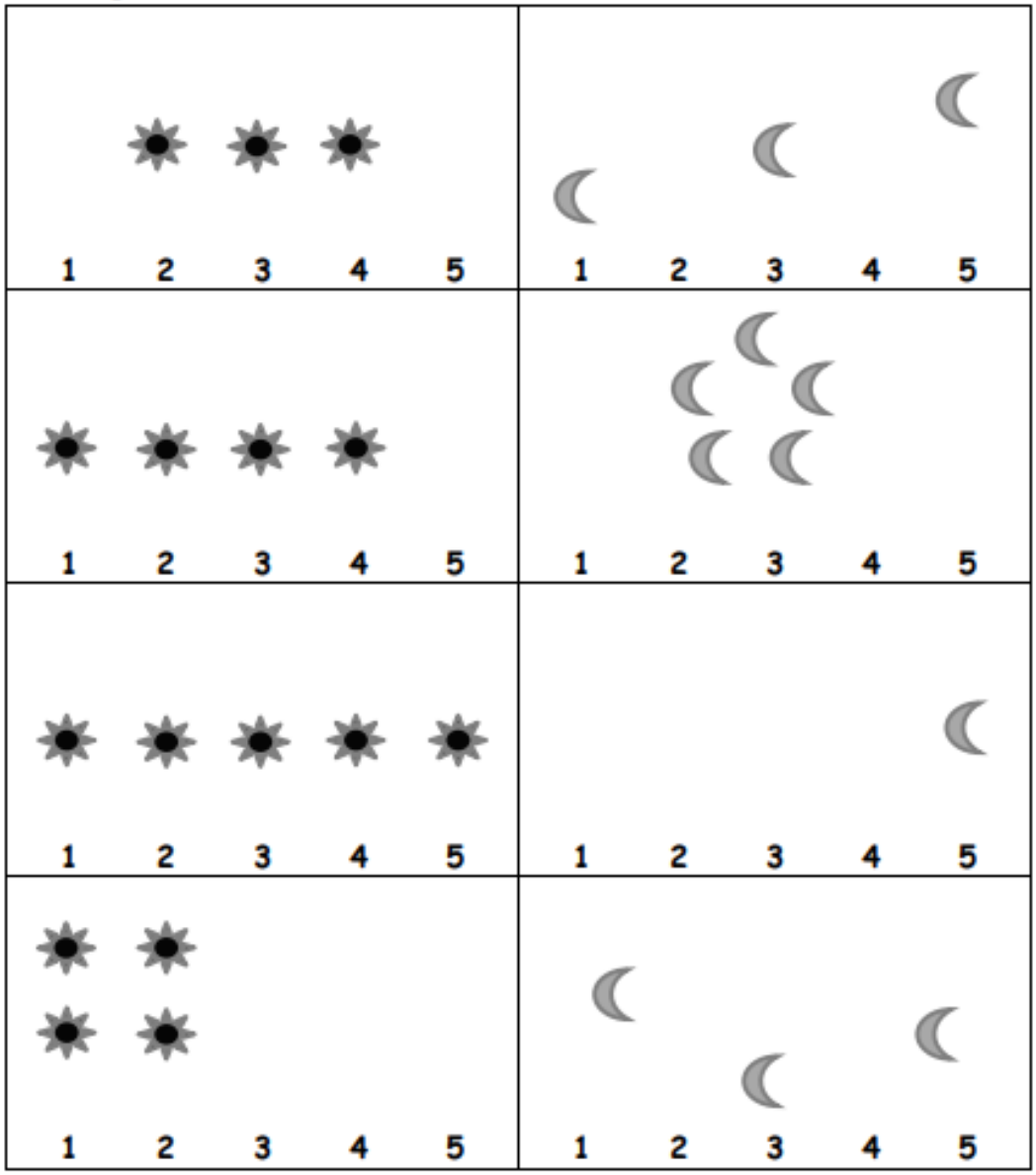

Counting to 5

Name_____ Week 24 Day 3 Date:_____

BCCS-B SUNY Cortland SUNY Morrisville

Module 3 Lesson 28 Problem Set

Directions: Visualize the number in Set A and Set B. Write the number in the sentences.

3	5
Set A	Set B

_____ is more than _____.

_____ is less than _____.

7	6
Set A	Set B

_____ is more than _____.

_____ is less than _____.

Name_____ Week 24 Day 3 Date:_____

BCCS-B SUNY Cortland SUNY Morrisville

Module 3 Lesson 28 Problem Set Continued

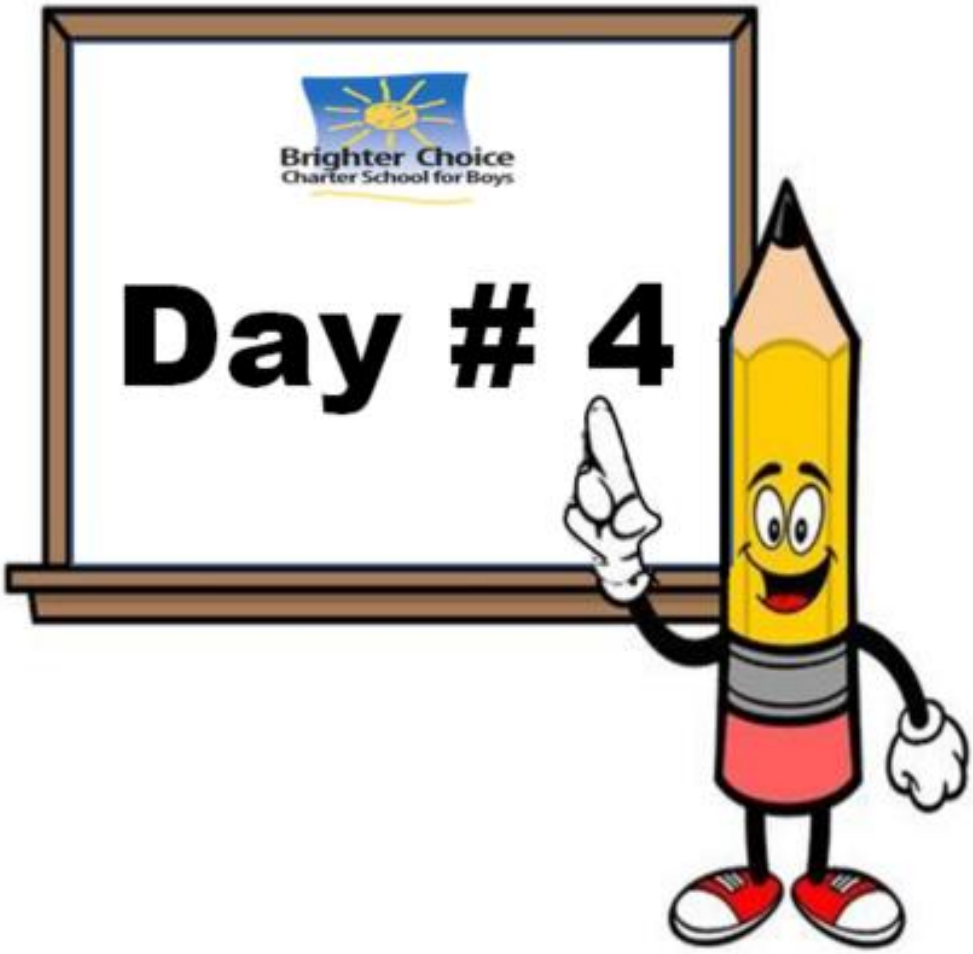

Directions: Visualize the number in Set A and Set B. Write the number in the sentences.

8	6
Set A	Set B

_____ is more than _____.

_____ is less than _____.

9	10
Set A	Set B

_____ is more than _____.

_____ is less than _____.

Brighter Choice
Charter School for Boys
Day # 4

Name_____ Week 24 Day 4 Date:_____

BCCS-B SUNY Cortland SUNY Morrisville

Module 3 Lesson 29 Recording Sheet/Problem Set

My Capacity Museum!

my capacity museum recording sheet