Name _____ 32

Kindergarten Math Remote Learning Packet

Week 32

Dear Educator,

My signature is proof that I have reviewed my scholar's work and supported him to the best of my ability to complete all assignments.

_____ (Parent Signature)

_____ (Date)

Parents please note that all academic packets are also available on our website at www.brighterchoice.org under the heading "Remote Learning." All academic packet assignments are mandatory and must be completed by all scholars.

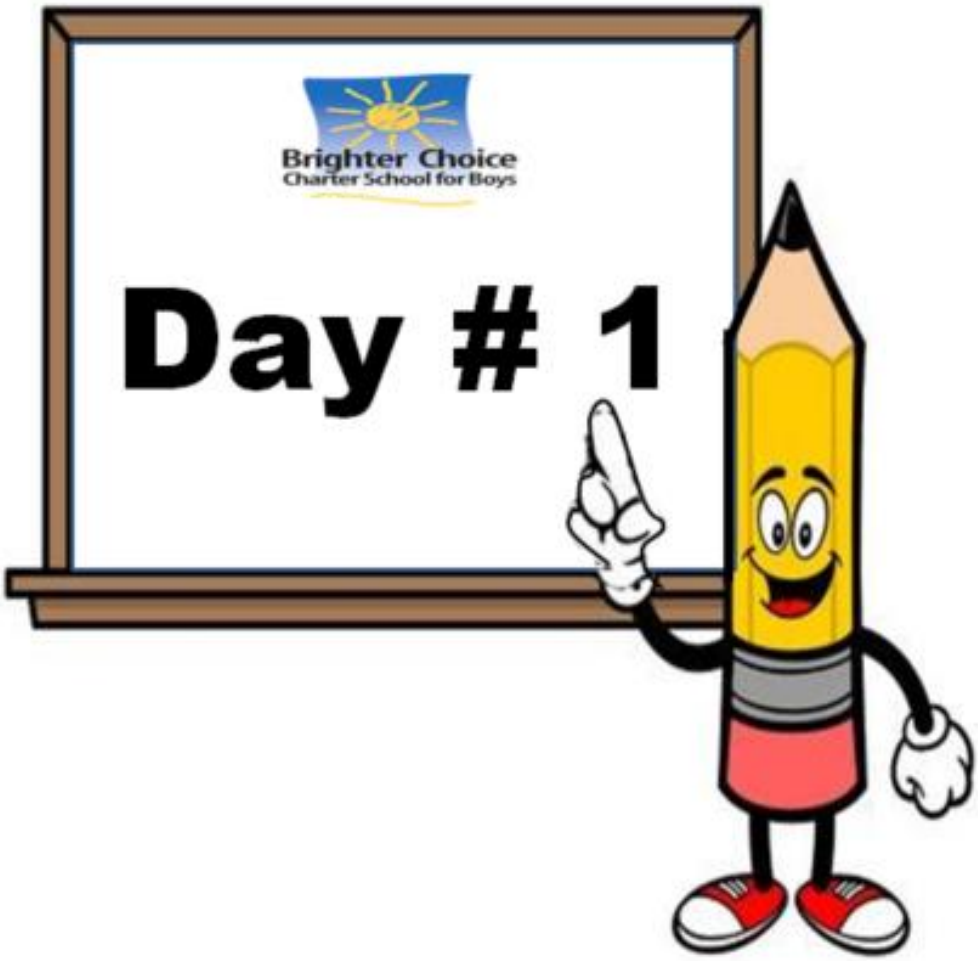
Brighter Choice
Charter School for Boys
Day # 1

Name_____Week 32 Day 1 Date:_____

BCCS-B SUNY Cortland SUNY Morrisville

Module 4 Lesson 21 Problem Set

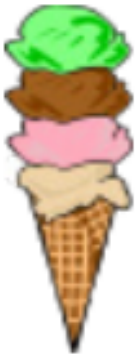

Tyler bought a cone with 4 scoops. He ate 1 scoop. Cross out 1 scoop. How many scoops were left?

4 - 1 = ☐

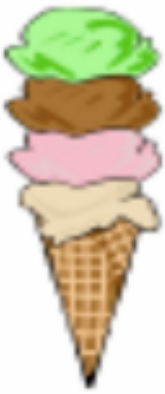

Eva ate ice cream, too. She ate 2 scoops. How many scoops were left?

4 - 2 = ☐

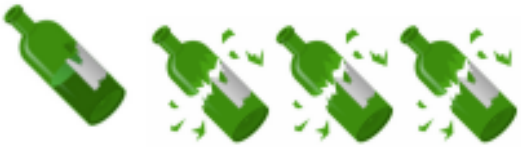

There were 4 bottles. 3 of them broke. How many bottles were left?

4 - 3 = ☐

Name_____Week 32 Day 1 Date:_____

BCCS-B SUNY Cortland SUNY Morrisville

Module 4 Lesson 21 Problem Set Continued

Anthony had 5 erasers in his pencil box. He dropped his pencil box, and 4 erasers fell on the floor. How many erasers are in Anthony's pencil box now? Draw the erasers, and fill in the number sentence.

5 - 4 = ☐

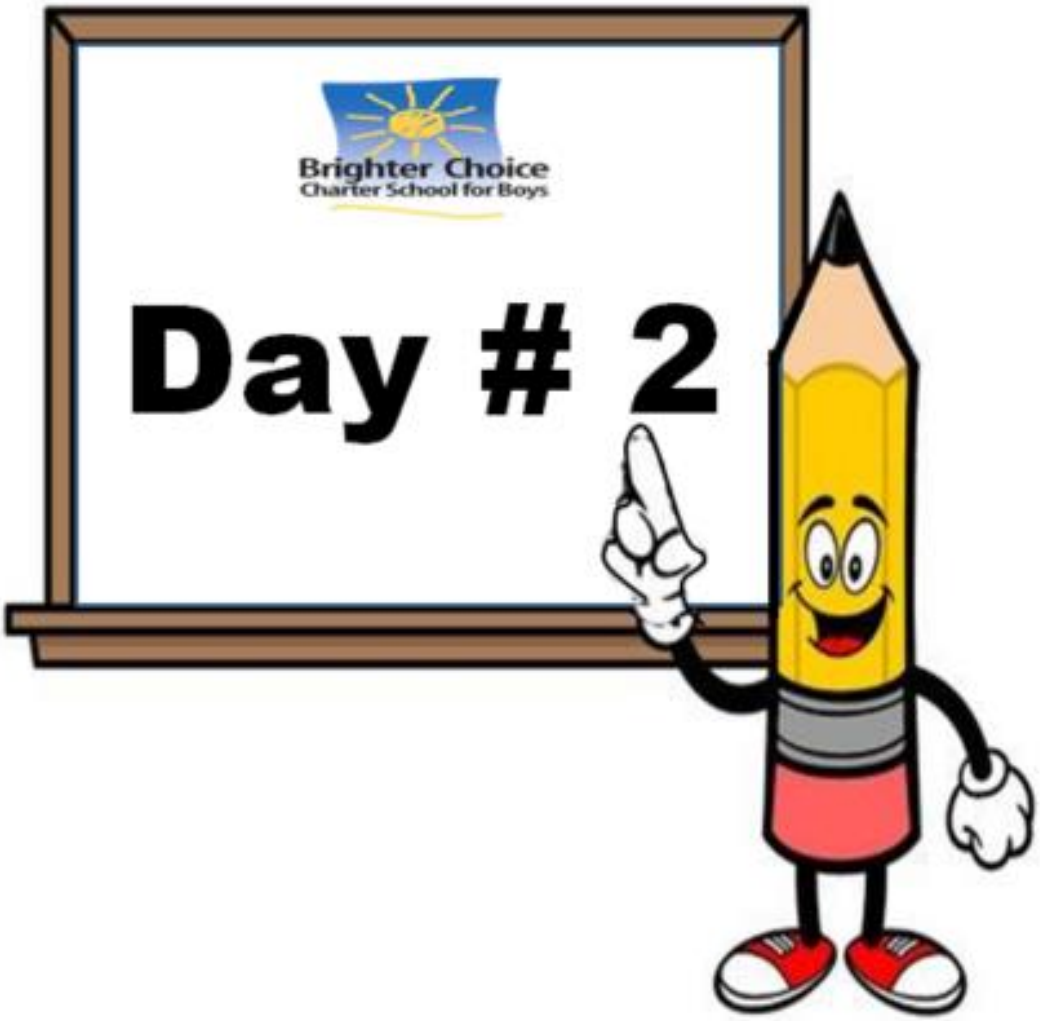
Brighter Choice
Charter School for Boys
Day # 2

Name_____ Week 32 Day 2 Date:_____

BCCS-B SUNY Cortland SUNY Morrisville

Module 4 Lesson 22 Sprint

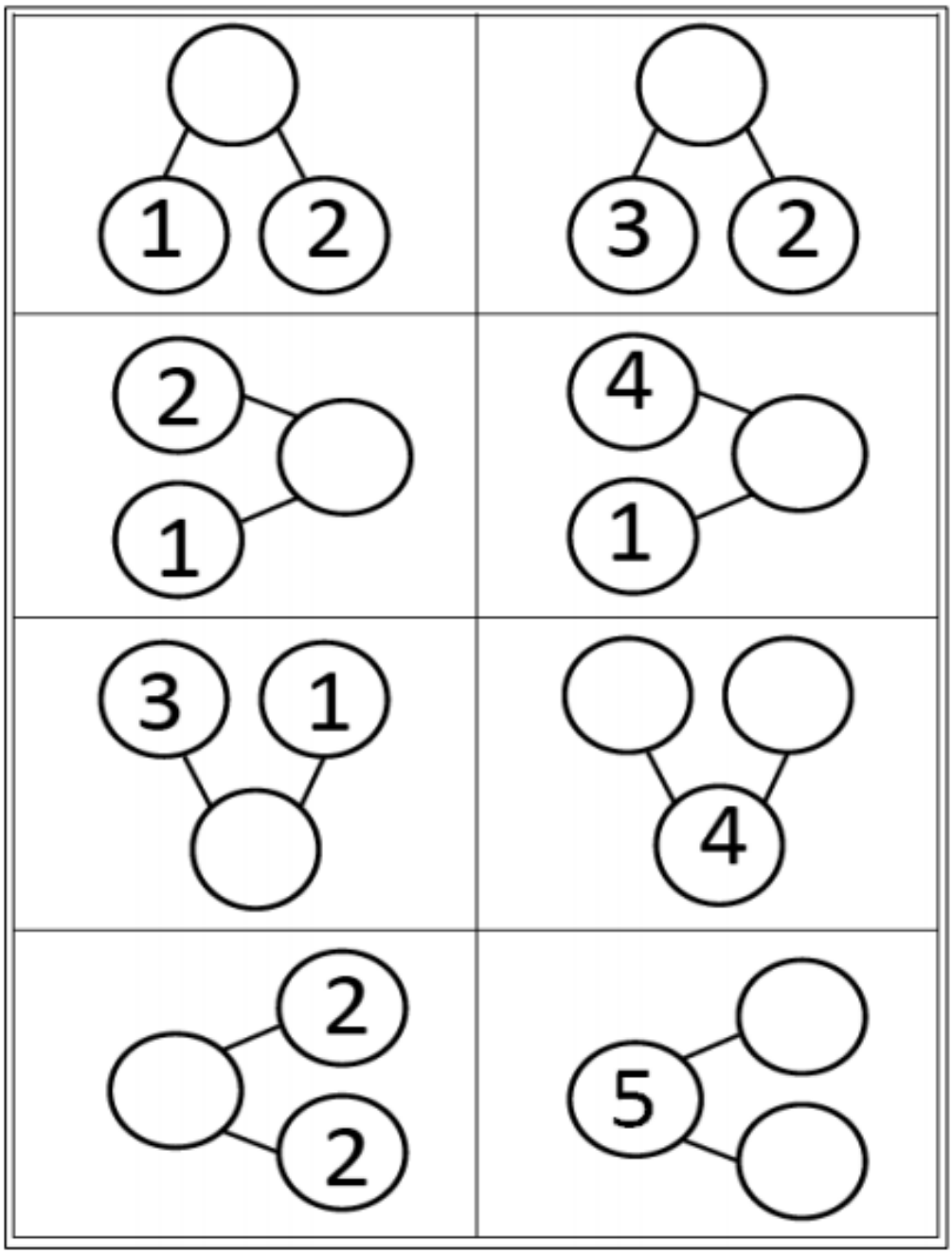

Complete the number bond.

Name_____ Week 32 Day 2 Date:_____

BCCS-B SUNY Cortland SUNY Morrisville

Module 4 Lesson 22 Sprint #2

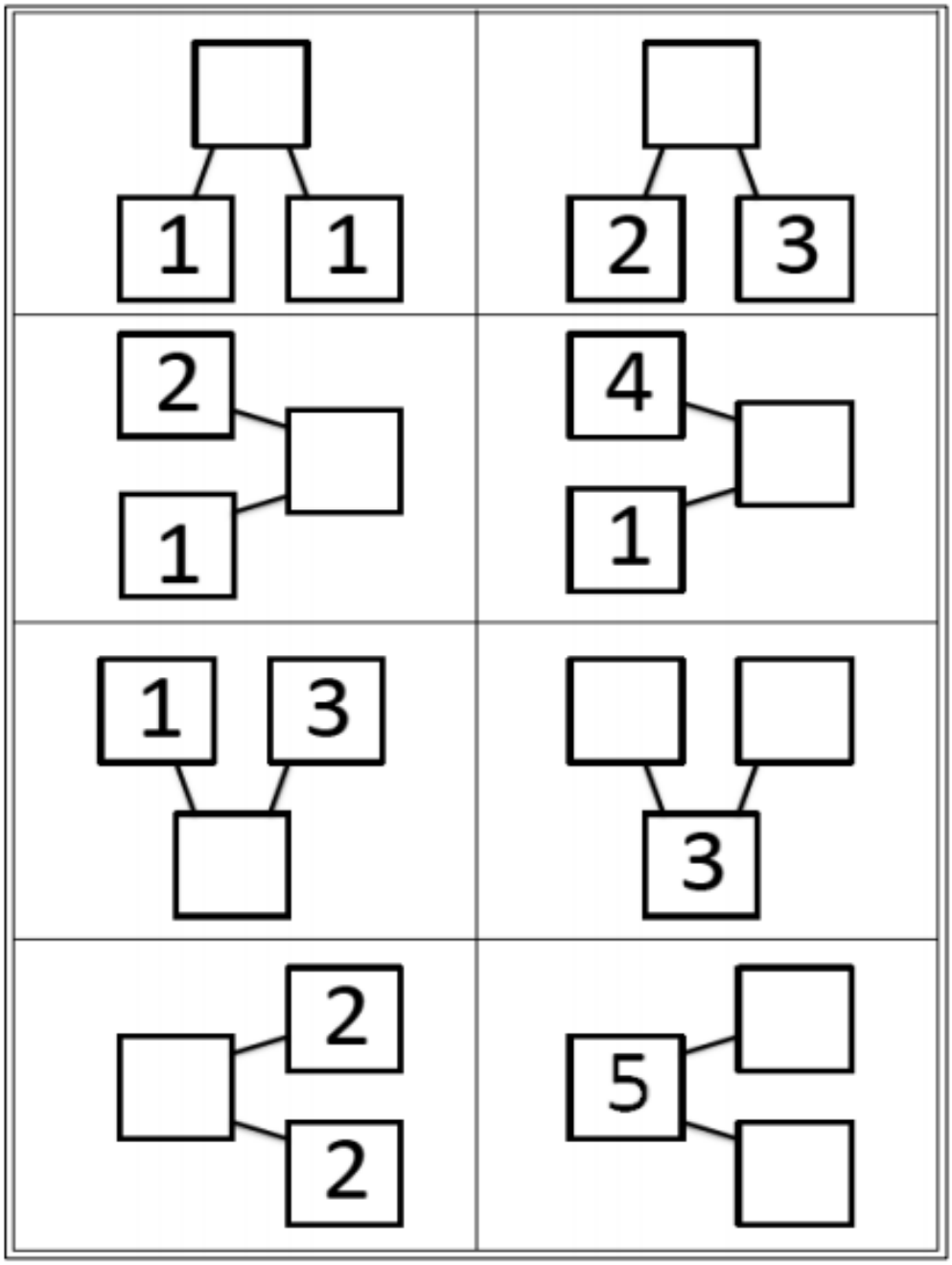

Complete the number bond.

Name_____ Week 32 Day 2 Date:_____

BCCS-B SUNY Cortland SUNY Morrisville

Module 4 Lesson 22 Problem Set

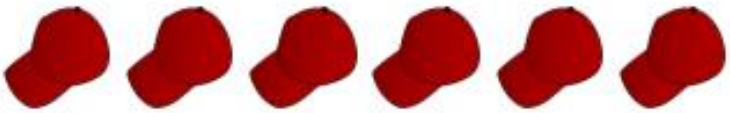

Fill in the number bonds.

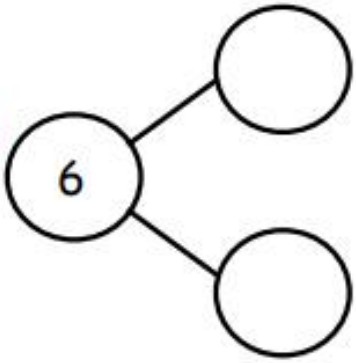

Cross out 1 hat.

6 - 1 = 5

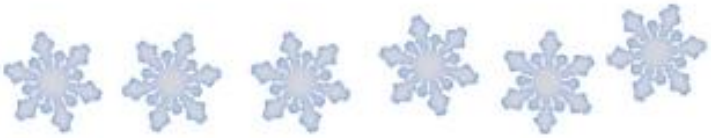

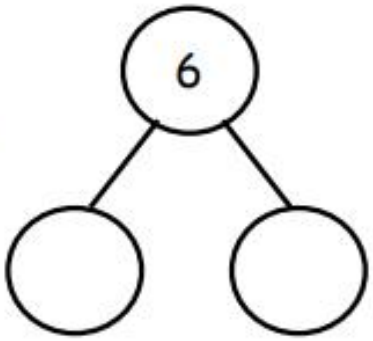

Cross out 5 snowflakes.

6 - 5 = 1

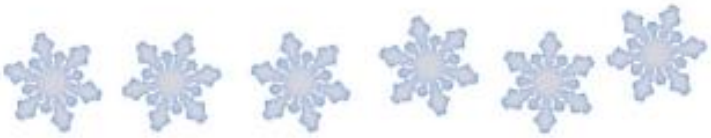

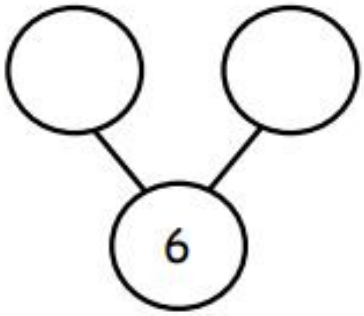

Cross out 2 snowflakes.

6 - 2 = 4

Name_____ Week 32 Day 2 Date:_____

BCCS-B SUNY Cortland SUNY Morrisville

Module 4 Lesson 22 Problem Set Continued

Fill in the number sentences and the number bonds.

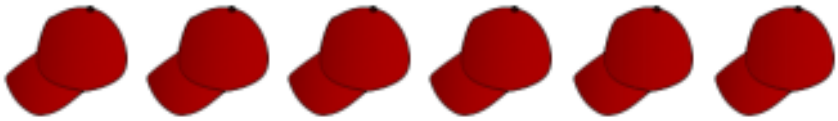

Take away 3 hats.

6 - ☐ = ☐

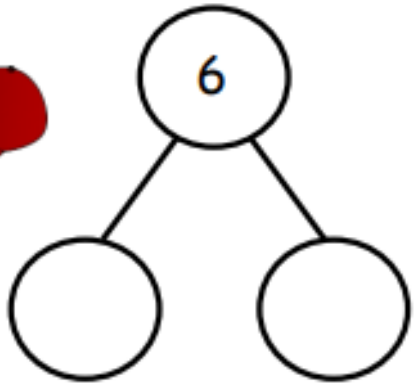

Take away 4 cubes.

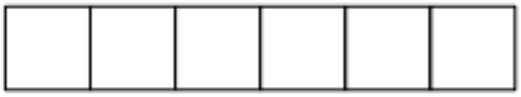

6 - ☐ = ☐

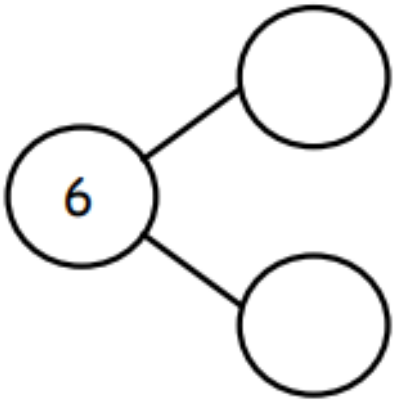

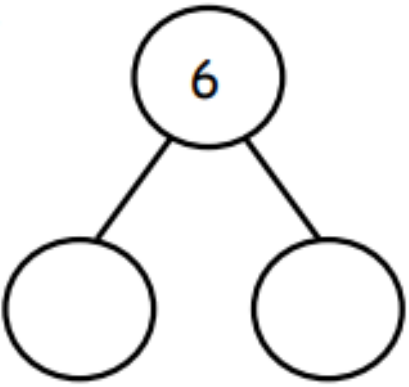

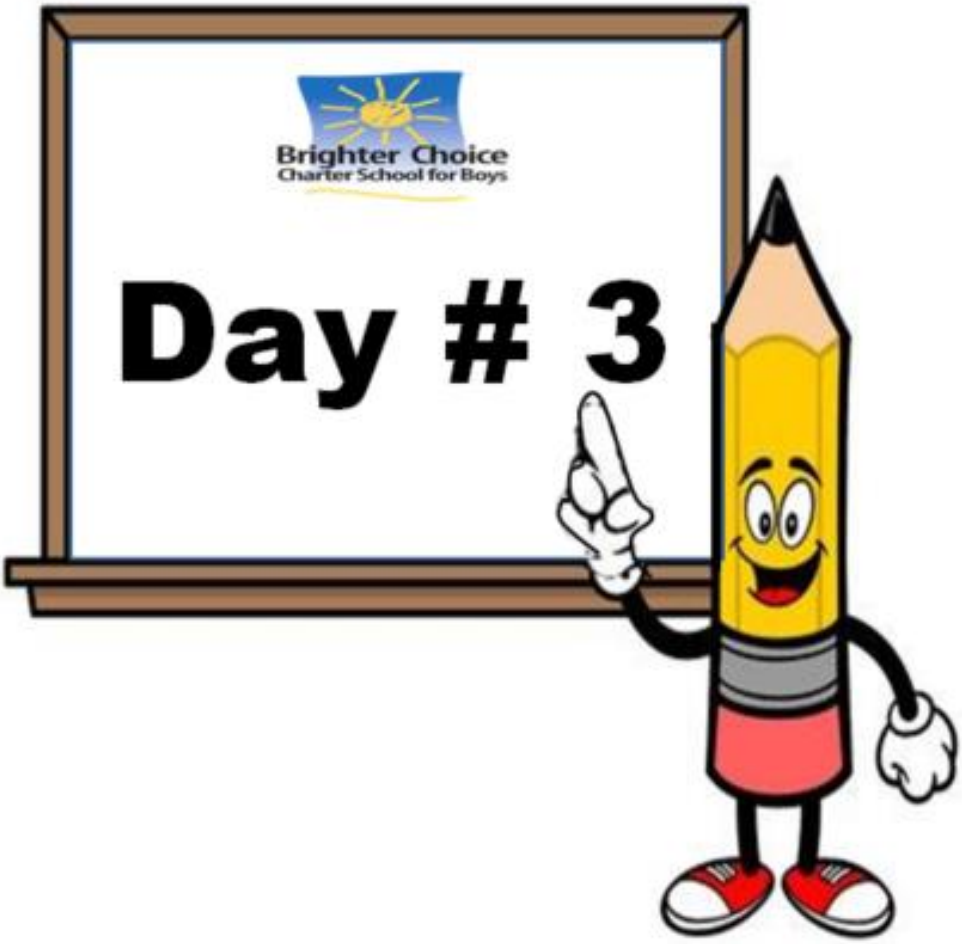

Draw 6 circles in a 5-group. Take away 2 circles.

☐ - ☐ = ☐

Brighter Choice
Charter School for Boys
Day # 3

Name_____ Week 32 Day 3 Date:_____

BCCS-B SUNY Cortland SUNY Morrisville

Module 4 Lesson 23 Problem Set

Say the number sentence. Fill in the blanks. Cross out the number.

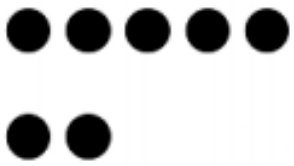

Cross out 2 dots.

7 - 2 = ☐

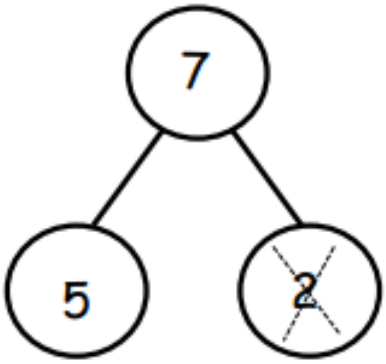

Cross out 5 dots.

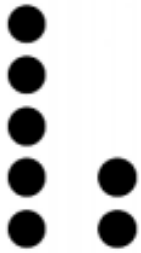

7 - 5 = ☐

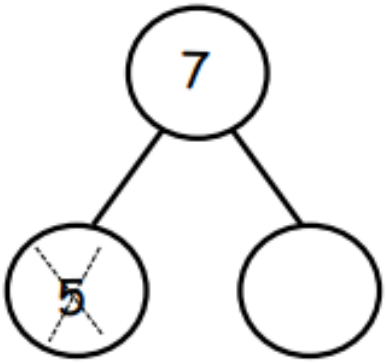

Cross out 4 dots.

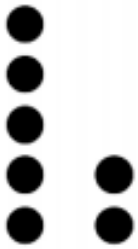

7 - 4 = ☐

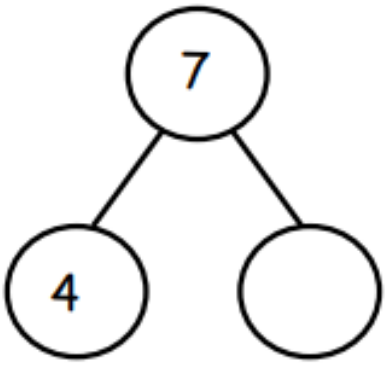

Name_____ Week 32 Day 3 Date:_____

BCCS-B SUNY Cortland SUNY Morrisville

Module 4 Lesson 23 Problem Set Continued

Draw and fill in the number bond and number sentence.
Draw 7 dots. Cross out 2 dots.

7 - 2 = ☐

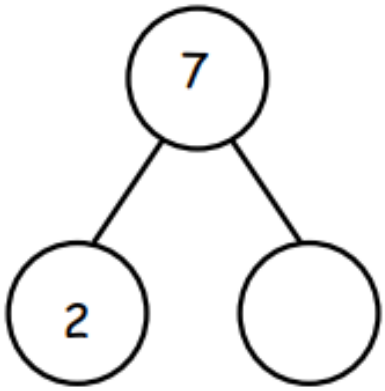

Draw 7 dots in a 5-group. Cross out 3 dots.

7 - ☐ = ☐

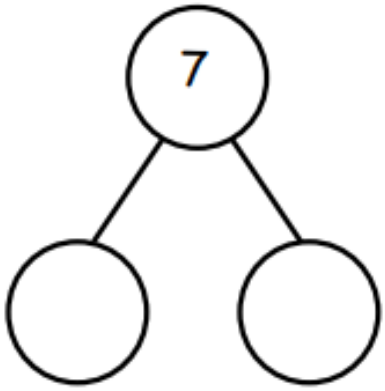

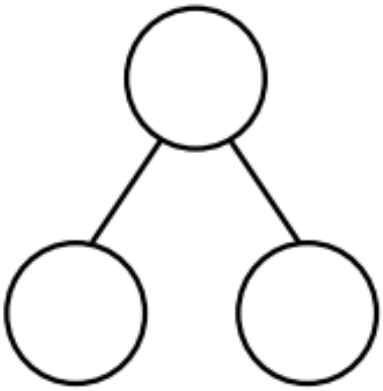

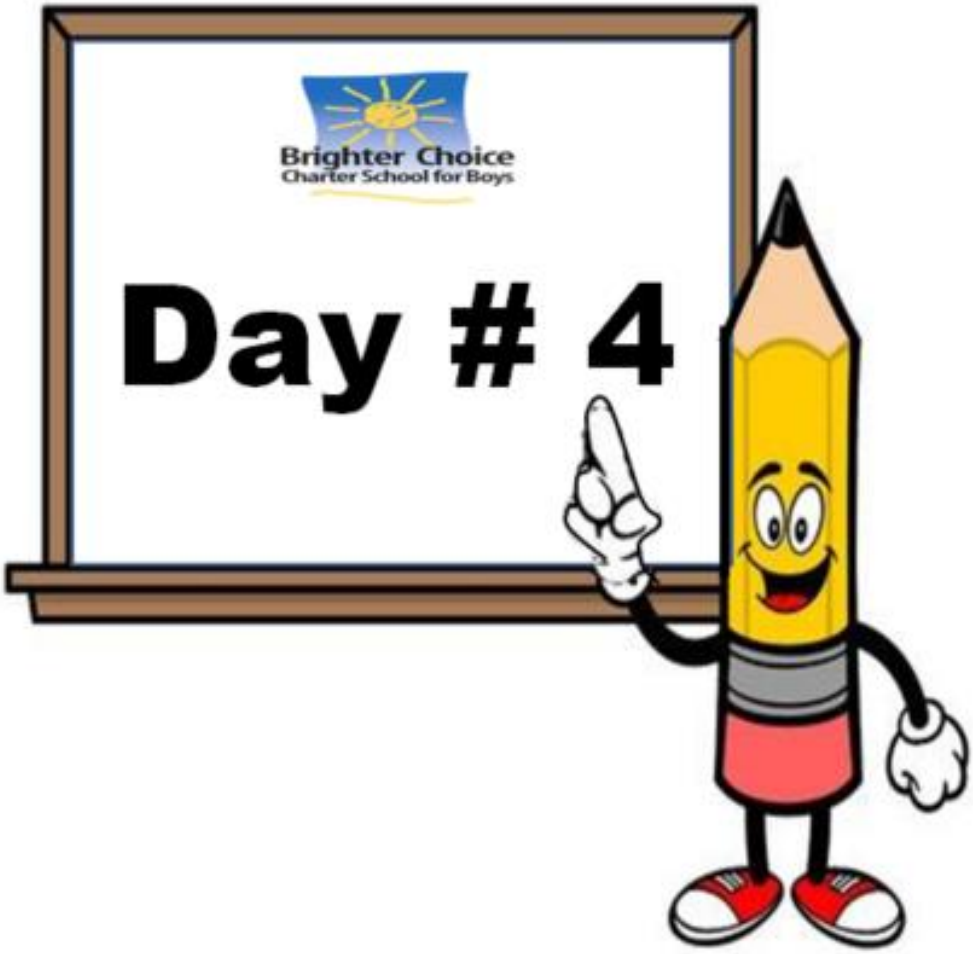

Draw 7 dots in a 5-group. Cross out 4 dots.

☐ - ☐ = ☐

Brighter Choice
Charter School for Boys
Day # 4

Name_____ Week 32 Day Date:_____

BCCS-B SUNY Cortland SUNY Morrisville

Module 4 Lesson 24 Problem Set

Fill in the number sentences and number bonds.

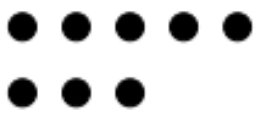

Put an X on 3 dots.

8 - ☐ = ☐

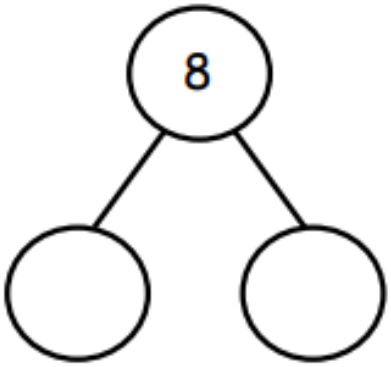

Put an X on 5 dots.

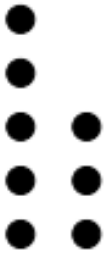

☐ - ☐ = ☐

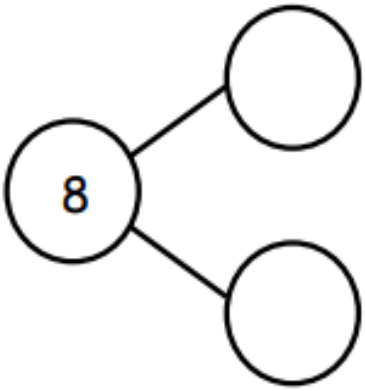

Put an X on some dots.

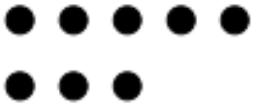

☐ - ☐ = ☐

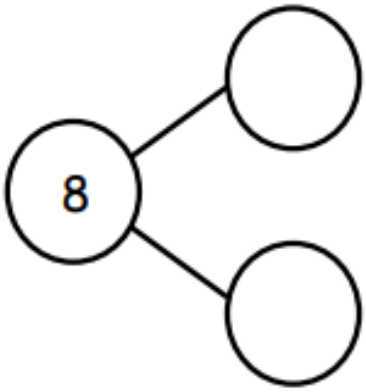

Name_____ Week 32 Day Date:_____

BCCS-B SUNY Cortland SUNY Morrisville

Module 4 Lesson 24 Problem Set Continued

Draw 8 dots. Put an X on 1 dot.

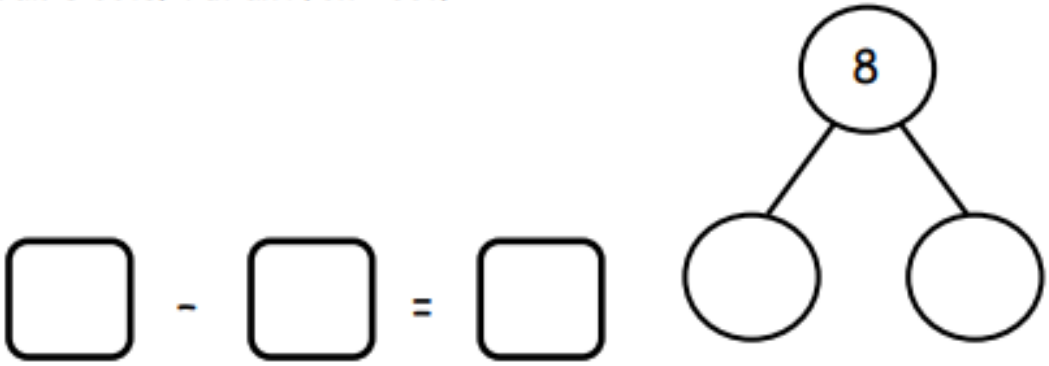

Draw 8 dots in a 5-group. Put an X on 7 dots.

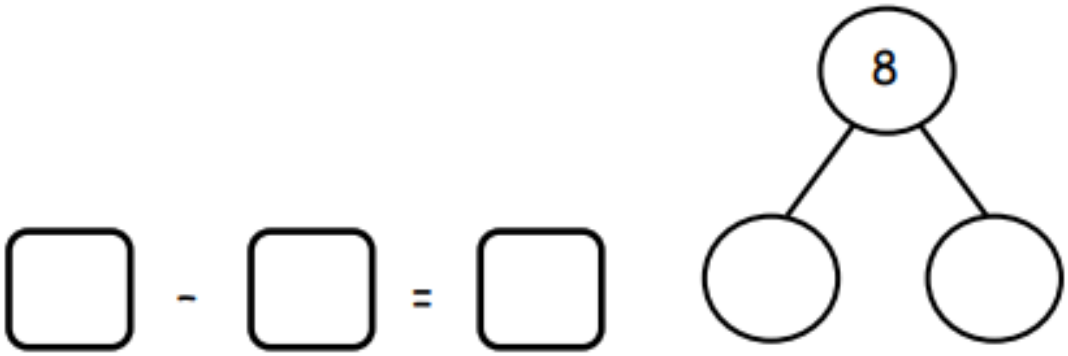

Draw 8 dots in a 5-group. Put an X on some dots.

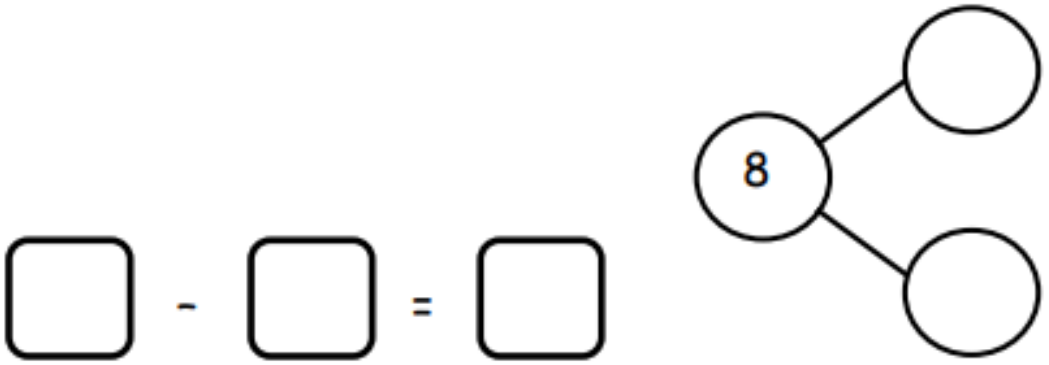

Name _____

33

Kindergarten Math Remote Learning Packet

Week 33

Dear Educator,

My signature is proof that I have reviewed my scholar's work and supported him to the best of my ability to complete all assignments.

_____ _____

(Parent Signature) (Date)

Parents please note that all academic packets are also available on our website at www.brighterchoice.org under the heading "Remote Learning." All academic packet assignments are mandatory and must be completed by all scholars.

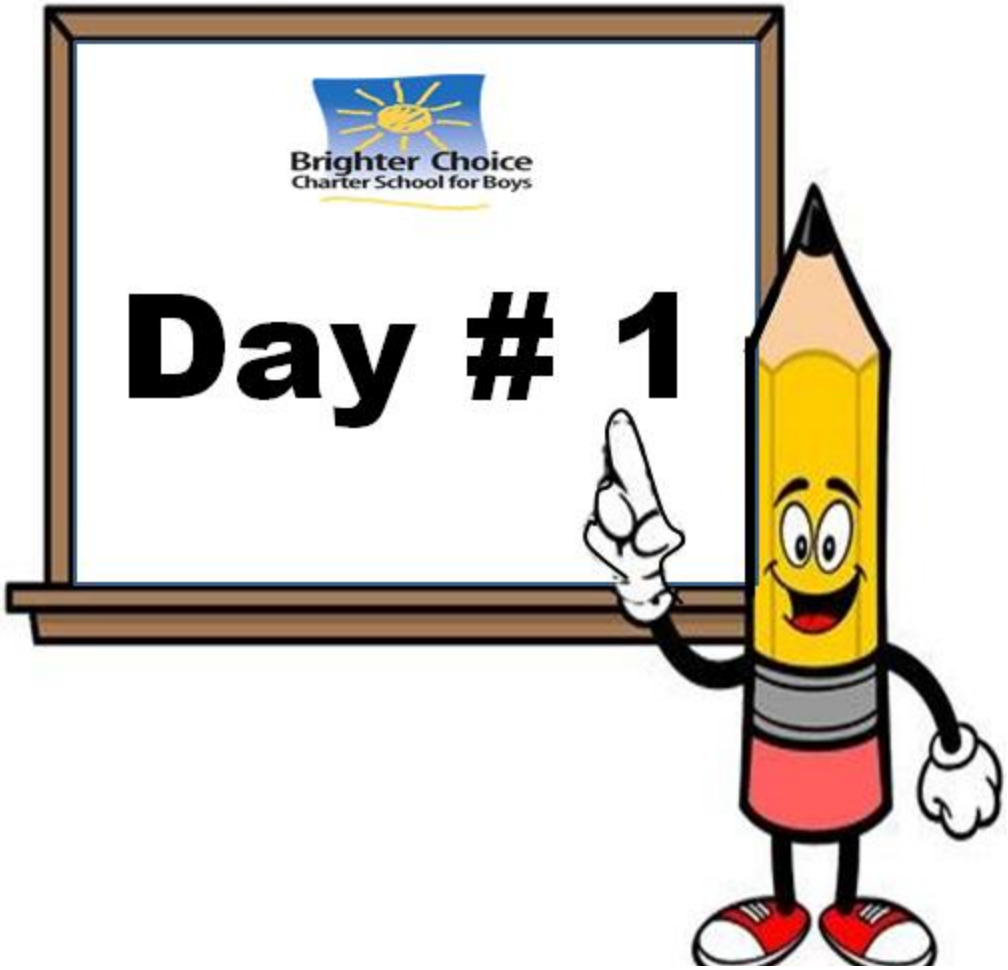

Mid Module 4 Assessment

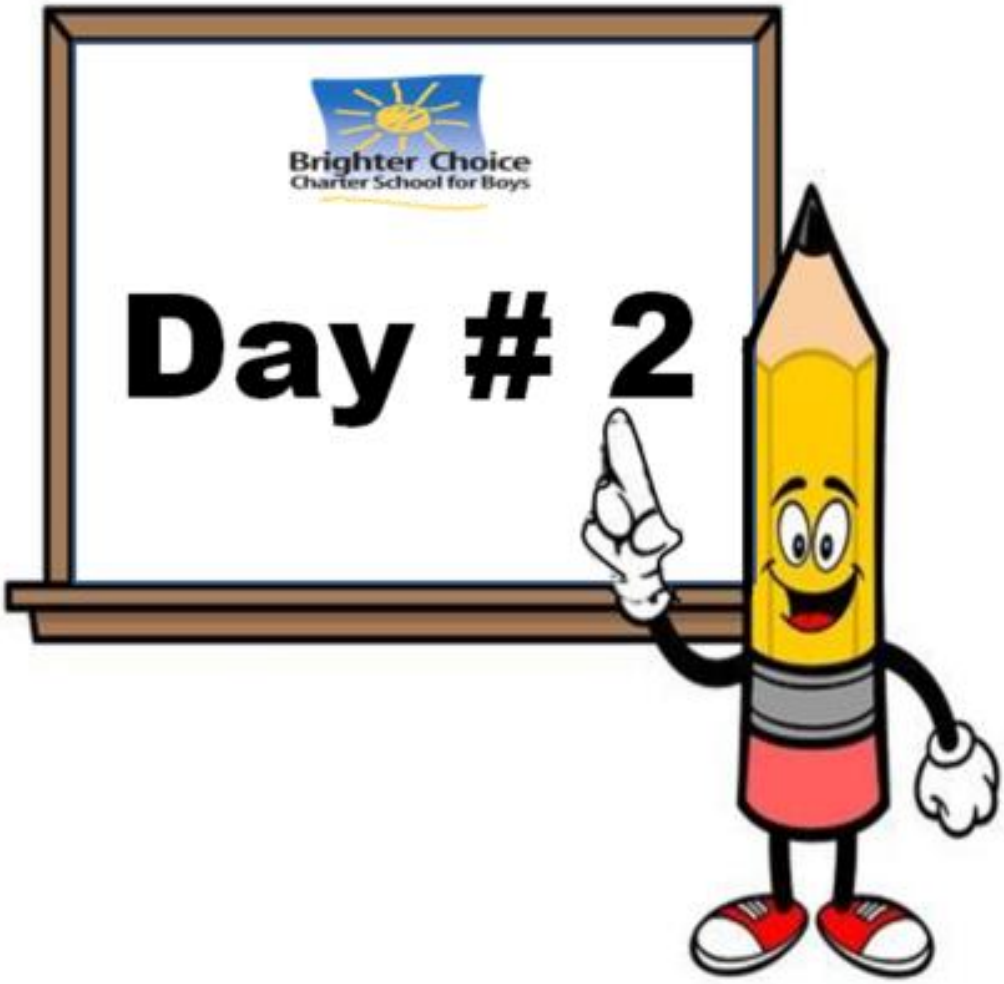
Brighter Choice
Charter School for Boys
Day # 2

Name_____Week 33 Day 2 Date:_____

BCCS-B SUNY Cortland SUNY Morrisville

Module 4 Lesson 25 Problem Set

There are 9 shirts. Color some with polka dots and the rest with stripes. Fill in the number bond.

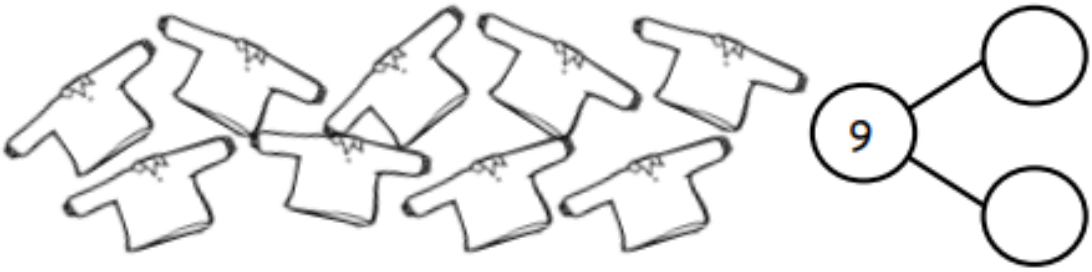

There are 9 flowers. Color some yellow and the rest red. Fill in the number bond.

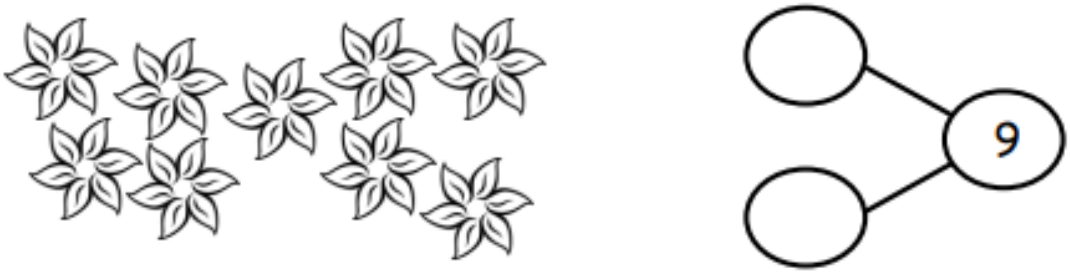

There are 9 hats. Color some brown and the rest green. Fill in the number bond.

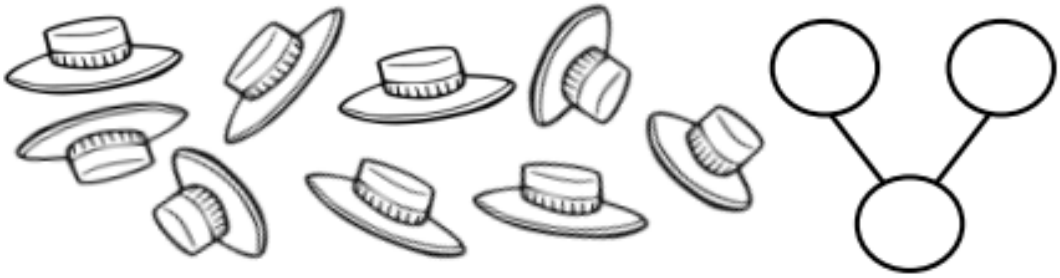

Name_____Week 33 Day 2 Date:_____

BCCS-B SUNY Cortland SUNY Morrisville

Module 4 Lesson 25 Problem Set Continued

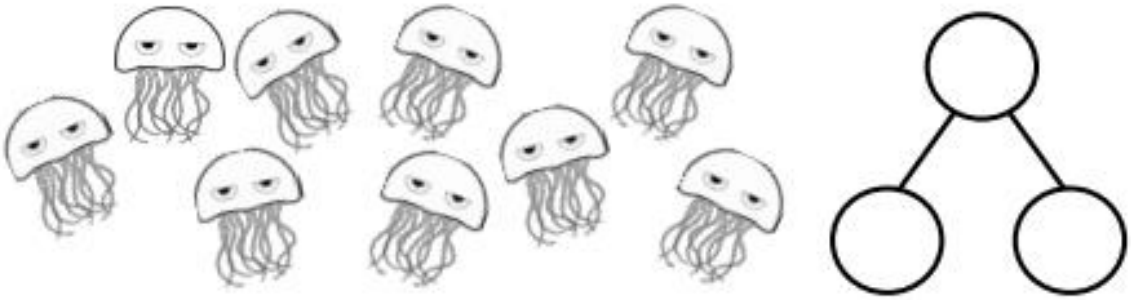

There are 9 jellyfish. Color some blue and the rest a different color. Fill in the number bond.

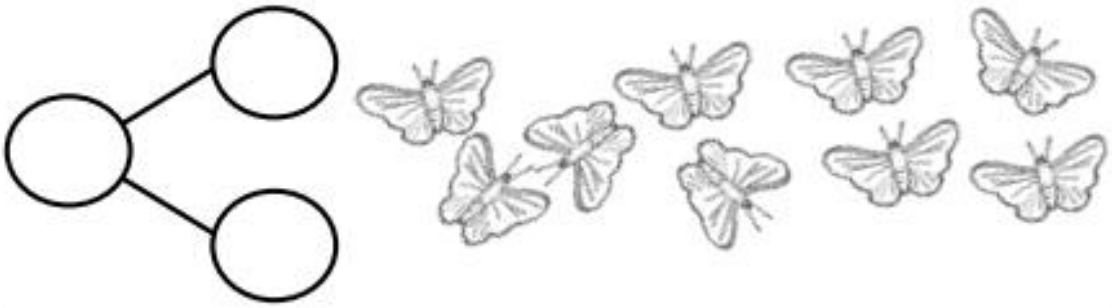

There are 9 butterflies. Color some butterflies orange and the rest a different color. Fill in the number bond.

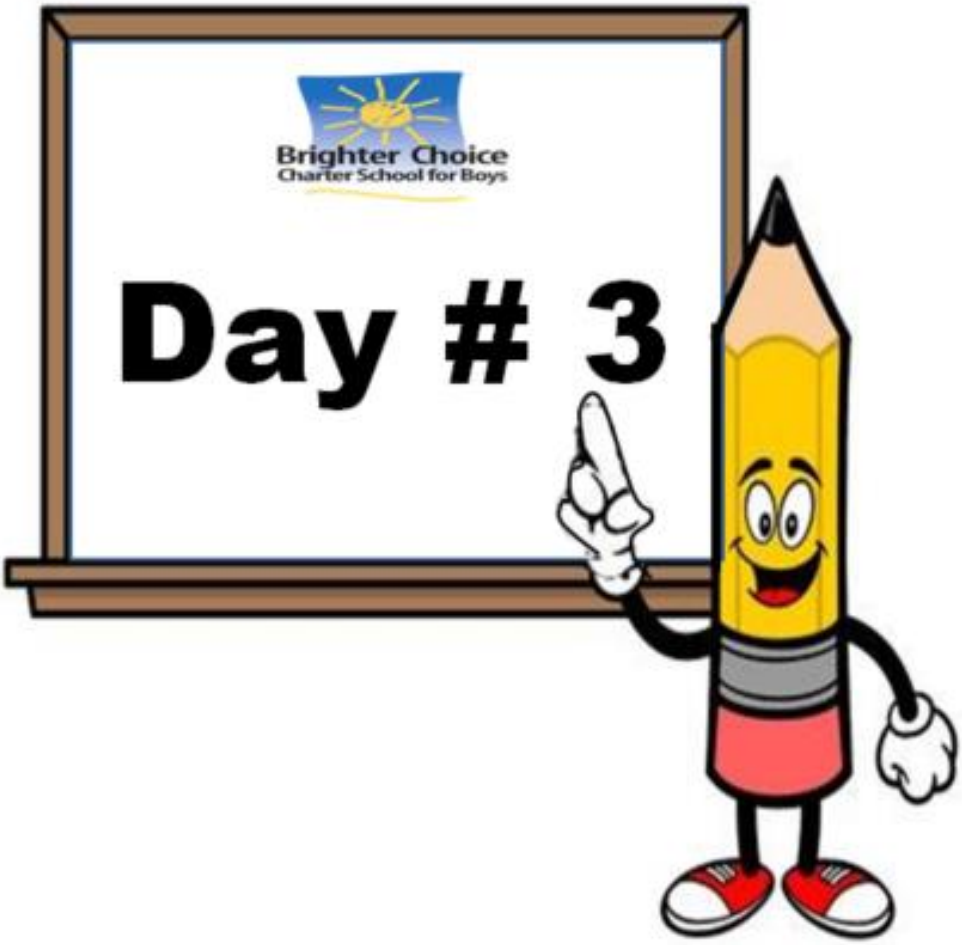

Draw 9 balloons. Color some red and the rest blue. Make a number bond to match your drawing.

Brighter Choice
Charter School for Boys
Day # 3

Name_____Week 33 Day 3 Date:_____

BCCS-B SUNY Cortland SUNY Morrisville

Module 4 Lesson 26 Problem Set

The squares below represent cube sticks.

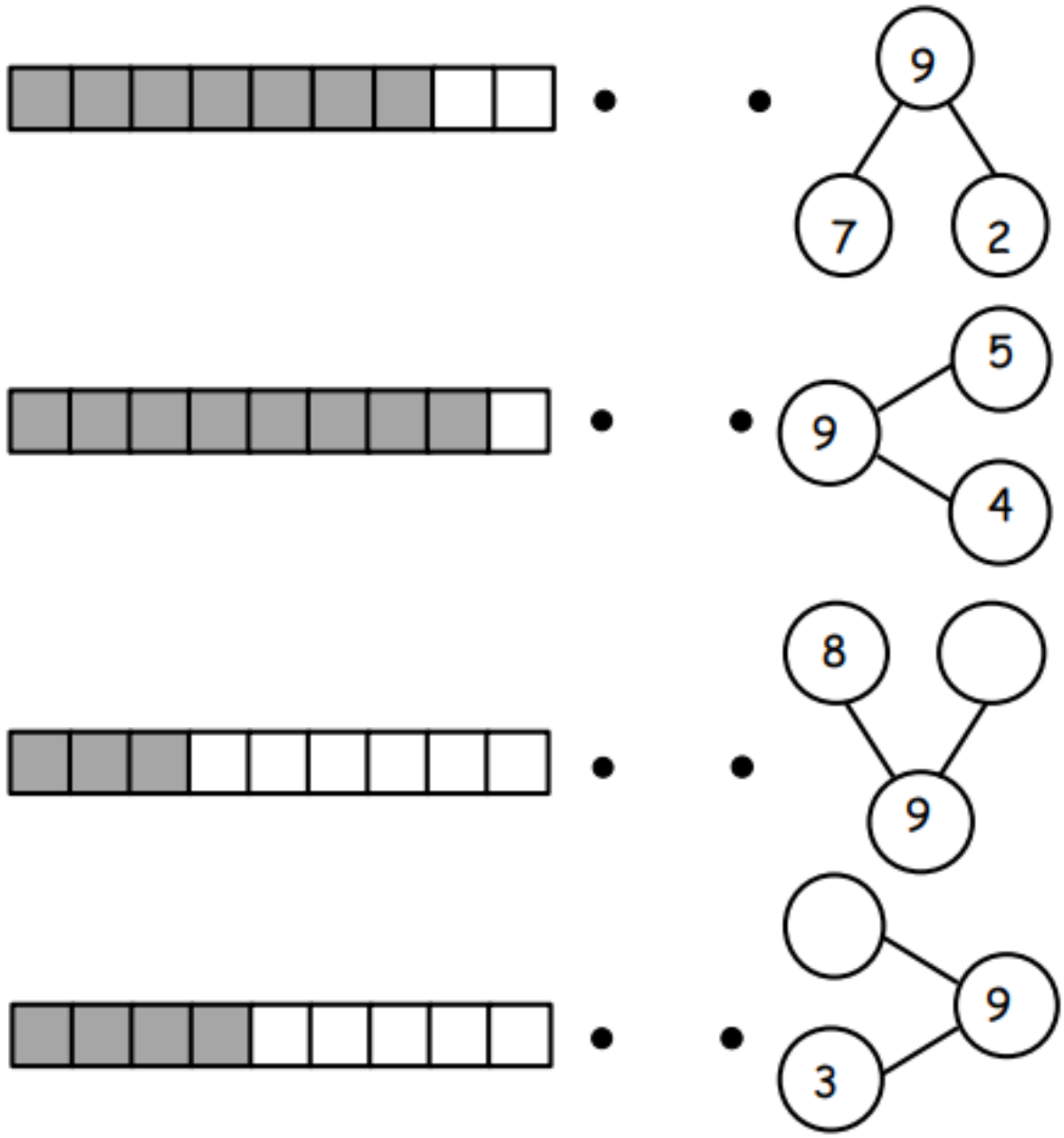

Draw a line from the cube stick to the matching number bond. Fill in the number bond if it isn't complete.

Name_____Week 33 Day 3 Date:_____

BCCS-B SUNY Cortland SUNY Morrisville

Module 4 Lesson 26 Problem Set Continued

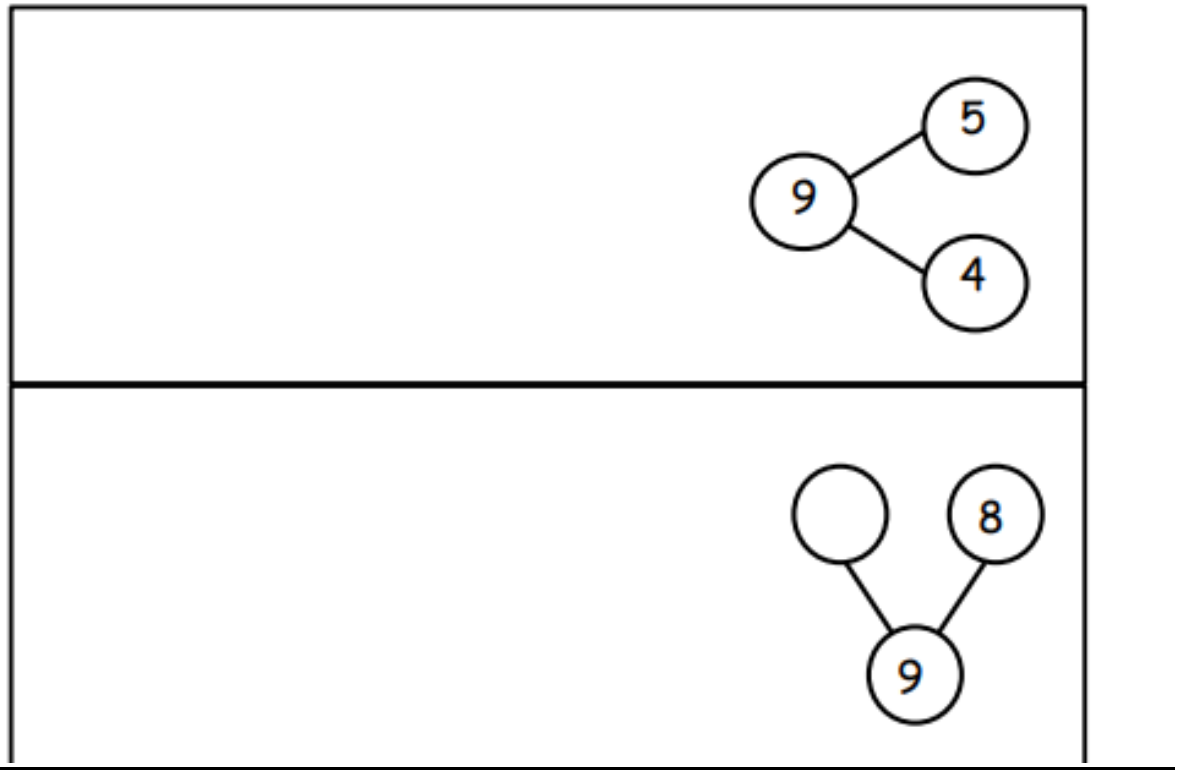

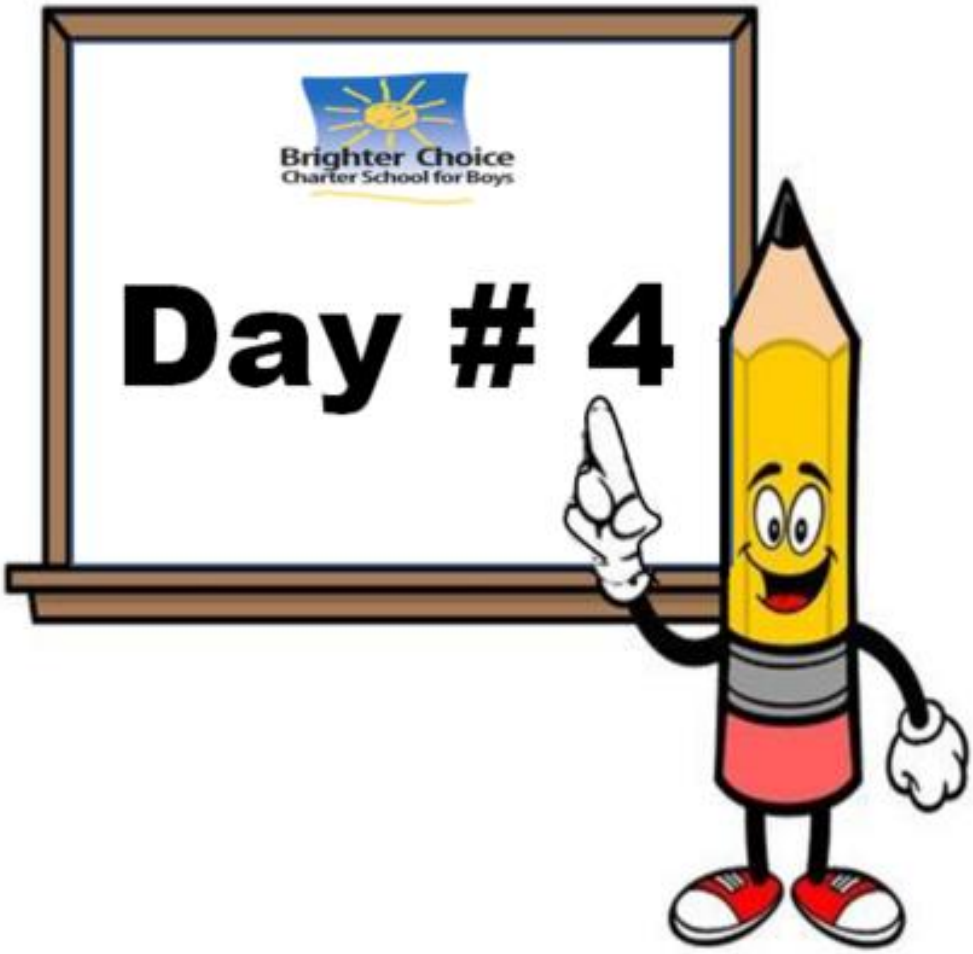
Brighter Choice
Charter School for Boys
Day # 4

Name_____ Week 33 Day 4 Date:_____

BCCS-B SUNY Cortland SUNY Morrisville

Module 4 Lesson 27 Problem Set

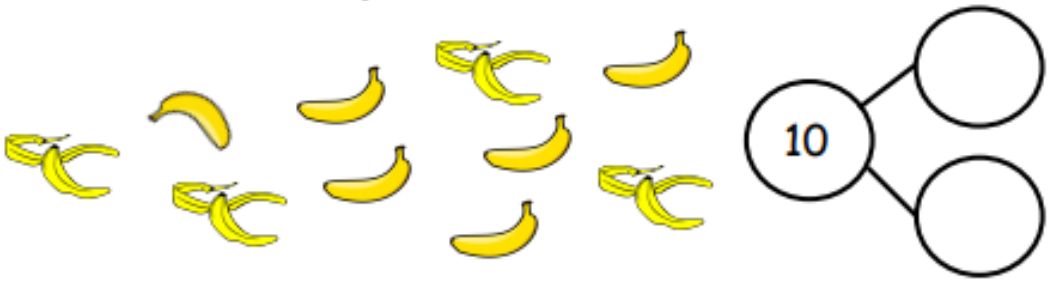

Benjamin had 10 bananas. He dropped some of the bananas. Fill in the number bond to show Benjamin's bananas.

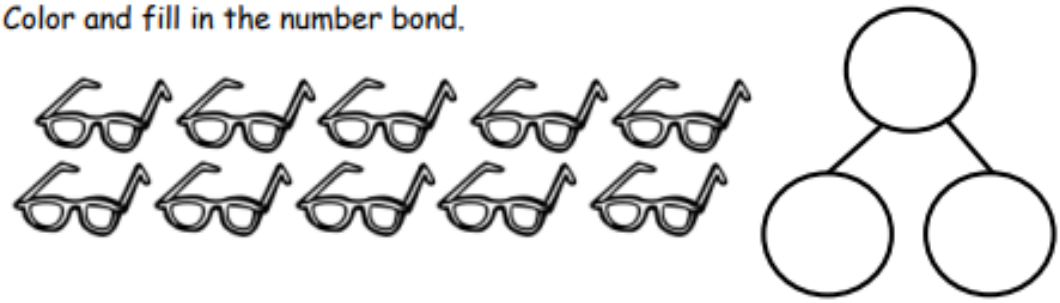

Savannah has 10 pairs of glasses. 5 are green, and the rest are purple. Color and fill in the number bond.

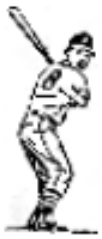

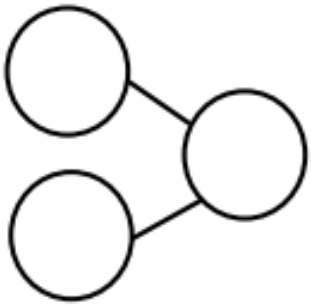

Xavier had 10 baseballs. Some were white, and the rest were gray. Draw the balls, and color to show how many may be white and gray. Fill in the number bond.

Name_____Week 33 Day 4 Date:_____

BCCS-B SUNY Cortland SUNY Morrisville

Module 4 Lesson 27 Problem Set Continued

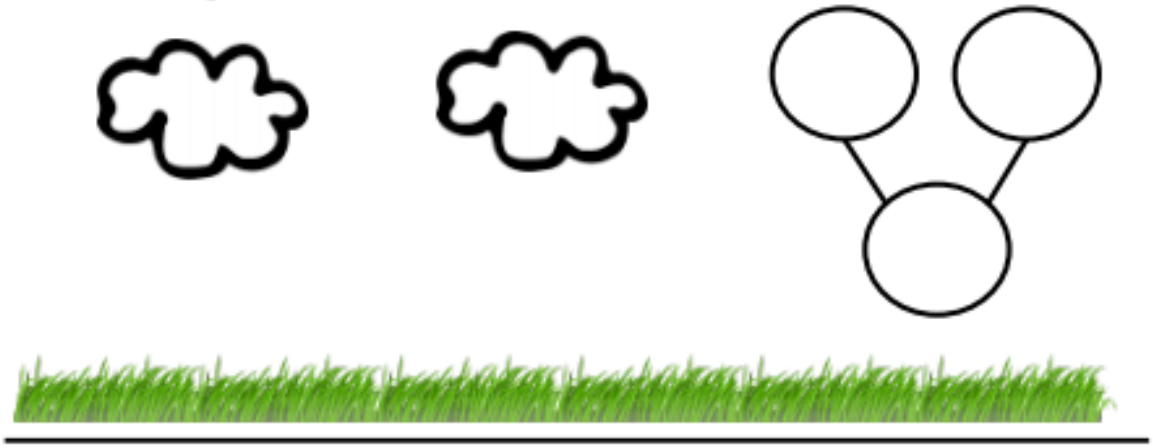

There were 10 dragons playing. Some were flying, and some were running.
Draw the dragons. Fill in the number bond.