Name _____

38

1st Grade Modified Math Remote Learning Packet

Week 38

Dear Educator,

My signature is proof that I have reviewed my scholar's work and supported him to the best of my ability to complete all assignments.

_____ _____

(Parent Signature) (Date)

Parents please note that all academic packets are also available on our website at www.brighterchoice.org under the heading "Remote Learning." All academic packet assignments are mandatory and must be completed by all scholars.

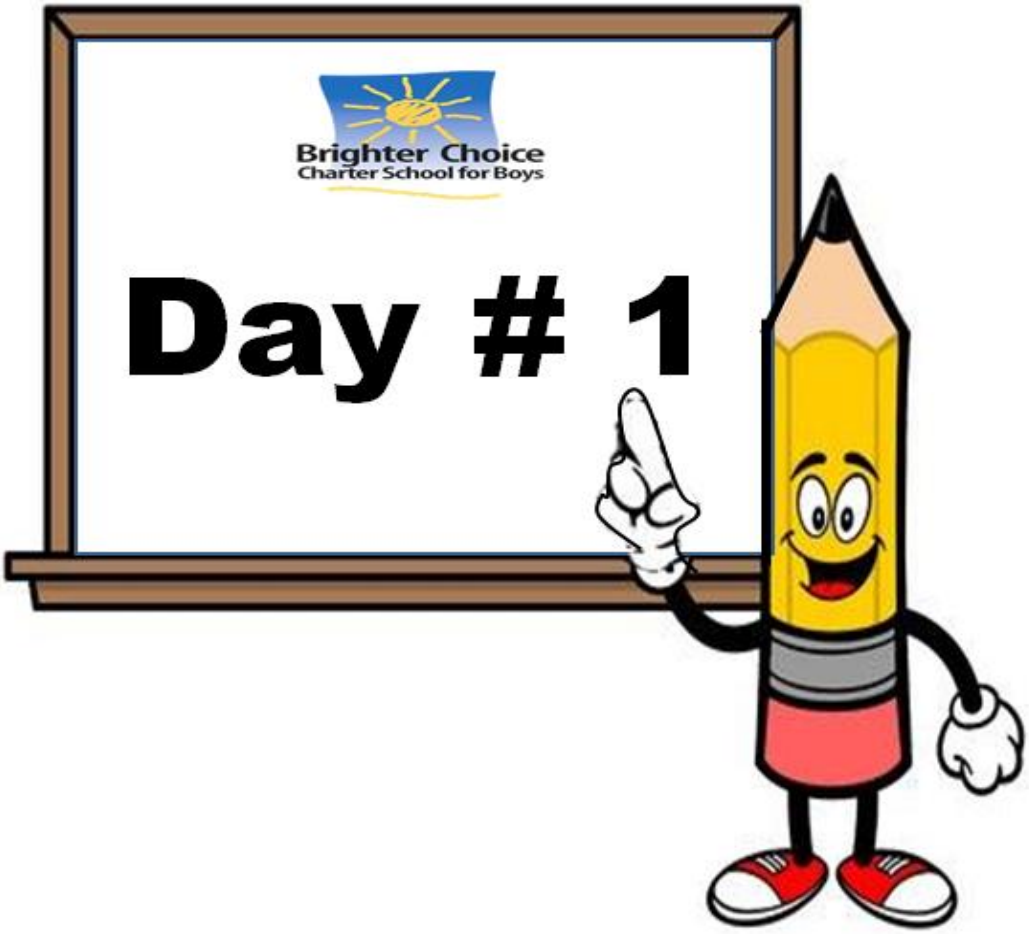
Brighter Choice
Charter School for Boys
Day # 1

Name: _____ Week 38 Day 1 Date: _____

BCCS-B RPI SIENA UNION

Fluency

Complete the addition sentences.

3+2= ☐	2+8= ☐	8+5= ☐
5+3= ☐	8+9= ☐	5+5= ☐
5+7= ☐	3+1= ☐	1+1= ☐
3+3= ☐	9+5= ☐	3+4= ☐
6+2= ☐	4+2= ☐	8+1= ☐
2+1= ☐	2+2= ☐	7+4= ☐
6+6= ☐	6+7= ☐	5+4= ☐
8+3= ☐	6+3= ☐	2+7= ☐

Name: _____ Week 38 Day 1 Date: _____

BCCS-B RPI SIENA UNION

Problem Set 1

1. Match the clocks that show the same time.

a. b. c. d.

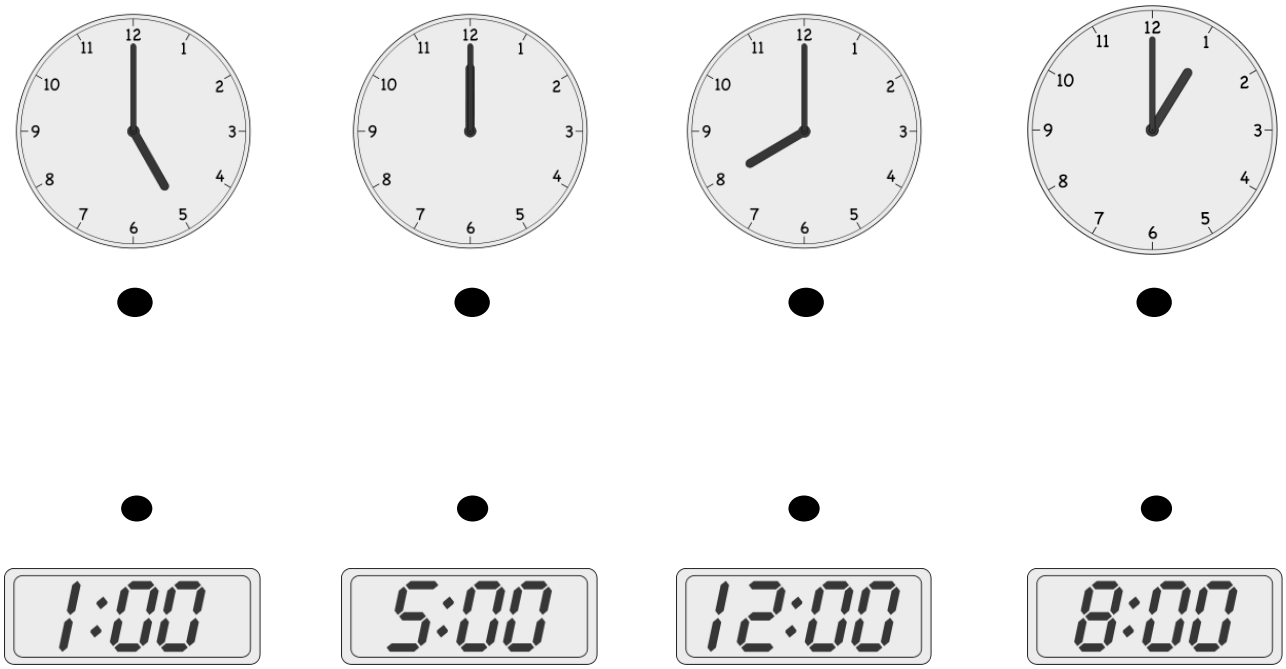

2.

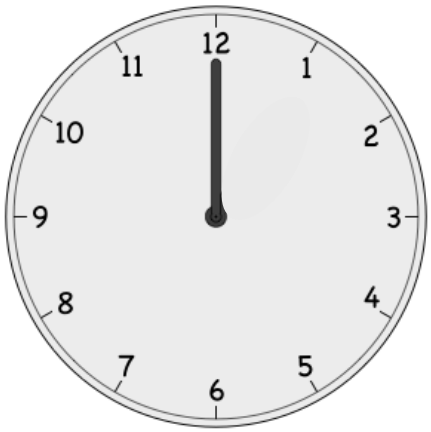

Put the hour hand on this clock so that the clock reads 3 o'clock.

Name: _____ Week 38 Day 1 Date: _____

BCCS-B RPI SIENA UNION

Problem Set 2

3. Write the time shown on each clock.

a. 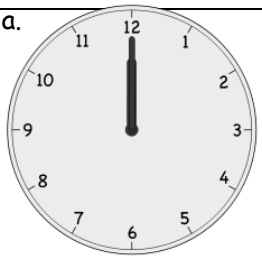 _____ : _____	b. 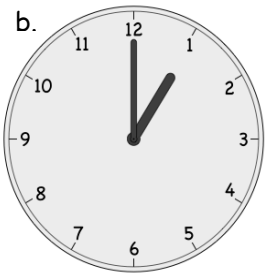 _____ o'clock00	c. 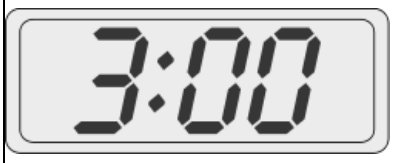 _____ o'clock
d. 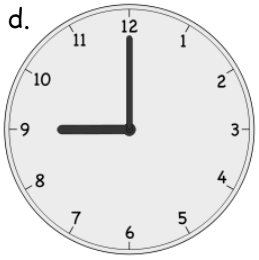 _____ o'clock	e. 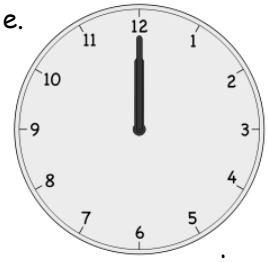 _____ : _____	f. 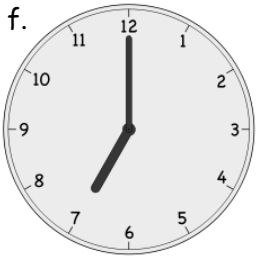 _____ o'clock
g. 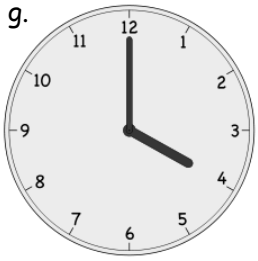 _____ : _____	h. 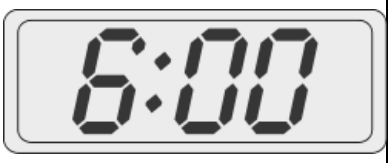 _____ o'clock	i. 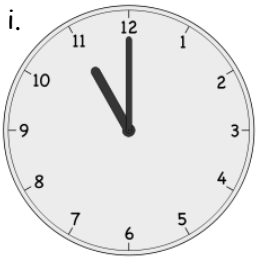 _____ : _____
j. 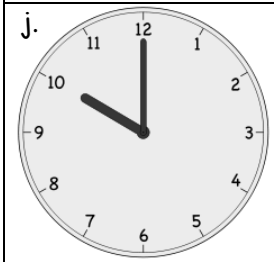 _____ o'clock	k. 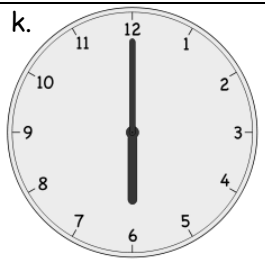 _____ : _____	l. 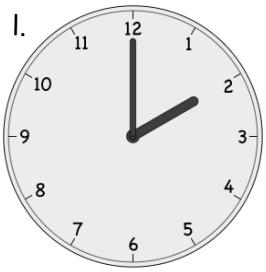 _____ o'clock

Name: _____ Week 38 Day 1 Date: _____

BCCS-B RPI SIENA UNION

Exit Ticket

Write the time shown on each clock.

1. 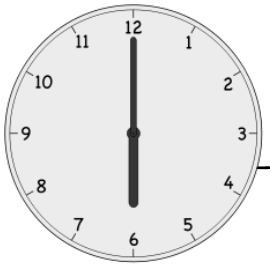 _____	2. 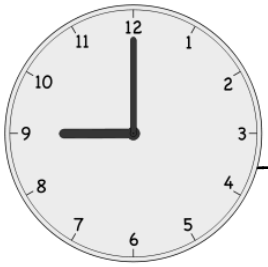 _____
3. 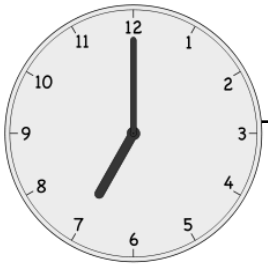 _____	4. 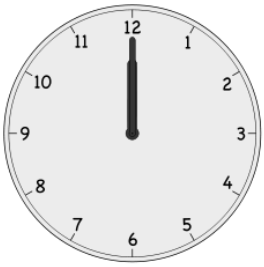 _____

Name: _____ Week 38 Day 1 Date: _____

BCCS-B RPI SIENA UNION

Homework

Match the clock to the correct time.

a. 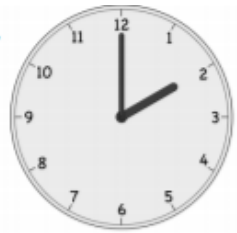

b. 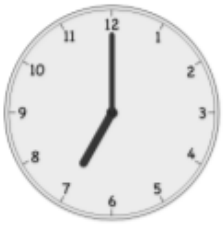

c. 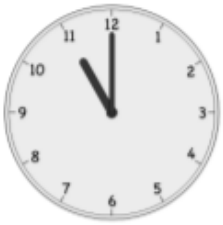

d. 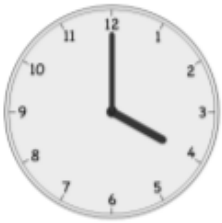

e. 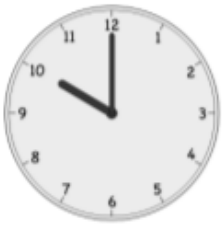

f. 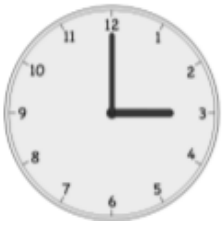

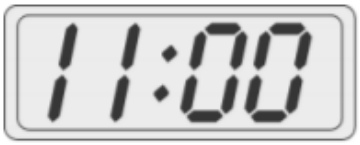

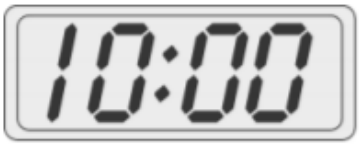

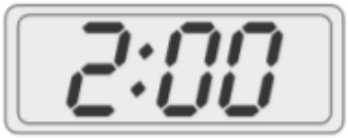

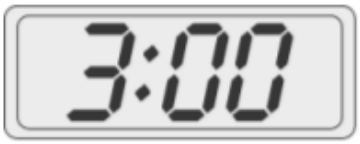

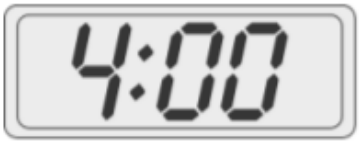

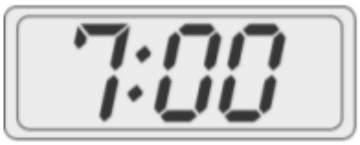

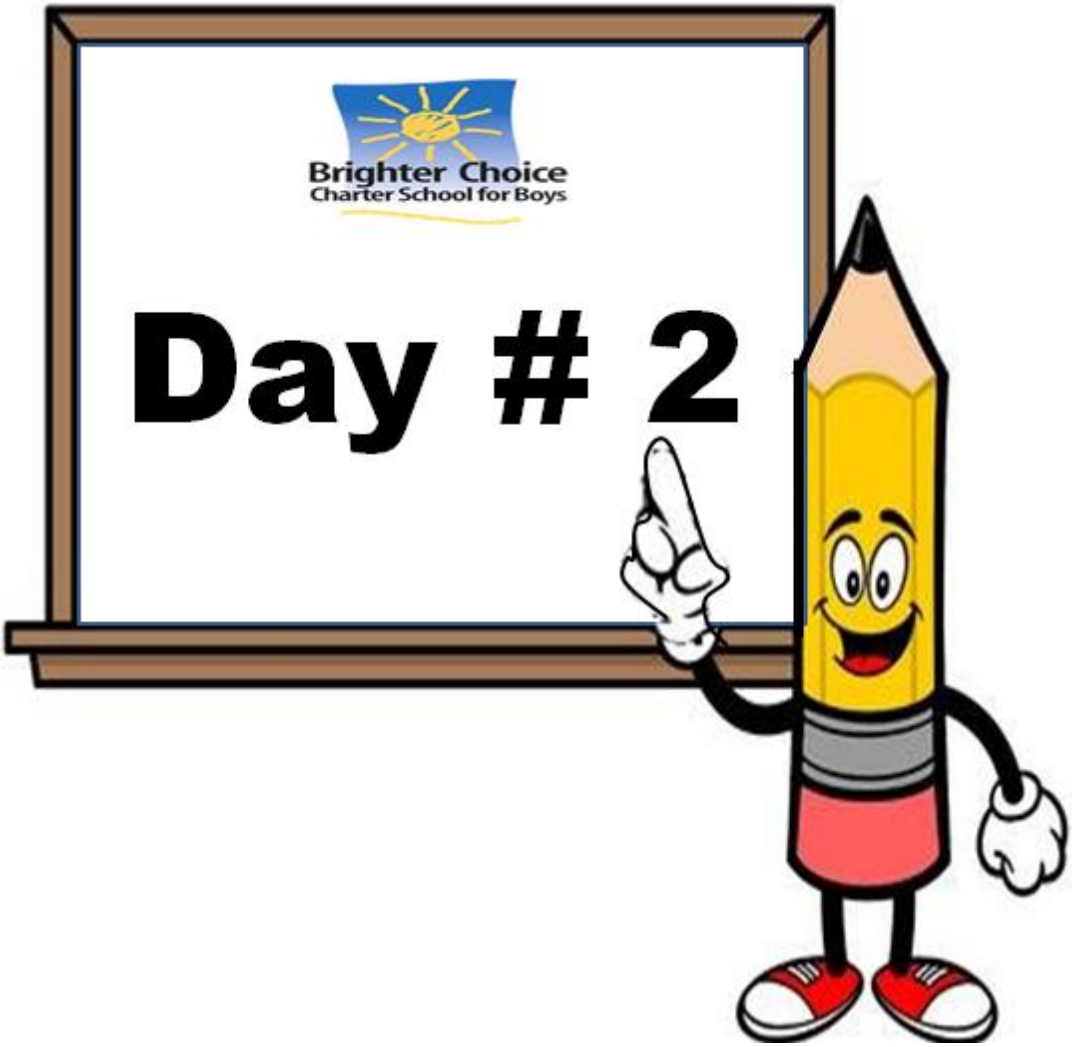

4 o'clock

7 o'clock

11 o'clock

10 o'clock

3 o'clock

2 o'clock

Brighter Choice
Charter School for Boys
Day # 2

Name: _____ Week 38 Day 2 Date: _____

BCCS-B RPI SIENA UNION

Fluency

Add the correct hour hand and write the time on the line.

a. 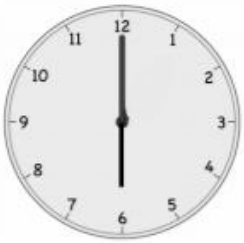

6 o'clock

6:00

b. 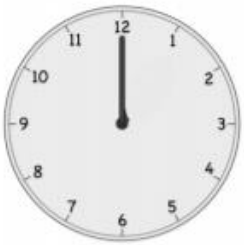

9 o'clock

_____

c. 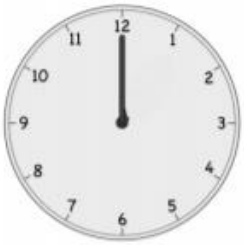

12 o'clock

_____

d. 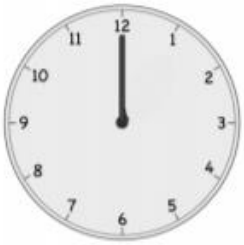

7 o'clock

_____

e. 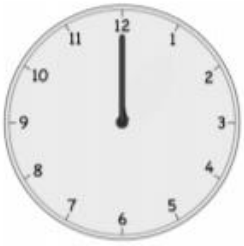

1 o'clock

_____

Name: _____ Week 38 Day 2 Date: _____

BCCS-B RPI SIENA UNION

Problem Set 1

Match the clock to the time.

a. 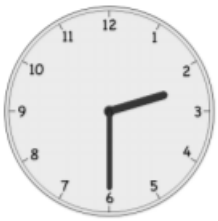

b. 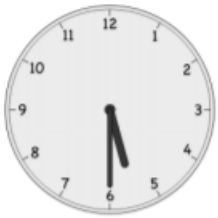

c. 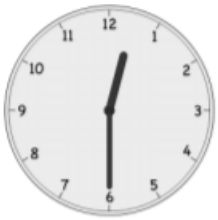

- Half past 5 o'clock
- 12:30
- 2:30
- Five thirty
- Half past 12 o'clock
- Two thirty

Draw the minute hand so the clock shows the time written above it.

a.

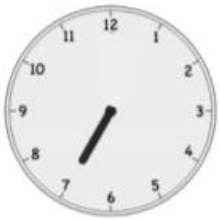

7 o'clock

b. 8 o'clock

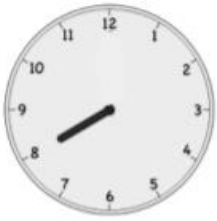

c. 7:30

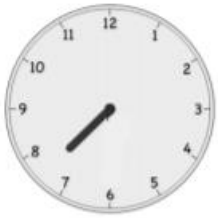

d. 1:30

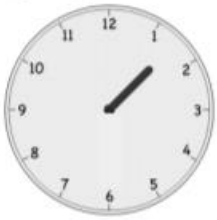

e. 2:30

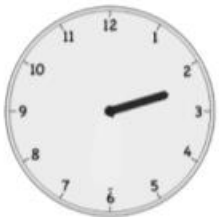

f.

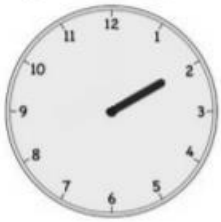

2 o'clock

Name: _____ Week 38 Day 2 Date: _____

BCCS-B RPI SIENA UNION

Problem Set 2

Write the time shown on each clock. Complete problems like the first two examples.

a. 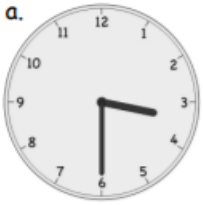 3:30	b. 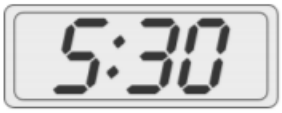 five thirty	c. 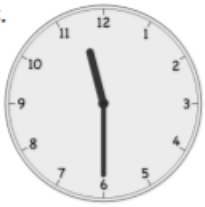 _____
d. 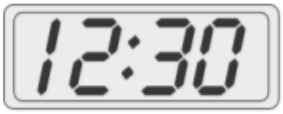 _____	e. 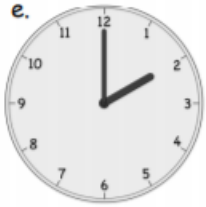 _____	f. 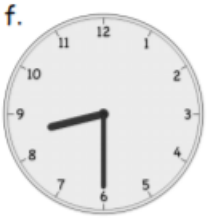 _____
g. 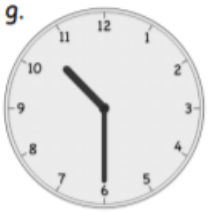 _____	h. 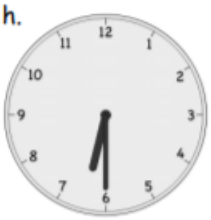 _____	i. 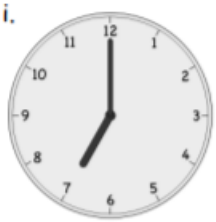 _____
j. 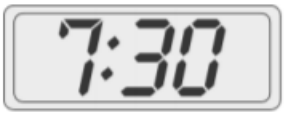 _____	k. 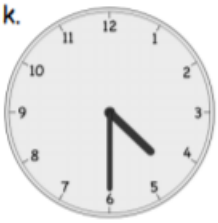 _____	l. 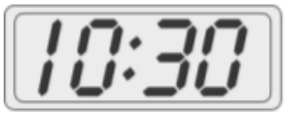 _____

Name: _____ Week 38 Day 2 Date: _____

BCCS-B RPI SIENA UNION

Exit Ticket

Draw the minute hand so the clock shows the time written above it.

1.

9:30

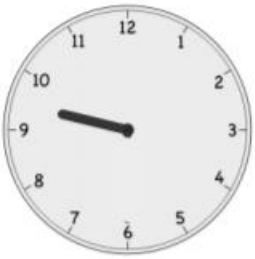

2.

3:30

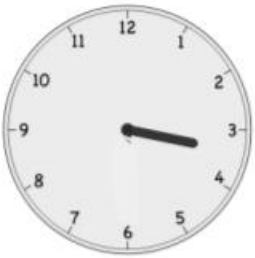

Write the correct time on the line.

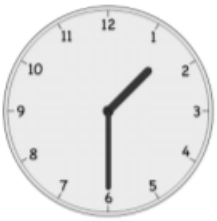

_____

Name: _____ Week 38 Day 2 Date: _____

BCCS-B RPI SIENA UNION

Homework

Circle the correct clock.

1. Half past 2 o'clock

a.

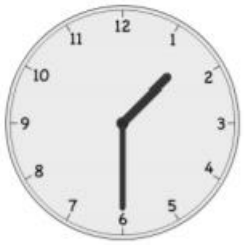

b.

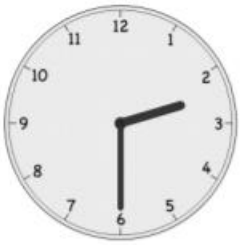

c.

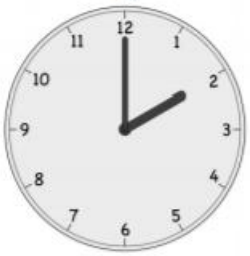

2. Half past 10 o'clock

a.

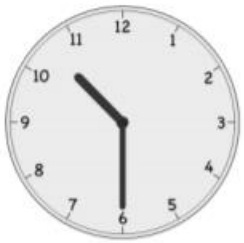

b.

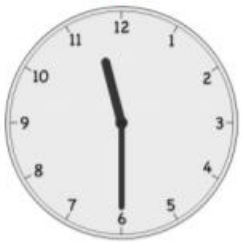

c.

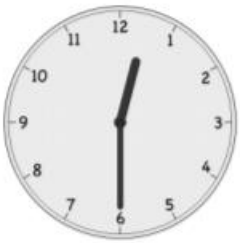

3. 6 o'clock

a.

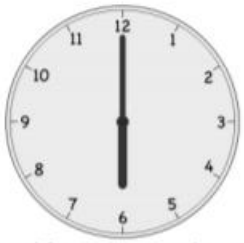

b.

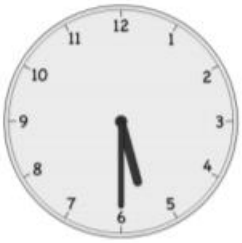

c.

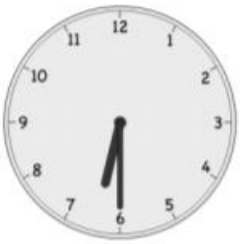

4. Half past 8 o'clock

a.

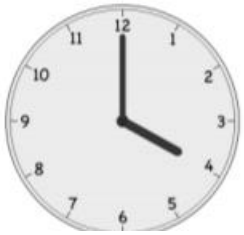

b.

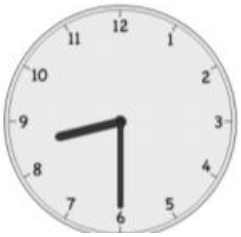

c.

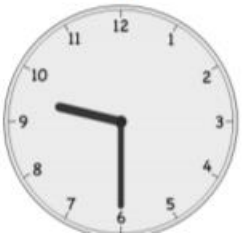

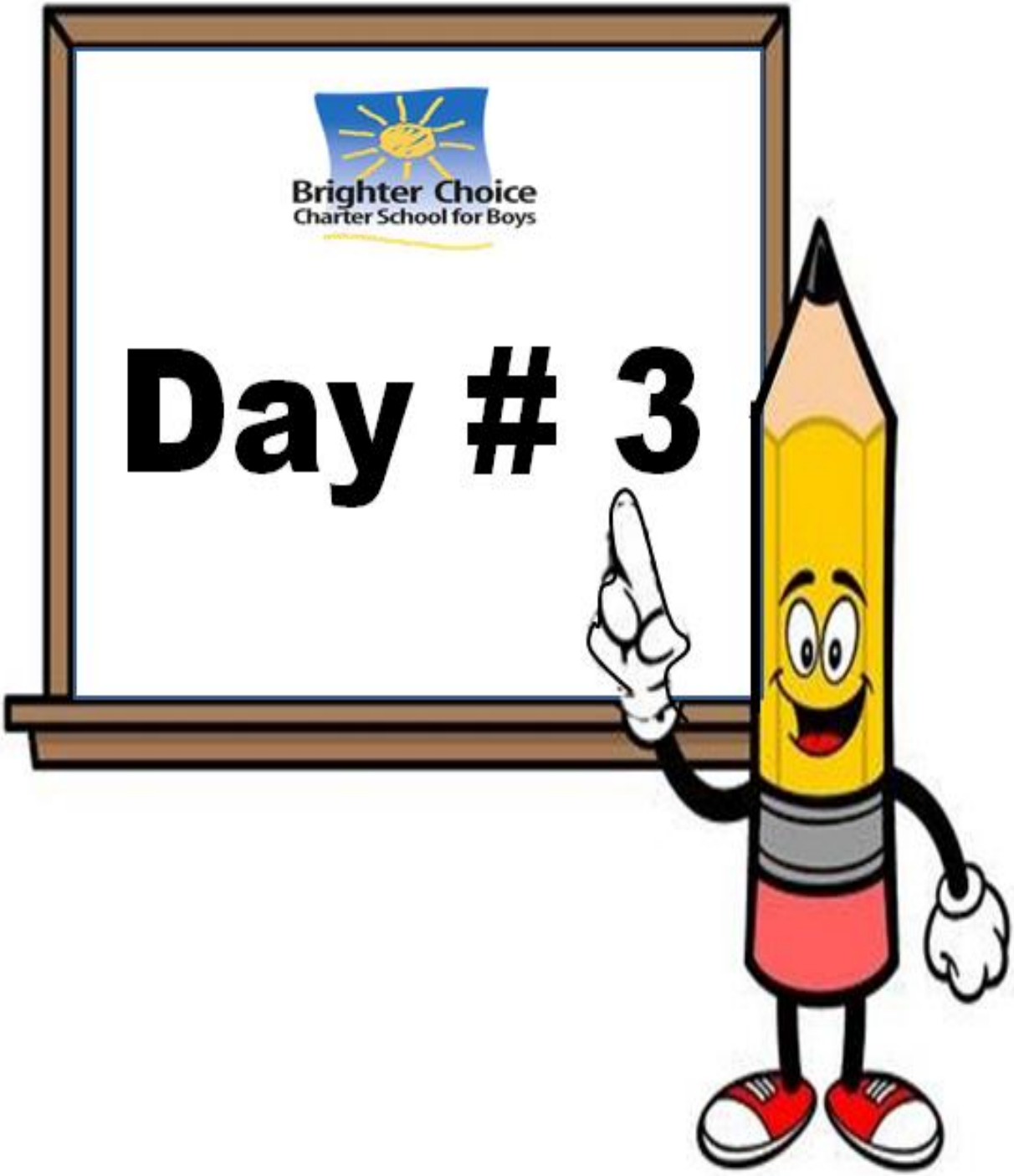
Brighter Choice
Charter School for Boys
Day # 3

Name: _____ Week 38 Day 3 Date: _____

BCCS-B RPI SIENA UNION

Fluency

Wait for the teacher to say GO! Finish as many problems as you can.

1. 6 + 0 = ____	11. 7 + 1 = ____	21. 5 + 3 = ____
2. 0 + 6 = ____	12. ____ = 1 + 7	22. ____ = 5 + 4
3. 5 + 1 = ____	13. 3 + 3 = ____	23. 6 + 4 = ____
4. 1 + 5 = ____	14. 3 + 4 = ____	24. 4 + 6 = ____
5. 6 + 1 = ____	15. ____ = 3 + 5	25. ____ = 4 + 4
6. 1 + 6 = ____	16. 6 + 3 = ____	26. 3 + 4 = ____
7. 6 + 2 = ____	17. 7 + 3 = ____	27. 5 + 5 = ____
8. 5 + 2 = ____	18. ____ = 7 + 2	28. ____ = 4 + 5
9. 2 + 5 = ____	19. 2 + 7 = ____	29. 3 + 7 = ____
10. 2 + 4 = ____	20. 2 + 8 = ____	30. ____ = 3 + 6

Name: _____ Week 38 Day 3 Date: _____

BCCS-B RPI SIENA UNION

Problem Set 1

Fill in the blanks.

1. 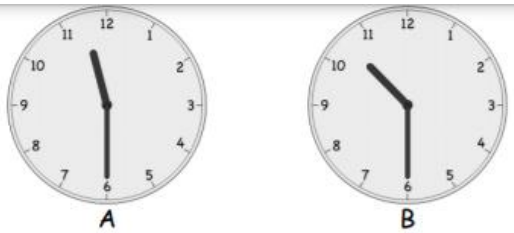

Clock _____ shows half past eleven.

2. 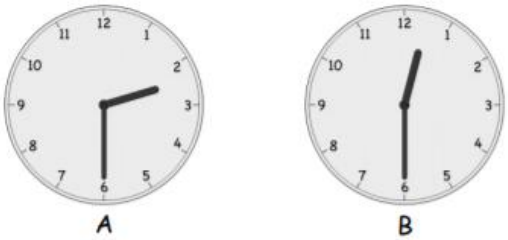

Clock _____ shows half past two.

3. 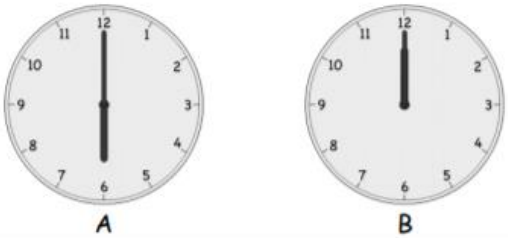

Clock _____ shows 6 o'clock.

4. 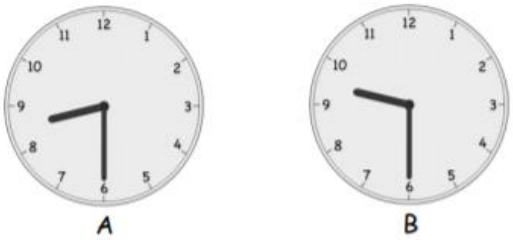

Clock _____ shows 9:30.

5. 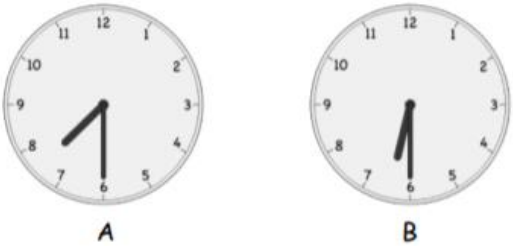

Clock _____ shows half past six.

Name: _____ Week 38 Day 3 Date: _____

BCCS-B RPI SIENA UNION

Problem Set 2

Match the clocks.

a. 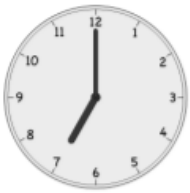

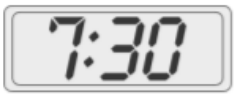

half past 7

b. 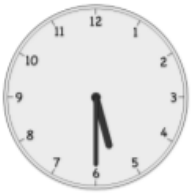

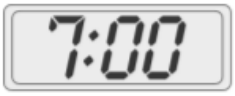

half past 1

c. 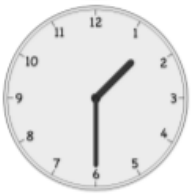

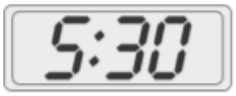

7 o'clock

d. 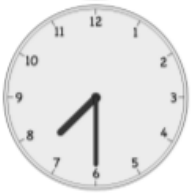

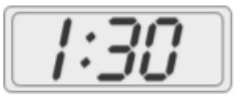

half past 5

Name: _____ Week 38 Day 3 Date: _____

BCCS-B RPI SIENA UNION

Exit Ticket

Draw the minute and hour hands on the clocks

1. 1:30

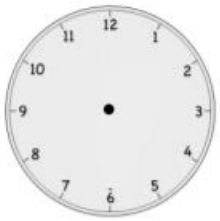

2.

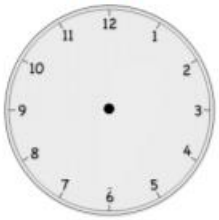

10:00

3. 5:30

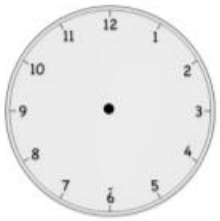

4. 7:30

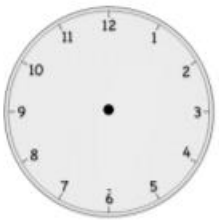

Name: _____ Week 38 Day 3 Date: _____

BCCS-B RPI SIENA UNION

Homework

Write the time shown on the clock, or draw the missing hand(s) on the clock.

1. 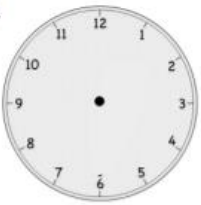 10 o'clock	2. 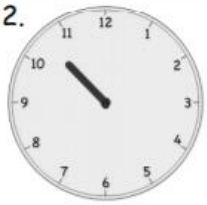 half past 10 o'clock
3. 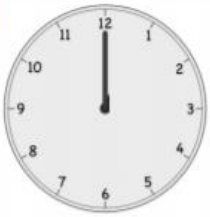 8 o'clock	4. 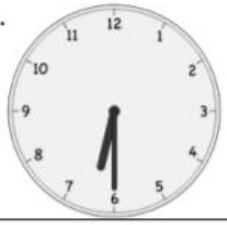 _____
5. 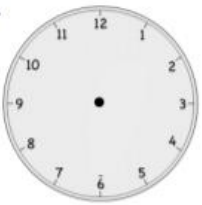 3 o'clock	6. 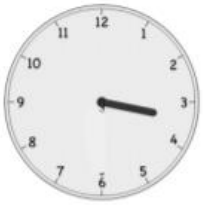 half past 3 o'clock
7. 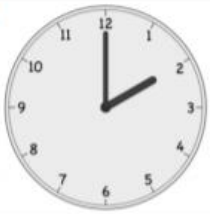 _____	8. 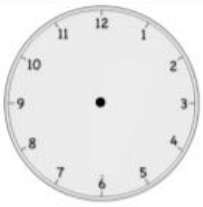 half past 6 o'clock
9. 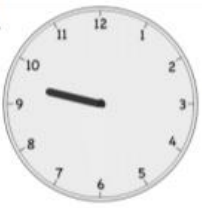 half past 9 o'clock	10. 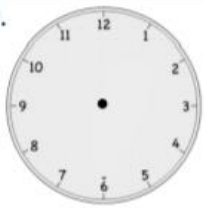 4 o'clock

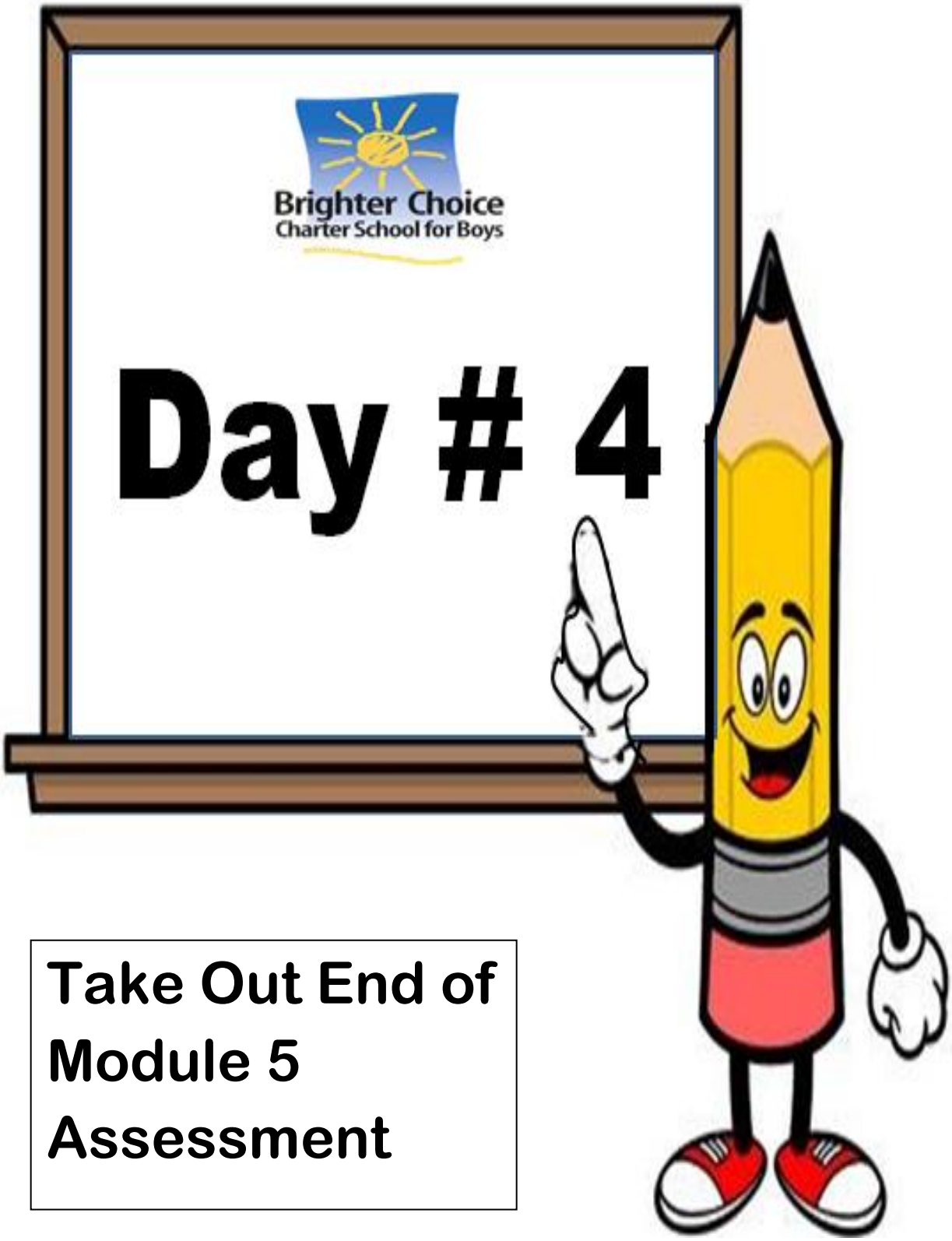

Take Out End of Module 5 Assessment

Name: _____ Week 38 Day 4 Date: _____

BCCS-B RPI SIENA UNION

Homework

Complete the addition facts.

1. 6 + ____ = 6	11. 3 + ____ = 6	21. 4 + ____ = 7
2. 0 + ____ = 6	12. 4 + ____ = 8	22. 7 = 3 + ____
3. 5 + ____ = 6	13. 10 = 5 + ____	23. 2 + ____ = 7
4. 4 + ____ = 6	14. 5 + ____ = 9	24. 2 + ____ = 8
5. 0 + ____ = 7	15. 5 + ____ = 7	25. 9 = 2 + ____
6. 6 + ____ = 7	16. 8 = 5 + ____	26. 2 + ____ = 10
7. 1 + ____ = 7	17. 5 + ____ = 9	27. 10 = 3 + ____
8. 7 + ____ = 8	18. 8 + ____ = 10	28. 3 + ____ = 9
9. 1 + ____ = 8	19. 7 + ____ = 10	29. 4 + ____ = 9
10. 6 + ____ = 8	20. 10 = 6 + ____	30. 10 = 4 + ____

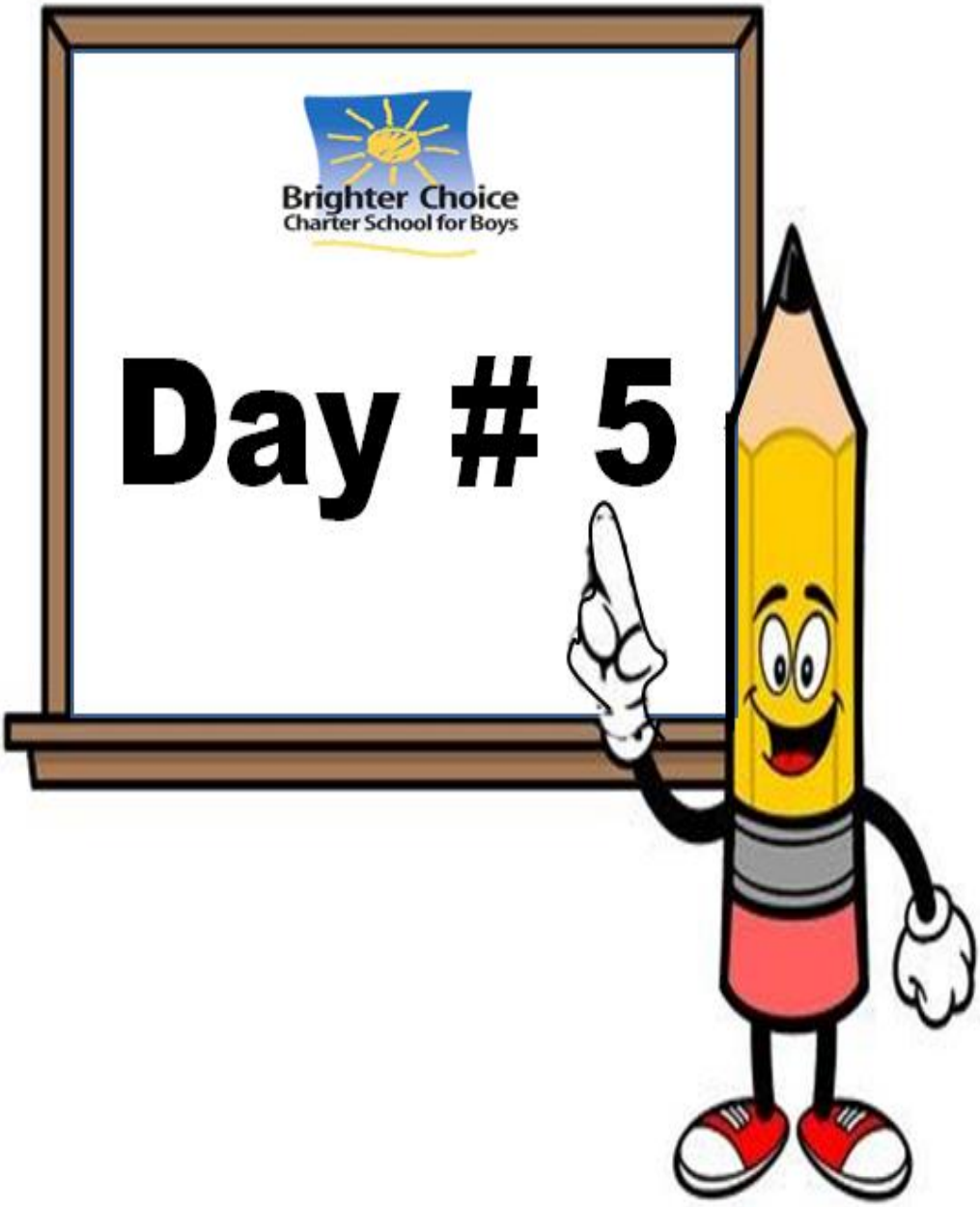
Brighter Choice
Charter School for Boys
Day # 5

Name: _____ Week 38 Day 5 Date: _____

BCCS-B RPI SIENA UNION

Homework

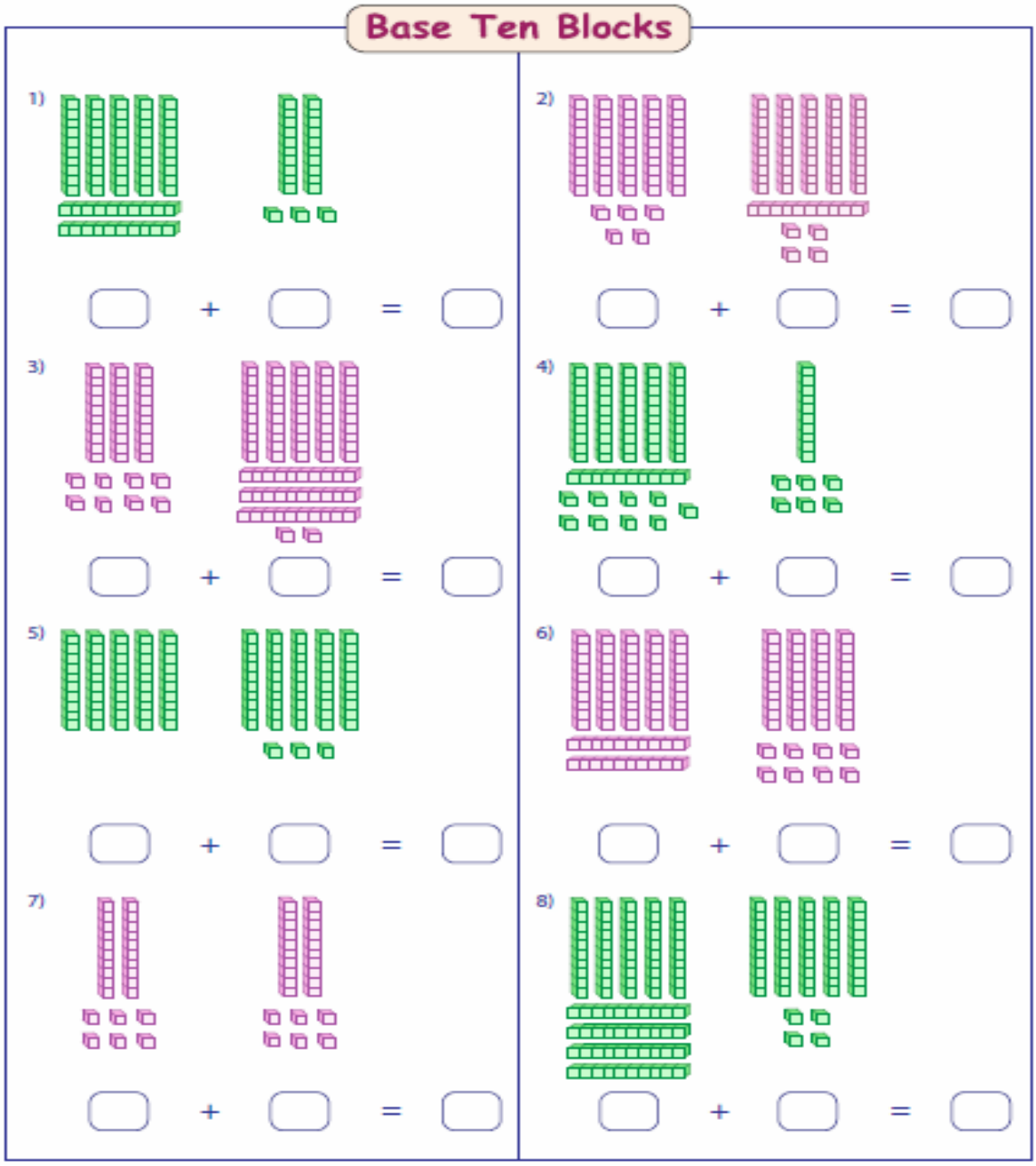

Follow the directions below to color and count the shapes.

Name _____

39

1st Grade Modified Math Remote Learning Packet

Week 39

Dear Educator,

My signature is proof that I have reviewed my scholar's work and supported him to the best of my ability to complete all assignments.

_____ _____

(Parent Signature) (Date)

Parents please note that all academic packets are also available on our website at www.brighterchoice.org under the heading "Remote Learning." All academic packet assignments are mandatory and must be completed by all scholars.

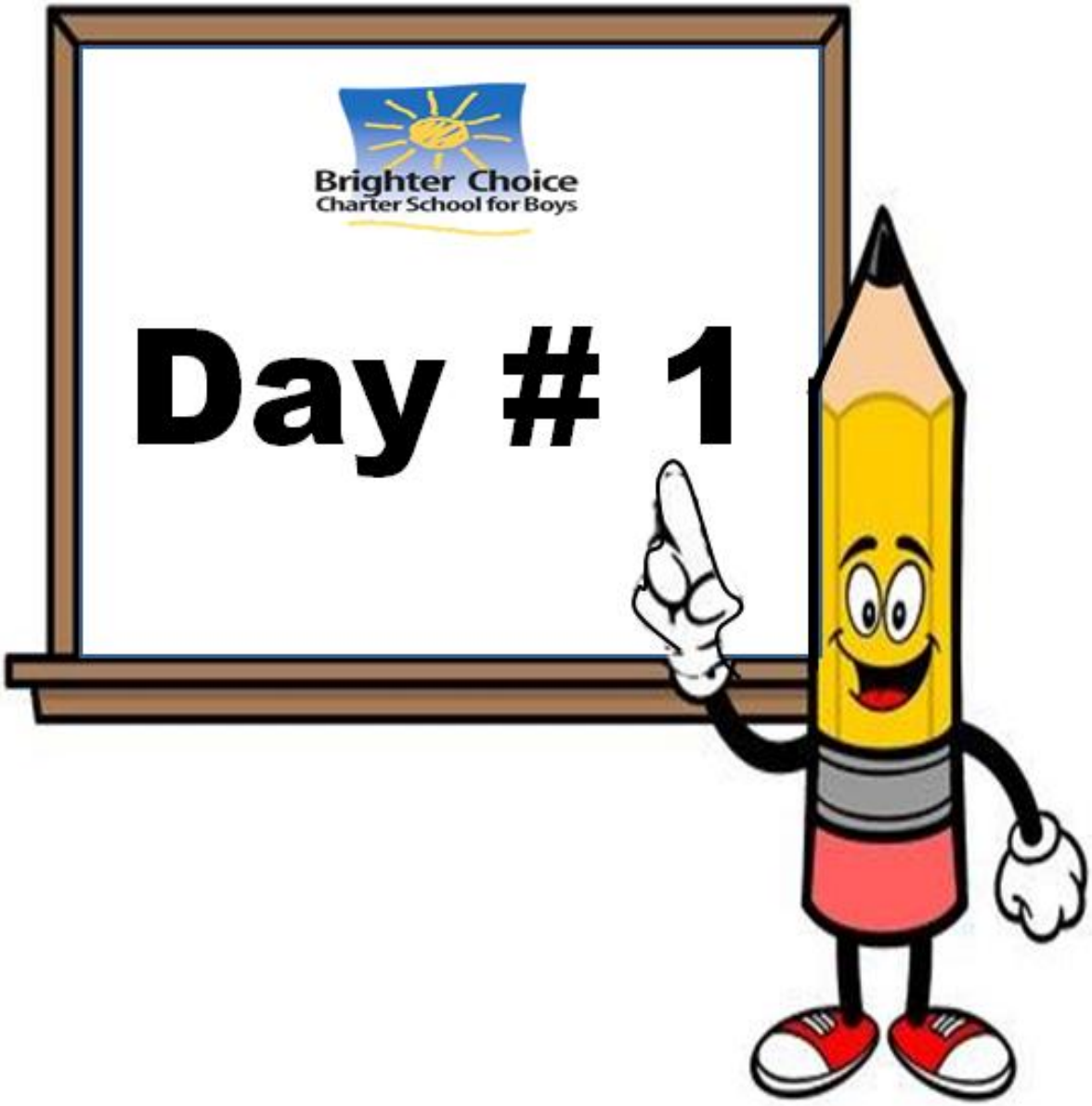
Brighter Choice
Charter School for Boys
Day # 1

Name: _____ Week 39 Day 1 Date: _____

BCCS-B RPI SIENA UNION

Practice

Add the two digit numbers together.

14 + 13 =	26 + 10 =	33 + 5 =	21 + 18 =	29 + 10 =
14 + 14 =	20 + 20 =	16 + 11 =	22 + 17 =	15 + 13 =
30 + 10 =	23 + 14 =	18 + 11 =	17 + 12 =	14 + 15 =
25 + 14 =	40 + 0 =	10 + 9 =	24 + 13 =	27 + 12 =

Name: _____ Week 39 Day 1 Date: _____

BCCS-B RPI SIENA UNION

Practice

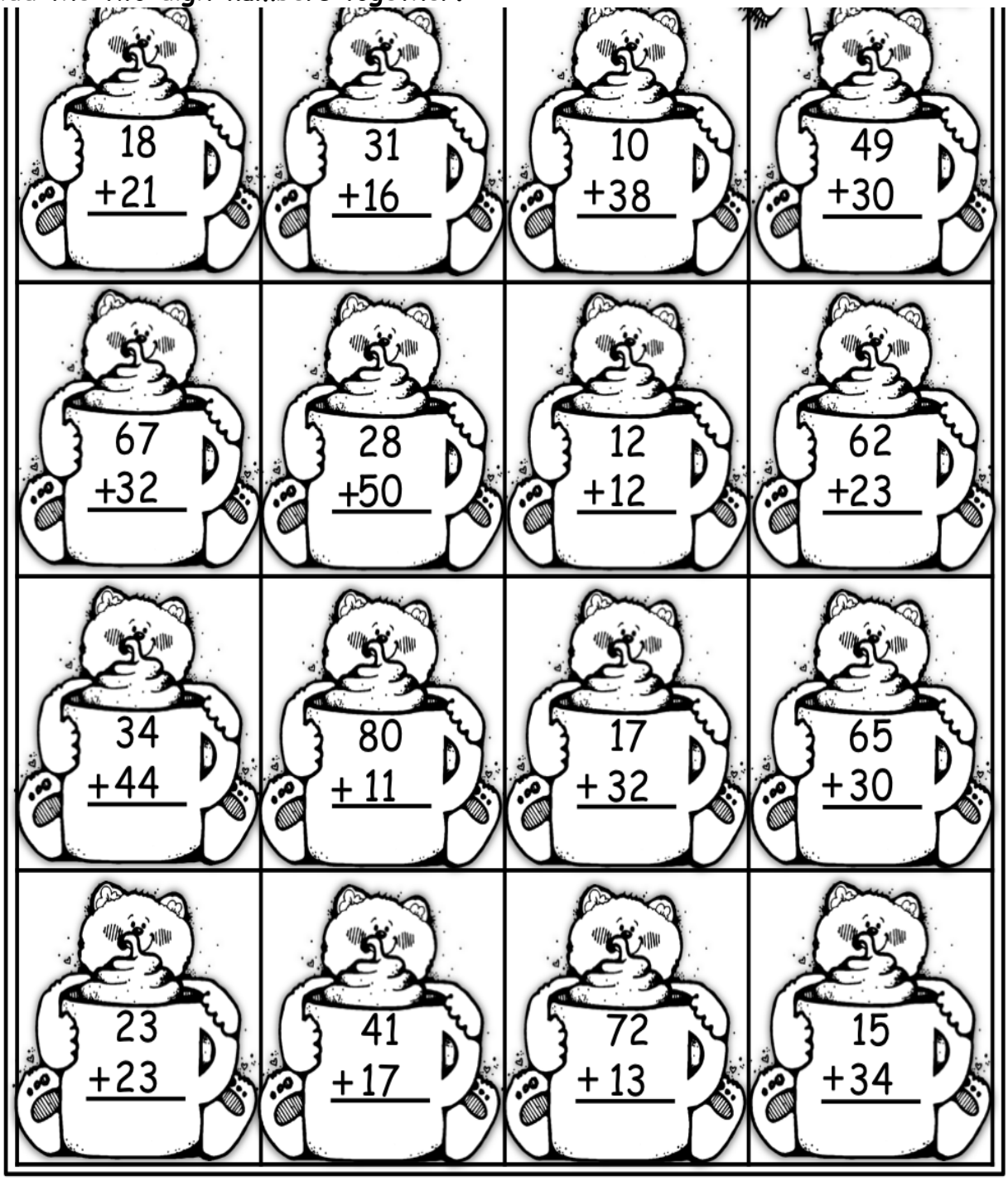

Add the two digit numbers together.

Name: _____ Week 39 Day 1 Date: _____

BCCS-B RPI SIENA UNION

Homework

Add the two digit numbers.

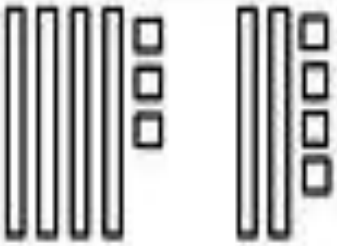

43 + 24 =

65 + 12 =

36 + 33 =

45 + 30 =

28 + 51 =

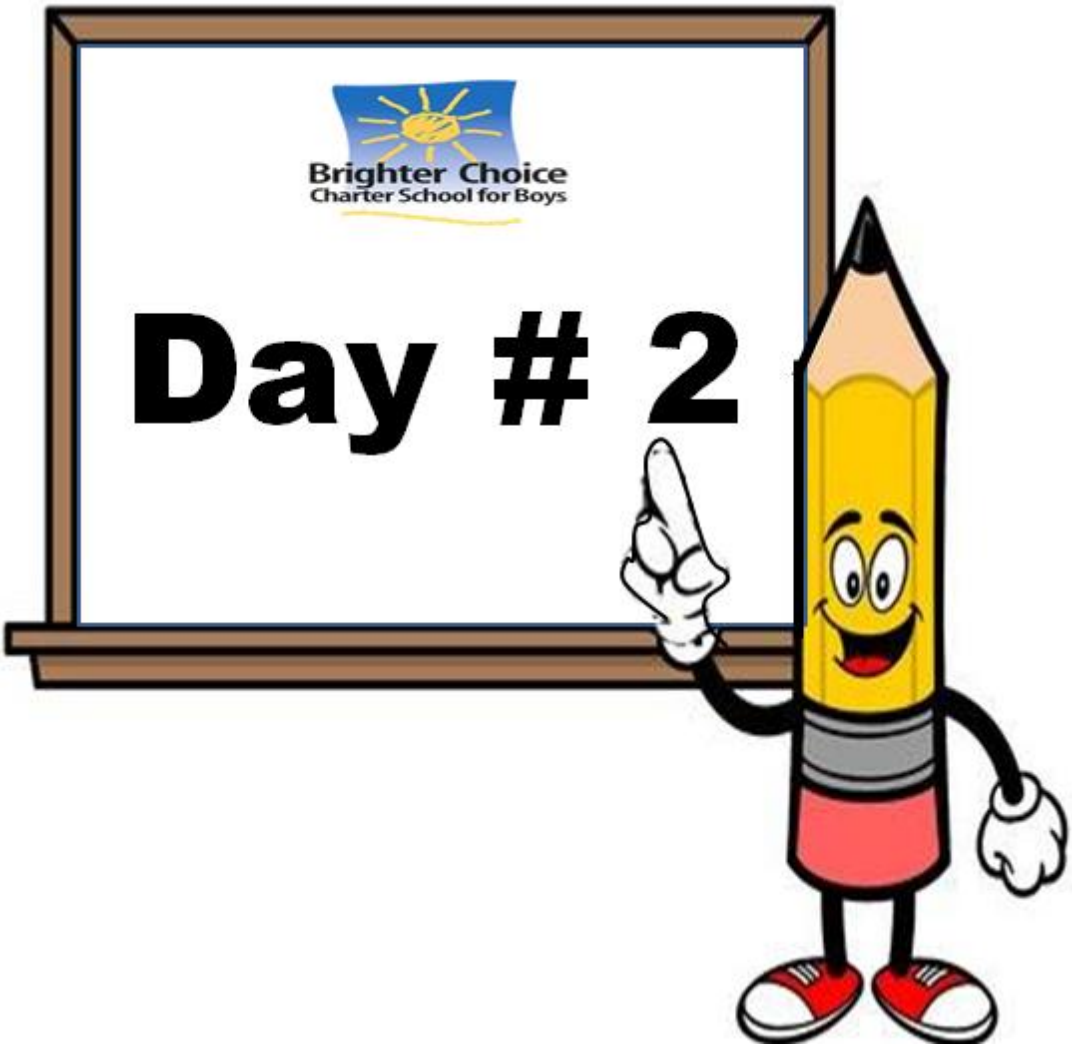

52 + 14 =

Brighter Choice
Charter School for Boys
Day # 2

Name: _____ Week 39 Day 2 Date: _____

BCCS-B RPI SIENA UNION

Practice

Add the two numbers together.

2 + 2	2 + 3	3 + 2	2 + 4	4 + 2	1 + 2	1 + 9	7 + 1
3 + 1	4 + 2	1 + 6	3 + 2	1 + 8	0 + 0	2 + 2	5 + 1
2 + 3	1 + 7	2 + 4	1 + 5	8 + 1	4 + 2	1 + 3	7 + 1
2 + 4	0 + 5	2 + 2	6 + 1	9 + 1	2 + 3	0 + 9	4 + 1
1 + 8	3 + 2	9 + 1	2 + 4	1 + 1	2 + 2	1 + 9	4 + 2
1 + 7	2 + 3	8 + 1	1 + 4	2 + 1	3 + 2	4 + 2	7 + 0
0 + 10	2 + 2	2 + 4	6 + 0	2 + 3	0 + 3	3 + 2	9 + 0

Name: _____ Week 39 Day 2 Date: _____

BCCS-B RPI SIENA UNION

Practice

Add the numbers together.

ADD 3	ADD 3	ADD 3
3 + 4 = ☐	3 + 4 = ☐	3 + 4 = ☐
3 + 7 = ☐	3 + 7 = ☐	3 + 7 = ☐
3 + 2 = ☐	3 + 2 = ☐	3 + 2 = ☐
3 + 5 = ☐	3 + 5 = ☐	3 + 5 = ☐
3 + 6 = ☐	3 + 6 = ☐	3 + 6 = ☐
3 + 0 = ☐	3 + 0 = ☐	3 + 0 = ☐
3 + 7 = ☐	3 + 7 = ☐	3 + 7 = ☐
3 + 5 = ☐	3 + 5 = ☐	3 + 5 = ☐
3 + 4 = ☐	3 + 4 = ☐	3 + 4 = ☐
3 + 1 = ☐	3 + 1 = ☐	3 + 1 = ☐

Name: _____ Week 39 Day 2 Date: _____

BCCS-B RPI SIENA UNION

Homework

A-maze-ing Fluency

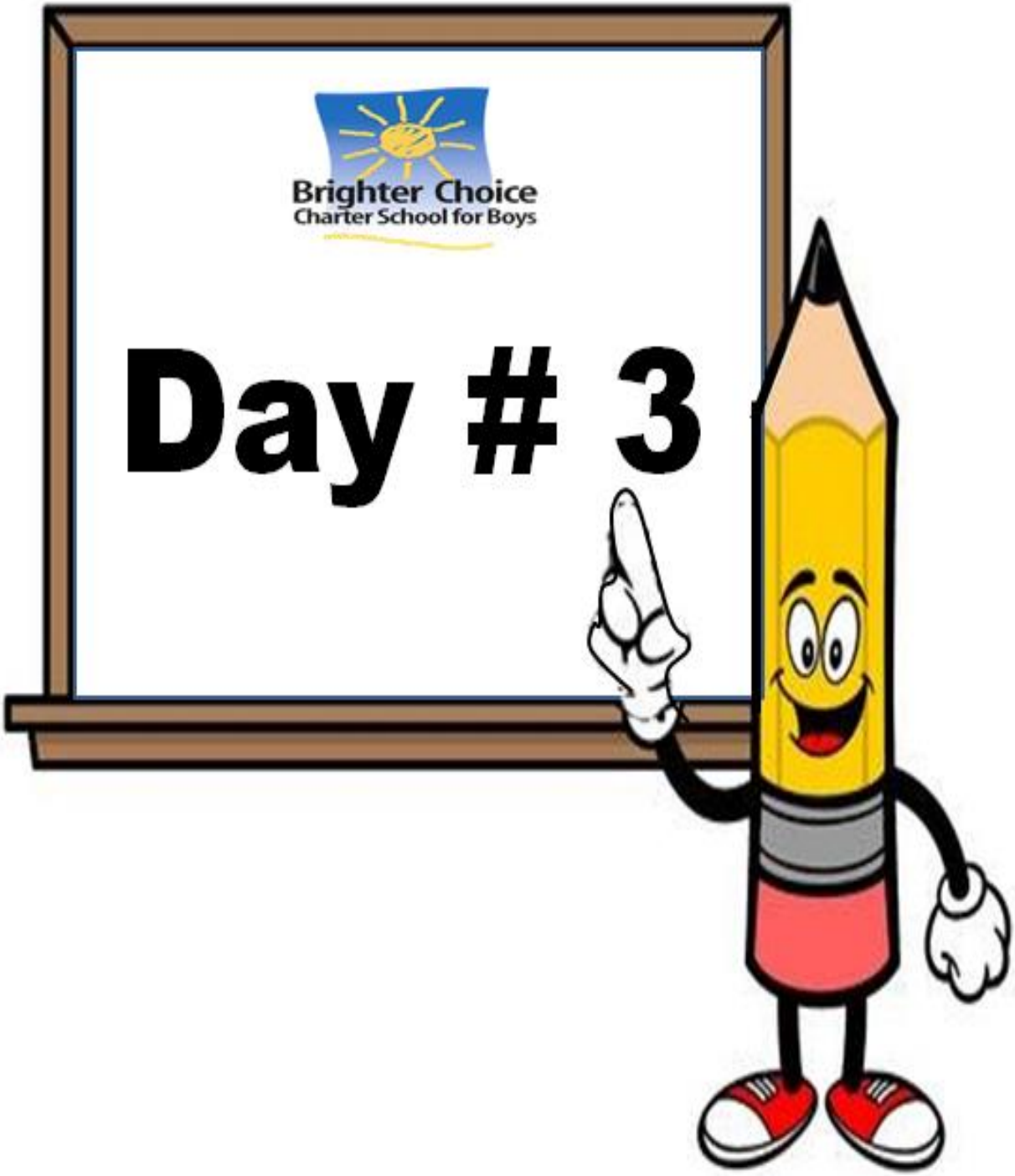

Color all the facts with sums of 7 to get through the maze.

4 +3	3 +5	1 +1	0 +7	3 +4	4 +3	6 +1	7 +0	3 +7	2 +3	4 +4
2 +5	4 +0	0 +9	5 +2	2 +2	3 +0	1 +7	3 +4	0 +5	7 +3	2 +8
0 +7	6 +4	8 +2	1 +6	4 +6	5 +4	2 +6	0 +7	5 +2	3 +4	1 +6
6 +1	4 +3	7 +0	3 +4	5 +5	2 +0	3 +2	7 +3	4 +1	2 +0	5 +2
5 +4	8 +0	3 +3	0 +5	2 +3	4 +2	5 +3	0 +2	6 +2	0 +5	7 +0
0 +9	3 +7	2 +5	6 +1	5 +2	4 +0	2 +2	4 +3	1 +6	6 +1	2 +5
5 +3	7 +2	3 +4	2 +8	4 +3	8 +2	3 +0	2 +5	3 +3	0 +9	6 +4
1 +6	2 +5	4 +3	3 +6	0 +7	5 +2	7 +0	3 +4	8 +0	1 +1	3 +2
6 +1	0 +2	4 +4	0 +9	5 +5	7 +2	4 +1	3 +6	4 +2	3 +5	6 +2
7 +0	5 +2	0 +7	4 +3	3 +4	2 +5	5 +2	3 +4	7 +0	1 +6	4 +3

Brighter Choice
Charter School for Boys
Day # 3

Name: _____ Week 39 Day 3 Date: _____

BCCS-B RPI SIENA UNION

Practice

Shapes Graph

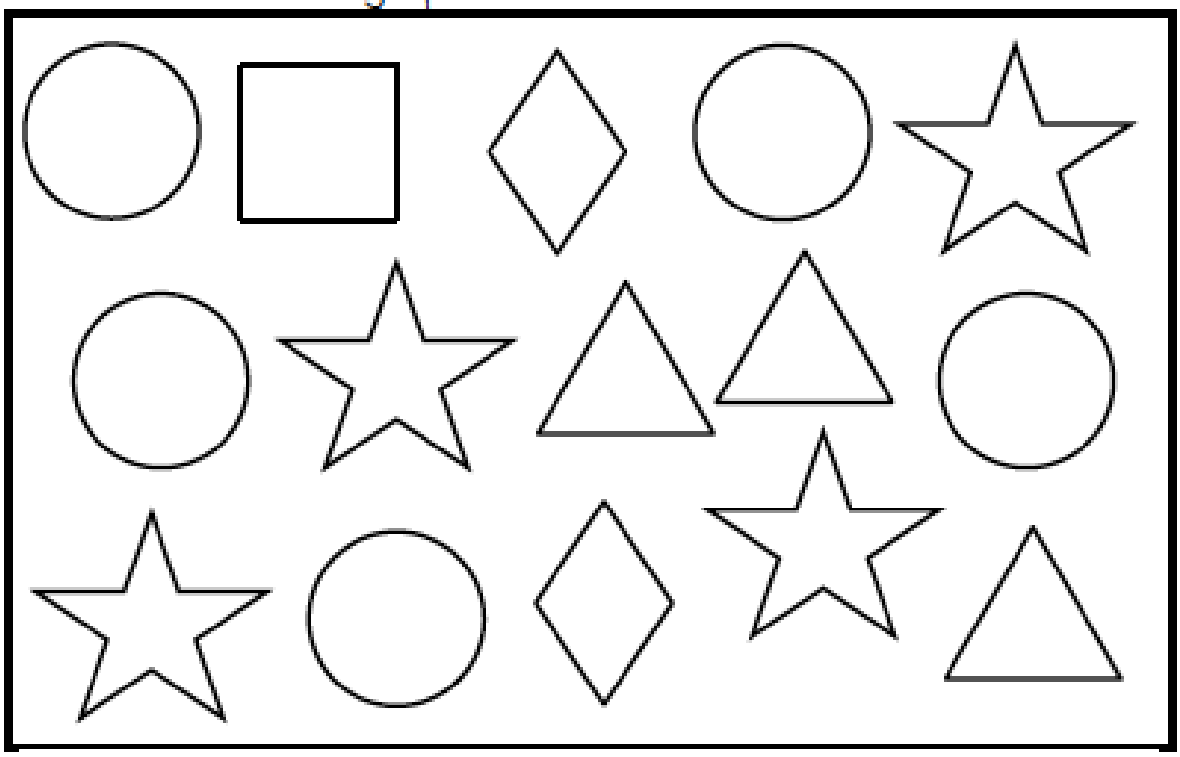

Color, count, and graph.

	1	2	3	4	5	6	7	8	9	10
○										
□										
△										
☆										
◇										

Name: _____ Week 39 Day 3 Date: _____

BCCS-B RPI SIENA UNION

Practice

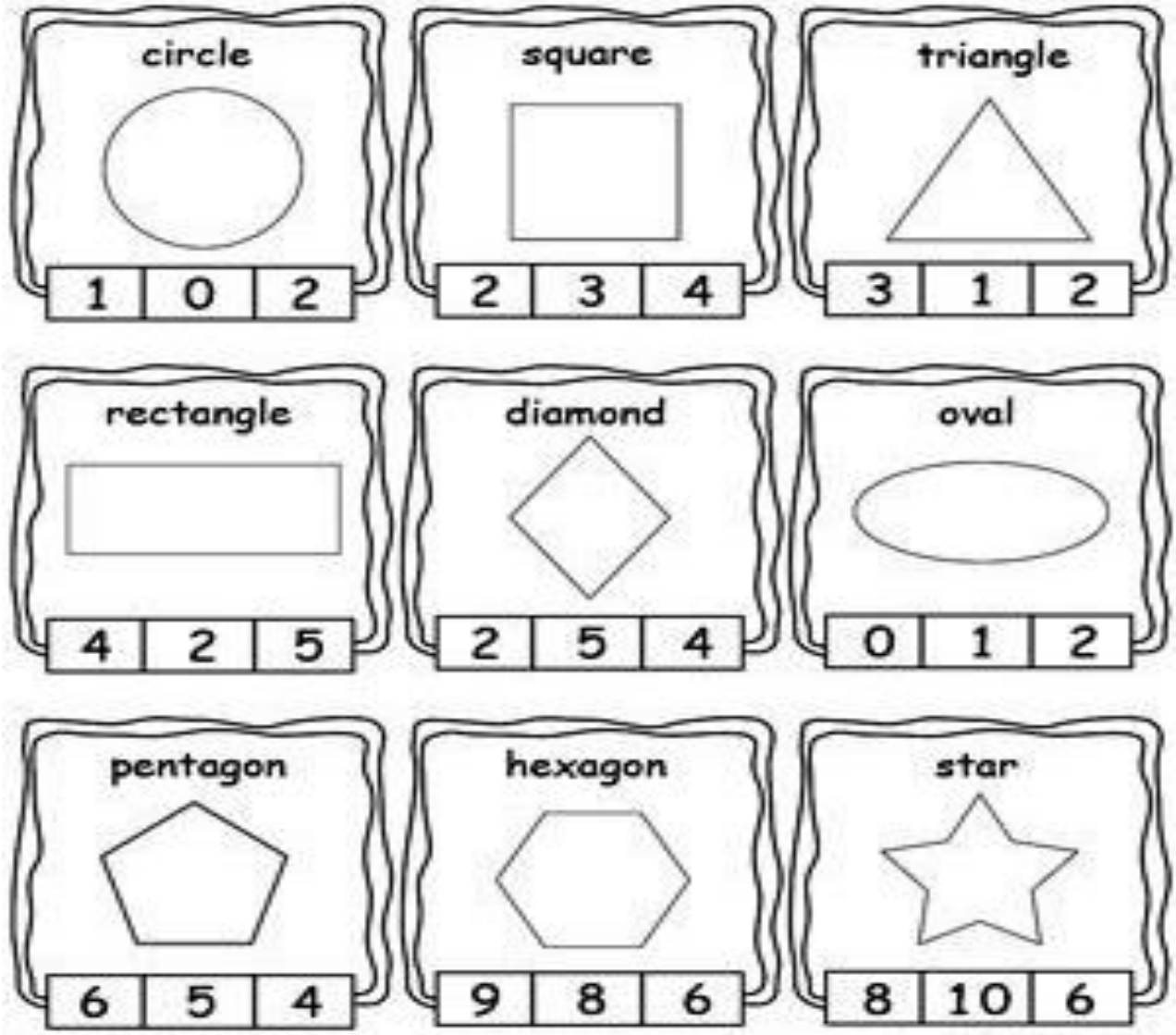

Count the straight sides of the shape and circle the correct answer.

Name: _____ Week 39 Day 3 Date: _____

BCCS-B RPI SIENA UNION

Homework

3D Shape Challenge

	Shape	Write the correct numbers		
		Faces	Sides	Corners
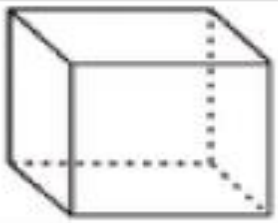	Cube			
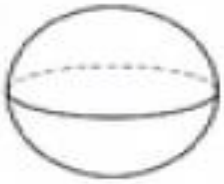	Sphere			
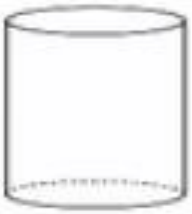	Cylinder			
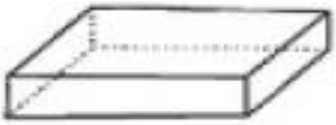	Rectangular Prism			

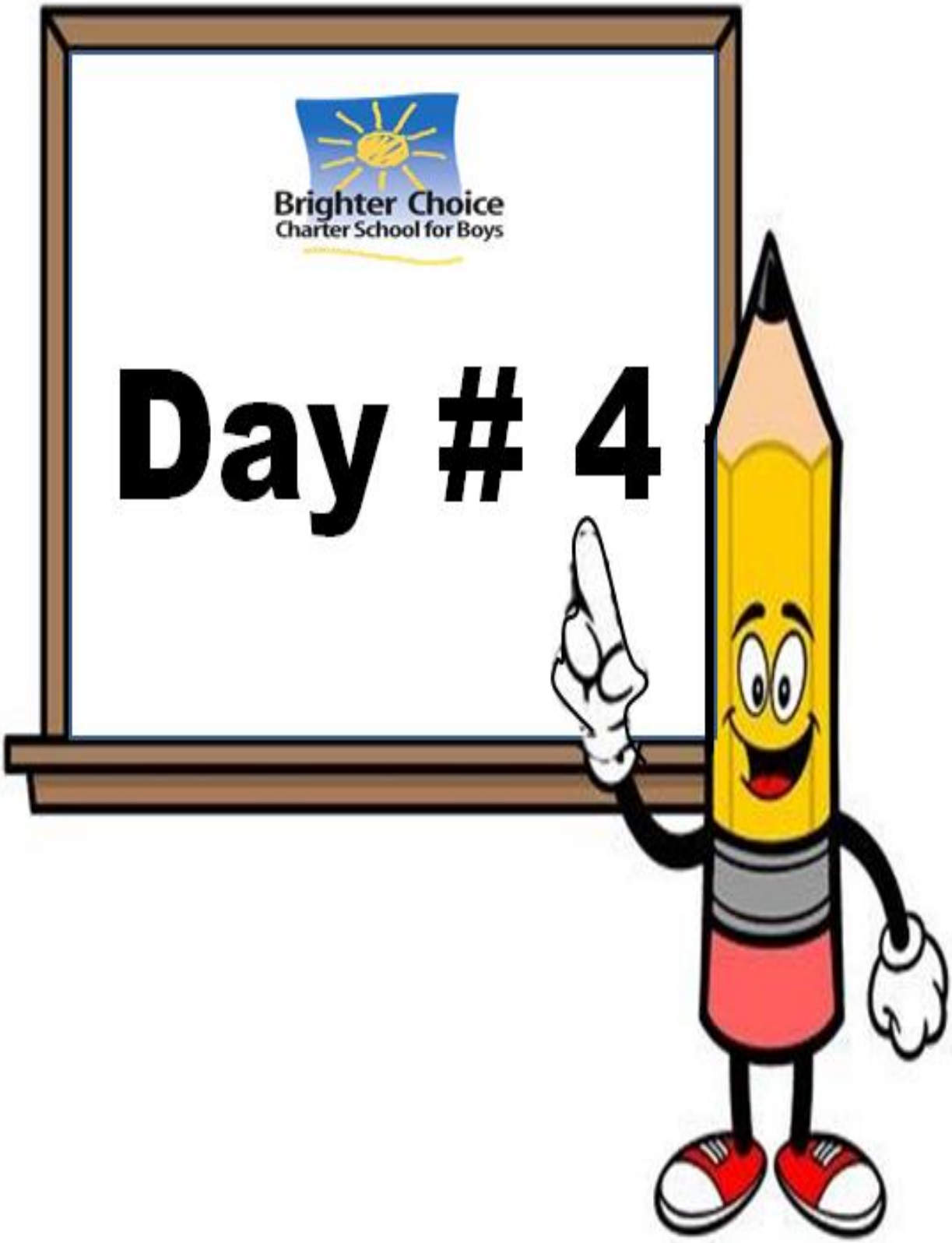
Brighter Choice
Charter School for Boys
Day # 4

Name: _____ Week 39 Day 4 Date: _____

BCCS-B RPI SIENA UNION

Practice

Solve the subtraction facts.

Subtraction

9 − 1	7 − 3	10 − 4	8 − 2
6 − 4	5 − 5	7 − 3	10 − 6
10 − 8	8 − 3	9 − 2	6 − 1
8 − 6	10 − 3	7 − 6	4 − 2
7 − 5	8 − 3	5 − 3	10 − 9

Name: _____ Week 39 Day 4 Date: _____

BCCS-B RPI SIENA UNION

Practice

5 -4	8 -6	6 -1	3 -1	7 -5
4 -3	10 -5	4 -1	5 -3	2 -1
3 -2	5 -2	9 -7	8 -4	4 -4
7 -3	3 -3	4 -2	5 -1	7 -2

Name: _____ Week 39 Day 4 Date: _____

BCCS-B RPI SIENA UNION

Homework

Subtraction. Use the color key.

= 6

= 7

= 8

= 9

20 - 12

10 - 1

12 - 6

9 - 2

8 - 2

16 - 7

13 - 4

18 - 9

16 - 10

20 - 14

11 - 3

14 - 7

19 - 11

20 - 14

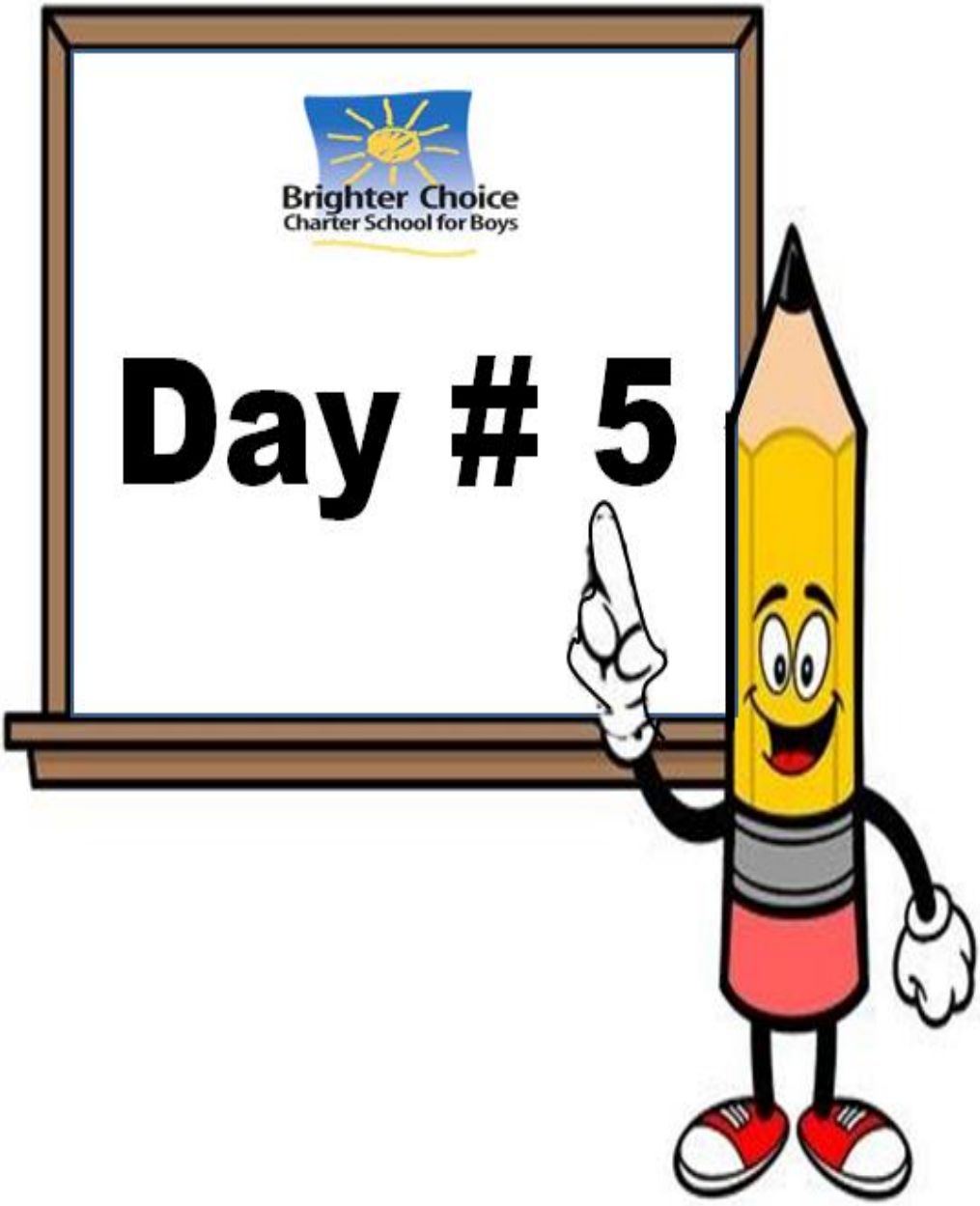
Brighter Choice
Charter School for Boys
Day # 5

Name: _____ Week 39 Day 5 Date: _____

BCCS-B RPI SIENA UNION

Homework

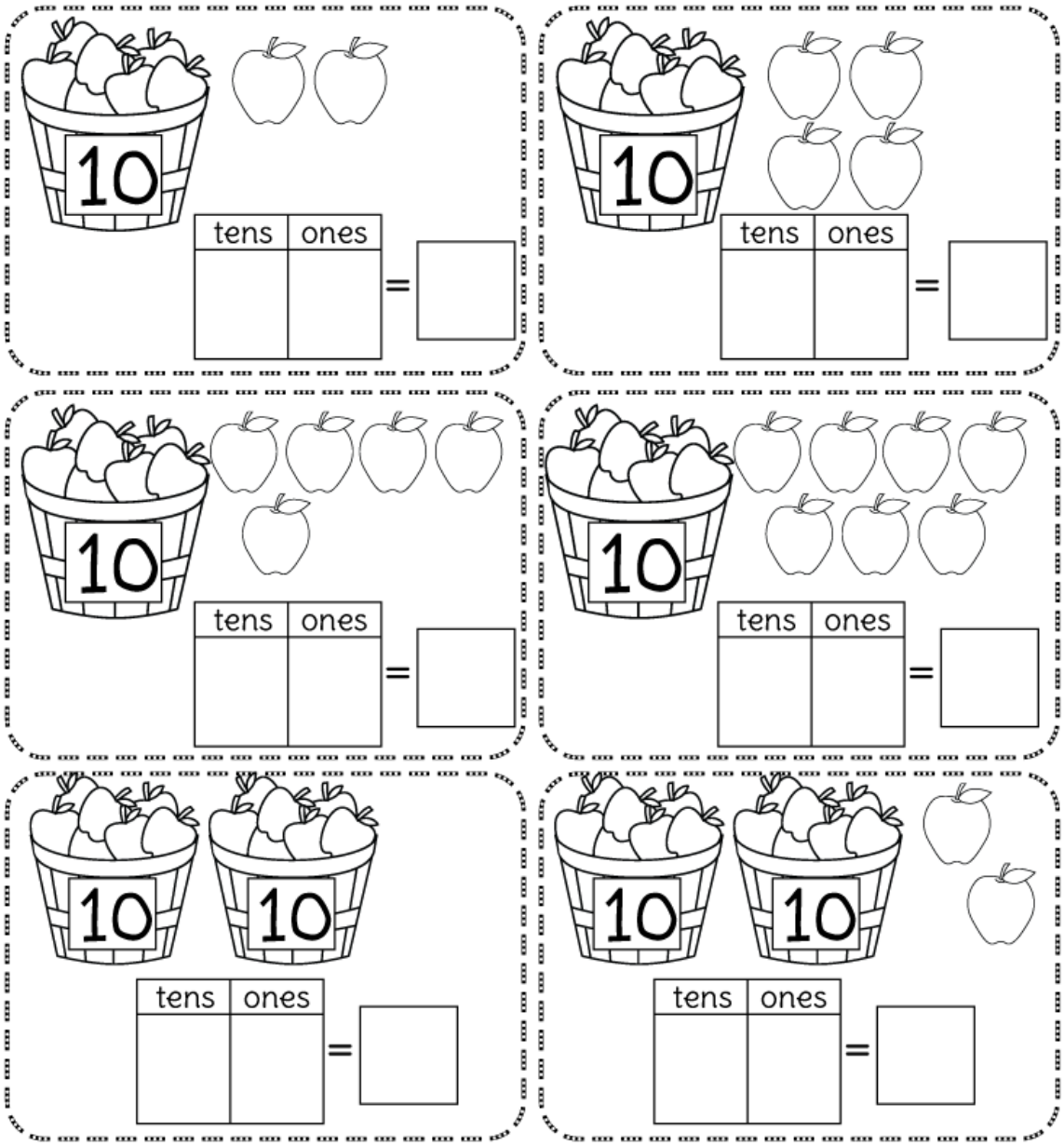

Count the apples and put the answer in a place value chart.

Name _____

40

1st Grade Modified Math Remote Learning Packet

Week 40

Dear Educator,

My signature is proof that I have reviewed my scholar's work and supported him to the best of my ability to complete all assignments.

_____ _____

(Parent Signature) (Date)

Parents please note that all academic packets are also available on our website at www.brighterchoice.org under the heading "Remote Learning." All academic packet assignments are mandatory and must be completed by all scholars.

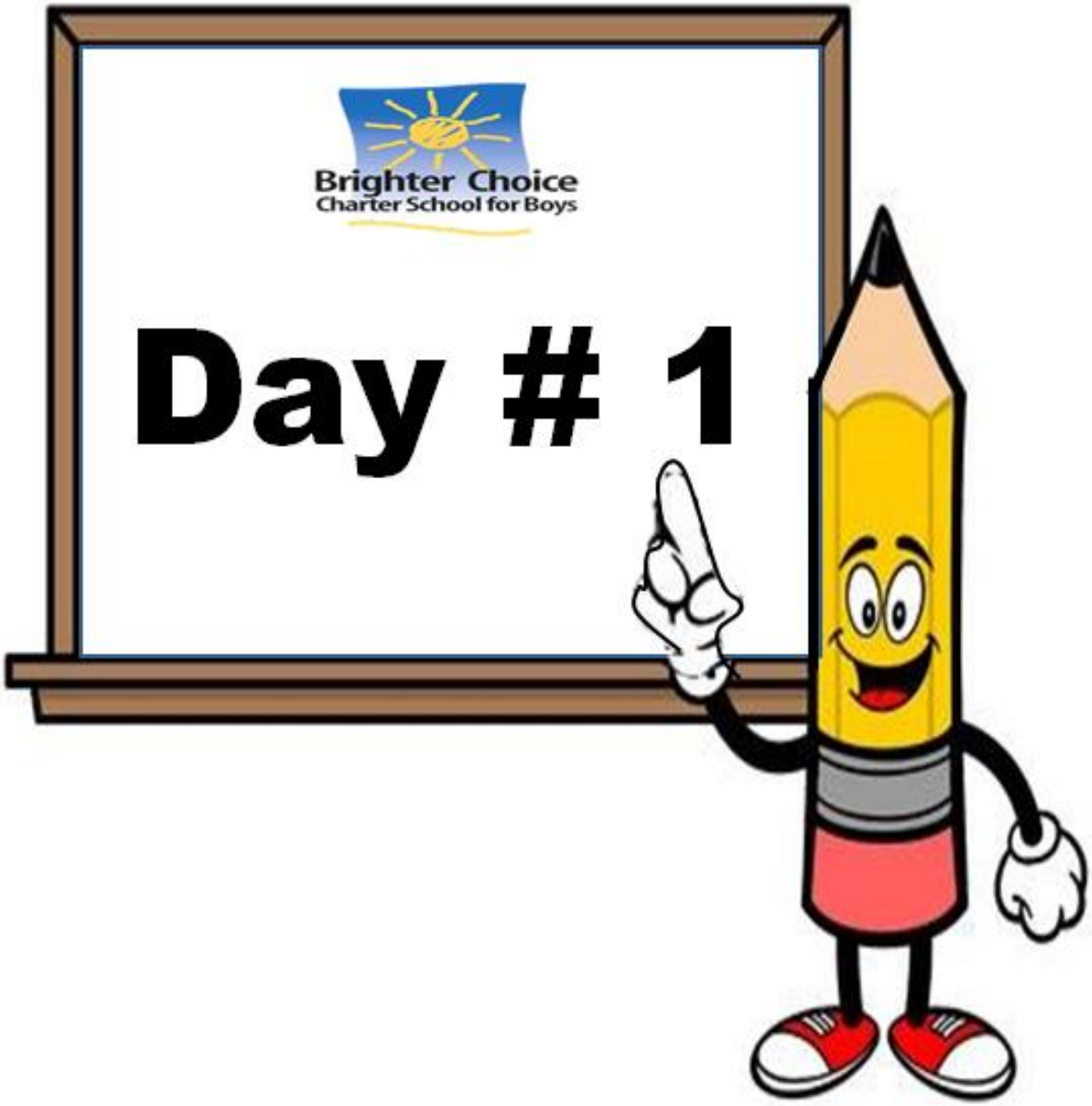
Brighter Choice
Charter School for Boys
Day # 1

Name: _____ Week 40 Day 1 Date: _____

BCCS-B RPI SIENA UNION

Practice

Add the two digit numbers together.

Adding Tens and Ones

5 3 + 2 6 =	3 5 + 1 3 =	2 8 + 1 1 =
3 6 + 5 1 =	1 6 + 3 1 =	2 3 + 2 3 =
5 3 + 4 5 =	8 2 + 1 6 =	2 3 + 6 3 =
7 7 + 2 1 =	4 6 + 3 2 =	8 7 + 1 2 =

Name: _____ Week 40 Day 1 Date: _____

BCCS-B RPI SIENA UNION

Practice

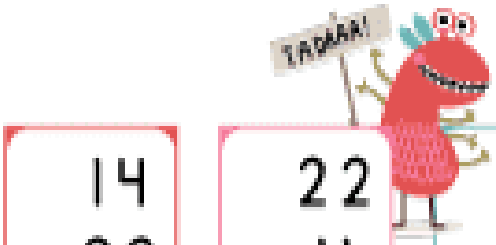

Add the two digit numbers together.

14 + 22 =	22 + 11 =	66 + 10 =	45 + 23 =	36 + 12 =
64 + 10 =	31 + 53 =	71 + 10 =	15 + 62 =	41 + 53 =
81 + 10 =	53 + 12 =	28 + 61 =	74 + 10 =	19 + 10 =

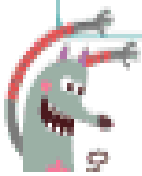

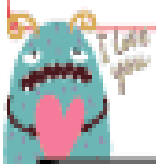

Name: _____ Week 40 Day 1 Date: _____

BCCS-B RPI SIENA UNION

Homework

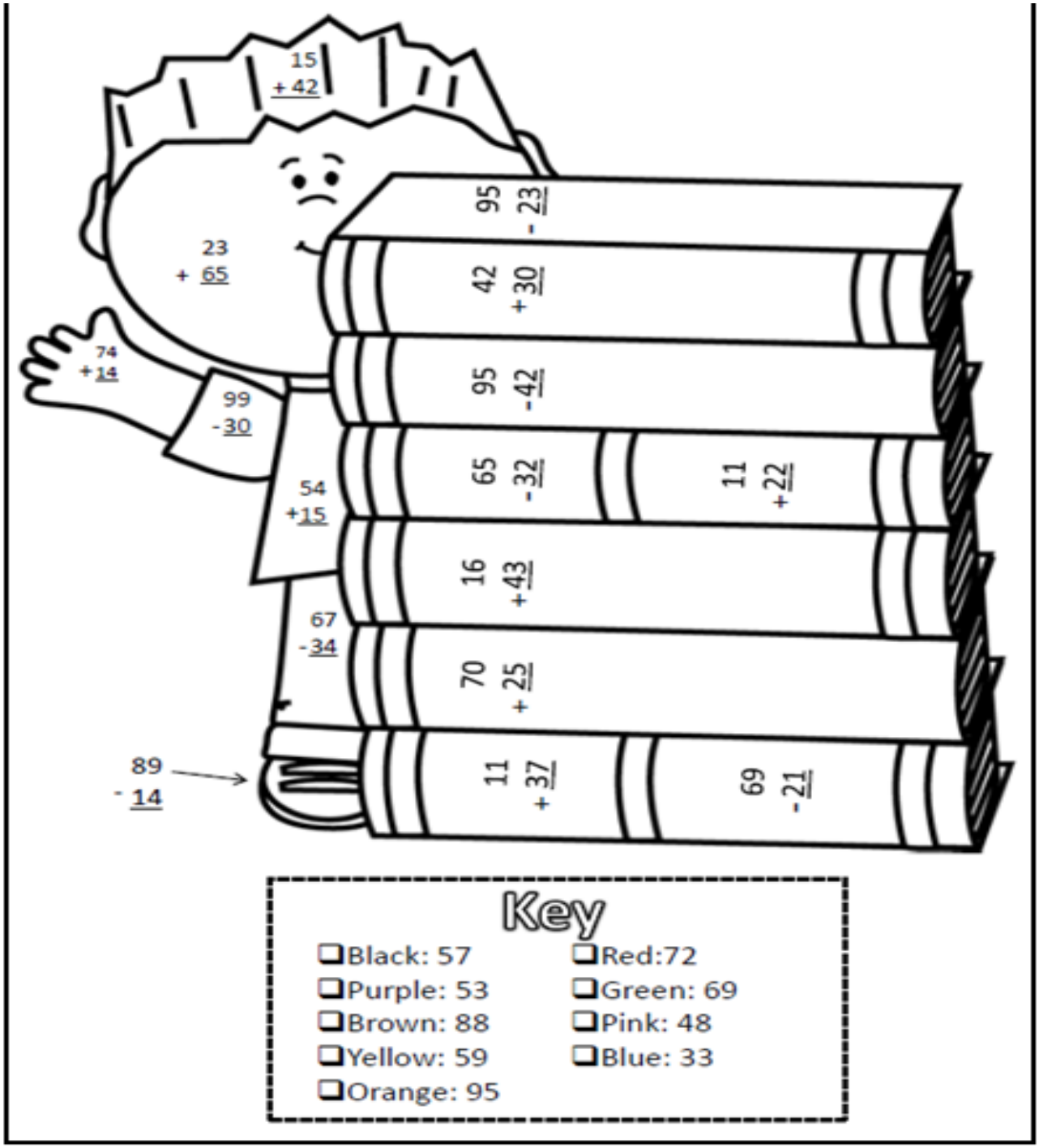

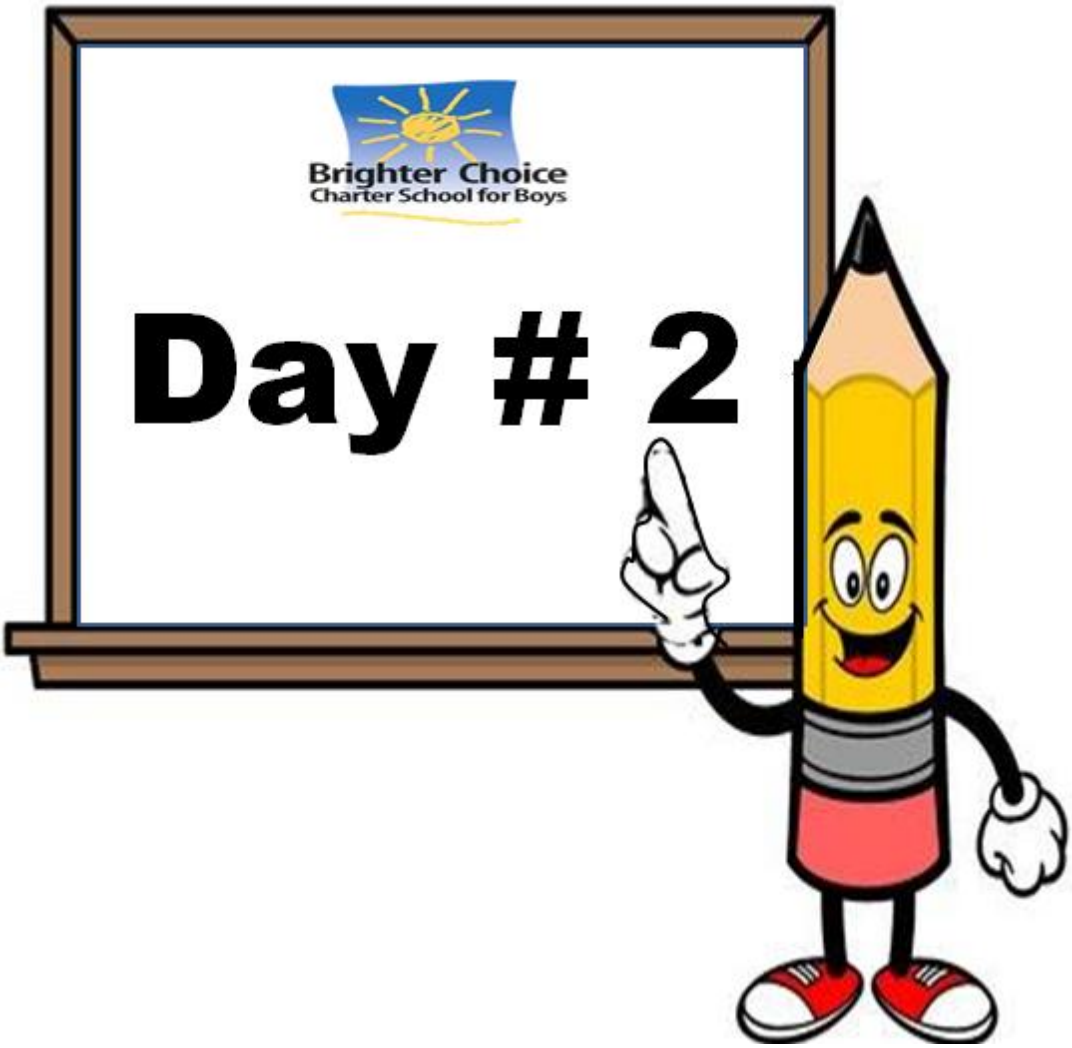

Add the two digit numbers.

Brighter Choice
Charter School for Boys
Day # 2

Name: _____ Week 40 Day 2 Date: _____

BCCS-B RPI SIENA UNION

Practice

Add the two numbers together.

4	6	3	0	4	7	3	2	2	9
+ 4	+ 3	+ 7	+ 2	+ 8	+ 1	+ 4	+ 1	+ 7	+ 1
8	4	1	3	5	7	5	3	0	5
+ 0	+ 6	+ 5	+ 8	+ 8	+ 9	+ 2	+ 1	+ 0	+ 4
0	2	2	9	1	4	6	2	7	4
+ 1	+ 4	+ 2	+ 7	+ 8	+ 9	+ 8	+ 9	+ 5	+ 1
1	7	6	4	2	2	6	8	0	6
+ 3	+ 0	+ 5	+ 0	+ 3	+ 5	+ 2	+ 8	+ 3	+ 7
4	9	3	8	5	3	1	7	2	8
+ 5	+ 8	+ 3	+ 9	+ 6	+ 5	+ 7	+ 2	+ 2	+ 4
1	4	0	2	7	4	3	5	3	1
+ 4	+ 2	+ 4	+ 0	+ 3	+ 7	+ 9	+ 5	+ 0	+ 6
9	1	0	5	1	9	7	6	8	9
+ 9	+ 9	+ 6	+ 9	+ 0	+ 2	+ 8	+ 4	+ 1	+ 0
6	0	2	3	7	9	8	6	5	8
+ 6	+ 7	+ 8	+ 6	+ 6	+ 4	+ 5	+ 0	+ 3	+ 6
8	0	6	5	5	9	4	0	1	3
+ 3	+ 5	+ 1	+ 7	+ 0	+ 6	+ 3	+ 9	+ 2	+ 2
0	7	5	8	1	2	7	9	6	9
+ 8	+ 7	+ 1	+ 7	+ 1	+ 6	+ 4	+ 3	+ 9	+ 5

Name: _____ Week 40 Day 2 Date: _____

BCCS-B RPI SIENA UNION

Practice

Add the numbers together.

ADDITION FACTS TO 20

0	1	2	3	4	5	6	7	8	9	10	11	12	13	14	15	16	17	18	19	20

1) 8 + 7 = _____

2) 11 + 3 = _____

3) 9 + 4 = _____

4) 8 + 5 = _____

5) 10 + 6 = _____

6) 11 + 3 = _____

7) 4 + 10 = _____

8) 10 + 8 = _____

9) 9 + 7 = _____

10) 8 + 8 = _____

11) 7 + 10 = _____

12) 9 + 9 = _____

13) 3 + 11 = _____

14) 10 + 10 = _____

15) 7 + 9 = _____

16) 8 + 7 = _____

17) 6 + 11 = _____

18) 4 + 12 = _____

19) 8 + 10 = _____

20) 9 + 6 = _____

Name: _____ Week 40 Day 2 Date: _____

BCCS-B RPI SIENA UNION

Homework

Penguin Parade

Add or subtract. Write the pattern on the flag.

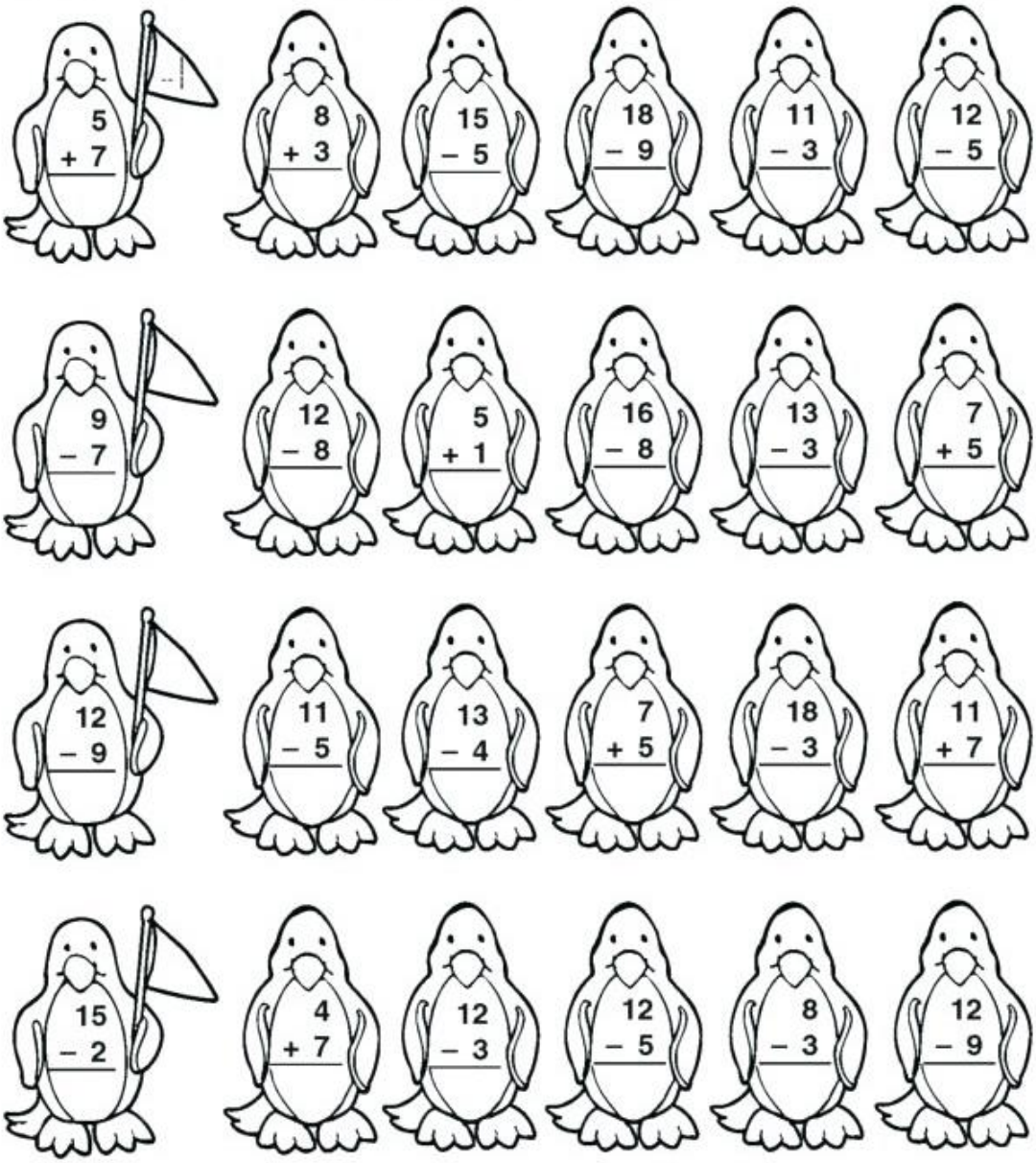

Copyright © Scholastic Inc.

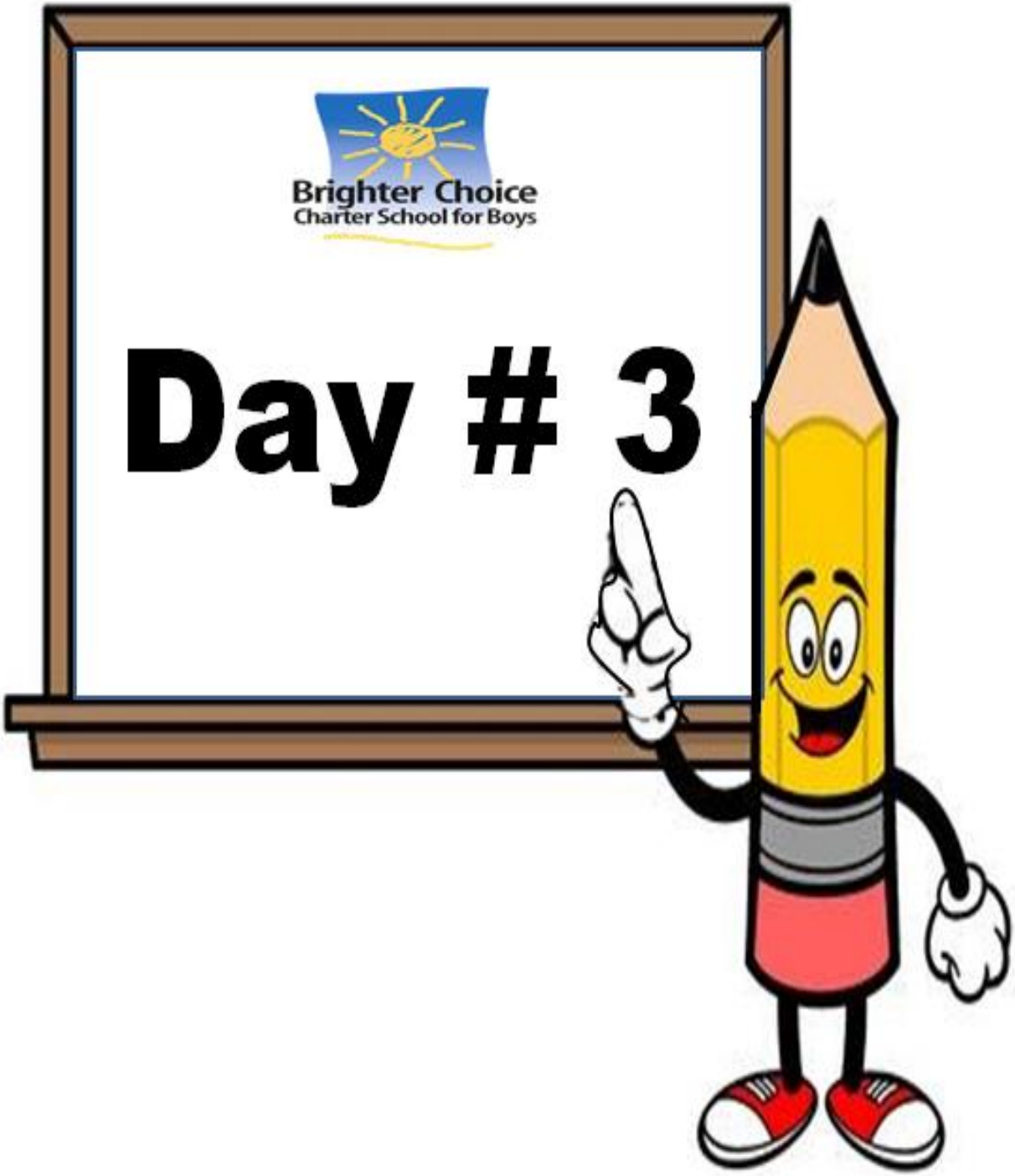
Brighter Choice
Charter School for Boys
Day # 3

Name: _____ Week 40 Day 3 Date: _____

BCCS-B RPI SIENA UNION

Practice

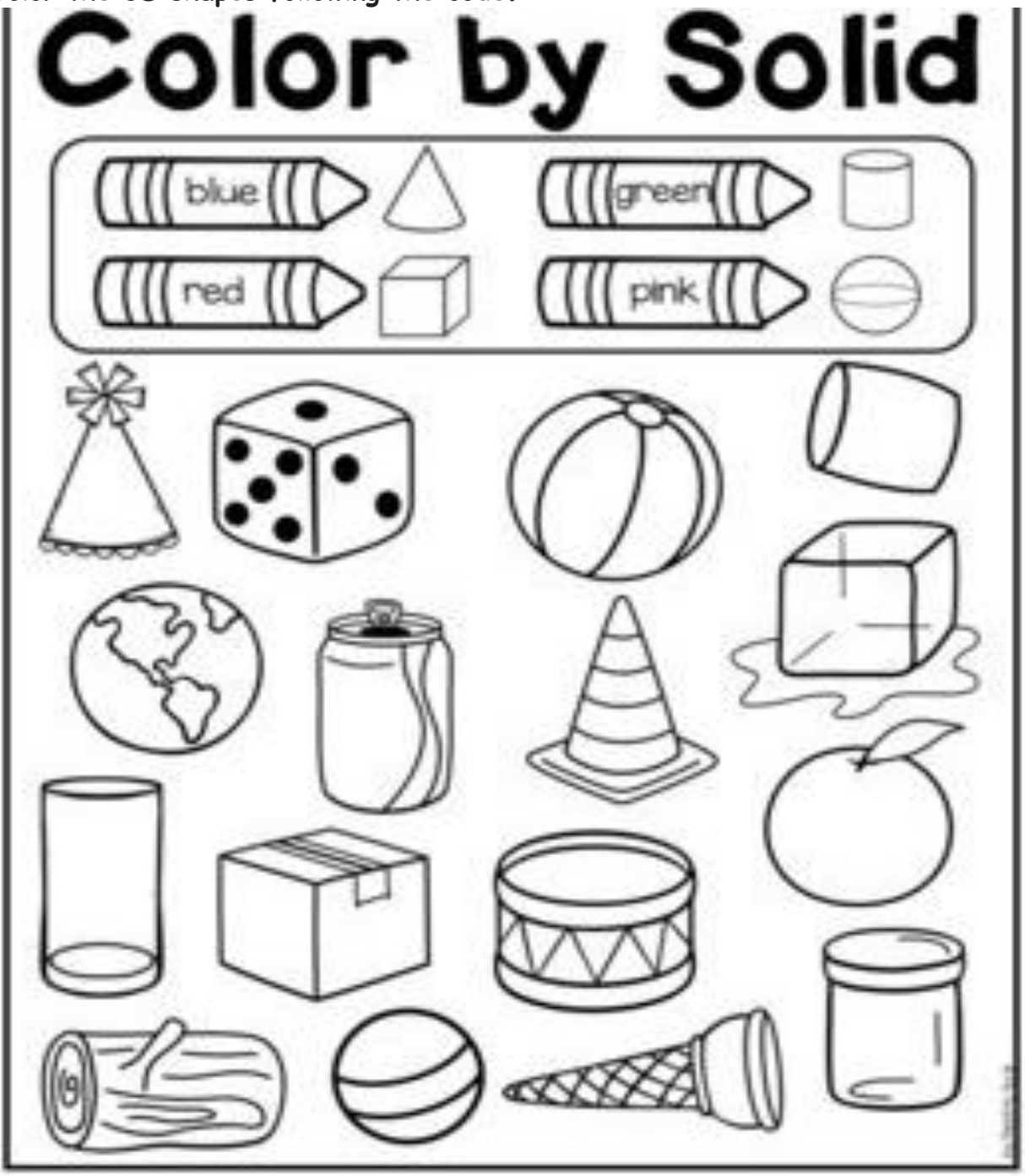

Color the 3D shapes following the code.

Name: _____ Week 40 Day 3 Date: _____

BCCS-B RPI SIENA UNION

Practice

Follow the code to color the 3D shapes.

IDENTIFY SPHERES AND CUBES

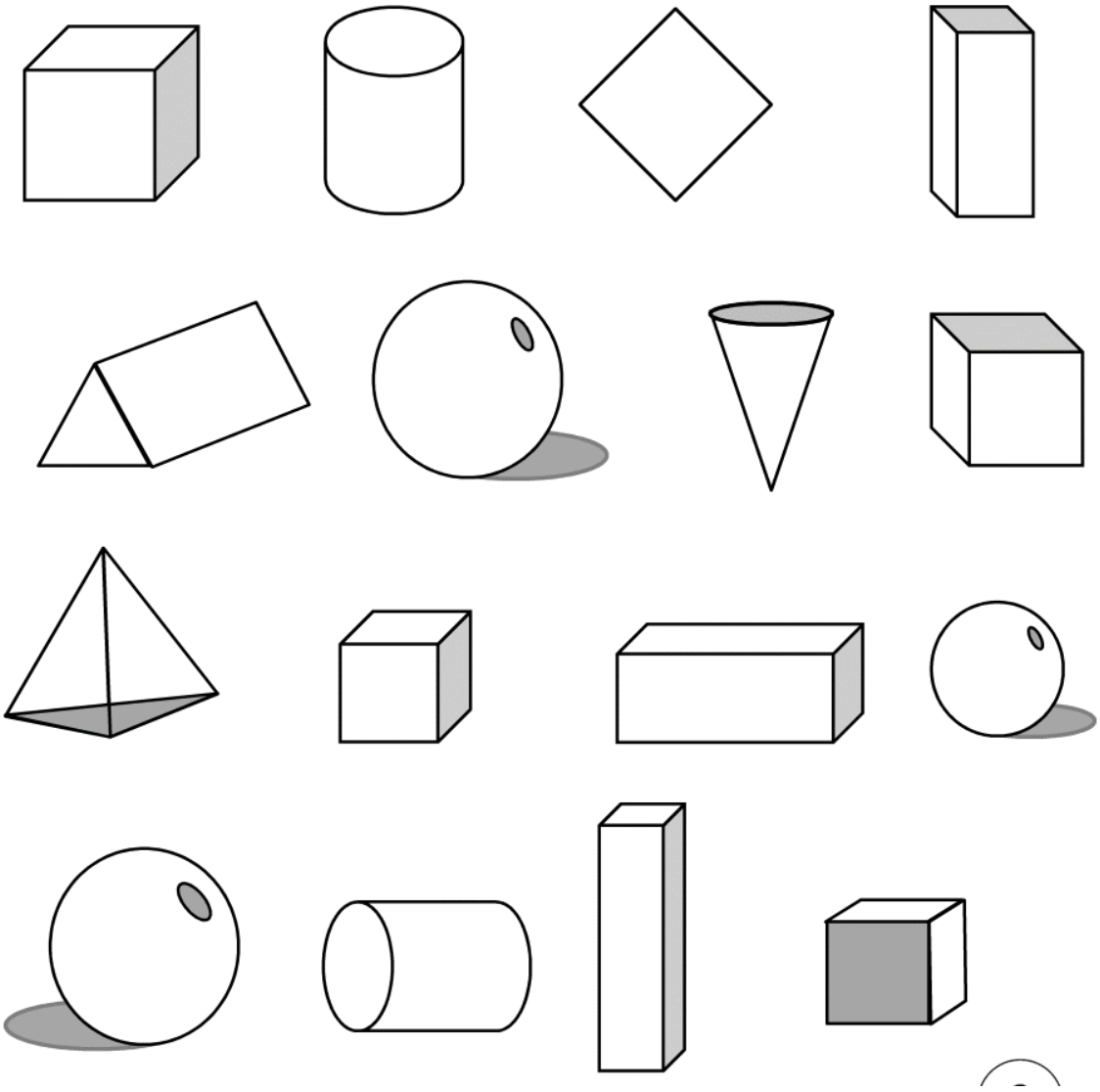

Shade in all the spheres yellow and all the cubes green.

Name: _____ Week 40 Day 3 Date: _____

BCCS-B RPI SIENA UNION

Homework

Look at the shape, count the faces, edges and vertices.

3-D Shapes

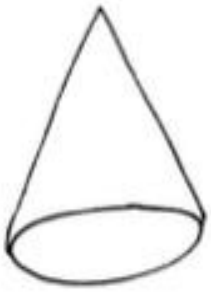

Cone

Faces: _____

Edges: _____

Vertices: _____

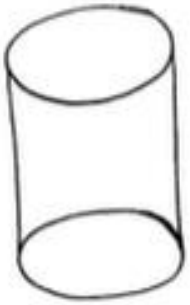

Cylinder

Faces: _____

Edges: _____

Vertices: _____

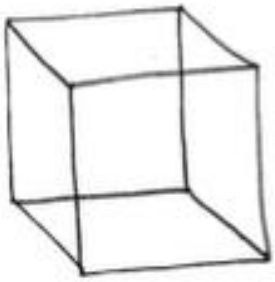

Cube

Faces: _____

Edges: _____

Vertices: _____

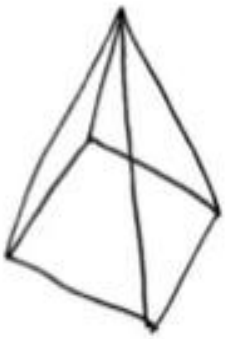

Pyramid

Faces: _____

Edges: _____

Vertices: _____

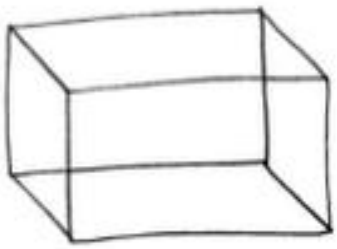

Rectangular Prism

Faces: _____

Edges: _____

Vertices: _____

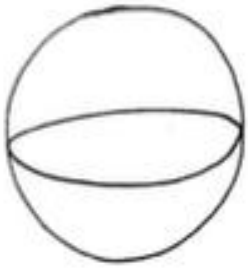

Sphere

Faces: _____

Edges: _____

Vertices: _____

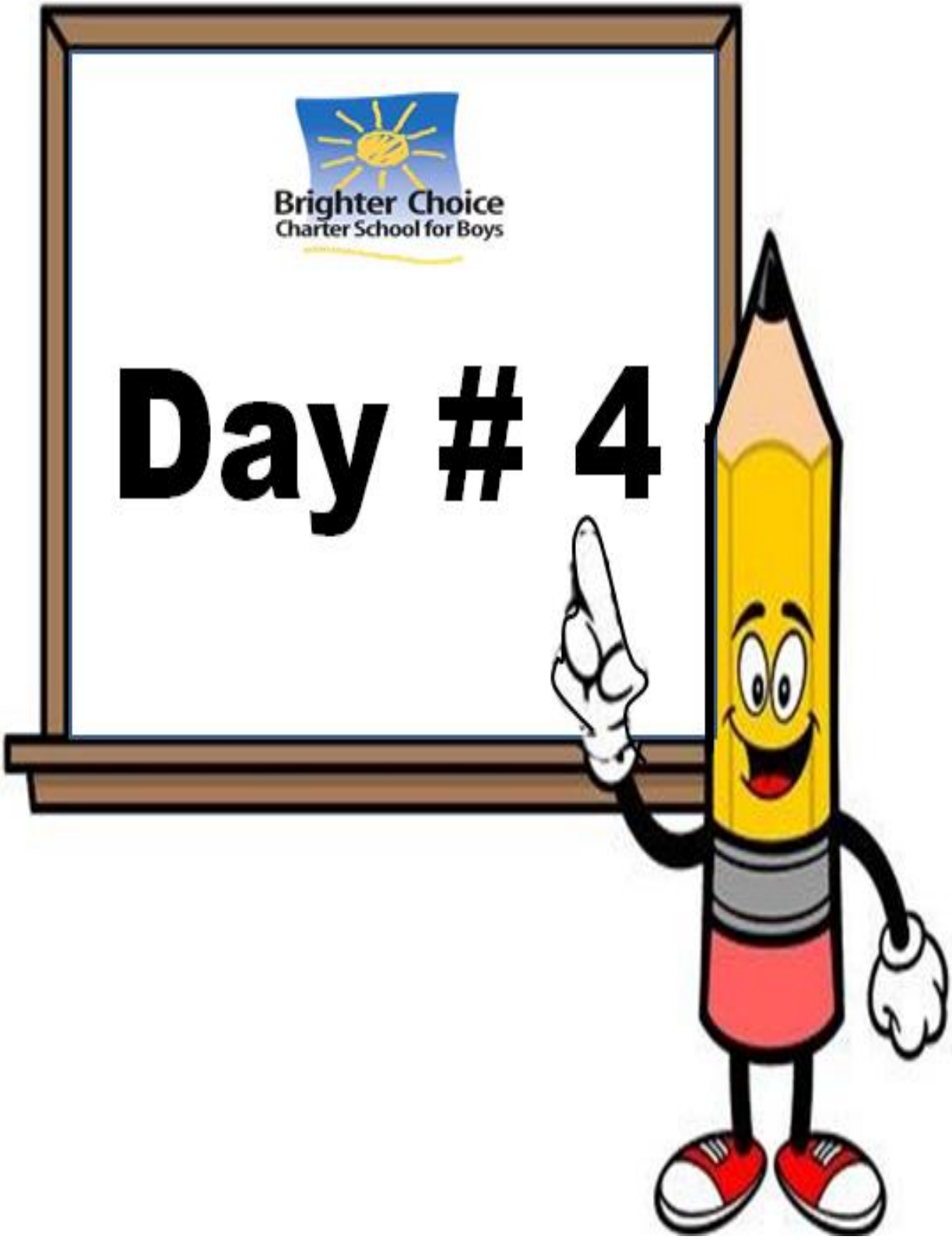
Brighter Choice
Charter School for Boys
Day # 4

Name: _____ Week 40 Day 4 Date: _____

BCCS-B RPI SIENA UNION

Practice

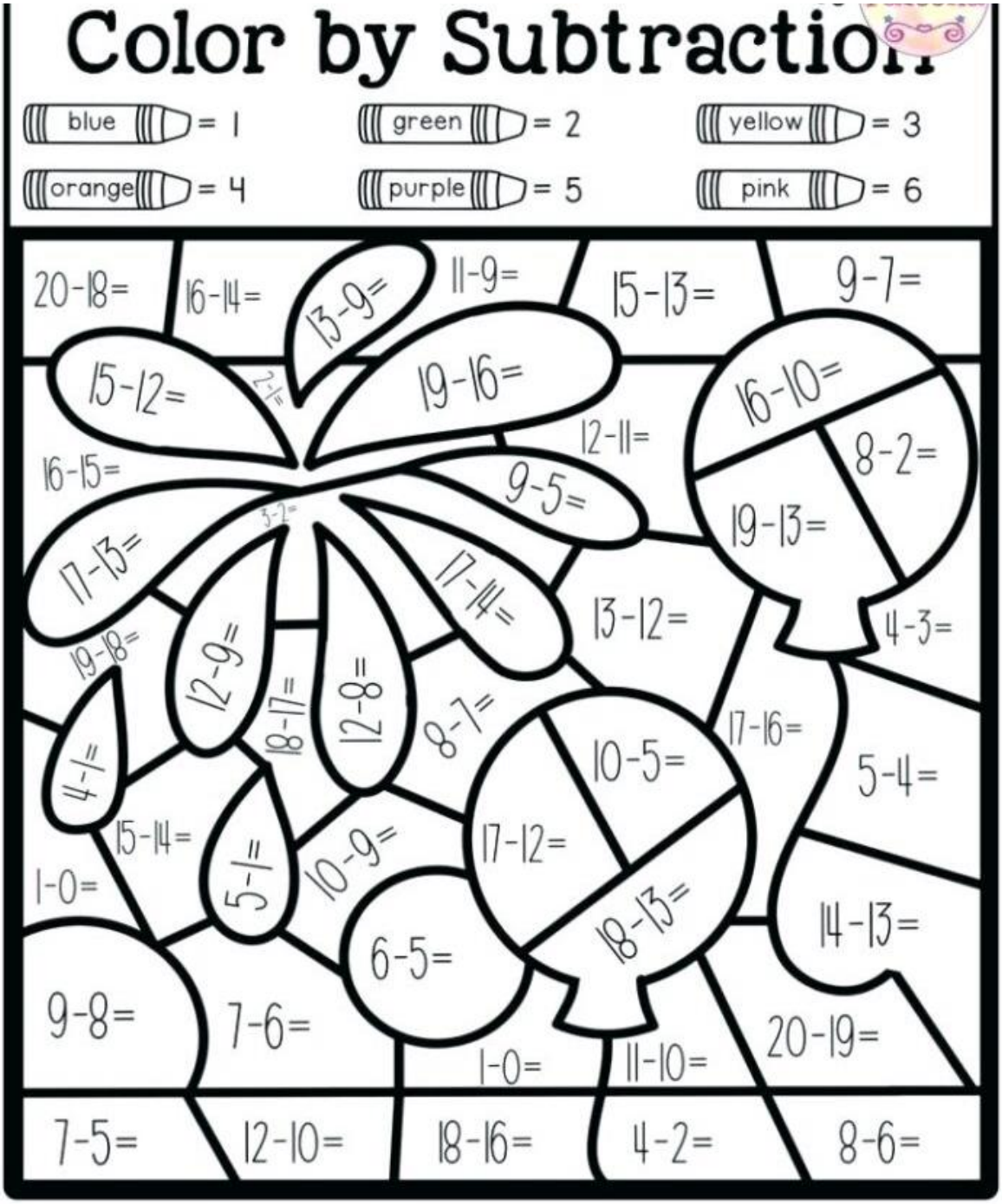

Solve the subtraction facts and color by the code.

Name: _____ Week 40 Day 4 Date: _____

BCCS-B RPI SIENA UNION

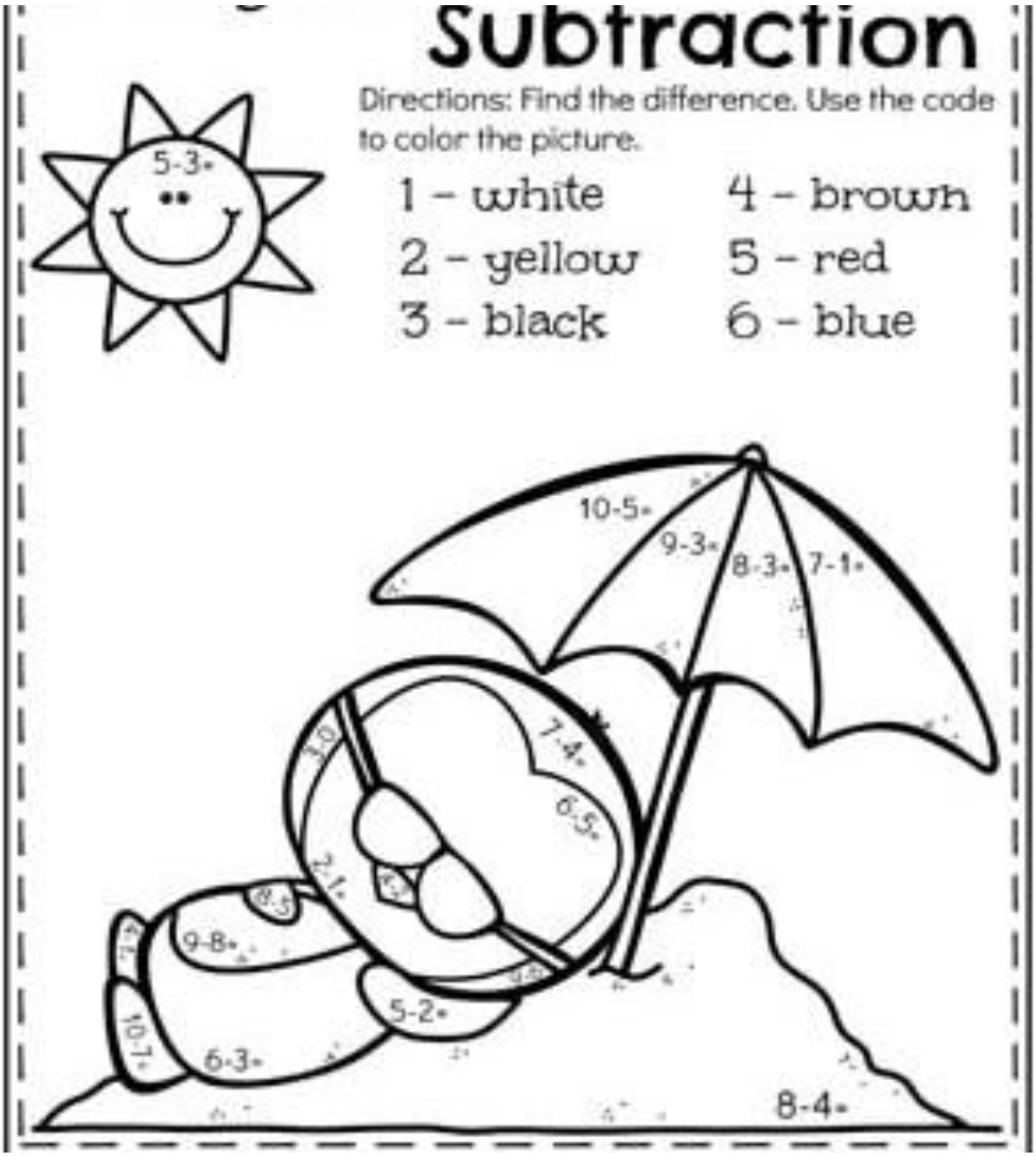

Practice

Name: _____ Week 40 Day 4 Date: _____

BCCS-B RPI SIENA UNION

Homework

Color By Subtraction

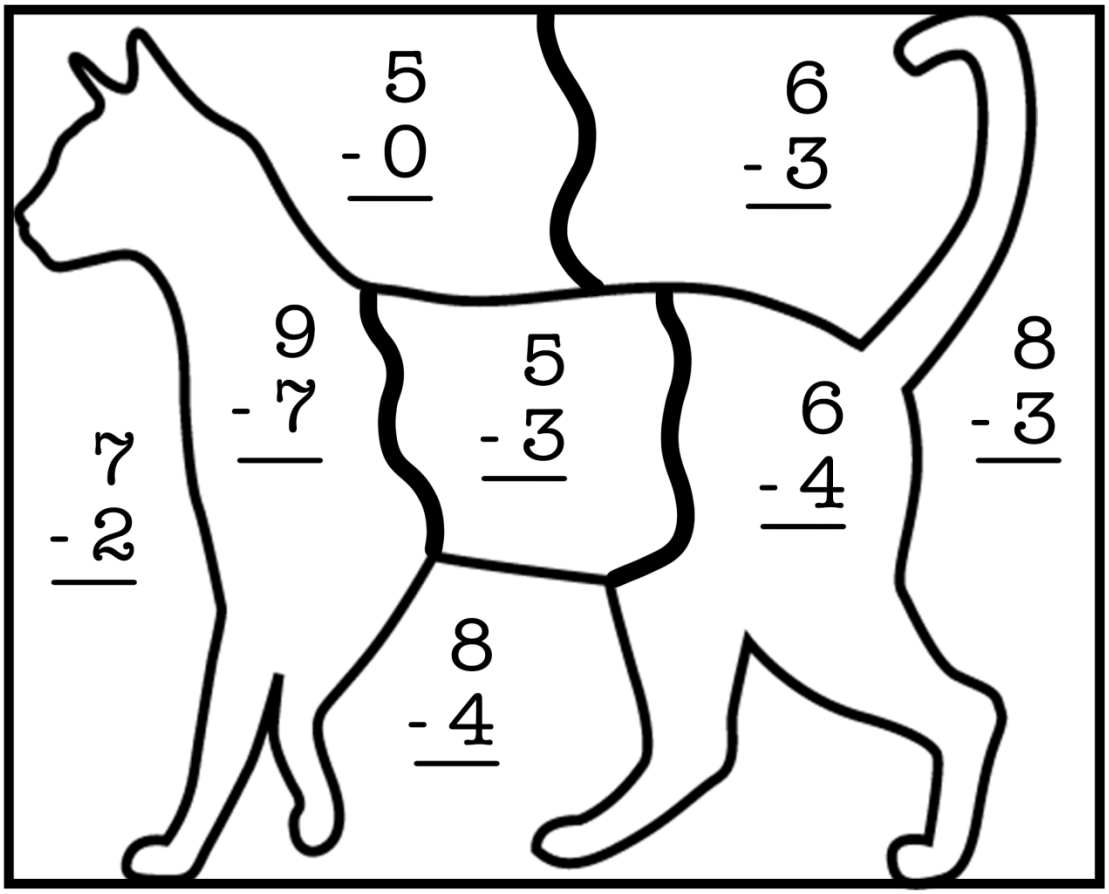

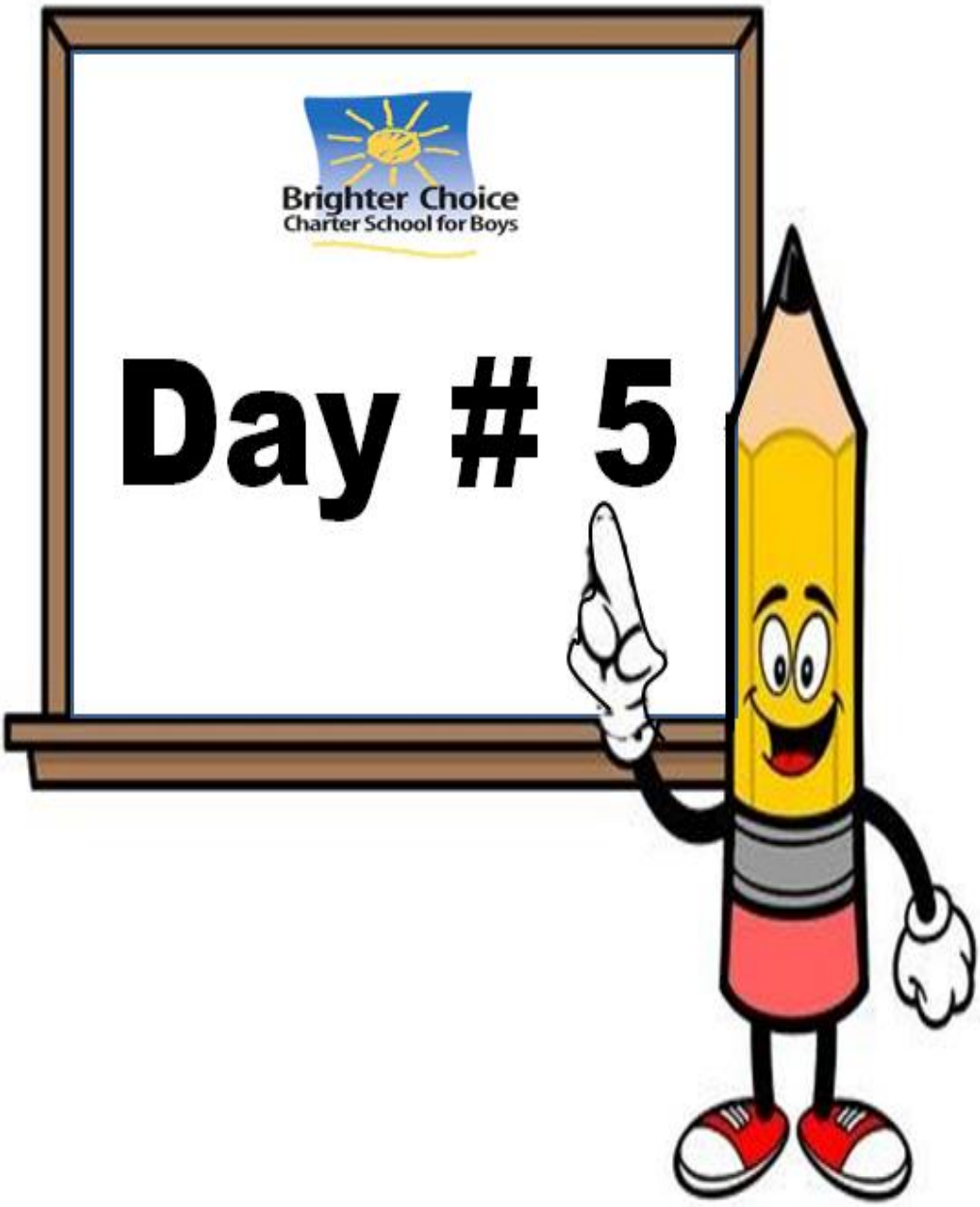

Color this kitten by completing subtraction problems.
Color the space orange if the answer is 2.
Color it blue for 3, green for 4, and yellow for 5.

Brighter Choice
Charter School for Boys
Day # 5

Name: _____ Week 40 Day 5 Date: _____

BCCS-B RPI SIENA UNION

Homework

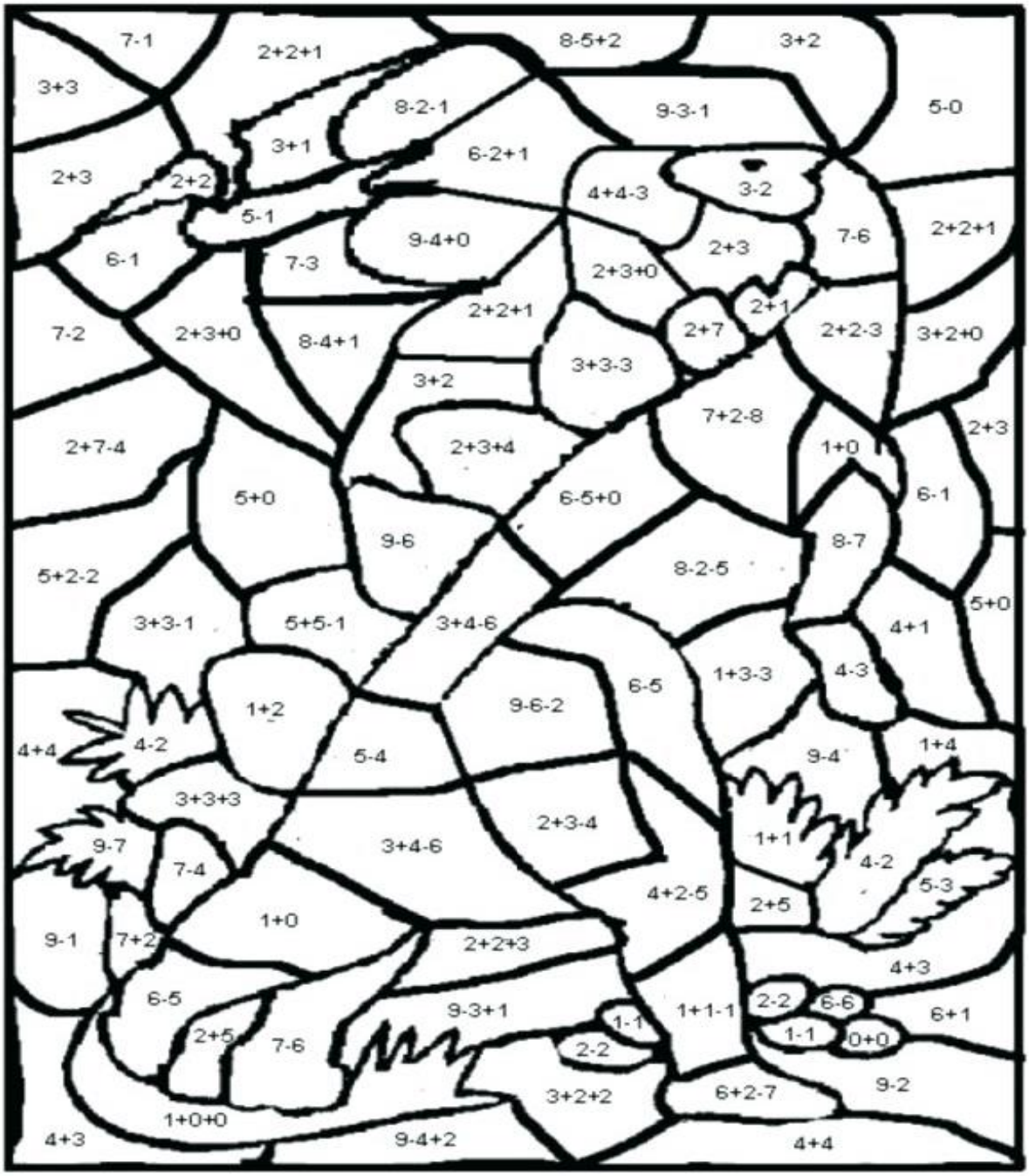

Solve the problem and follow the code to color in the picture.

0 = White	1 = Brown	2 = Green	3 = Yellow	4 = Orange
5 = Blue	6 = Red	7 = Grey	8 = Black	9 = Purple